










































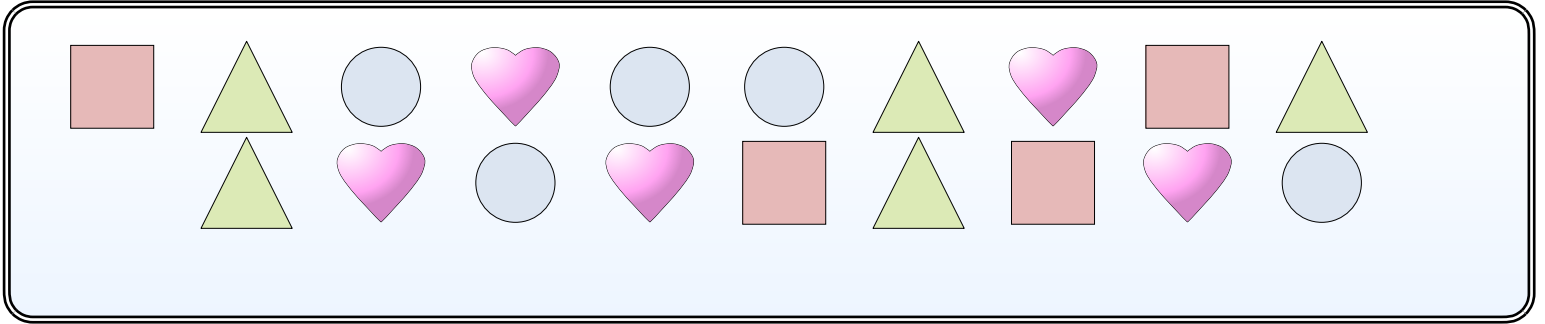





Count the number of shapes in each box.


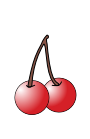




 = 5     
  = 5     
  = 4     
  = 2



 = 4     
  = 5     
  = 5     
  = 5



 = 4     
  = 5     
  = 2     
  = 4