Counting Objects

Name:

Count the amount of each of the different objects.

1) 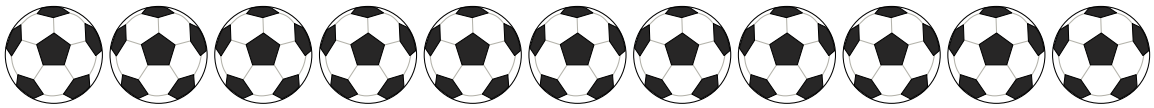

2) 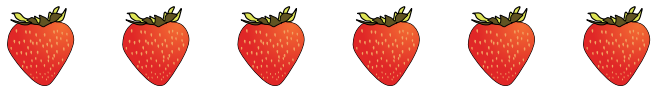

3) 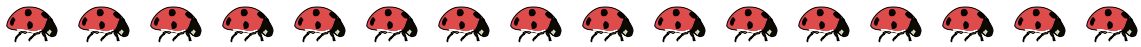

4) 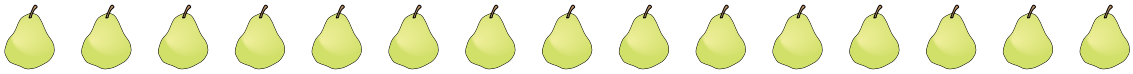

5) 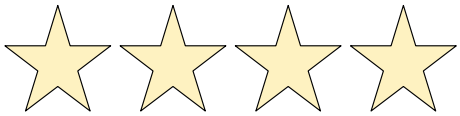

6) 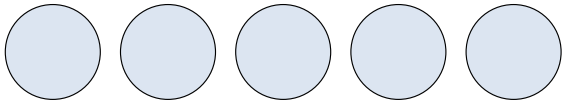

7) 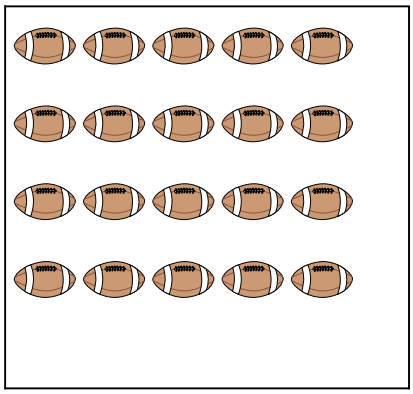

8) 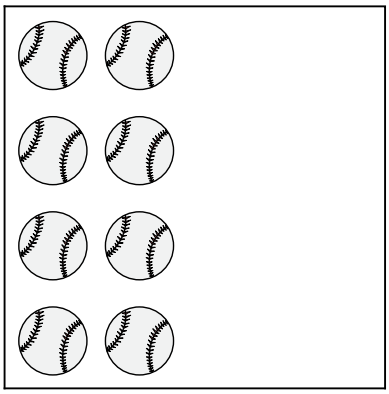

9) 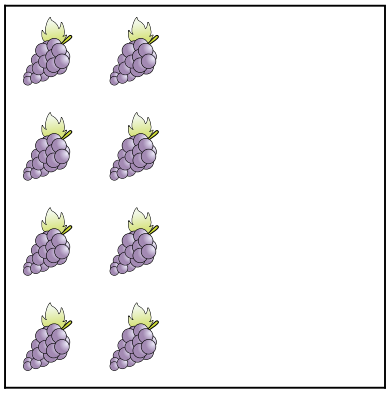

10) 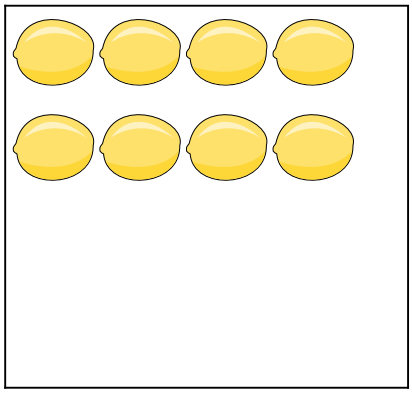

Answers

1. _____
2. _____
3. _____
4. _____
5. _____
6. _____
7. _____
8. _____
9. _____
10. _____

1-10	90	80	70	60	50	40	30	20	10	0

Counting Objects

Name: **Answer Key**

Count the amount of each of the different objects.

1) 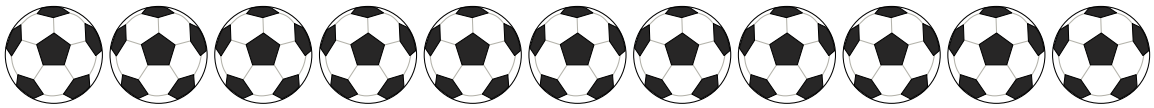

2) 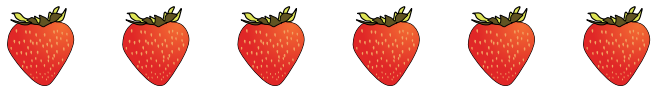

3) 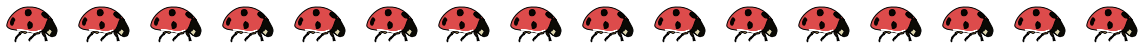

4) 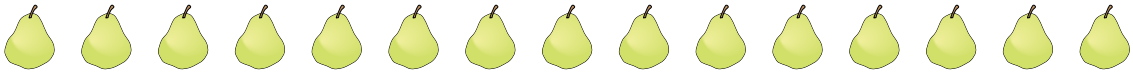

5) 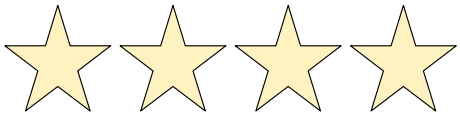

6) 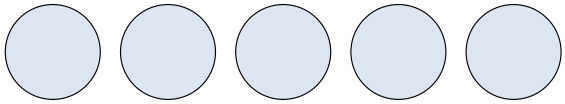

7) 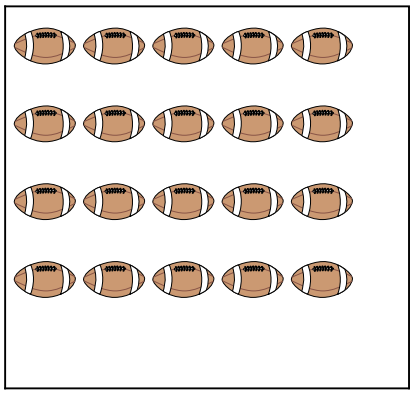

8) 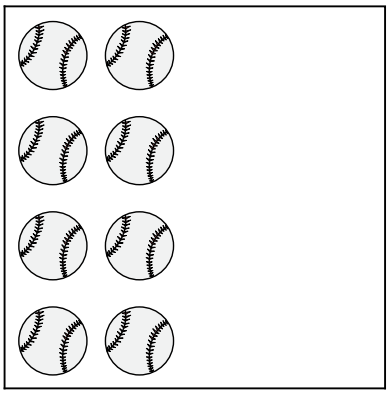

9) 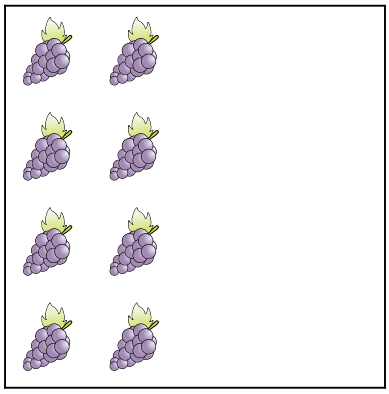

10) 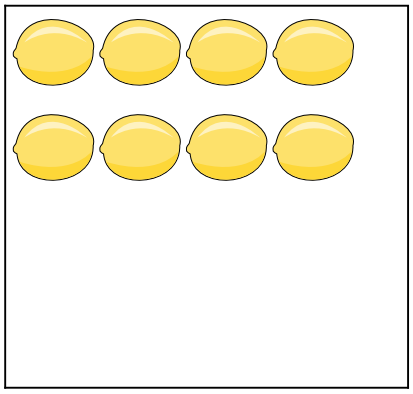

Answers

1. 11
2. 6
3. 16
4. 15
5. 4
6. 5
7. 20
8. 8
9. 8
10. 8

1-10	90	80	70	60	50	40	30	20	10	0

Counting Objects

Name:

Count the amount of each of the different objects.

1) 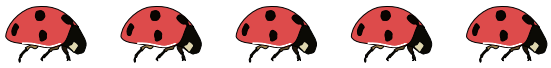

2) 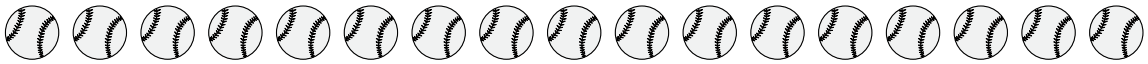

3) 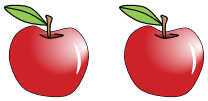

4) 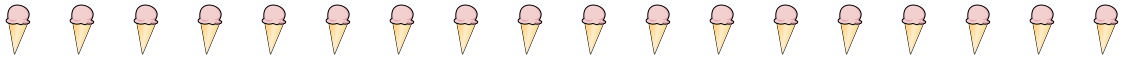

5) 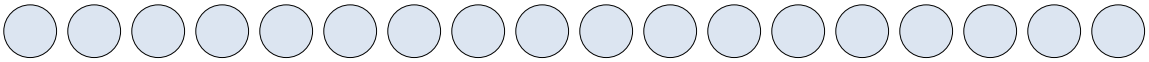

6) 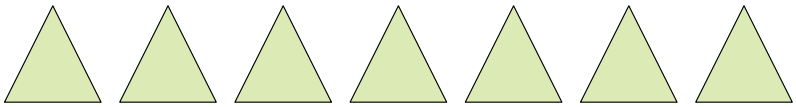

7) 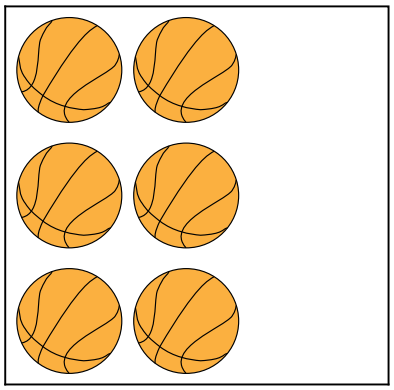

8) 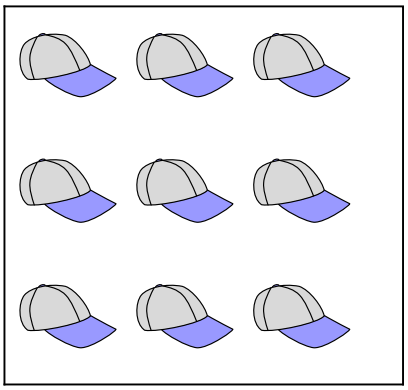

9) 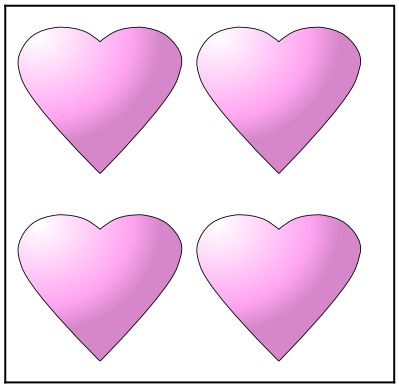

10) 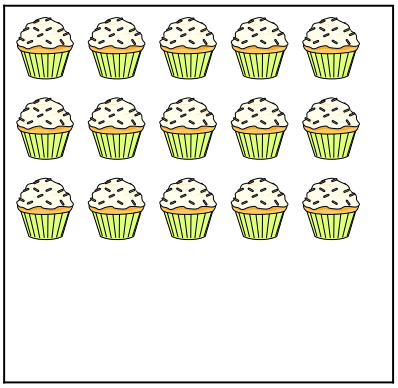

Answers

1. _____
2. _____
3. _____
4. _____
5. _____
6. _____
7. _____
8. _____
9. _____
10. _____

1-10	90	80	70	60	50	40	30	20	10	0

Counting Objects

Name: **Answer Key**

Count the amount of each of the different objects.

1) 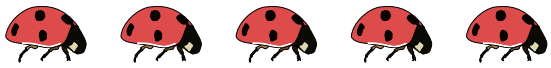

2) 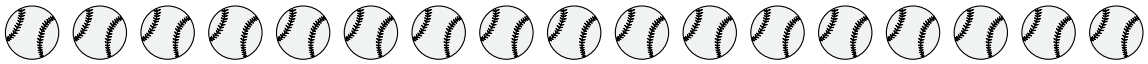

3) 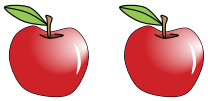

4) 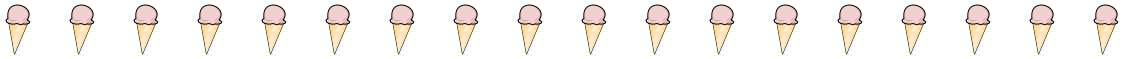

5) 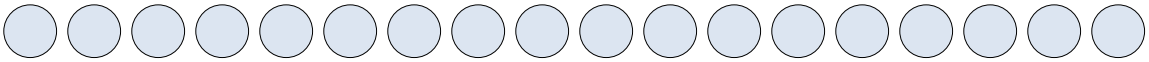

6) 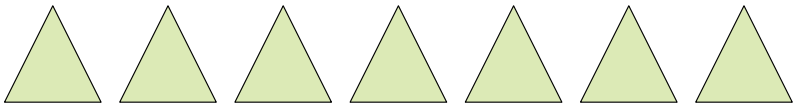

7) 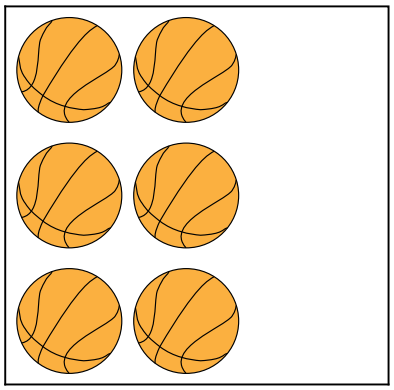

8) 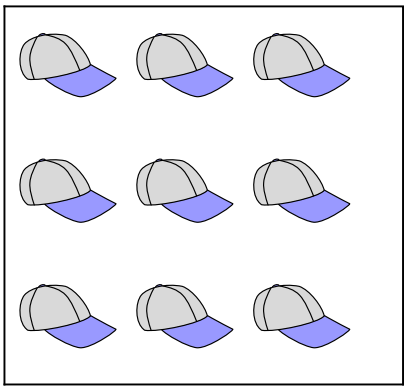

9) 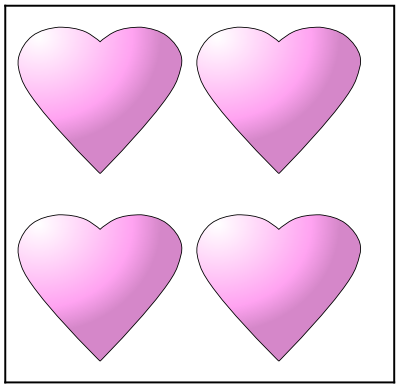

10) 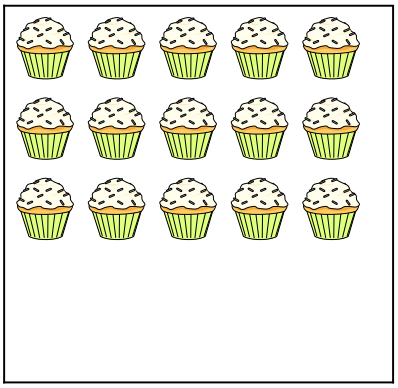

Answers

1. 5
2. 17
3. 2
4. 18
5. 18
6. 7
7. 6
8. 9
9. 4
10. 15

1-10	90	80	70	60	50	40	30	20	10	0

Counting Objects

Name:

Count the amount of each of the different objects.

1) 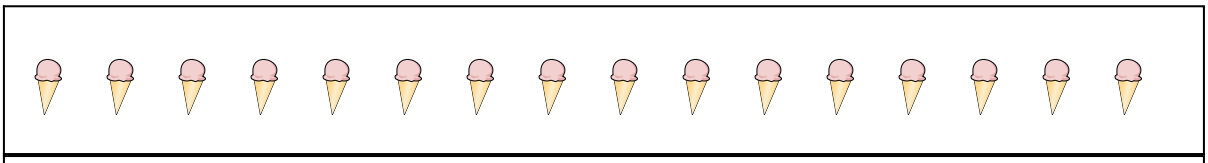

2) 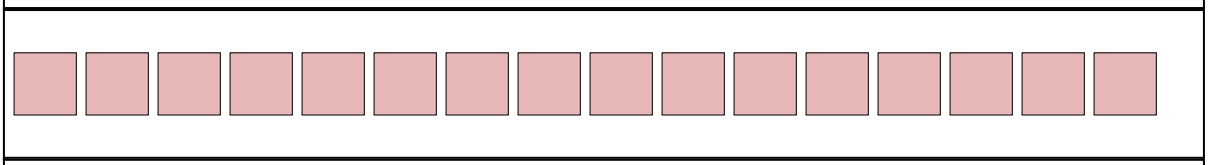

3) 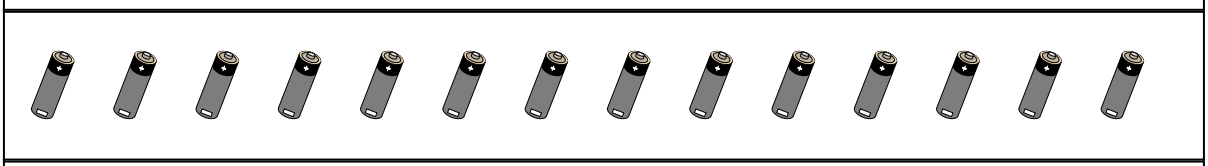

4) 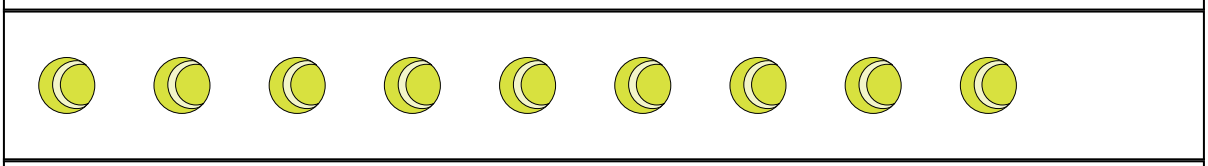

5) 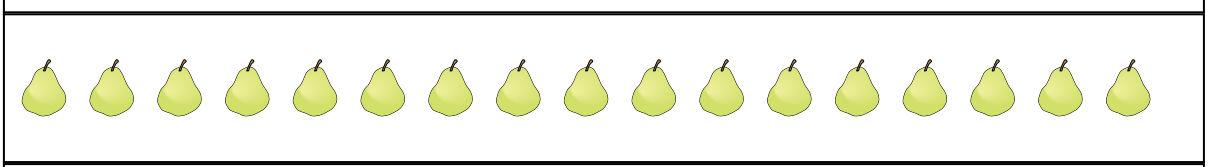

6) 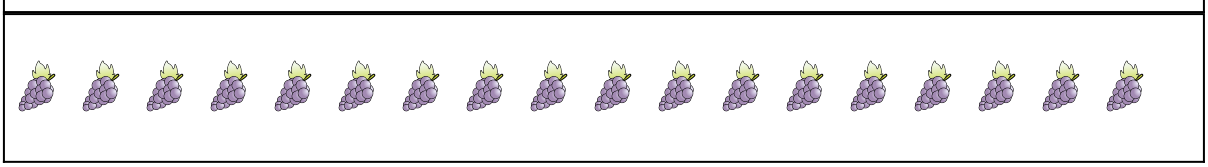

7) 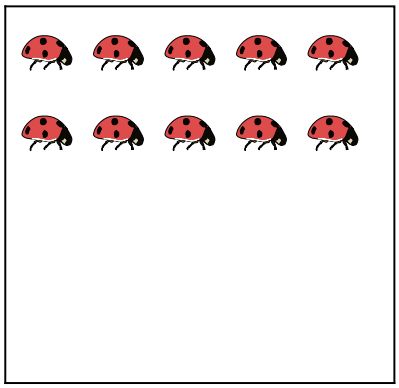

8) 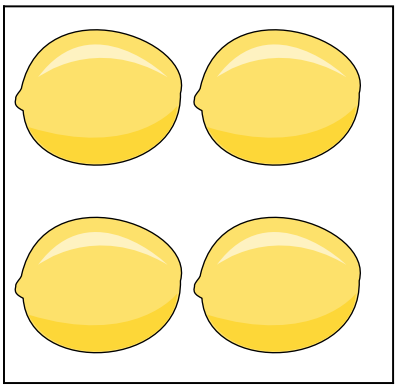

9) 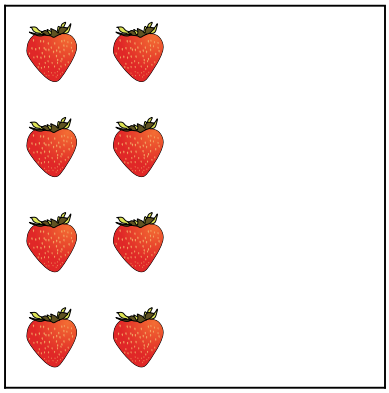

10) 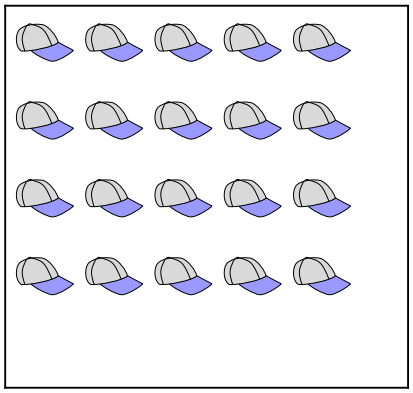

Answers

1. _____
2. _____
3. _____
4. _____
5. _____
6. _____
7. _____
8. _____
9. _____
10. _____

1-10	90	80	70	60	50	40	30	20	10	0

Counting Objects

Name: **Answer Key**

Count the amount of each of the different objects.

1) 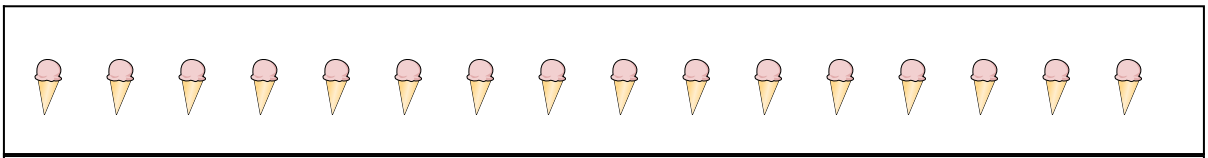

2) 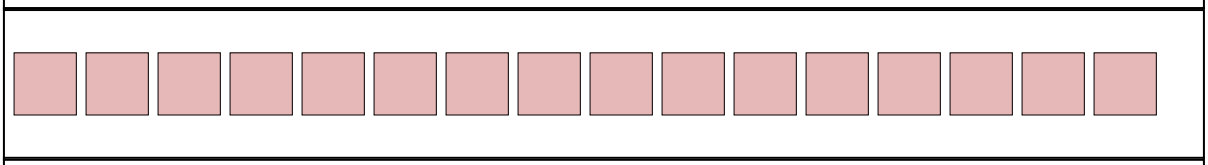

3) 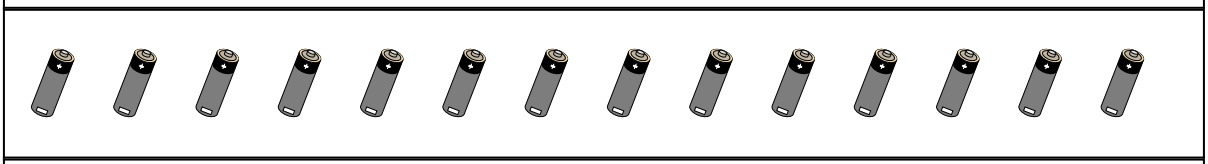

4) 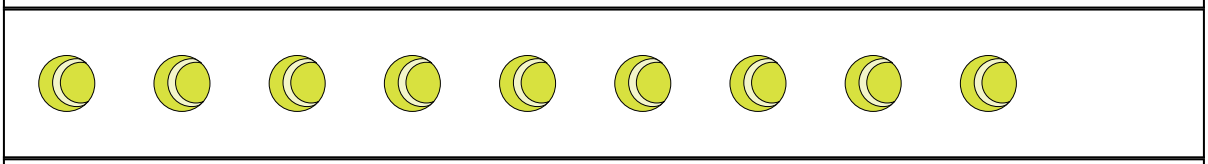

5) 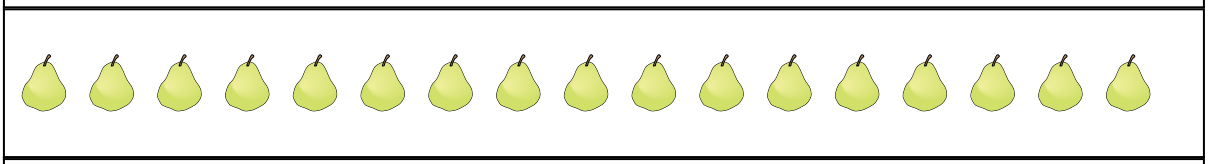

6) 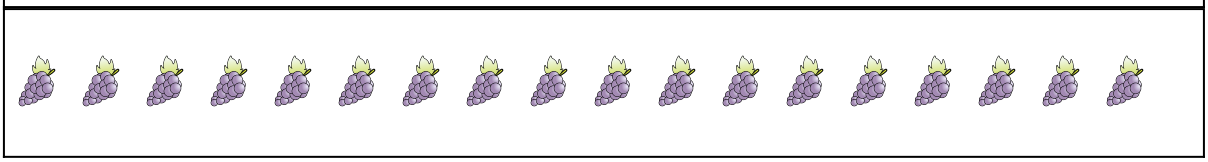

7) 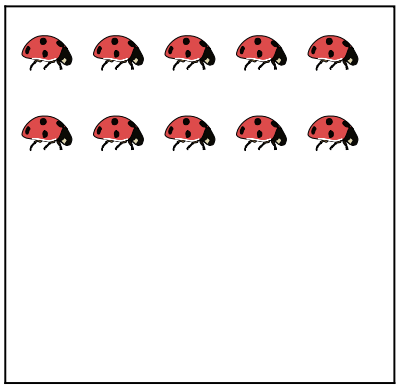

8) 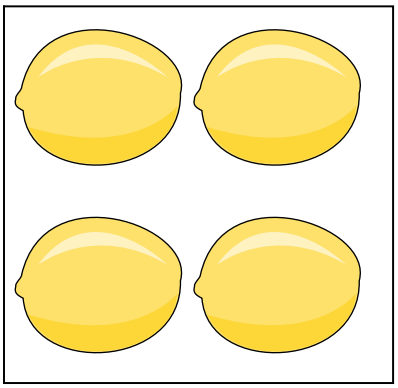

9) 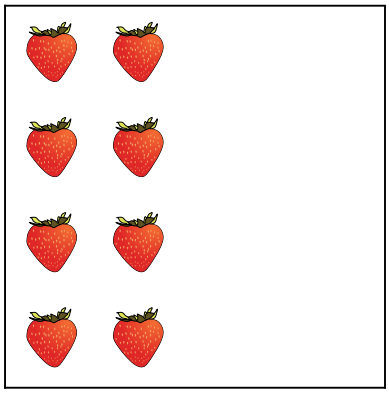

10) 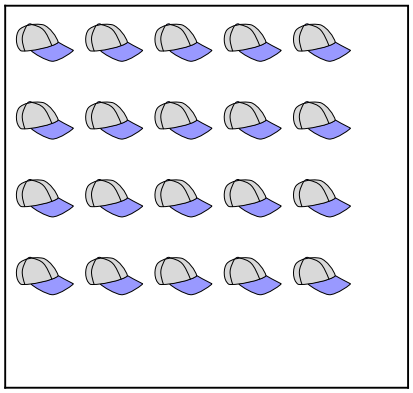

Answers

1. 16
2. 16
3. 14
4. 9
5. 17
6. 18
7. 10
8. 4
9. 8
10. 20

1-10	90	80	70	60	50	40	30	20	10	0

Counting Objects

Name:

Count the amount of each of the different objects.

1) 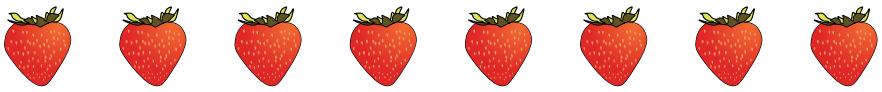

2) 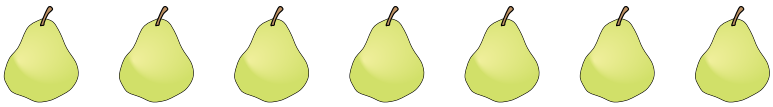

3) 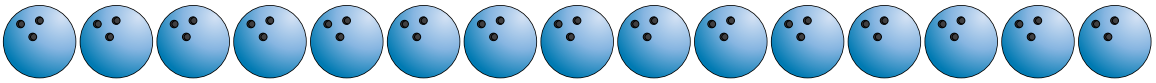

4) 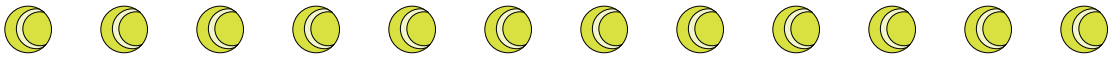

5) 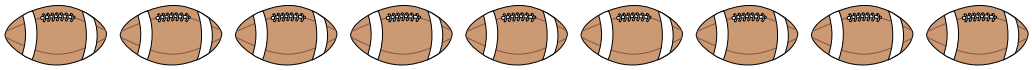

6) 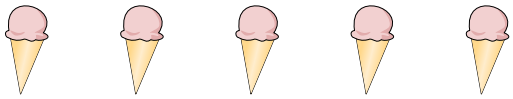

7) 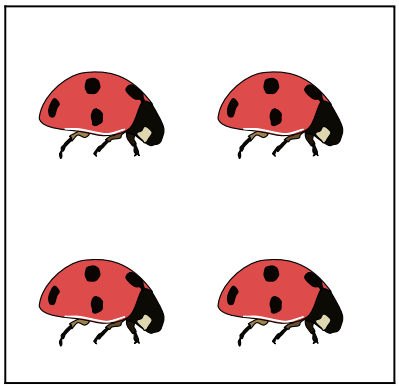

8) 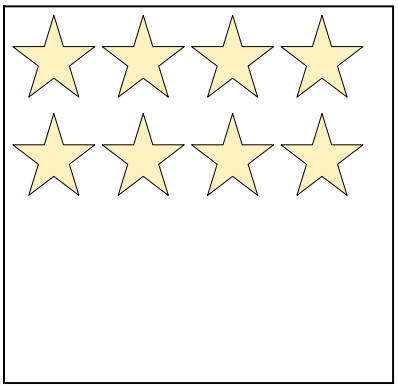

9) 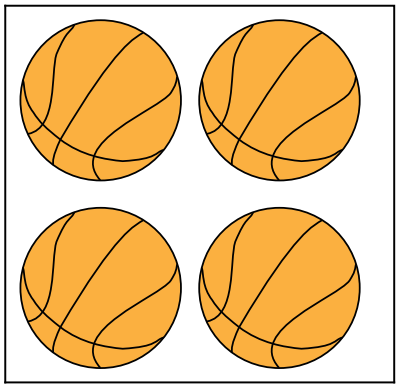

10) 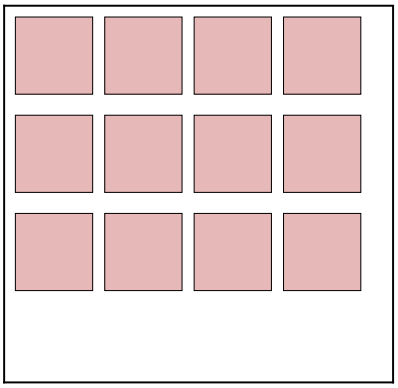

Answers

1. _____
2. _____
3. _____
4. _____
5. _____
6. _____
7. _____
8. _____
9. _____
10. _____

1-10	90	80	70	60	50	40	30	20	10	0

Counting Objects

Name: **Answer Key**

Count the amount of each of the different objects.

1) 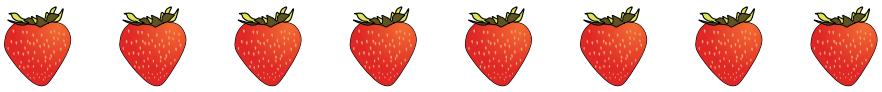

2) 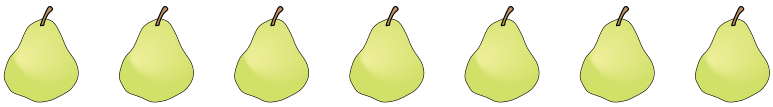

3) 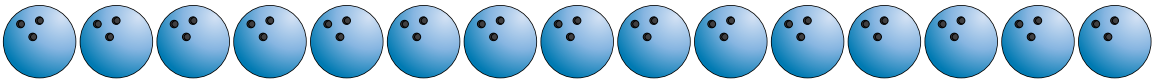

4) 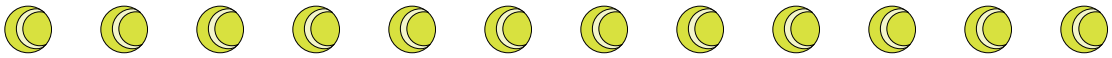

5) 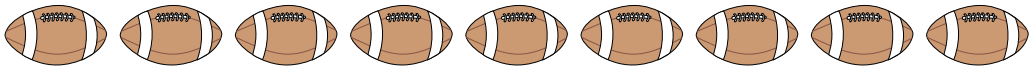

6) 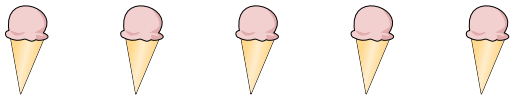

7) 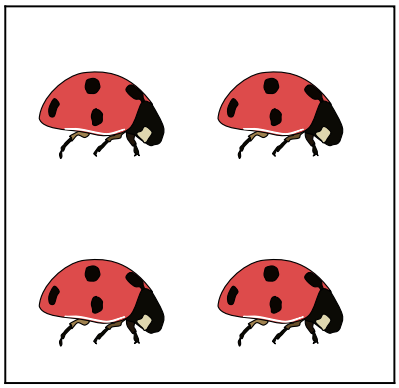

8) 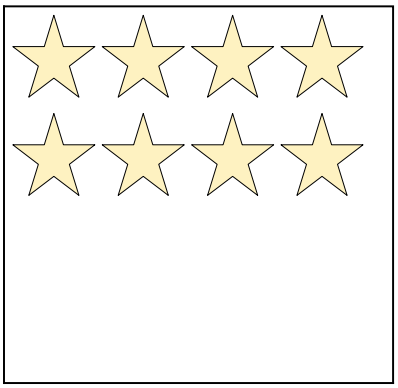

9) 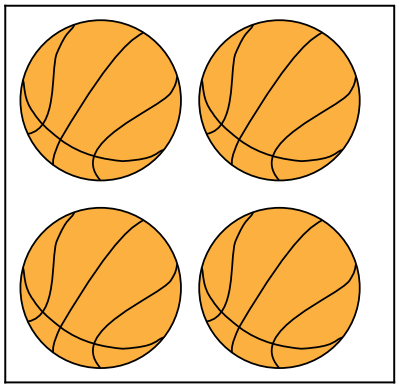

10) 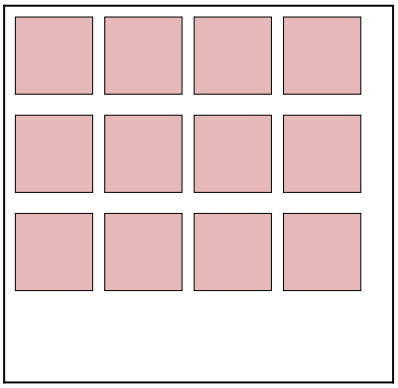

Answers

1. 8
2. 7
3. 15
4. 12
5. 9
6. 5
7. 4
8. 8
9. 4
10. 12

1-10	90	80	70	60	50	40	30	20	10	0

Counting Objects

Name:

Count the amount of each of the different objects.

1) 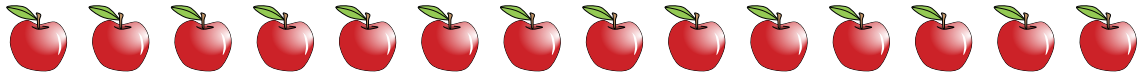

2) 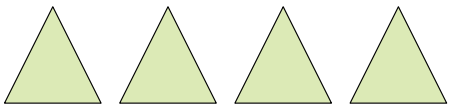

3) 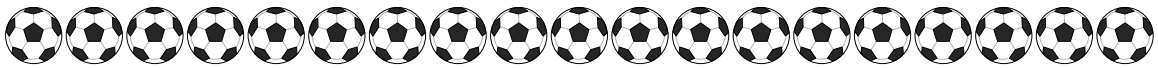

4) 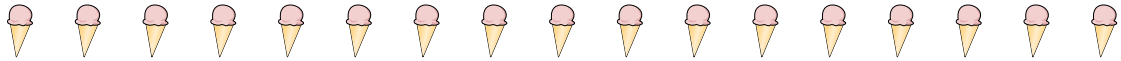

5) 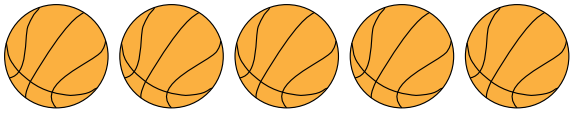

6) 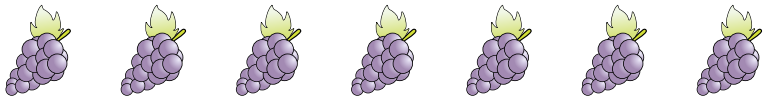

7) 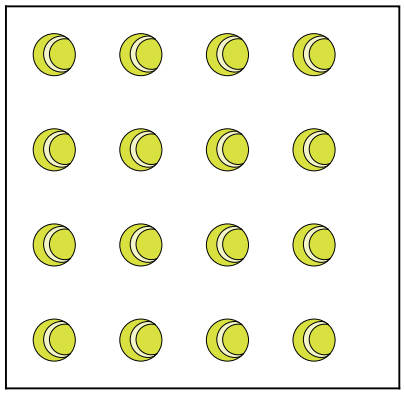

8) 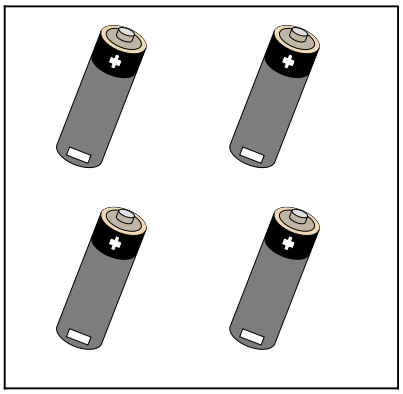

9) 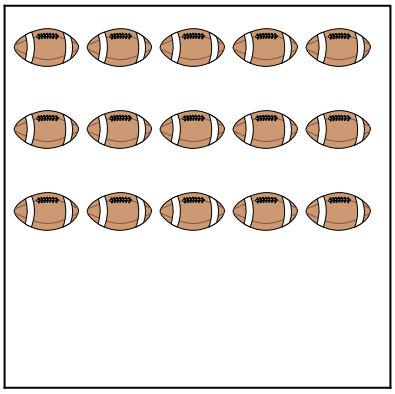

10) 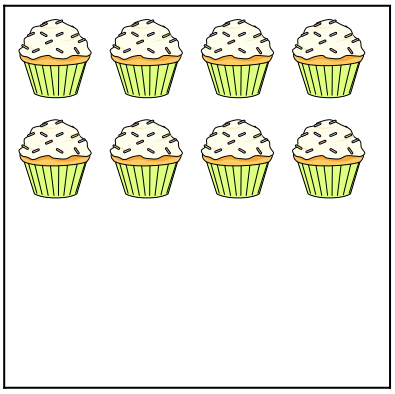

Answers

1. _____
2. _____
3. _____
4. _____
5. _____
6. _____
7. _____
8. _____
9. _____
10. _____

1-10	90	80	70	60	50	40	30	20	10	0

Counting Objects

Name: **Answer Key**

Count the amount of each of the different objects.

1) 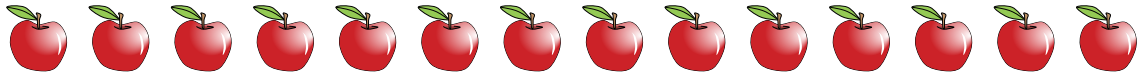

2) 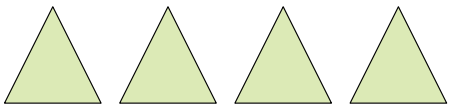

3) 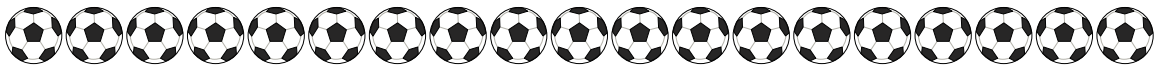

4) 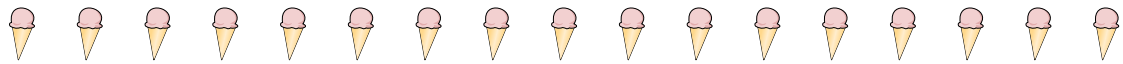

5) 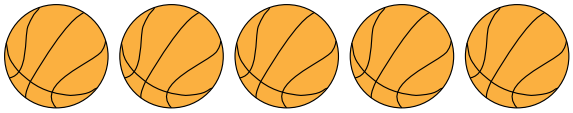

6) 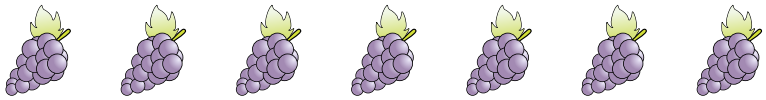

7) 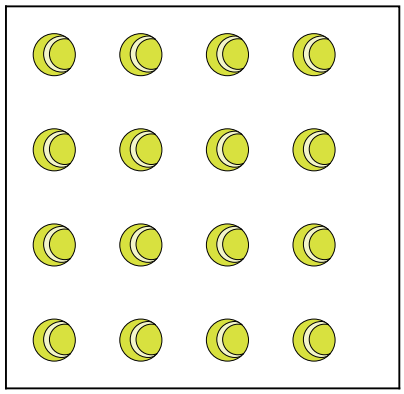

8) 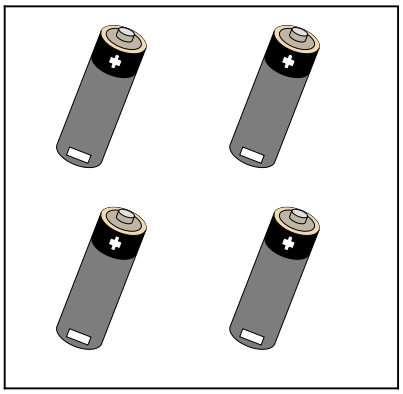

9) 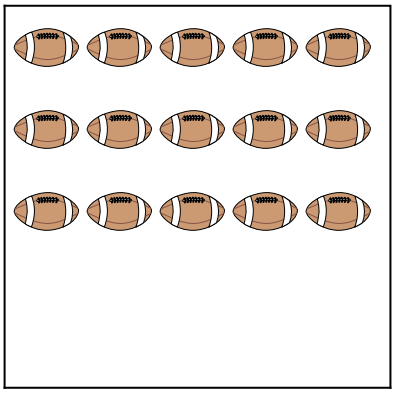

10) 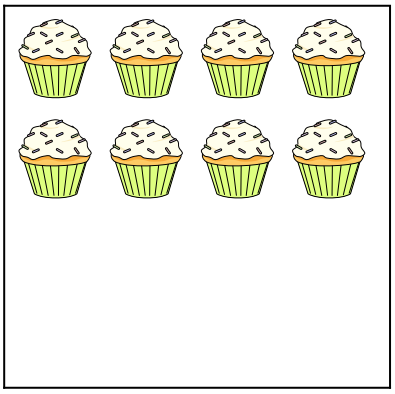

Answers

1. 14
2. 4
3. 19
4. 17
5. 5
6. 7
7. 16
8. 4
9. 15
10. 8

1-10	90	80	70	60	50	40	30	20	10	0

Counting Objects

Name:

Count the amount of each of the different objects.

1) 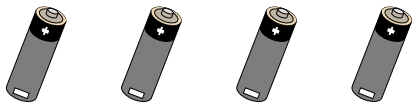

2) 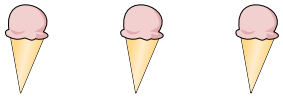

3) 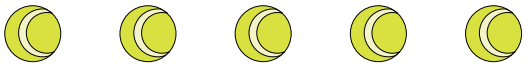

4) 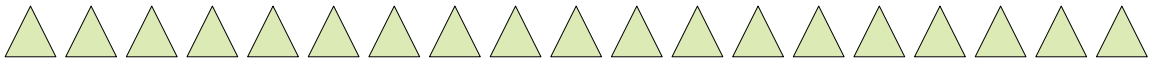

5) 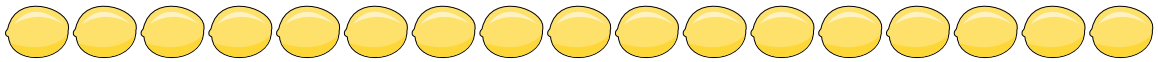

6) 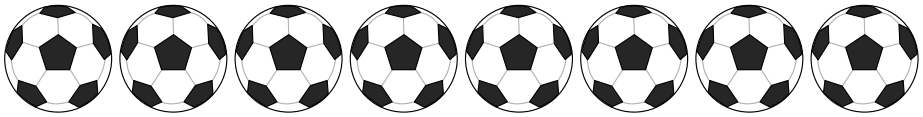

7) 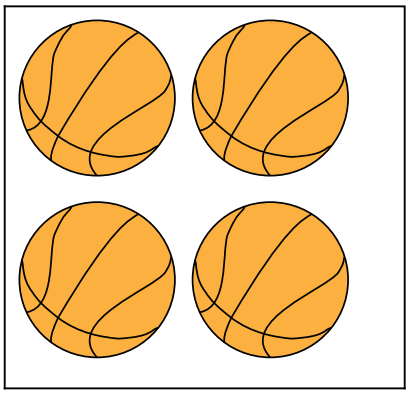

8) 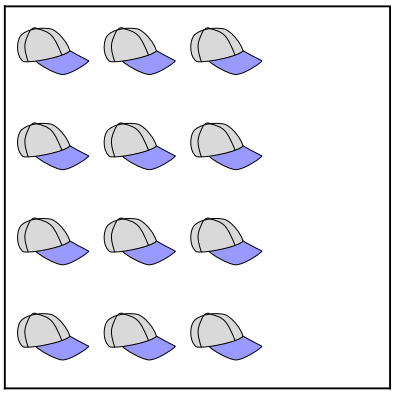

9) 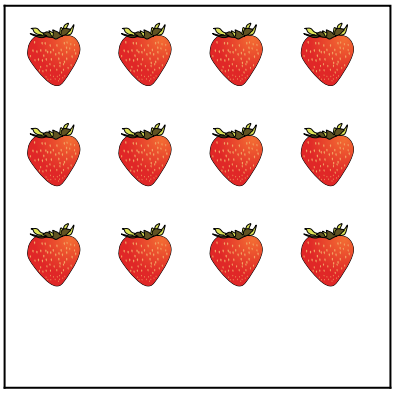

10) 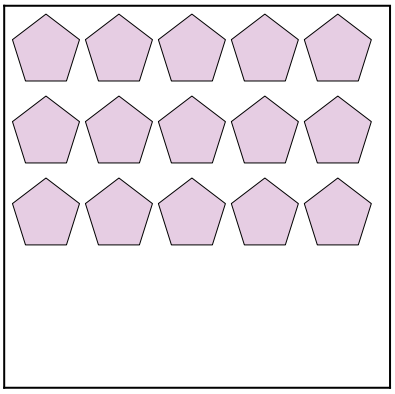

Answers

1. _____
2. _____
3. _____
4. _____
5. _____
6. _____
7. _____
8. _____
9. _____
10. _____

1-10	90	80	70	60	50	40	30	20	10	0

Counting Objects

Name: **Answer Key**

Count the amount of each of the different objects.

1) 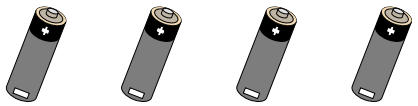

2) 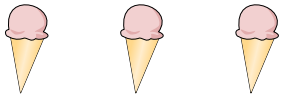

3) 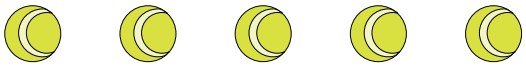

4) 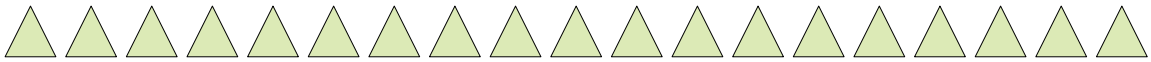

5) 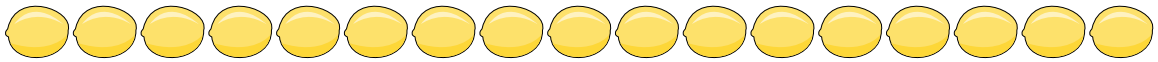

6) 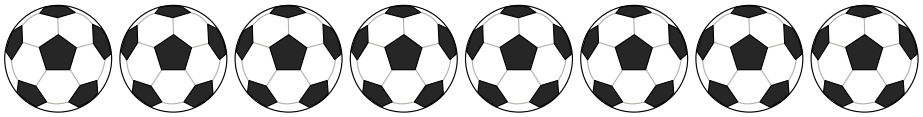

7) 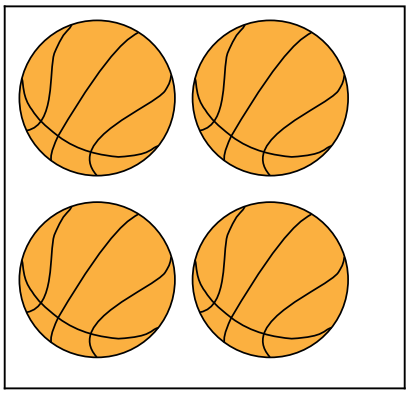

8) 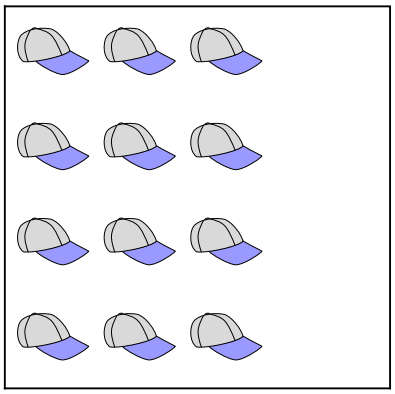

9) 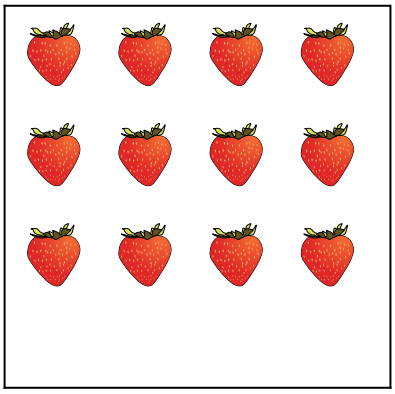

10) 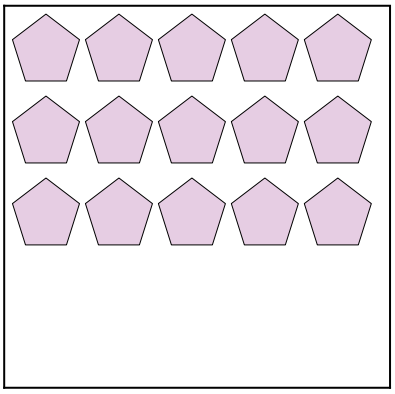

Answers

1. 4
2. 3
3. 5
4. 19
5. 17
6. 8
7. 4
8. 12
9. 12
10. 15

1-10	90	80	70	60	50	40	30	20	10	0

Counting Objects

Name:

Count the amount of each of the different objects.

1) 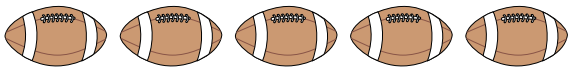

2) 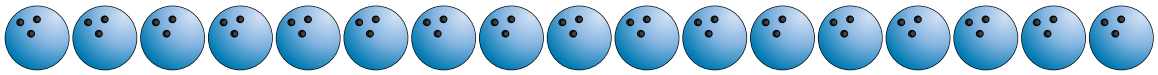

3) 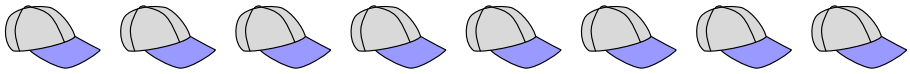

4) 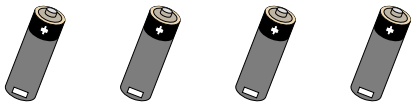

5) 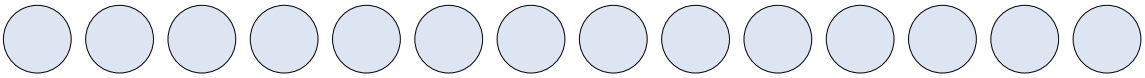

6) 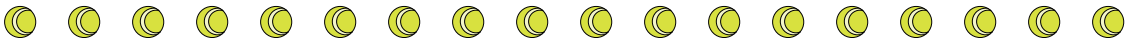

7) 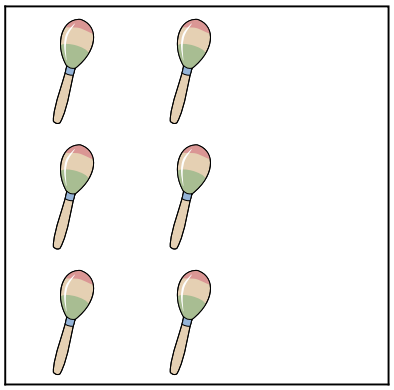

8) 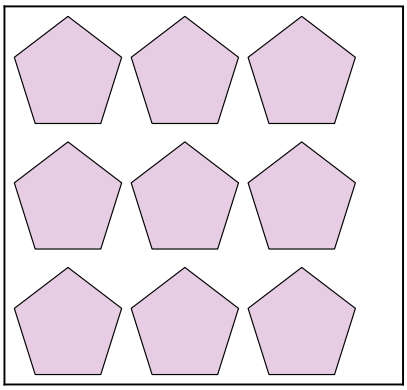

9) 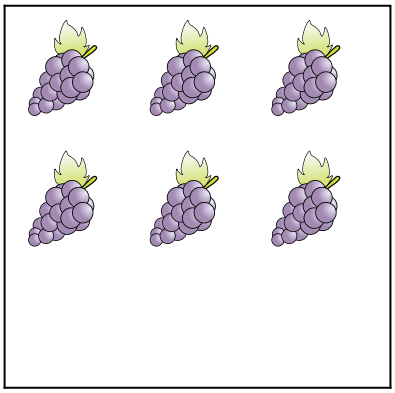

10) 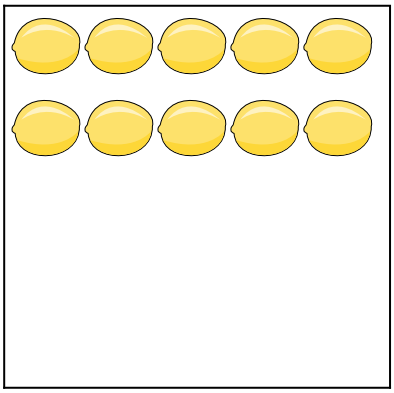

Answers

1. _____
2. _____
3. _____
4. _____
5. _____
6. _____
7. _____
8. _____
9. _____
10. _____

1-10	90	80	70	60	50	40	30	20	10	0

Counting Objects

Name: **Answer Key**

Count the amount of each of the different objects.

1) 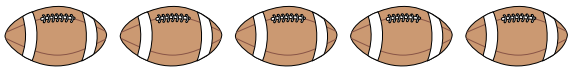

2) 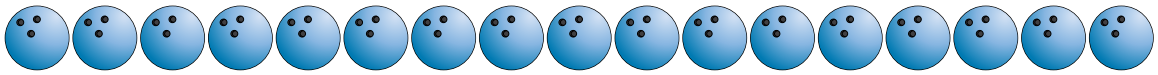

3) 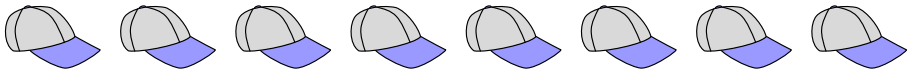

4) 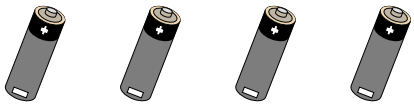

5) 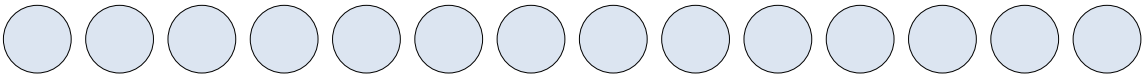

6) 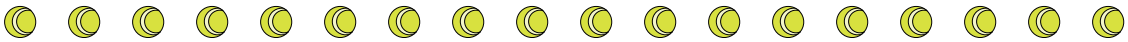

7) 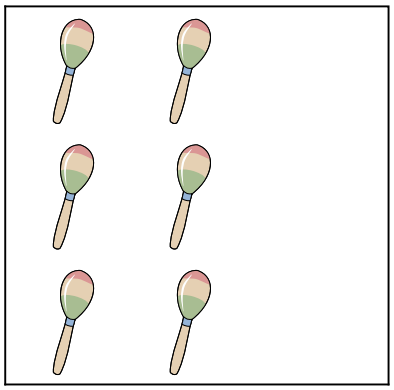

8) 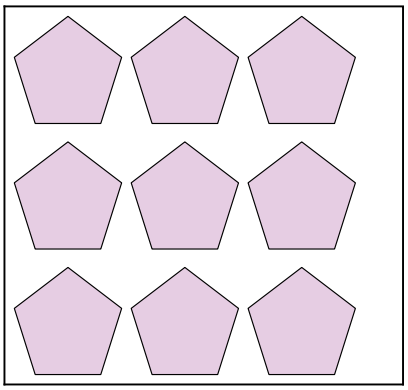

9) 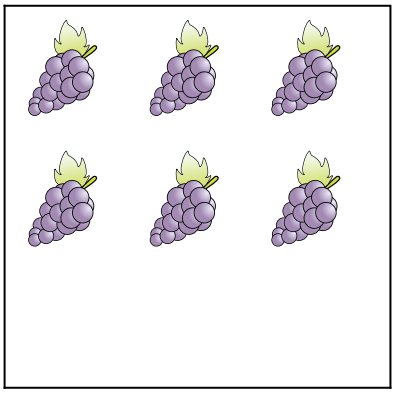

10) 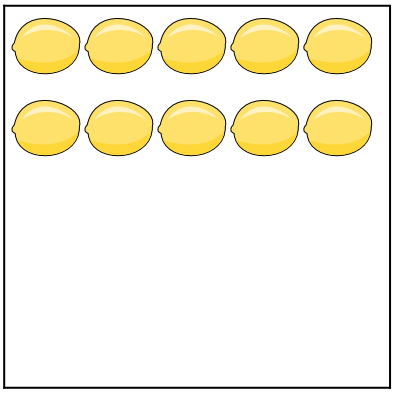

Answers

1. 5
2. 17
3. 8
4. 4
5. 14
6. 18
7. 6
8. 9
9. 6
10. 10

1-10	90	80	70	60	50	40	30	20	10	0

Counting Objects

Name:

Count the amount of each of the different objects.

1) 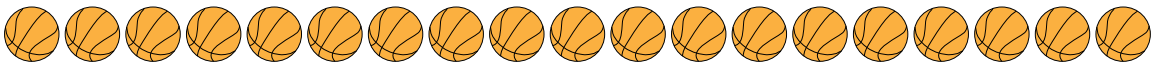

2) 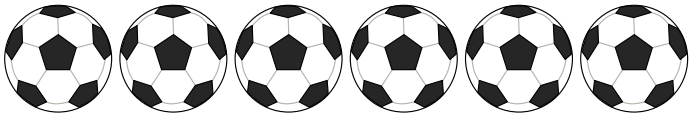

3) 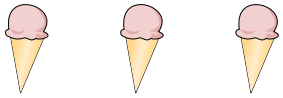

4) 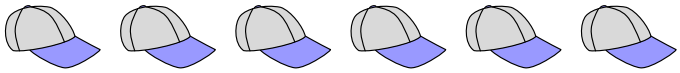

5) 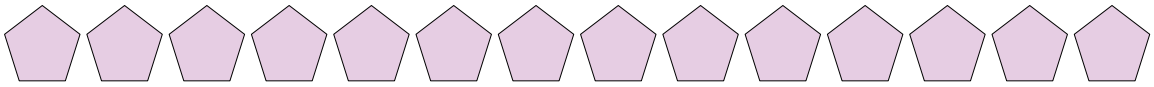

6) 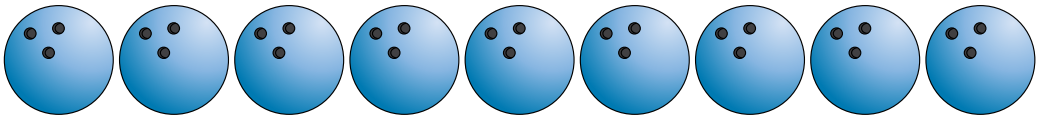

7) 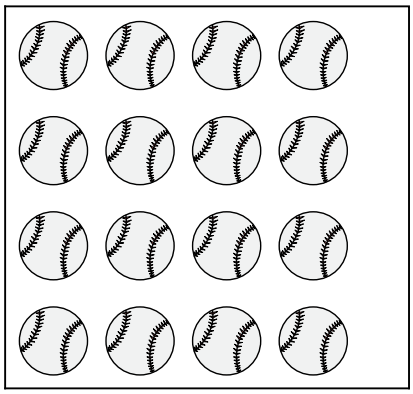

8) 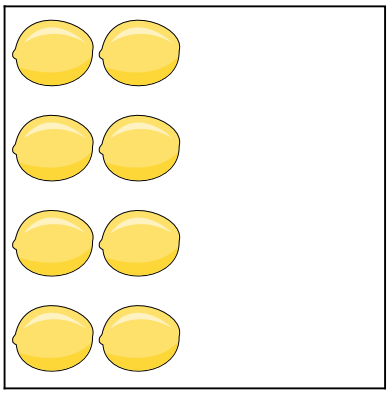

9) 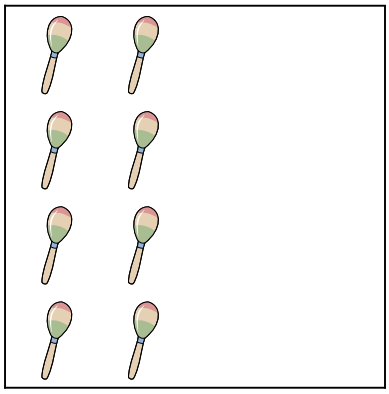

10) 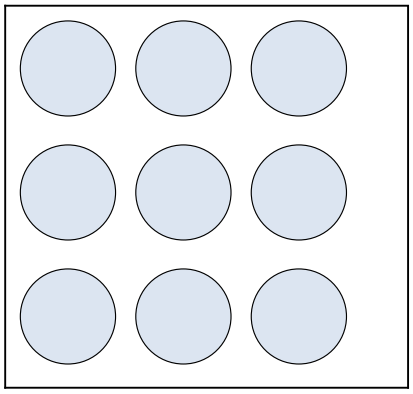

Answers

1. _____
2. _____
3. _____
4. _____
5. _____
6. _____
7. _____
8. _____
9. _____
10. _____

1-10	90	80	70	60	50	40	30	20	10	0

Counting Objects

Name: **Answer Key**

Count the amount of each of the different objects.

1) 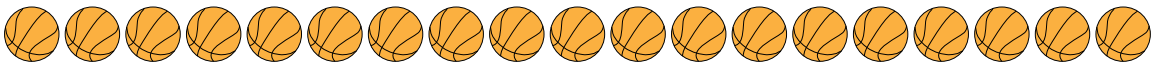

2) 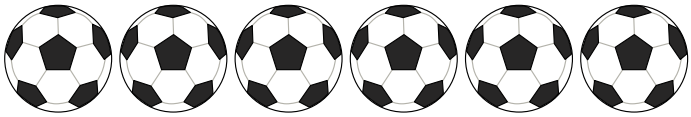

3) 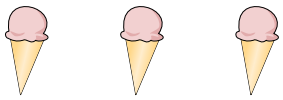

4) 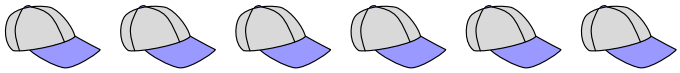

5) 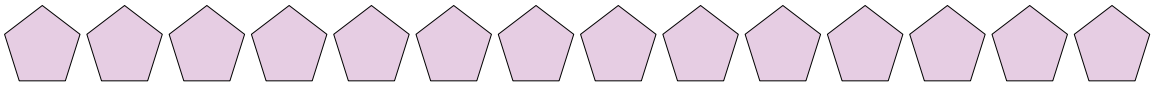

6) 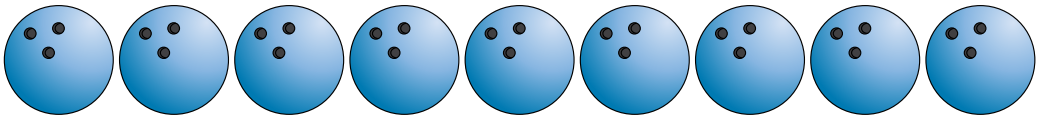

7) 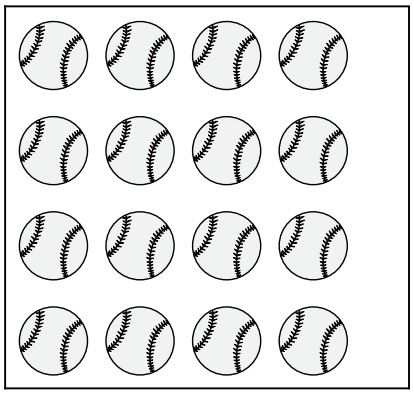

8) 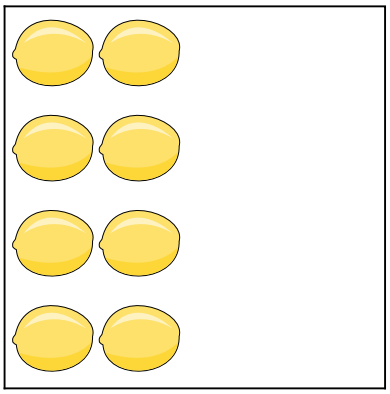

9) 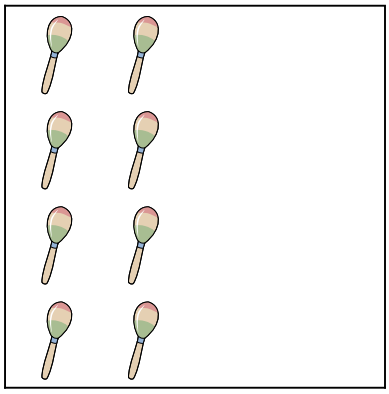

10) 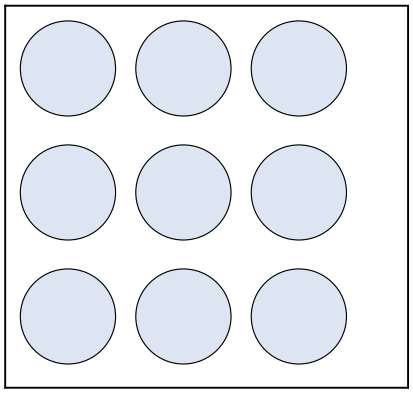

Answers

1. 19
2. 6
3. 3
4. 6
5. 14
6. 9
7. 16
8. 8
9. 8
10. 9

1-10	90	80	70	60	50	40	30	20	10	0

Counting Objects

Name:

Count the amount of each of the different objects.

1) 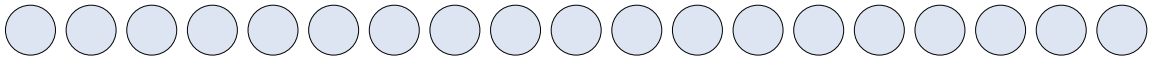

2) 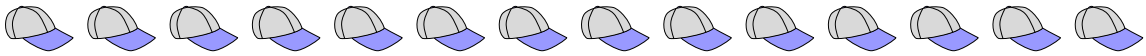

3) 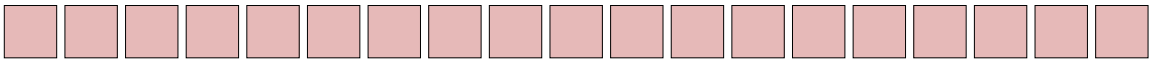

4) 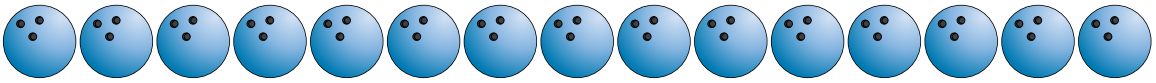

5) 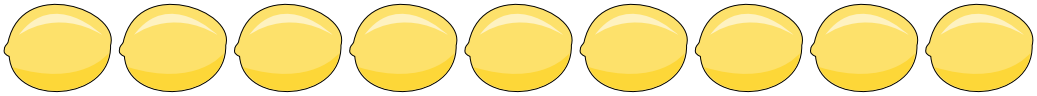

6) 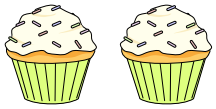

7) 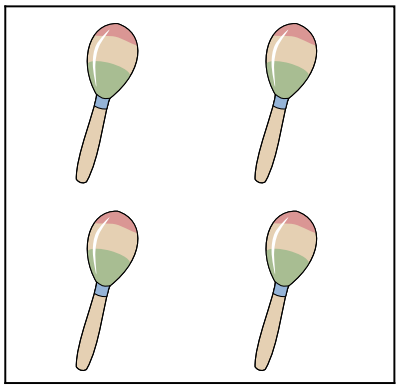

8) 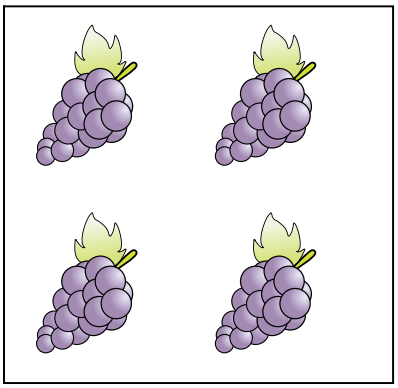

9) 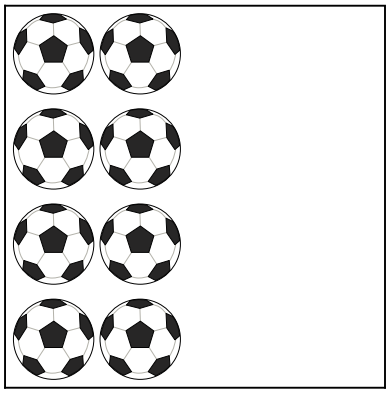

10) 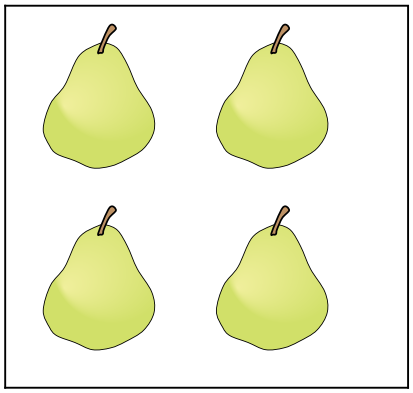

Answers

1. _____
2. _____
3. _____
4. _____
5. _____
6. _____
7. _____
8. _____
9. _____
10. _____

1-10	90	80	70	60	50	40	30	20	10	0

Counting Objects

Name: **Answer Key**

Count the amount of each of the different objects.

1) 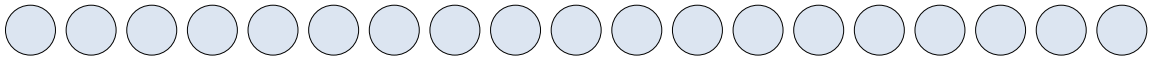

2) 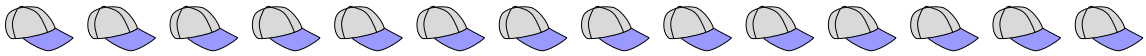

3) 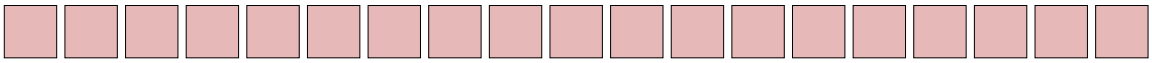

4) 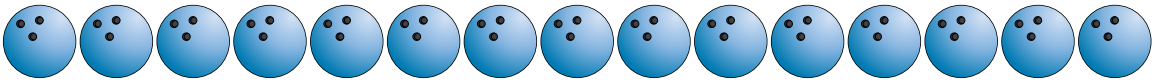

5) 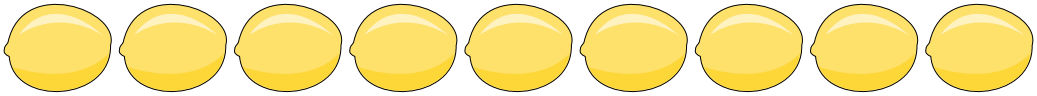

6) 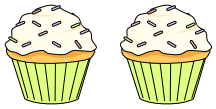

7) 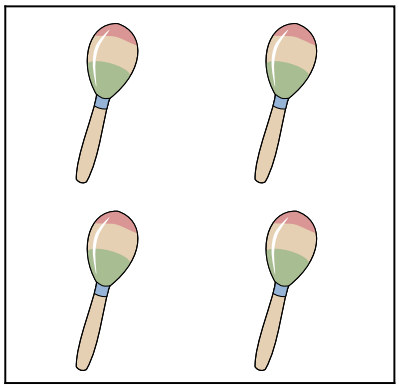

8) 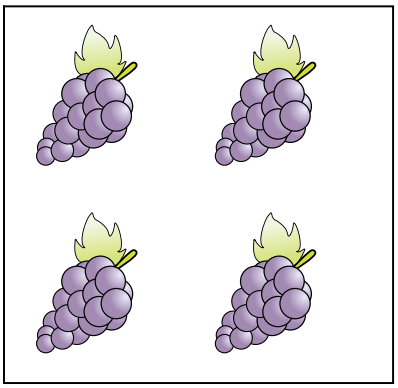

9) 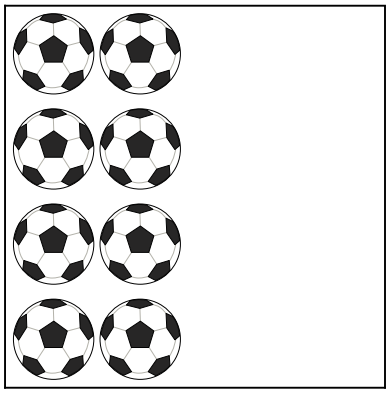

10) 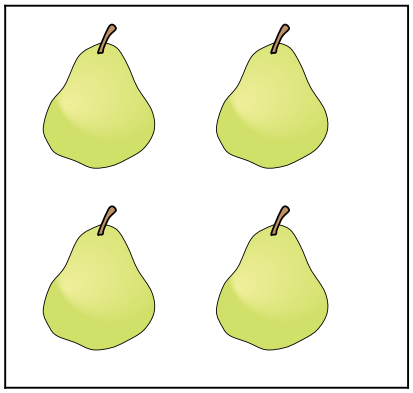

Answers

1. 19
2. 14
3. 19
4. 15
5. 9
6. 2
7. 4
8. 4
9. 8
10. 4

1-10	90	80	70	60	50	40	30	20	10	0

Counting Objects

Name:

Count the amount of each of the different objects.

1) 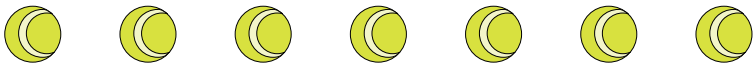

2) 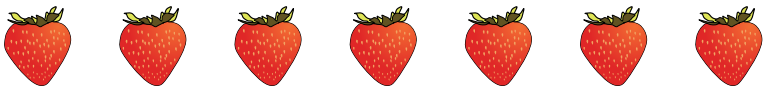

3) 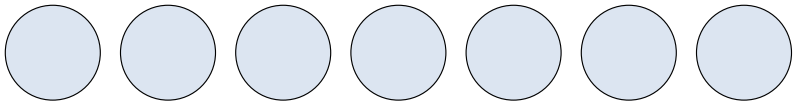

4) 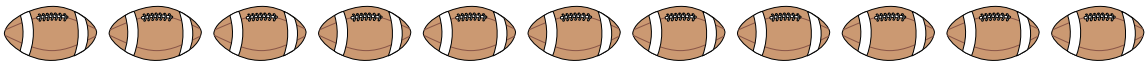

5) 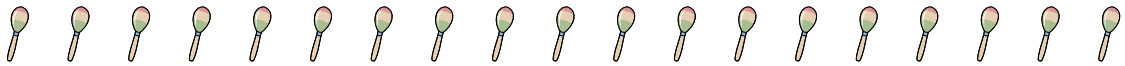

6) 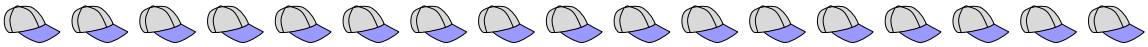

7) 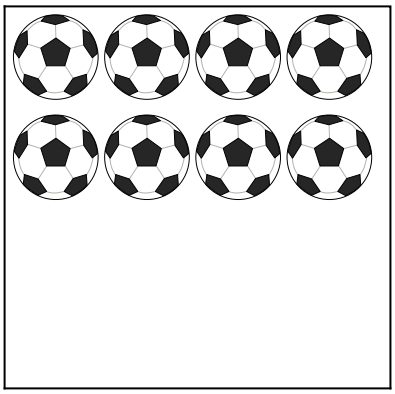

8) 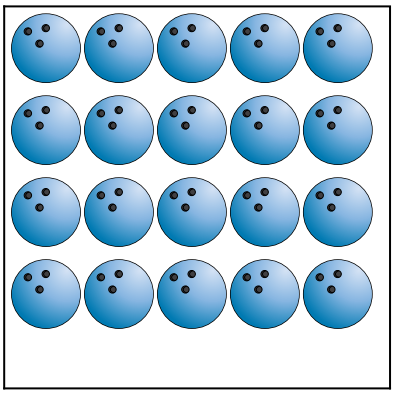

9) 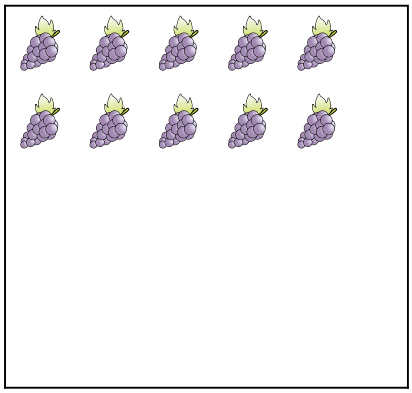

10) 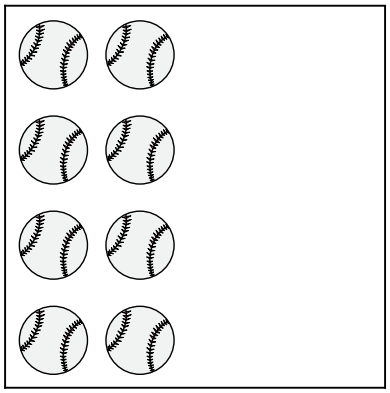

Answers

1. _____
2. _____
3. _____
4. _____
5. _____
6. _____
7. _____
8. _____
9. _____
10. _____

1-10	90	80	70	60	50	40	30	20	10	0

Counting Objects

Name: **Answer Key**

Count the amount of each of the different objects.

1) 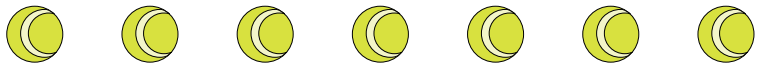

2) 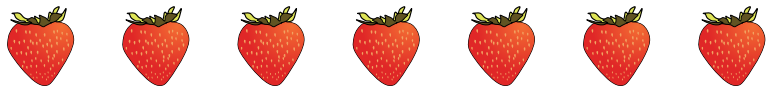

3) 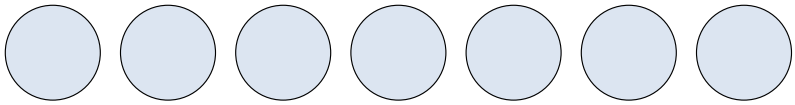

4) 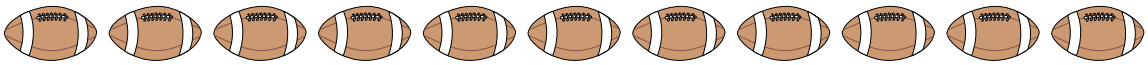

5) 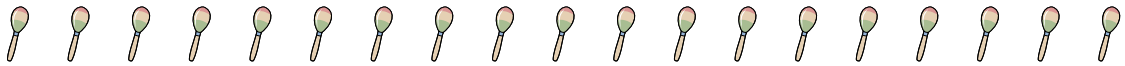

6) 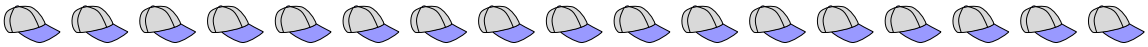

7) 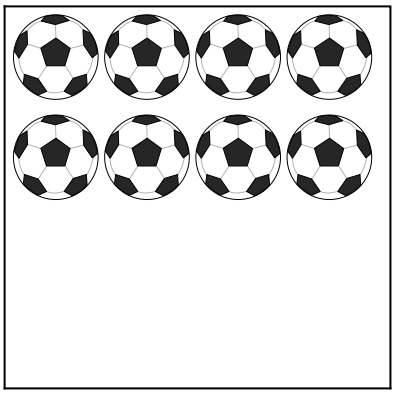

8) 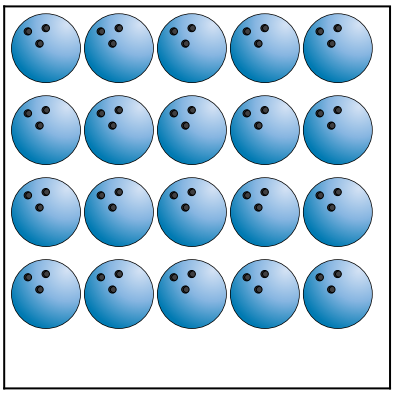

9) 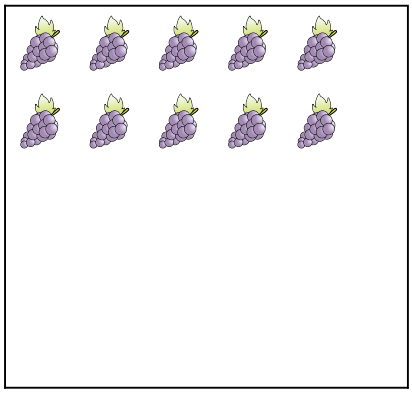

10) 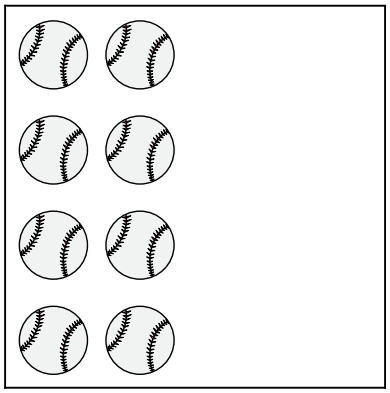

Answers

1. 7
2. 7
3. 7
4. 11
5. 19
6. 17
7. 8
8. 20
9. 10
10. 8

1-10	90	80	70	60	50	40	30	20	10	0