Counting Objects

Name:

Count the amount of each of the different objects.

1) 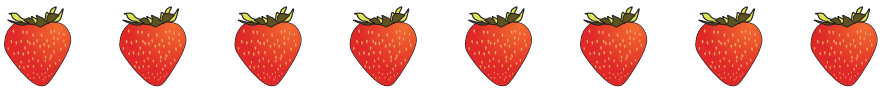

2) 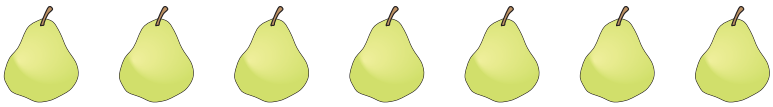

3) 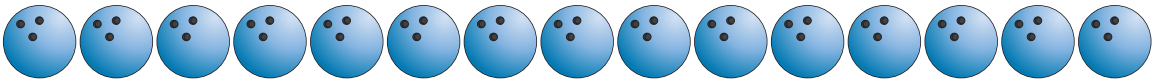

4) 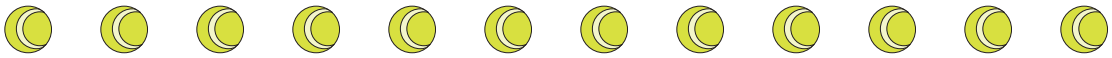

5) 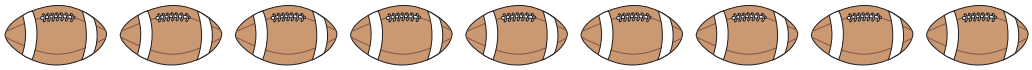

6) 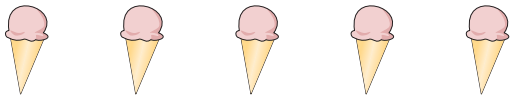

7) 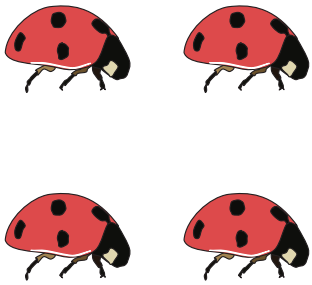

8) 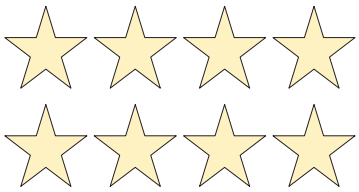

9) 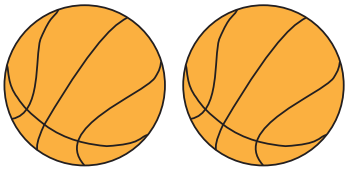

10) 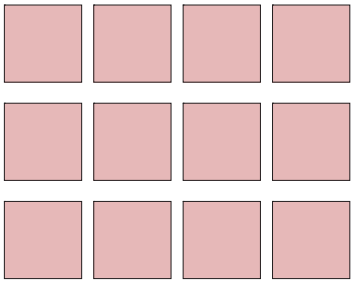

Answers

1. _____
2. _____
3. _____
4. _____
5. _____
6. _____
7. _____
8. _____
9. _____
10. _____

1-10	90	80	70	60	50	40	30	20	10	0

Counting Objects

Name: **Answer Key**

Count the amount of each of the different objects.

1) 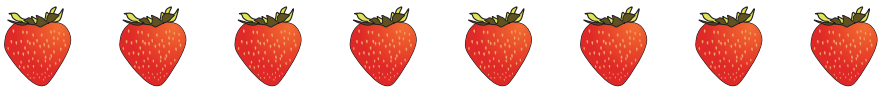

2) 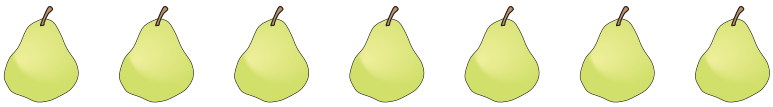

3) 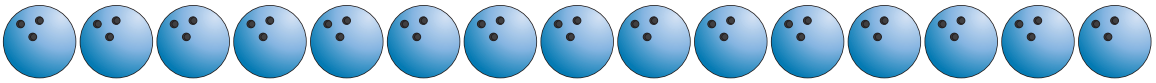

4) 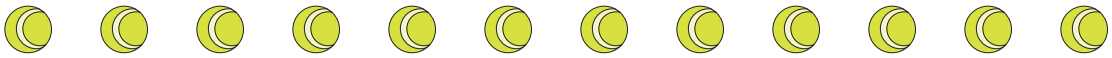

5) 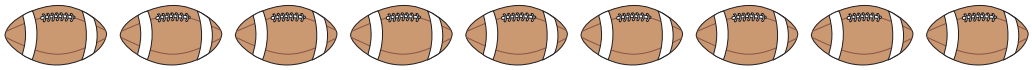

6) 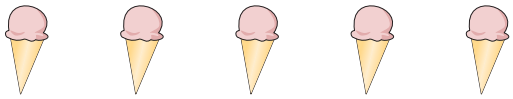

7) 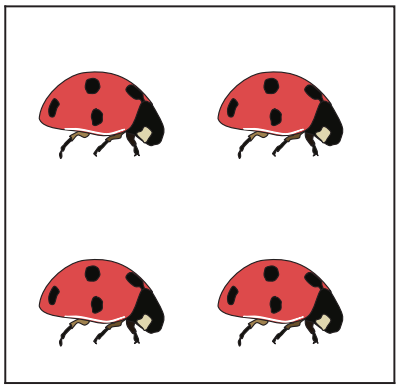

8) 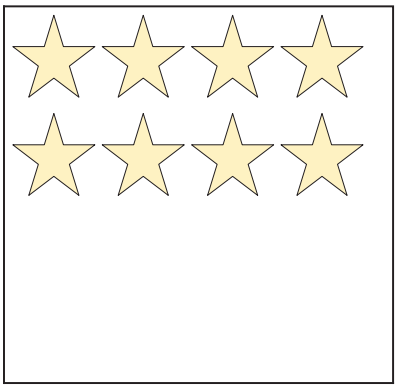

9) 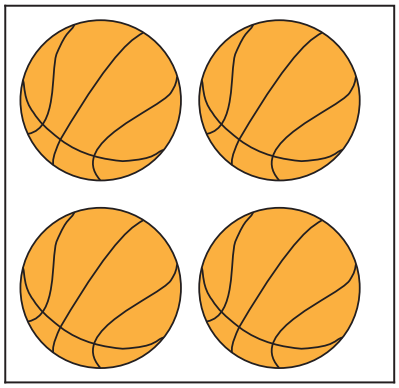

10) 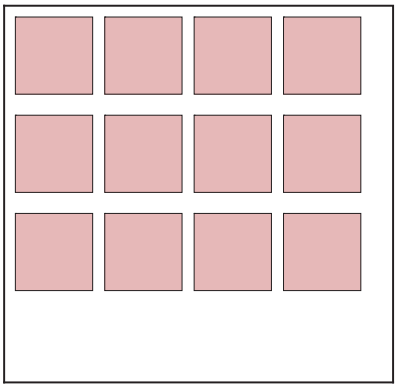

Answers

1. 8
2. 7
3. 15
4. 12
5. 9
6. 5
7. 4
8. 8
9. 4
10. 12

1-10	90	80	70	60	50	40	30	20	10	0