Counting Objects

Name:

Count the amount of each of the different objects.

1) 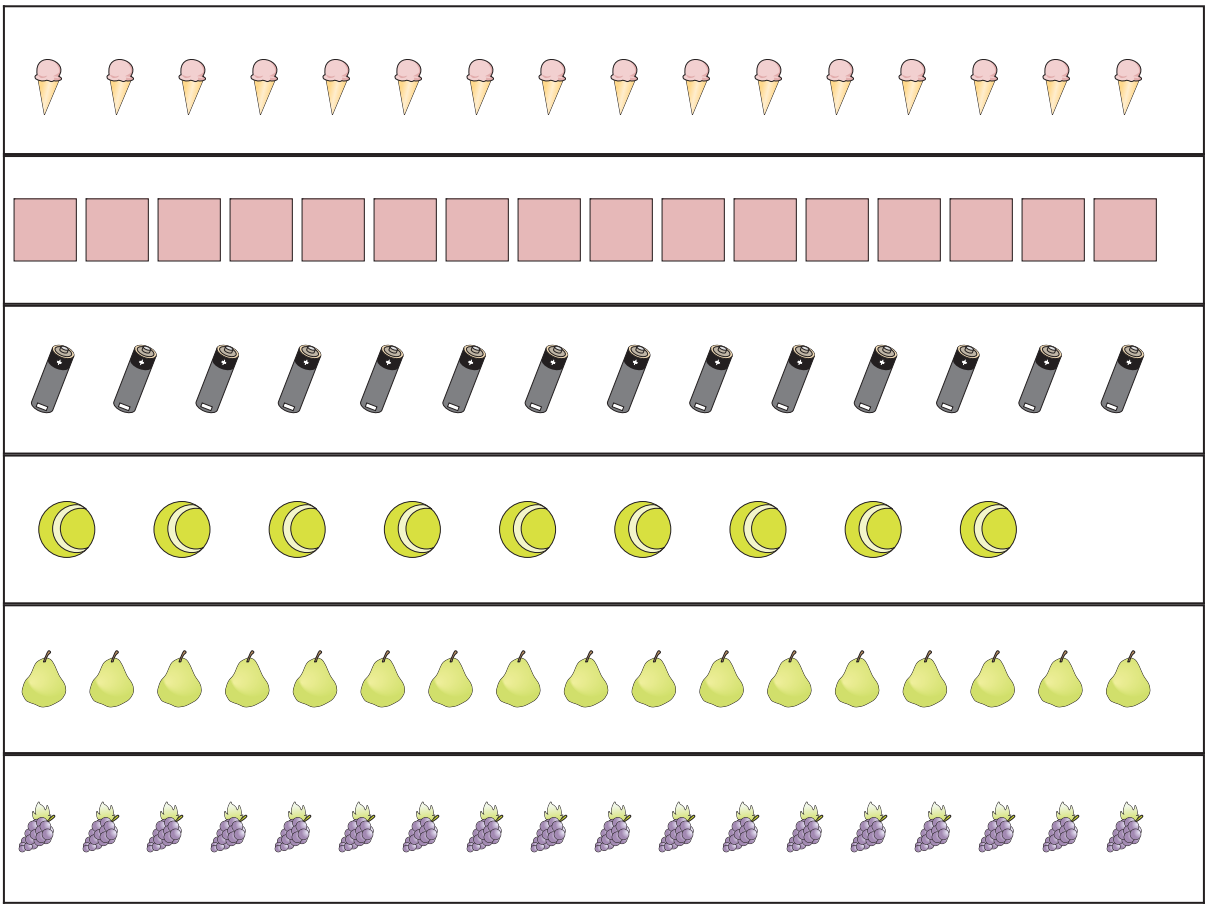

2)

3)

4)

5)

6)

7) 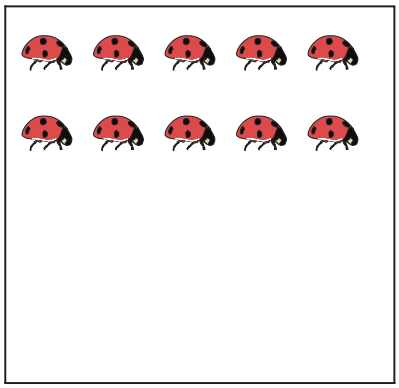

8) 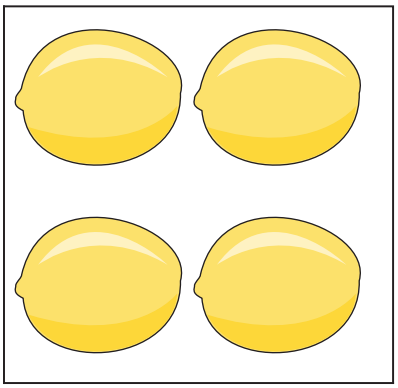

9) 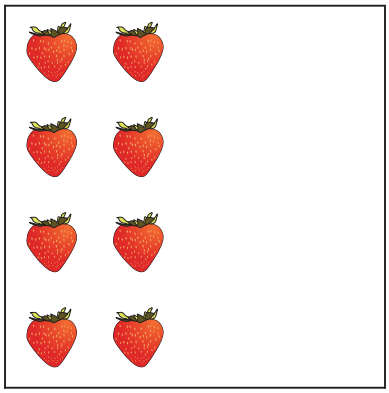

10) 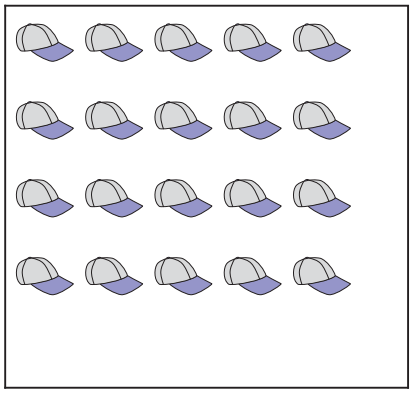

Answers

1. _____
2. _____
3. _____
4. _____
5. _____
6. _____
7. _____
8. _____
9. _____
10. _____

1-10	90	80	70	60	50	40	30	20	10	0

Counting Objects

Name: **Answer Key**

Count the amount of each of the different objects.

1) 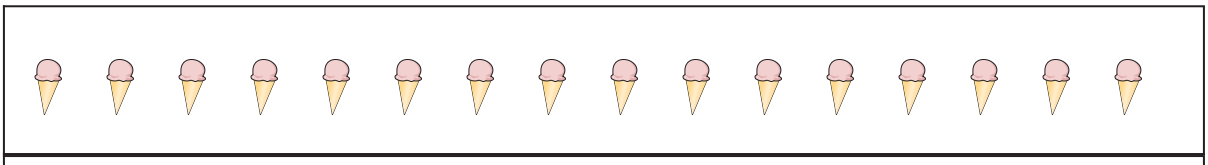

2) 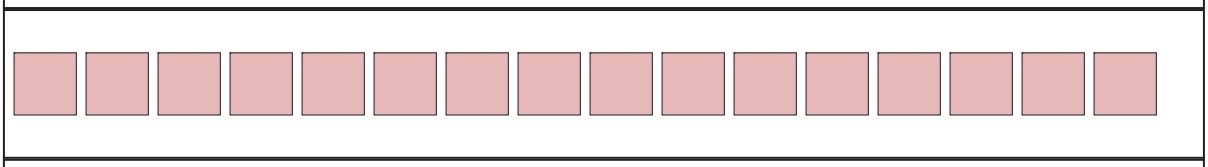

3) 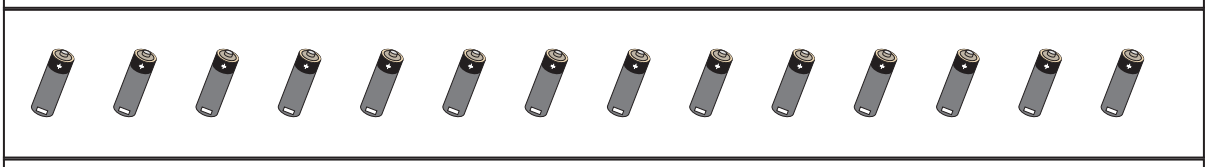

4) 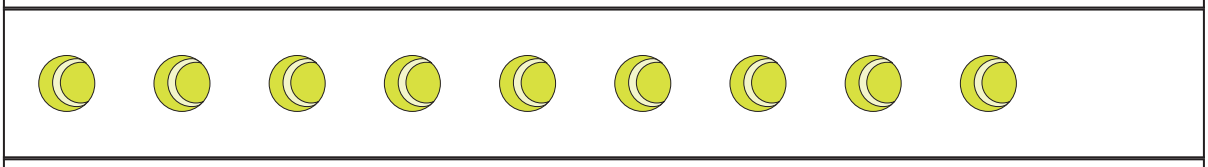

5) 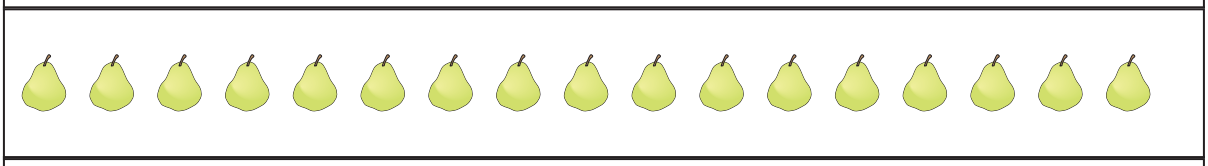

6) 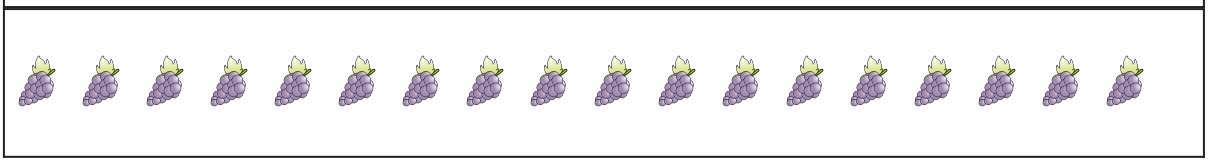

7) 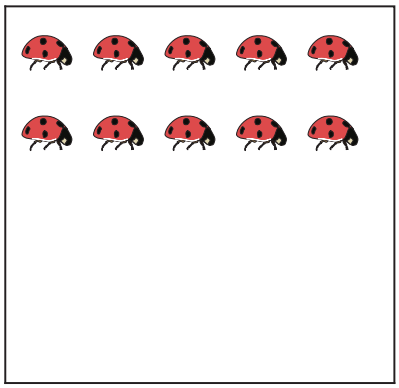

8) 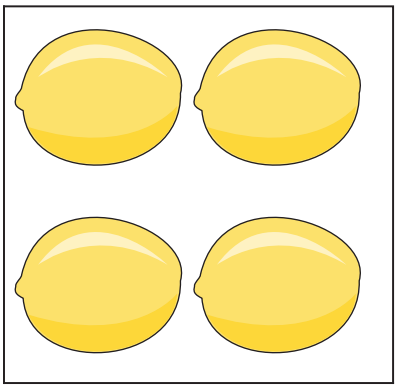

9) 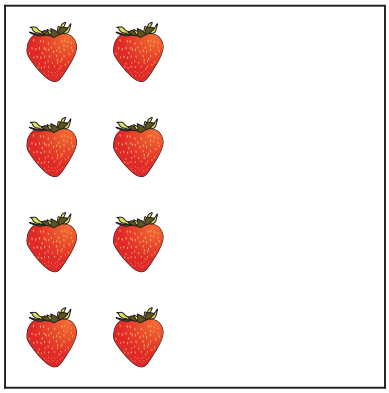

10) 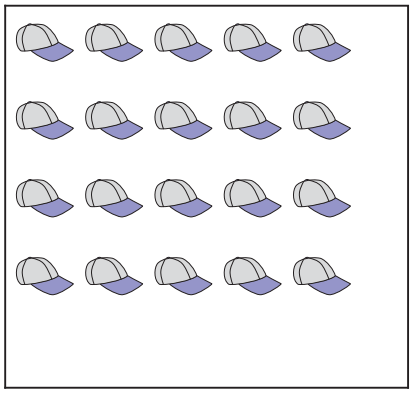

Answers

1. 16
2. 16
3. 14
4. 9
5. 17
6. 18
7. 10
8. 4
9. 8
10. 20

1-10	90	80	70	60	50	40	30	20	10	0