Finding Area

Name:

Find the area (in cm) of the rectangles shown.

1)

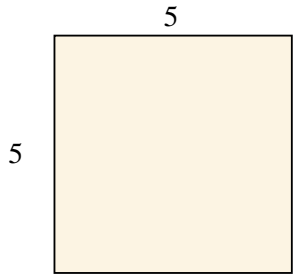

2)

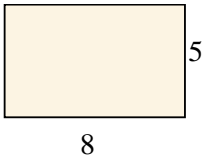

3)

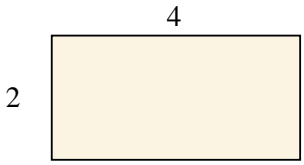

4)

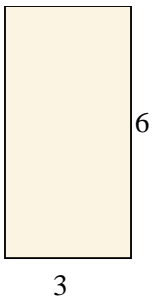

5)

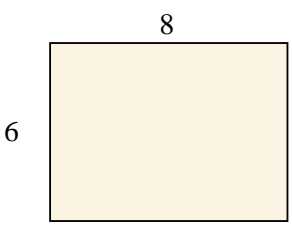

6)

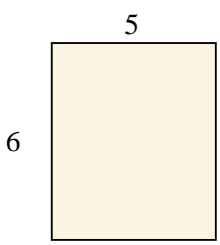

7)

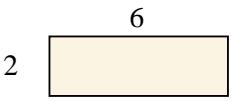

8)

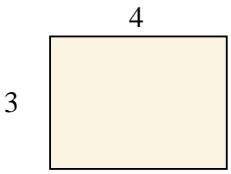

9)

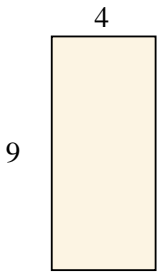

10)

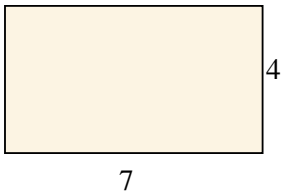

11)

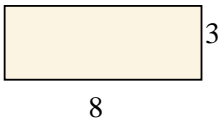

12)

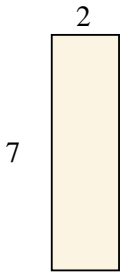

13)

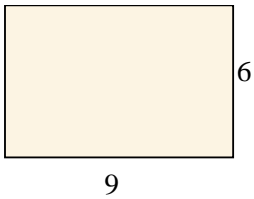

14)

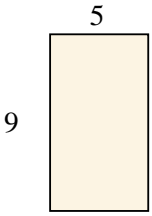

15)

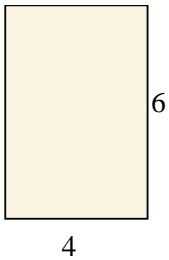

Answers

1. _____
2. _____
3. _____
4. _____
5. _____
6. _____
7. _____
8. _____
9. _____
10. _____
11. _____
12. _____
13. _____
14. _____
15. _____

1-10	93	87	80	73	67	60	53	47	40	33
11-15	27	20	13	7	0					

Finding Area

Name: **Answer Key**

Find the area (in cm) of the rectangles shown.

1) 5 × 5

2) 5 × 8

3) 4 × 2

4) 6 × 3

5) 8 × 6

6) 5 × 6

7) 6 × 2

8) 4 × 3

9) 4 × 9

10) 4 × 7

11) 3 × 8

12) 2 × 7

13) 6 × 9

14) 5 × 9

15) 6 × 4

Answers

1. 25 cm^2
2. 40 cm^2
3. 8 cm^2
4. 18 cm^2
5. 48 cm^2
6. 30 cm^2
7. 12 cm^2
8. 12 cm^2
9. 36 cm^2
10. 28 cm^2
11. 24 cm^2
12. 14 cm^2
13. 54 cm^2
14. 45 cm^2
15. 24 cm^2

1-10	93	87	80	73	67	60	53	47	40	33
11-15	27	20	13	7	0					