Finding Area

Name:

Find the area (in cm) of the rectangles shown.

1)

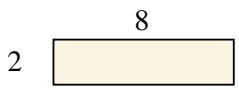

2)

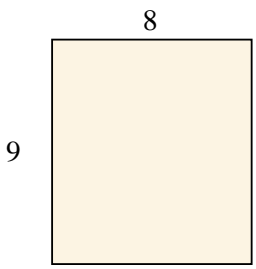

3)

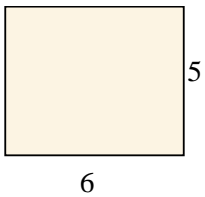

4)

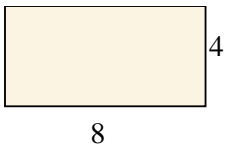

5)

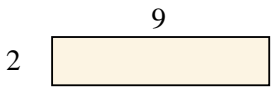

6)

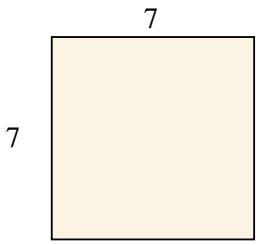

7)

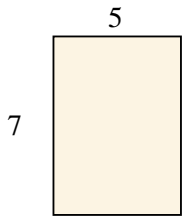

8)

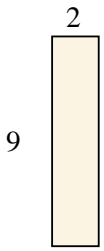

9)

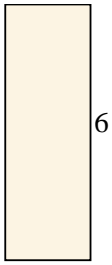

10)

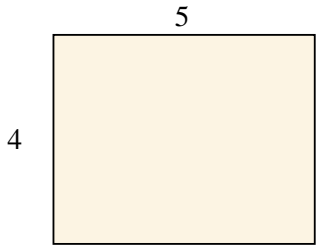

11)

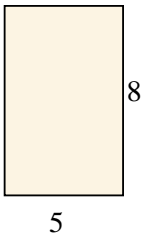

12)

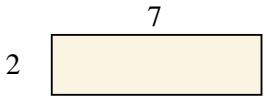

13)

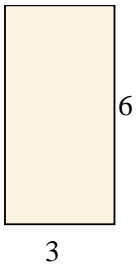

14)

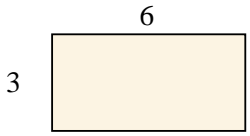

15)

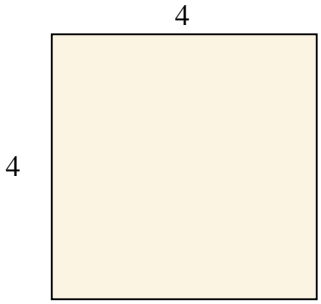

Answers

1. _____
2. _____
3. _____
4. _____
5. _____
6. _____
7. _____
8. _____
9. _____
10. _____
11. _____
12. _____
13. _____
14. _____
15. _____

1-10	93	87	80	73	67	60	53	47	40	33
11-15	27	20	13	7	0					

Finding Area

Name: **Answer Key**

Find the area (in cm) of the rectangles shown.

1) 8, 2

2) 8, 9

3) 5, 6

4) 4, 8

5) 9, 2

6) 7, 7

7) 5, 7

8) 2, 9

9) 6, 2

10) 5, 4

11) 8, 5

12) 7, 2

13) 6, 3

14) 6, 3

15) 4, 4

Answers

1. 16 cm^2
2. 72 cm^2
3. 30 cm^2
4. 32 cm^2
5. 18 cm^2
6. 49 cm^2
7. 35 cm^2
8. 18 cm^2
9. 12 cm^2
10. 20 cm^2
11. 40 cm^2
12. 14 cm^2
13. 18 cm^2
14. 18 cm^2
15. 16 cm^2

1-10	93	87	80	73	67	60	53	47	40	33
11-15	27	20	13	7	0					