Creating Clocks Name:

**Draw the hour and minute hand on the clock so it represents the time shown.**

**1)** 5:19

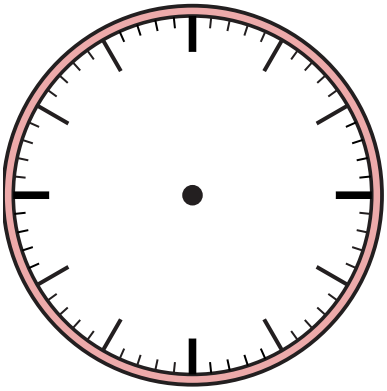

**2)** 3:48

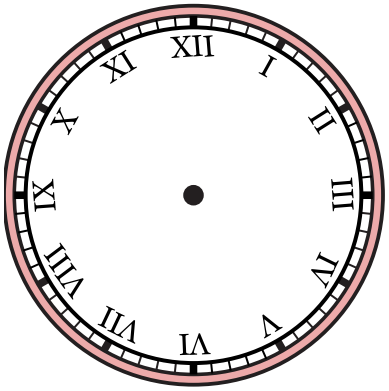


**3)**

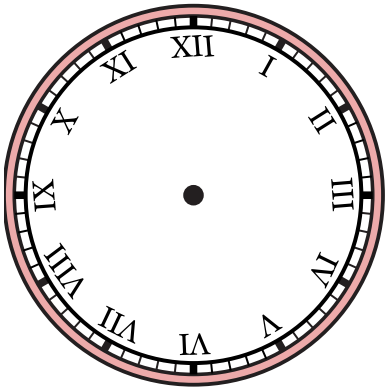

12:50

**4)** 9:51

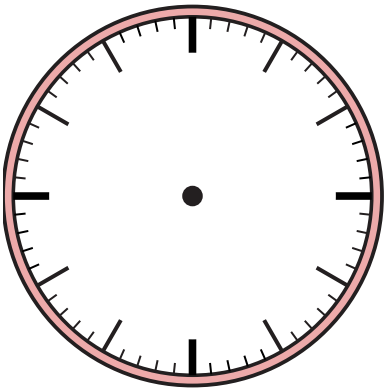

**5)** 2:03

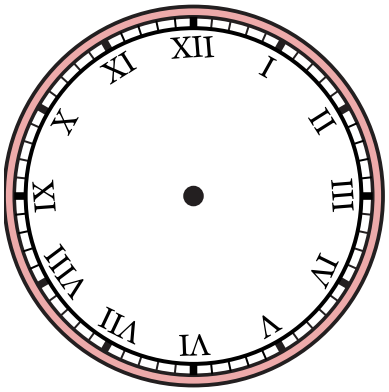


**6)** 1:43

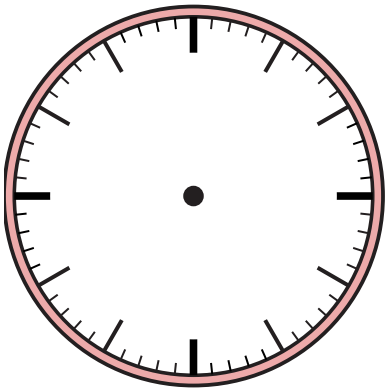

**7)**

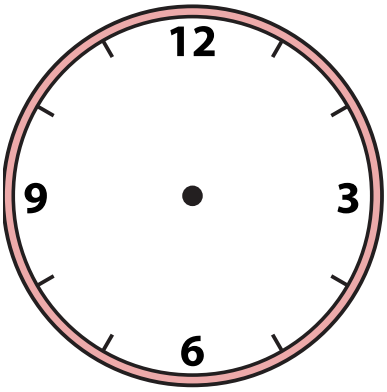

11:02

**8)**

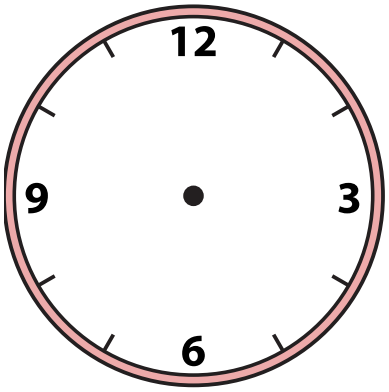

12:27

**9)** 7:08

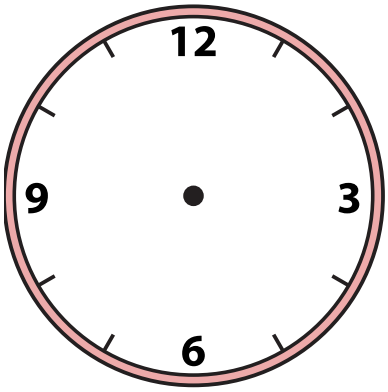

Creating Clocks Name: **Answer Key**

**Draw the hour and minute hand on the clock so it represents the time shown.**

**1)** 5:19

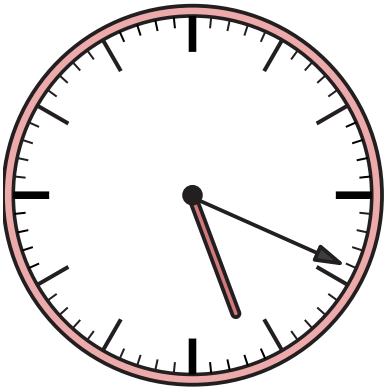

**2)** 3:48

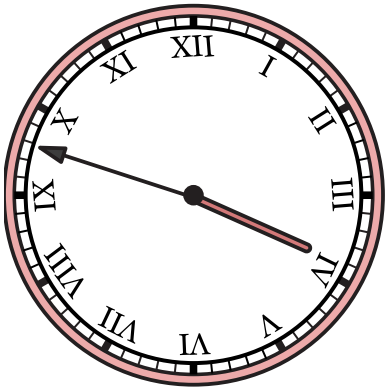


**3)**

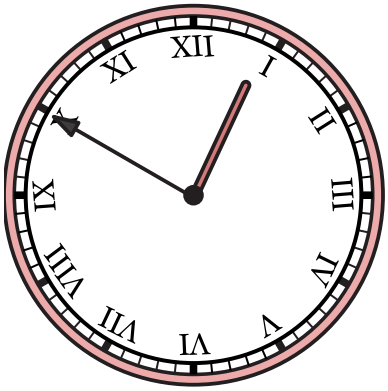

12:50

**4)** 9:51

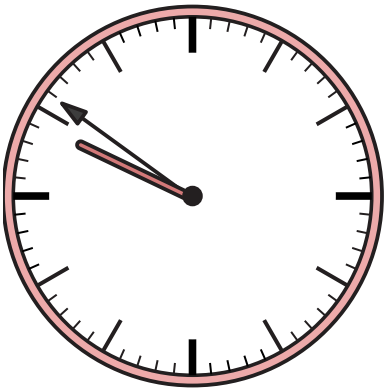

**5)** 2:03

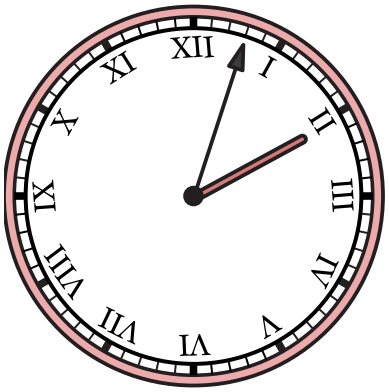


**6)** 1:43

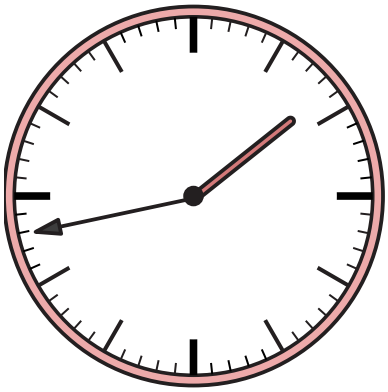

**7)**

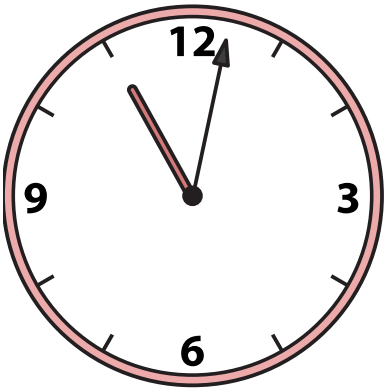

11:02

**8)**

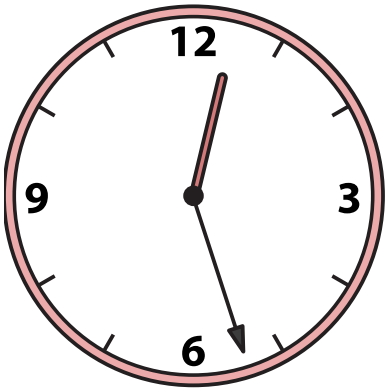

12:27

**9)** 7:08

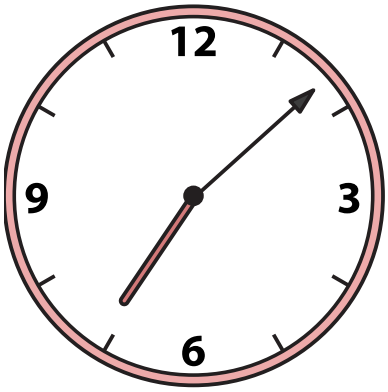