Determining Probability with Candy

Name:

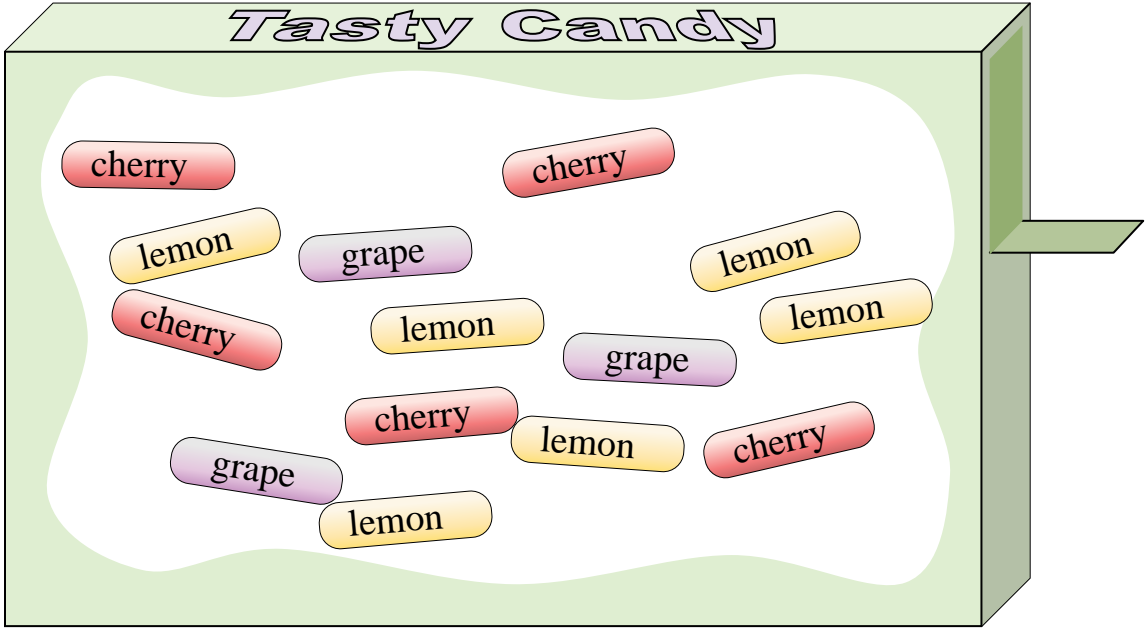

Use the candy box to solve each problem.

1) What is the probability of selecting a cherry piece?

2) What is the probability of selecting a lemon piece?

3) Which flavor has the lowest probability of being selected?

4) What is the probability of selecting a grape piece?

5) How many total pieces of candy are in the box?

6) If you picked 1 piece of candy out of the box which flavor would you have the highest probability of selecting?

7) If you picked a piece at random would you be more likely to select, a lemon piece or a cherry piece?

8) Your friend wants either a cherry piece or a grape piece. If you picked a piece out randomly, which one would you have the highest probability of selecting?

9) What is the probability of selecting either a cherry piece OR a grape piece?

10) If you ate 4 lemon pieces, 3 cherry pieces and 3 grape pieces, which flavor would you have the highest probability of selecting next?

Answers

1. _____
2. _____
3. _____
4. _____
5. _____
6. _____
7. _____
8. _____
9. _____
10. _____

Determining Probability with Candy

Name: **Answer Key**

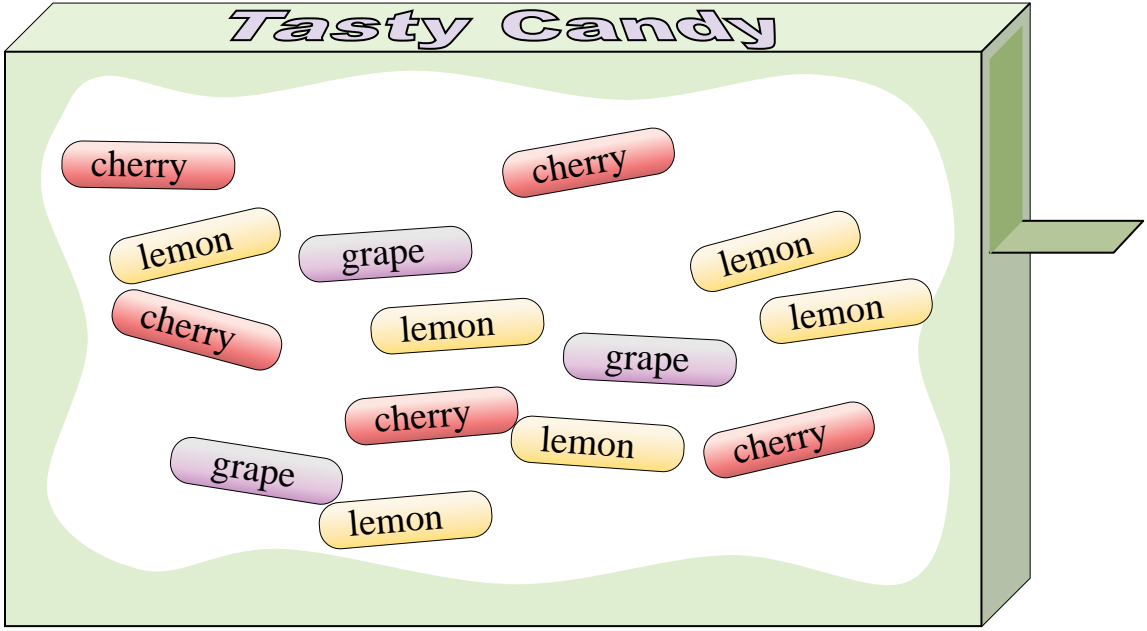

Use the candy box to solve each problem.

1) What is the probability of selecting a cherry piece?

2) What is the probability of selecting a lemon piece?

3) Which flavor has the lowest probability of being selected?

4) What is the probability of selecting a grape piece?

5) How many total pieces of candy are in the box?

6) If you picked 1 piece of candy out of the box which flavor would you have the highest probability of selecting?

7) If you picked a piece at random would you be more likely to select, a lemon piece or a cherry piece?

8) Your friend wants either a cherry piece or a grape piece. If you picked a piece out randomly, which one would you have the highest probability of selecting?

9) What is the probability of selecting either a cherry piece OR a grape piece?

10) If you ate 4 lemon pieces, 3 cherry pieces and 3 grape pieces, which flavor would you have the highest probability of selecting next?

Answers

1. **5 out of 14**
2. **6 out of 14**
3. **grape**
4. **3 out of 14**
5. **14**
6. **lemon**
7. **lemon**
8. **cherry**
9. **8 out of 14**
10. **lemon**