Finding Even or Odd (Visual) Name:

Determine if the number of shapes in the box is even or odd.

1) ○ ○ ○ ○ ○ ○ ○ ○
○ ○ ○ ○ ○

2) ♥♥♥♥♥♥♥

3) ♥♥♥♥♥♥♥
♥♥♥♥♥♥♥

4) ○ ○ ○ ○ ○ ○ ○ ○ ○ ○
○ ○ ○ ○ ○

5) ● ● ● ● ●
● ● ● ● ●

6) ΔΔΔ
ΔΔΔ
ΔΔΔ
ΔΔ

7) ΔΔΔ
ΔΔΔ
ΔΔΔ

8) ♦♦♦♦♦♦♦♦♦
♦♦♦♦♦♦♦♦♦
♦♦

9) ♫ ♫ ♫
♫ ♫ ♫
♫ ♫ ♫
♫ ♫ ♫
♫ ♫ ♫
♫

10) ■■■■■■

Answers

1. _____
2. _____
3. _____
4. _____
5. _____
6. _____
7. _____
8. _____
9. _____
10. _____

1-10	90	80	70	60	50	40	30	20	10	0

Finding Even or Odd (Visual)

Name: **Answer Key**

Determine if the number of shapes in the box is even or odd.

1) ○ ○ ○ ○ ○ ○ ○ ○
○ ○ ○ ○ ○ **13**

2) ♥♥♥♥♥♥♥ **7**

3) ♥♥♥♥♥♥♥
♥♥♥♥♥♥♥ **14**

4) ○ ○ ○ ○ ○ ○ ○ ○ ○ ○
○ ○ ○ ○ ○ **15**

5) ● ● ● ● ●
● ● ● ● ● **10**

6) ΔΔΔ
ΔΔΔ
ΔΔΔ
ΔΔ **11**

7) ΔΔΔ
ΔΔΔ
ΔΔΔ **9**

8) ♦♦♦♦♦♦♦♦♦
♦♦♦♦♦♦♦♦♦
♦♦ **20**

9) ♫ ♫ ♫
♫ ♫ ♫
♫ ♫ ♫
♫ ♫ ♫
♫ ♫ ♫
♫ **16**

10) ■■■■■■ **6**

Answers

1. Odd
2. Odd
3. Even
4. Odd
5. Even
6. Odd
7. Odd
8. Even
9. Even
10. Even

1-10	90	80	70	60	50	40	30	20	10	0