# Matching Clocks

Name:

**Match the analog clock on the top to the digital clock on the bottom.**

1) 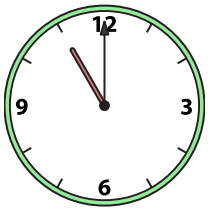
2) 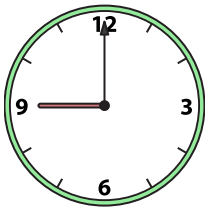
3) 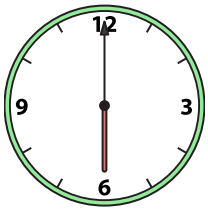
4) 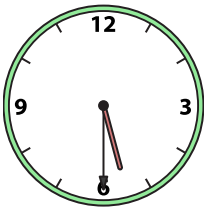

5) 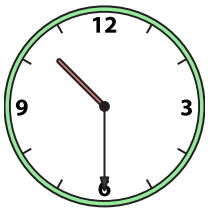
6) 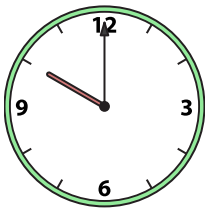
7) 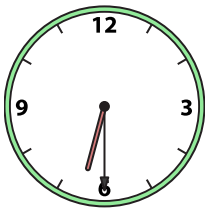
8) 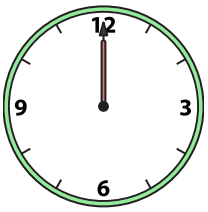

9) 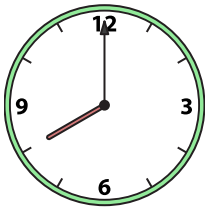
10) 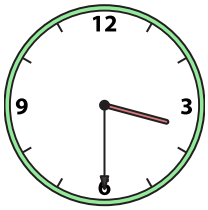
11) 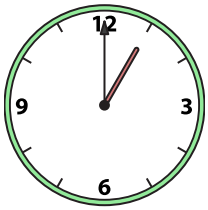
12) 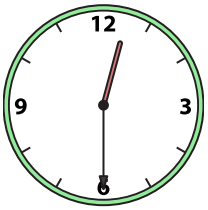

13) 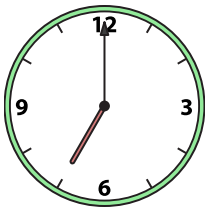
14) 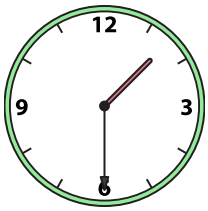
15) 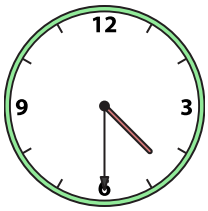
16) 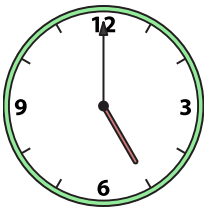

A) 6:00
B) 11:00
C) 7:00
D) 5:00

E) 3:30
F) 10:00
G) 9:00
H) 4:30

I) 6:30
J) 8:00
K) 5:30
L) 10:30

M) 12:30
N) 1:00
O) 12:00
P) 1:30

**Answers**

1. _____
2. _____
3. _____
4. _____
5. _____
6. _____
7. _____
8. _____
9. _____
10. _____
11. _____
12. _____
13. _____
14. _____
15. _____
16. _____



| | | | | | | | | | | |
|---|---|---|---|---|---|---|---|---|---|---|
| 1-10 | 94 | 88 | 81 | 75 | 69 | 63 | 56 | 50 | 44 | 38 |
| 11-16 | 31 | 25 | 19 | 13 | 6 | 0 | | | | |

Matching Clocks

Name: **Answer Key**

**Match the analog clock on the top to the digital clock on the bottom.**

1) 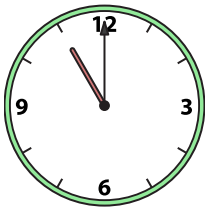
2) 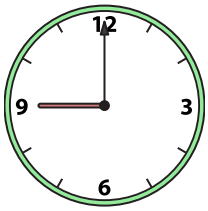
3) 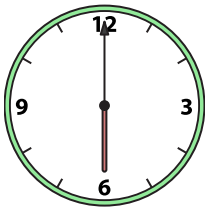
4) 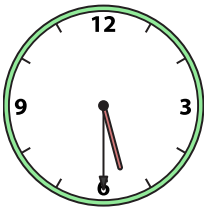

5) 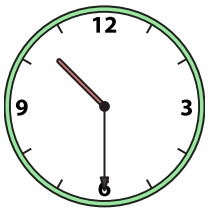
6) 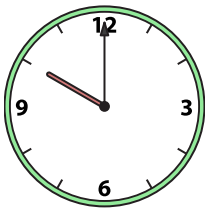
7) 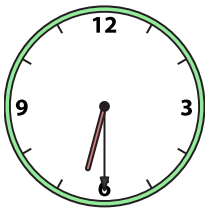
8) 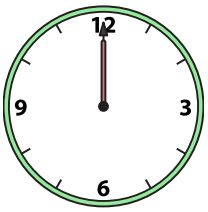

9) 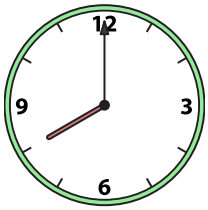
10) 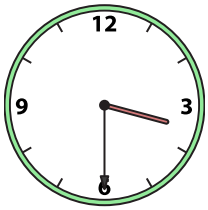
11) 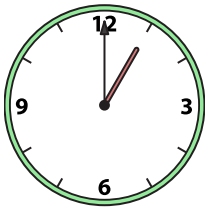
12) 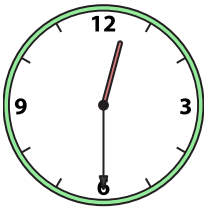

13) 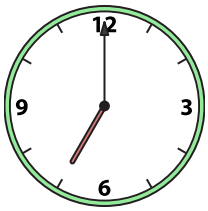
14) 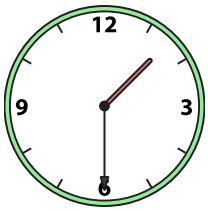
15) 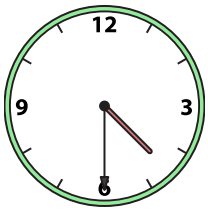
16) 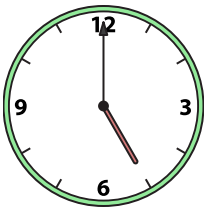

A) 6:00
B) 11:00
C) 7:00
D) 5:00

E) 3:30
F) 10:00
G) 9:00
H) 4:30

I) 6:30
J) 8:00
K) 5:30
L) 10:30

M) 12:30
N) 1:00
O) 12:00
P) 1:30

**Answers**

1. B
2. G
3. A
4. K
5. L
6. F
7. I
8. O
9. J
10. E
11. N
12. M
13. C
14. P
15. H
16. D



| | | | | | | | | | | |
|---|---|---|---|---|---|---|---|---|---|---|
| 1-10 | 94 | 88 | 81 | 75 | 69 | 63 | 56 | 50 | 44 | 38 |
| 11-16 | 31 | 25 | 19 | 13 | 6 | 0 | | | | |