Matching Clocks

Name:

Match the analog clock on the top to the digital clock on the bottom.

1) 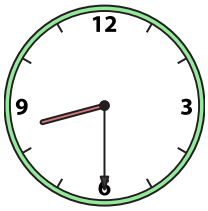
2) 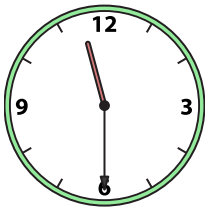
3) 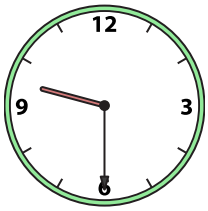
4) 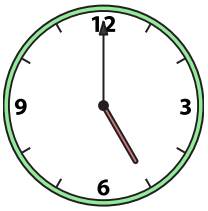

5) 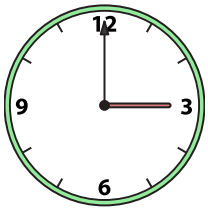
6) 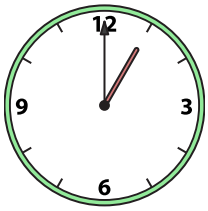
7) 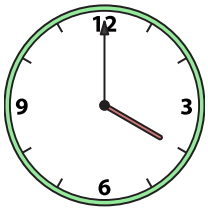
8) 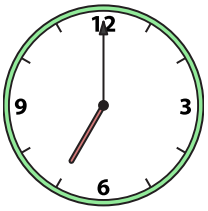

9) 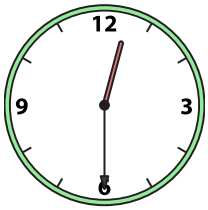
10) 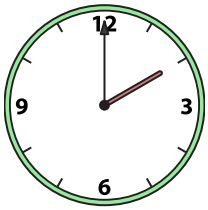
11) 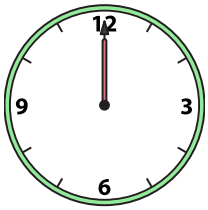
12) 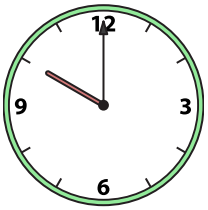

13) 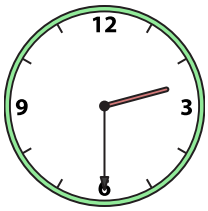
14) 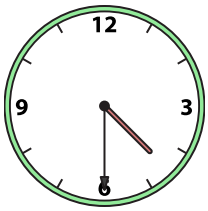
15) 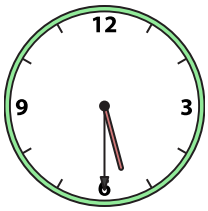
16) 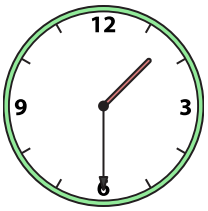

A) 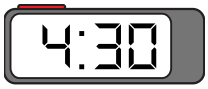

B) 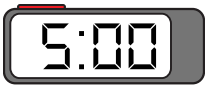

C) 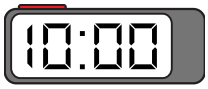

D) 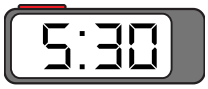

E) 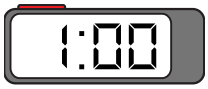

F) 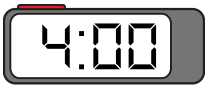

G) 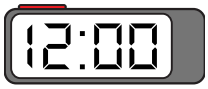

H) 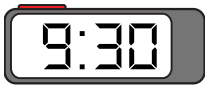

I) 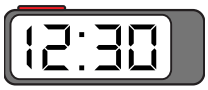

J) 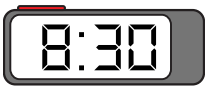

K) 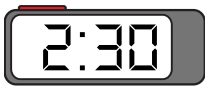

L) 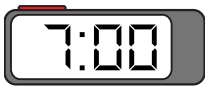

M) 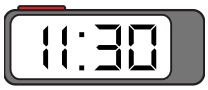

N) 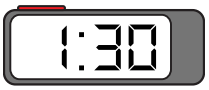

O) 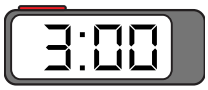

P) 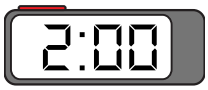

Answers

1. _____
2. _____
3. _____
4. _____
5. _____
6. _____
7. _____
8. _____
9. _____
10. _____
11. _____
12. _____
13. _____
14. _____
15. _____
16. _____

1-10	94	88	81	75	69	63	56	50	44	38
11-16	31	25	19	13	6	0				

Matching Clocks

Name: **Answer Key**

Match the analog clock on the top to the digital clock on the bottom.

1) 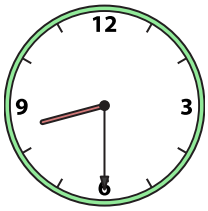
2) 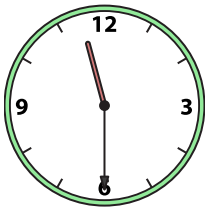
3) 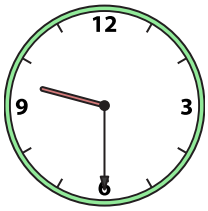
4) 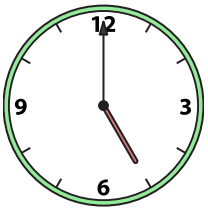

5) 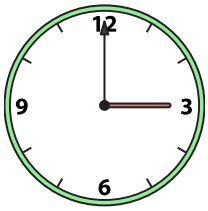
6) 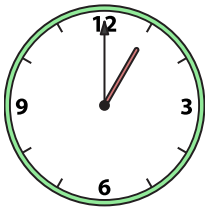
7) 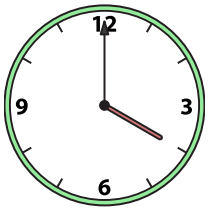
8) 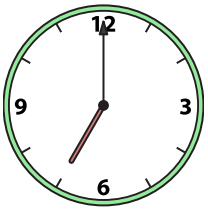

9) 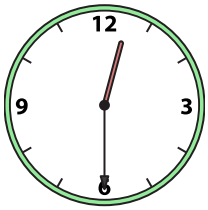
10) 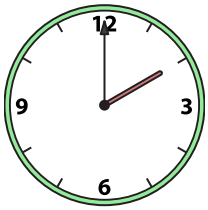
11) 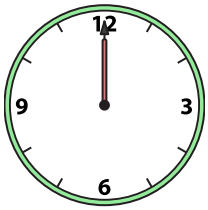
12) 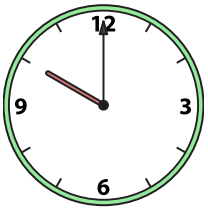

13) 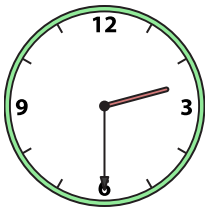
14) 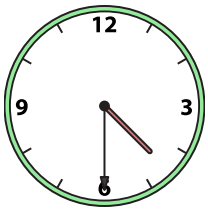
15) 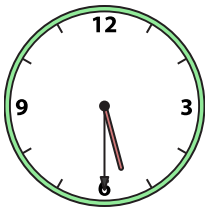
16) 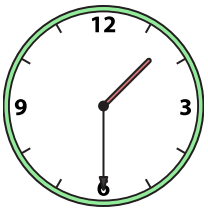

A) 4:30
B) 5:00
C) 10:00
D) 5:30

E) 1:00
F) 4:00
G) 12:00
H) 9:30

I) 12:30
J) 8:30
K) 2:30
L) 7:00

M) 11:30
N) 1:30
O) 3:00
P) 2:00

Answers

1. J
2. M
3. H
4. B
5. O
6. E
7. F
8. L
9. I
10. P
11. G
12. C
13. K
14. A
15. D
16. N

1-10	94	88	81	75	69	63	56	50	44	38
11-16	31	25	19	13	6	0				