Matching Clocks

Name:

**Match the analog clock on the top to the digital clock on the bottom.**

1) 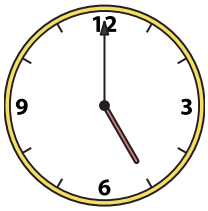
2) 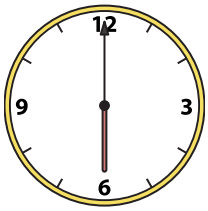
3) 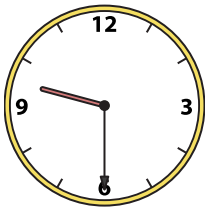
4) 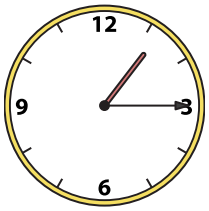

5) 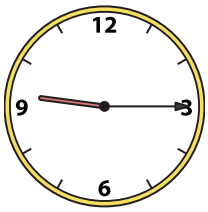
6) 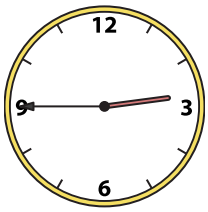
7) 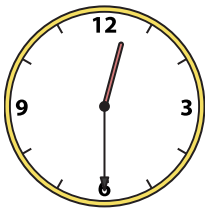
8) 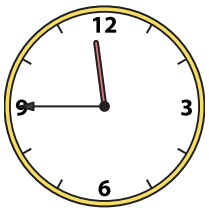

9) 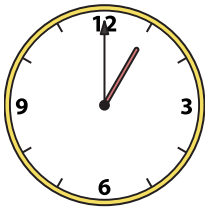
10) 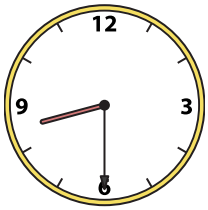
11) 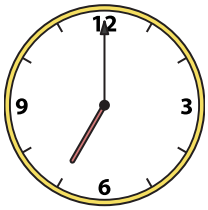
12) 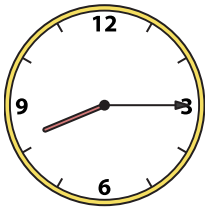

13) 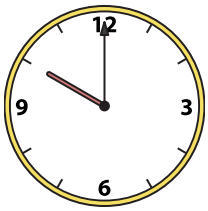
14) 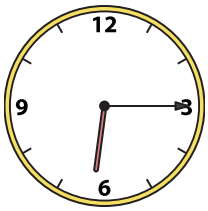
15) 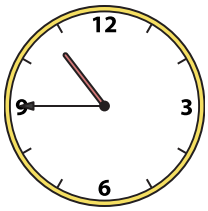
16) 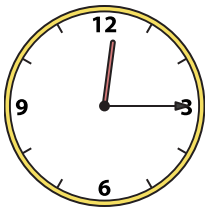

A) 1:00
B) 7:00
C) 11:45
D) 5:00

E) 9:30
F) 8:30
G) 2:45
H) 12:15

I) 1:15
J) 6:15
K) 10:45
L) 12:30

M) 9:15
N) 8:15
O) 6:00
P) 10:00

**Answers**

1. _____
2. _____
3. _____
4. _____
5. _____
6. _____
7. _____
8. _____
9. _____
10. _____
11. _____
12. _____
13. _____
14. _____
15. _____
16. _____



| | | | | | | | | | | |
|---|---|---|---|---|---|---|---|---|---|---|
| 1-10 | 94 | 88 | 81 | 75 | 69 | 63 | 56 | 50 | 44 | 38 |
| 11-16 | 31 | 25 | 19 | 13 | 6 | 0 | | | | |

Matching Clocks

Name: **Answer Key**

**Match the analog clock on the top to the digital clock on the bottom.**

1) 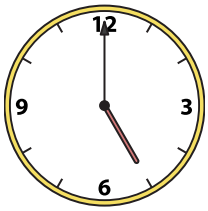
2) 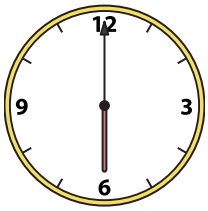
3) 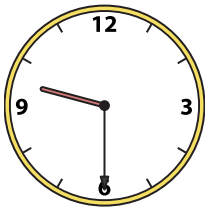
4) 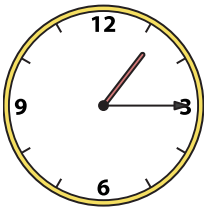

5) 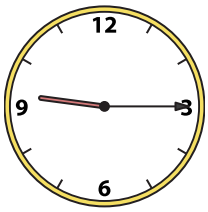
6) 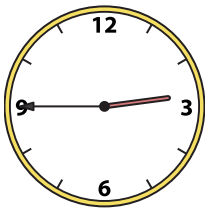
7) 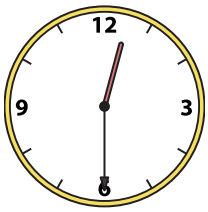
8) 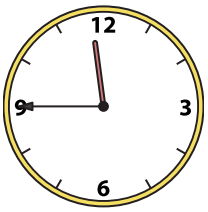

9) 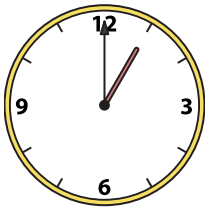
10) 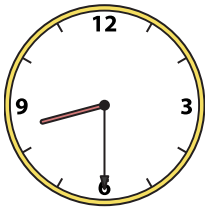
11) 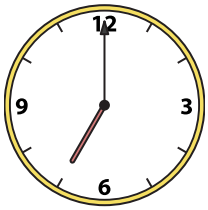
12) 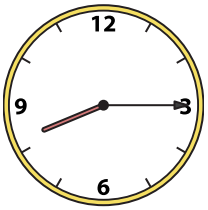

13) 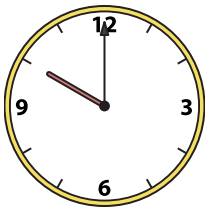
14) 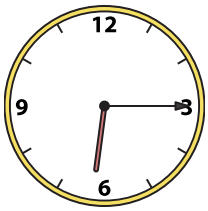
15) 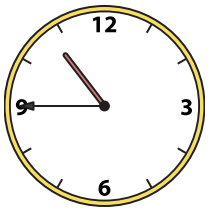
16) 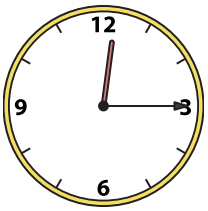

A) 1:00
B) 7:00
C) 11:45
D) 5:00

E) 9:30
F) 8:30
G) 2:45
H) 12:15

I) 1:15
J) 6:15
K) 10:45
L) 12:30

M) 9:15
N) 8:15
O) 6:00
P) 10:00

**Answers**

1. O
2. D
3. I
4. K
5. E
6. L
7. H
8. F
9. B
10. C
11. P
12. G
13. A
14. M
15. N
16. J

| | | | | | | | | | | |
|---|---|---|---|---|---|---|---|---|---|---|
| 1-10 | 94 | 88 | 81 | 75 | 69 | 63 | 56 | 50 | 44 | 38 |
| 11-16 | 31 | 25 | 19 | 13 | 6 | 0 | | | | |