Creating Clocks Name:

Draw the hour and minute hand on the clocks so they represent the time shown.

1) 6:05

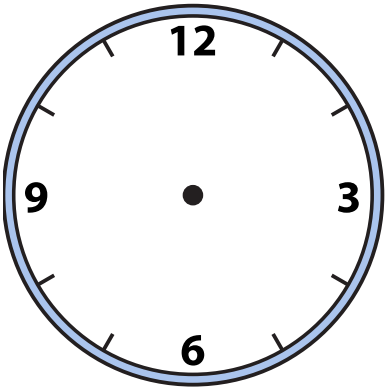

2)

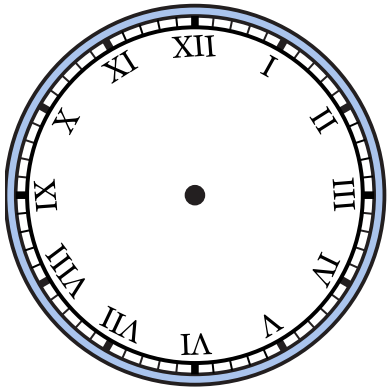

11:30

3) 2:35

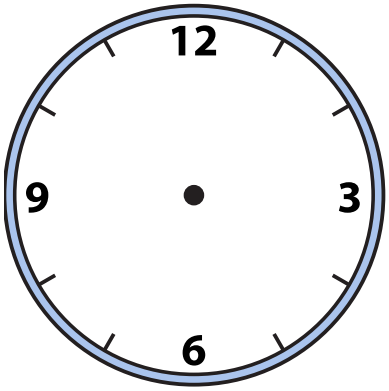

4) 1:00

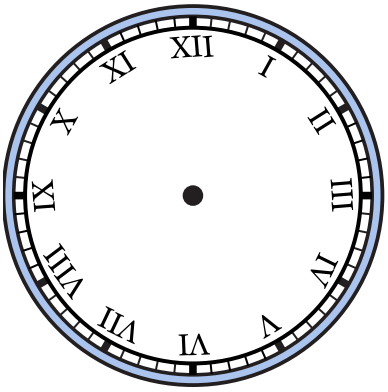

5) 5:55

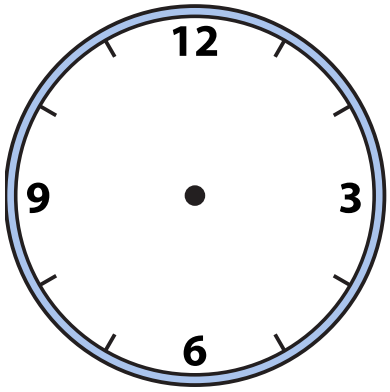

6) 5:00

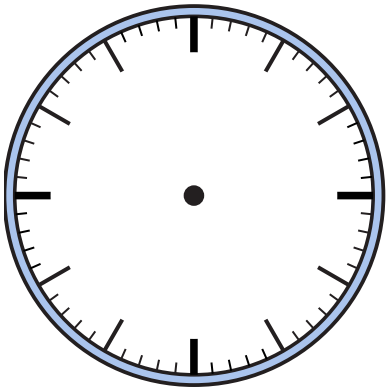

7)

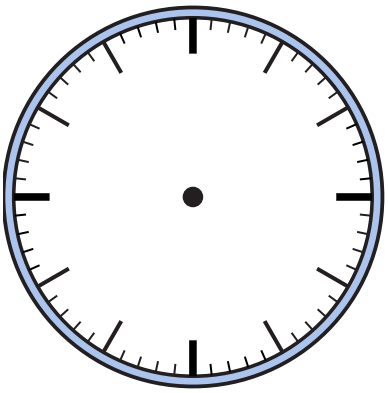

12:45

8) 4:45

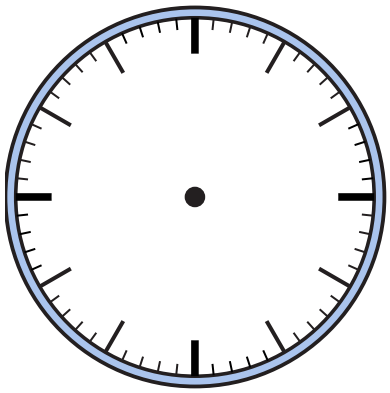

9) 6:10

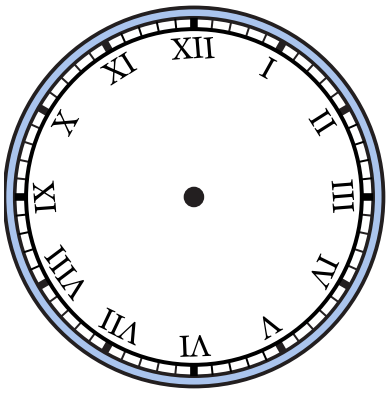

Creating Clocks

Name: **Answer Key**

Draw the hour and minute hand on the clocks so they represent the time shown.

1) 6:05

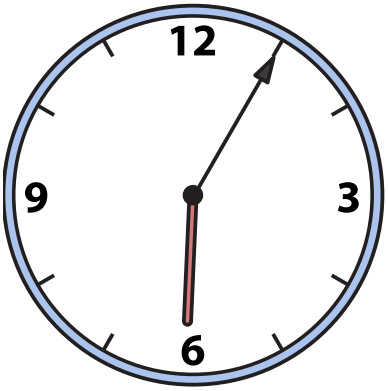

2)

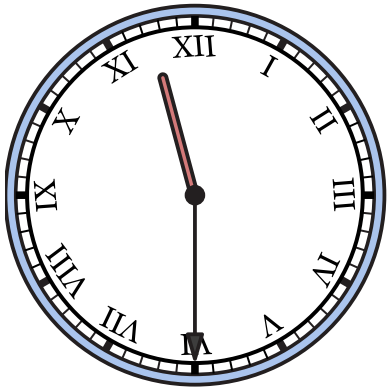

11:30

3) 2:35

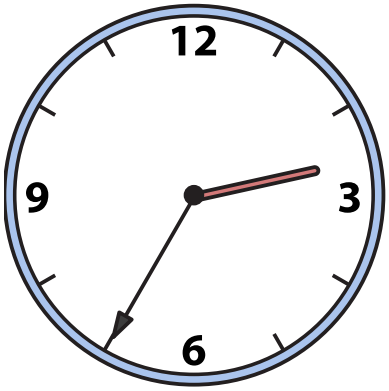

4) 1:00

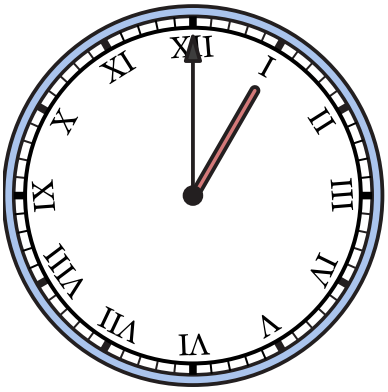

5) 5:55

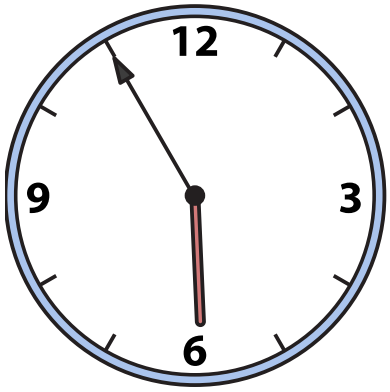

6) 5:00

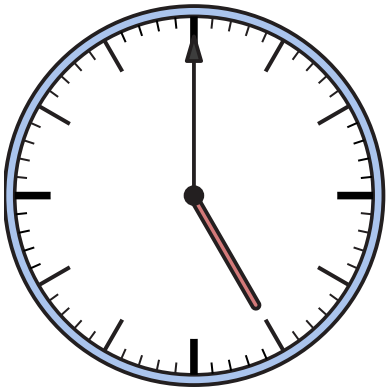

7)

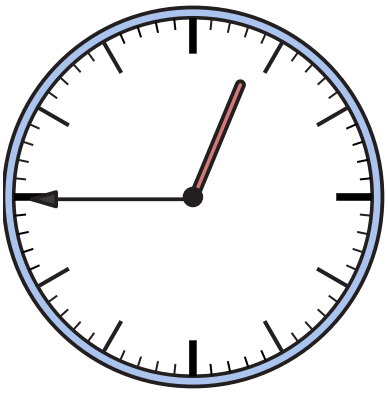

12:45

8) 4:45

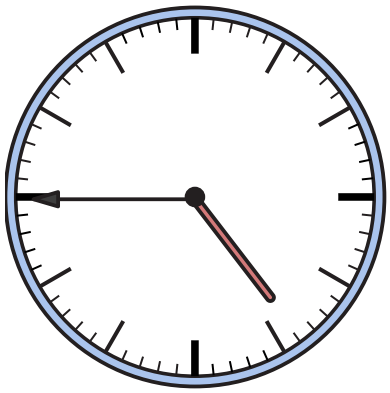

9) 6:10

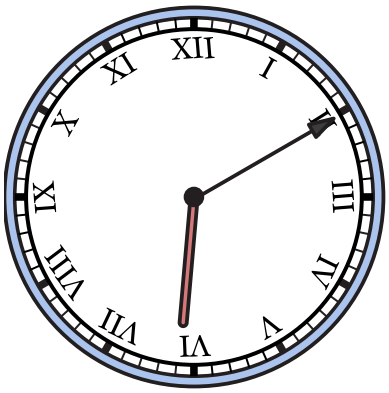

1-9	89	78	67	56	44	33	22	11	0