Creating Clocks Name:

Draw the hour and minute hand on the clocks so they represent the time shown.

1)

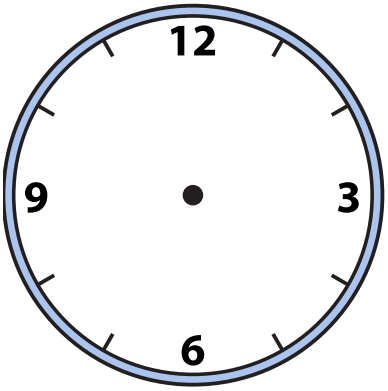

12:55

2) 7:50

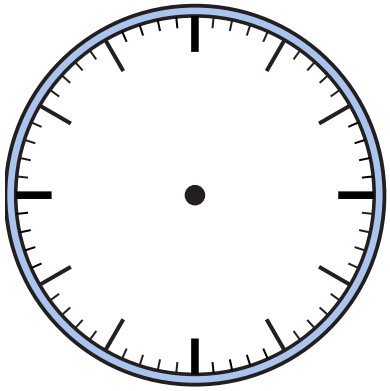

3)

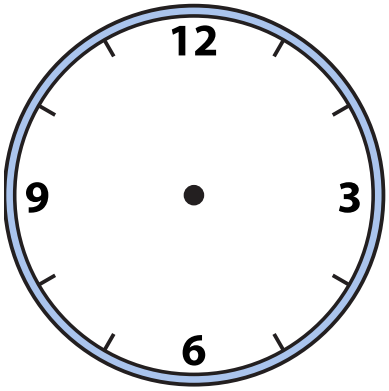

12:05

4) 3:15

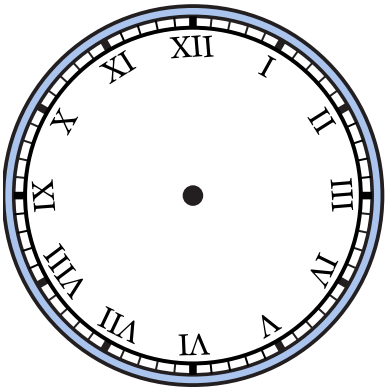

5)

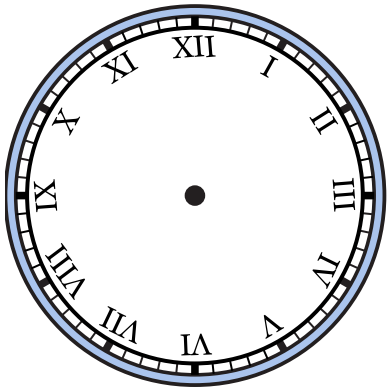

12:35

6) 7:35

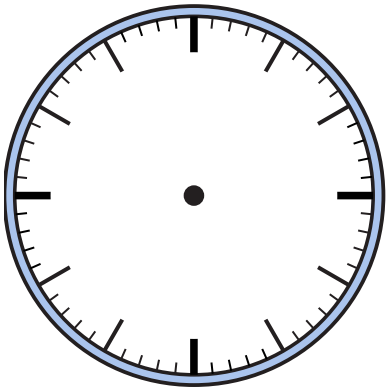

7)

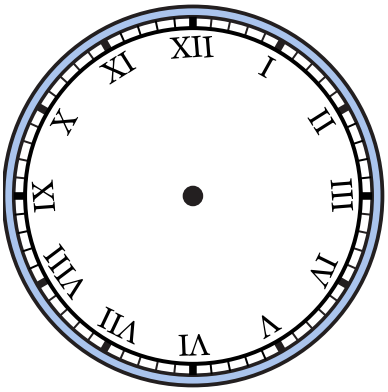

11:00

8) 1:20

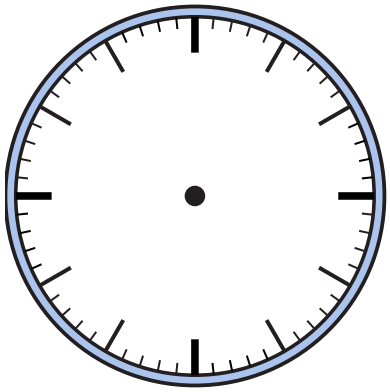

9) 2:35

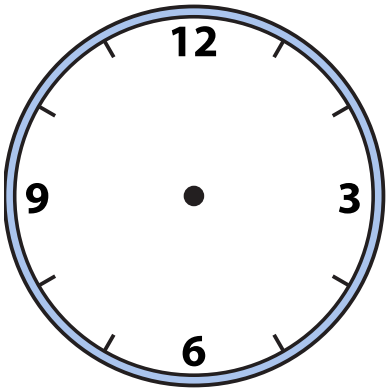

1-9	89	78	67	56	44	33	22	11	0

Creating Clocks

Name: **Answer Key**

Draw the hour and minute hand on the clocks so they represent the time shown.

1)

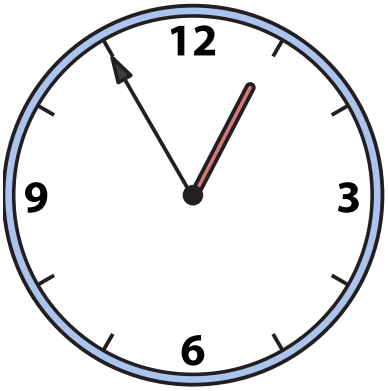

12:55

2) 7:50

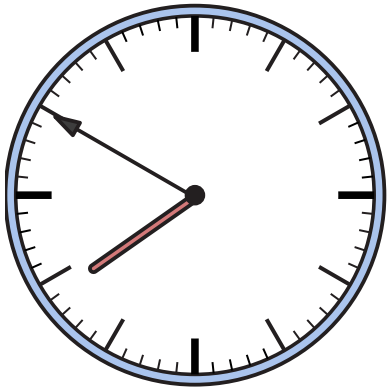

3)

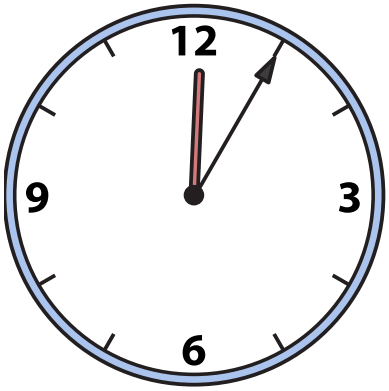

12:05

4) 3:15

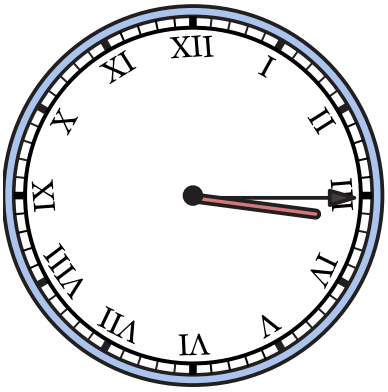

5)

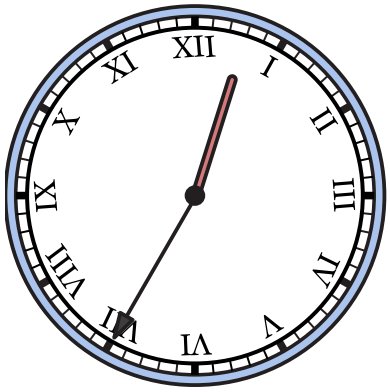

12:35

6) 7:35

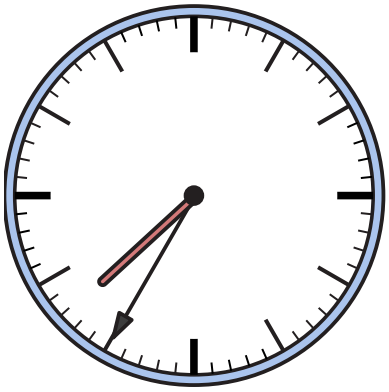

7)

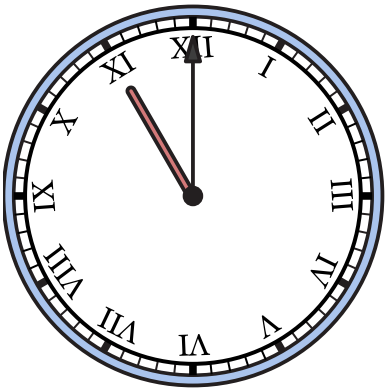

11:00

8) 1:20

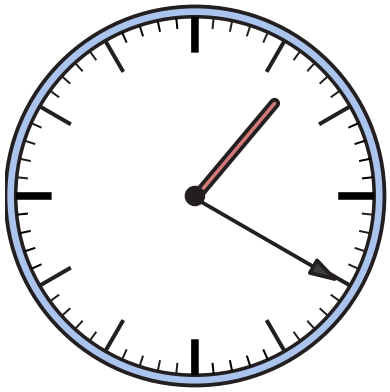

9) 2:35

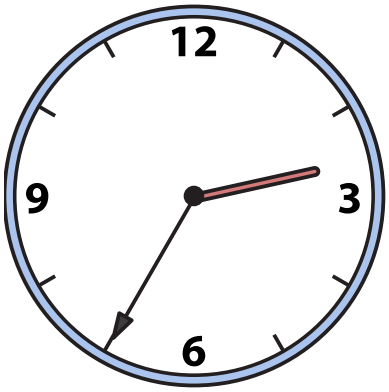

1-9	89	78	67	56	44	33	22	11	0