Creating Clocks Name:

Draw the hour and minute hand on the clocks so they represent the time shown.

1) 5:20

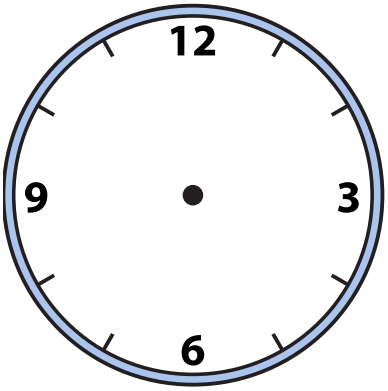

2) 3:15

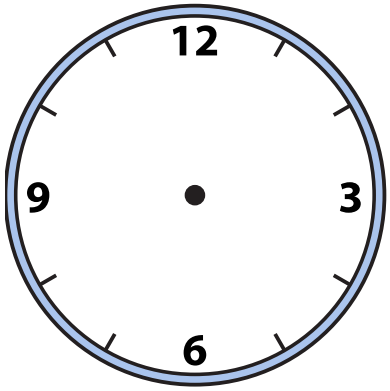

3)

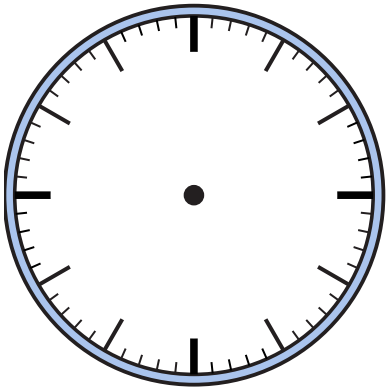

12:10

4) 4:00

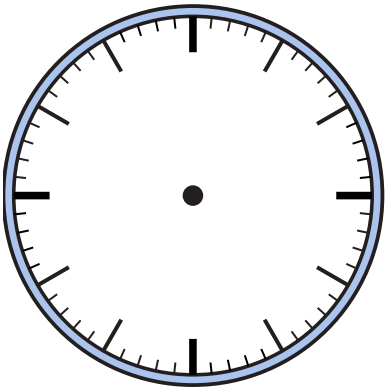

5) 5:05

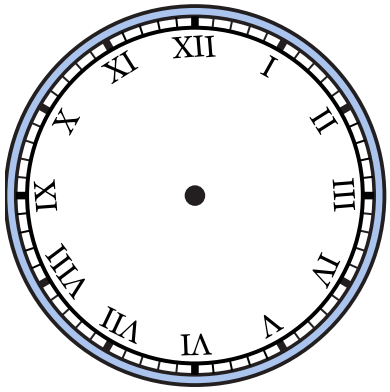

6) 4:15

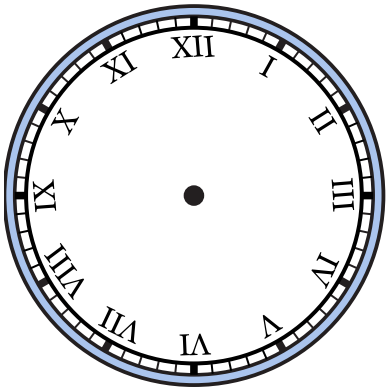

7) 6:10

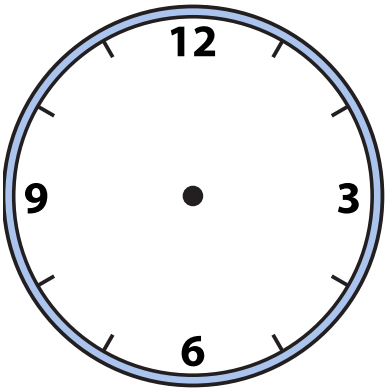

8)

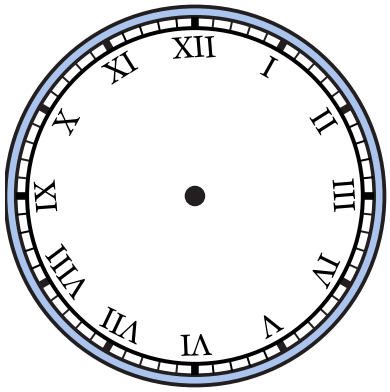

12:35

9)

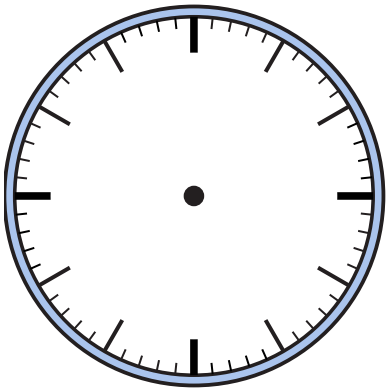

11:25

1-9	89	78	67	56	44	33	22	11	0

Draw the hour and minute hand on the clocks so they represent the time shown.

1) 5:20

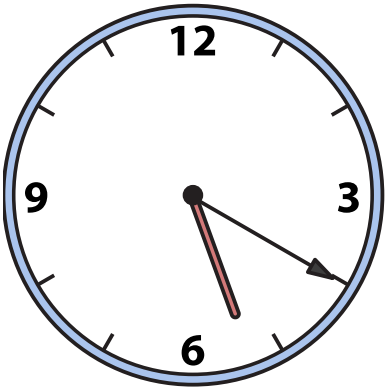

2) 3:15

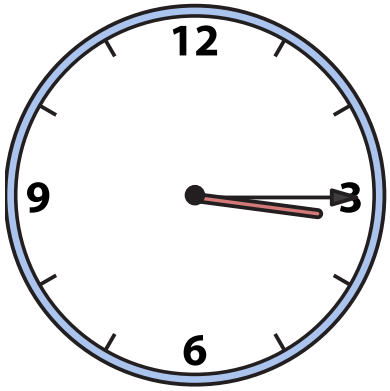

3)

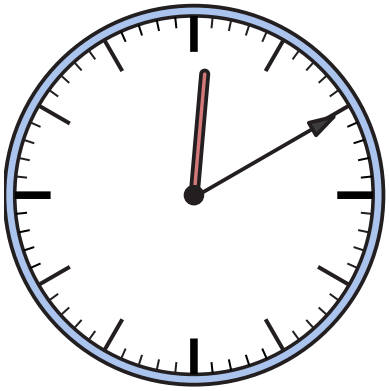

12:10

4) 4:00

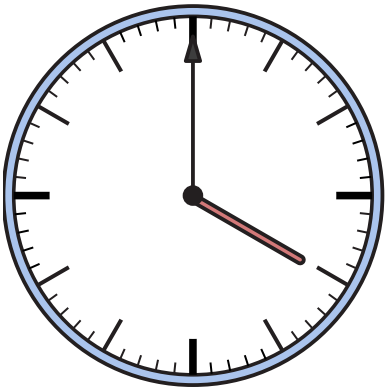

5) 5:05

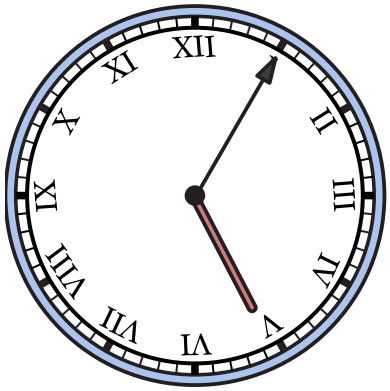

6) 4:15

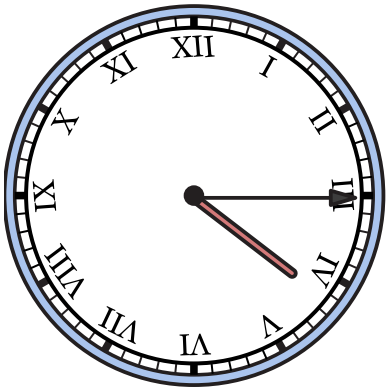

7) 6:10

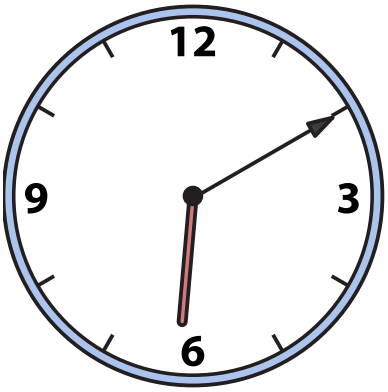

8)

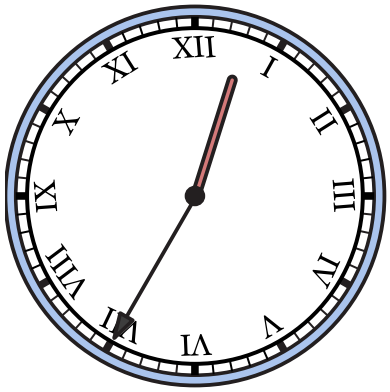

12:35

9)

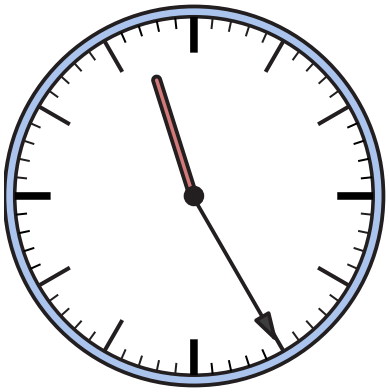

11:25

1-9	89	78	67	56	44	33	22	11	0