Creating Clocks Name:

Draw the hour and minute hand on the clocks so they represent the time shown.

1) 7:45

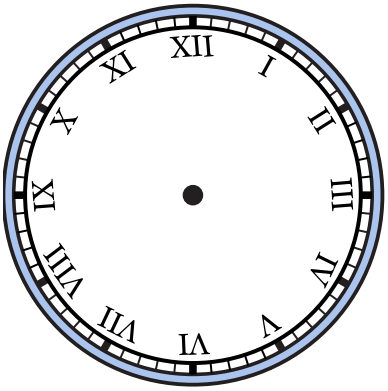

2) 3:35

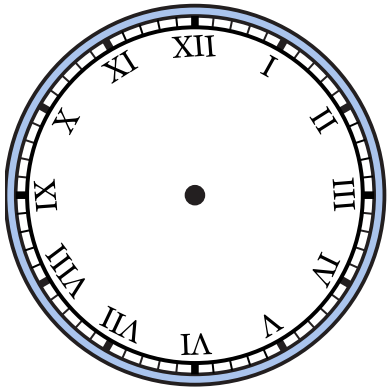

3) 2:00

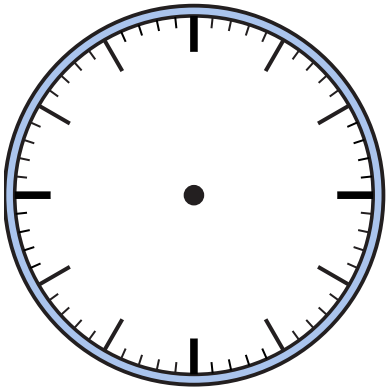

4) 9:55

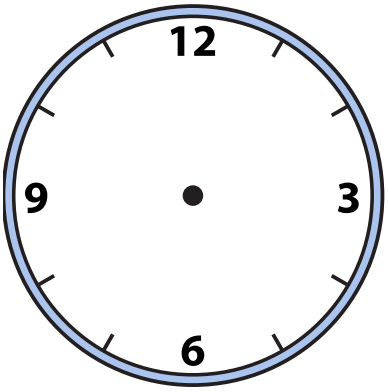

5) 7:55

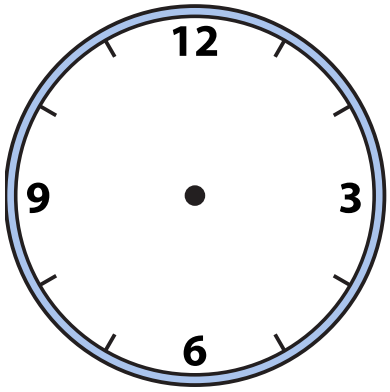

6) 7:15

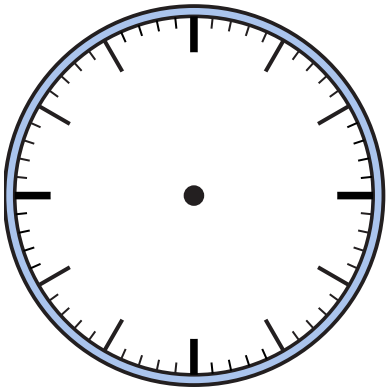

7)

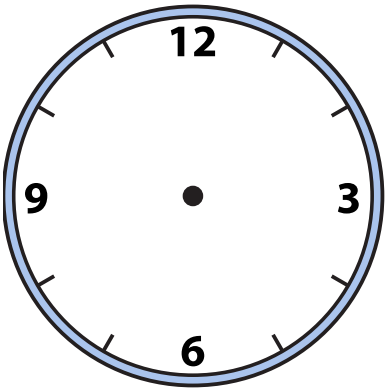

12:20

8)

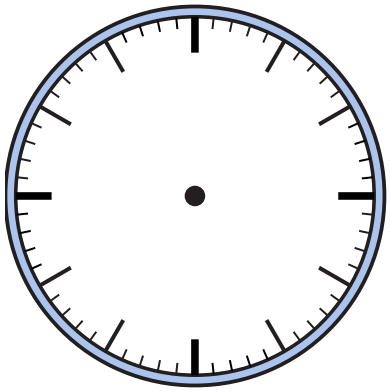

11:00

9) 2:35

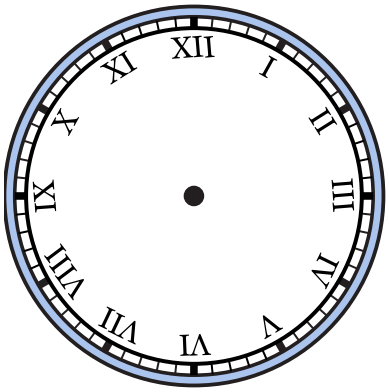

1-9	89	78	67	56	44	33	22	11	0

Creating Clocks

Name: **Answer Key**

Draw the hour and minute hand on the clocks so they represent the time shown.

1) 7:45

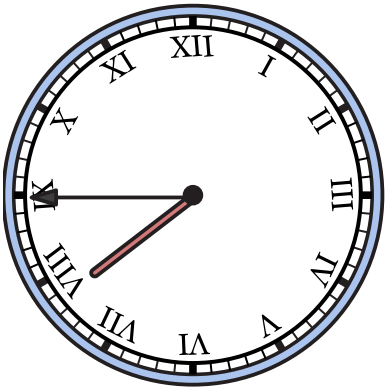

2) 3:35

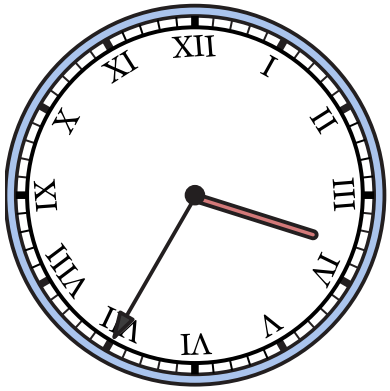

3) 2:00

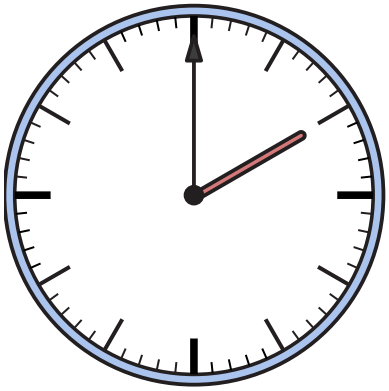

4) 9:55

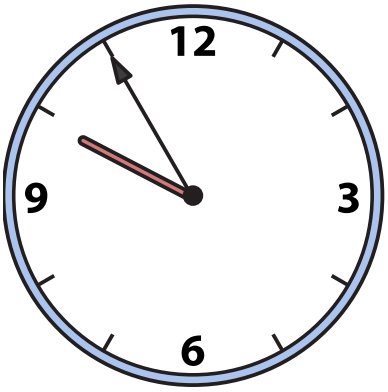

5) 7:55

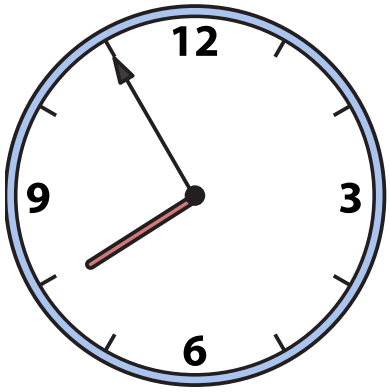

6) 7:15

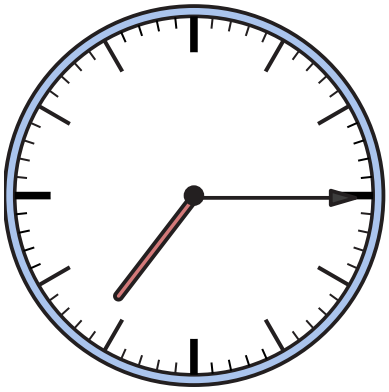

7)

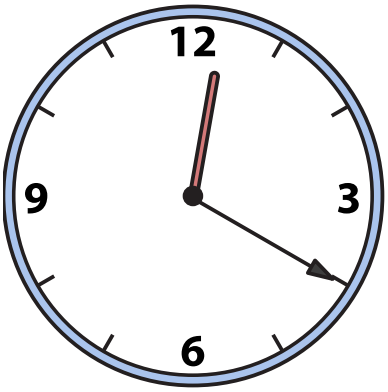

12:20

8)

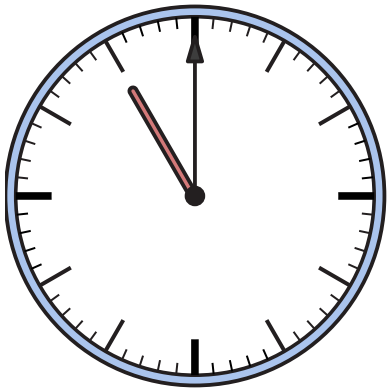

11:00

9) 2:35

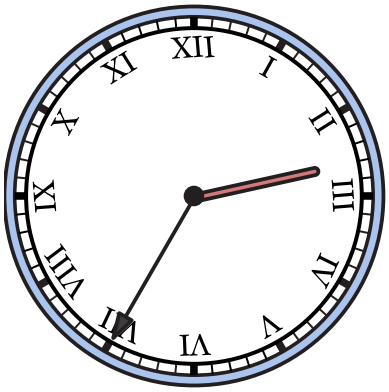

1-9	89	78	67	56	44	33	22	11	0