Creating Clocks Name:

Draw the hour and minute hand on the clocks so they represent the time shown.

1)

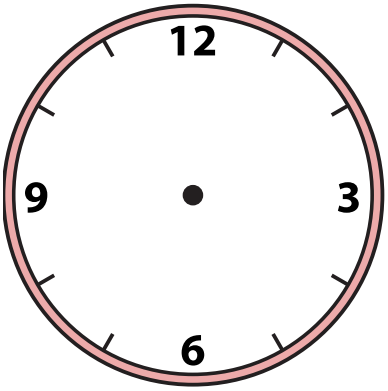

11:40

2) 6:22

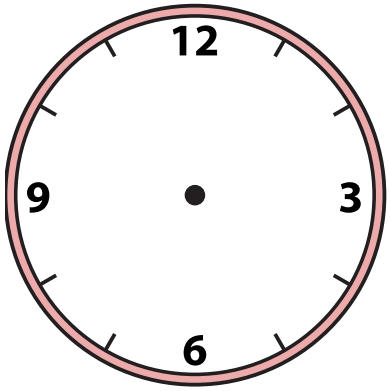

3) 9:35

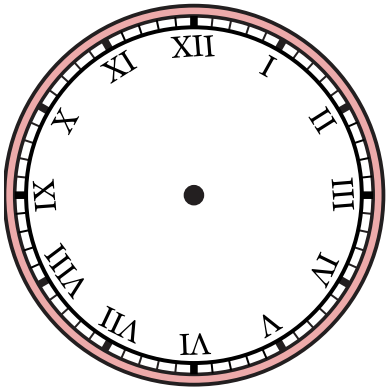

4) 8:01

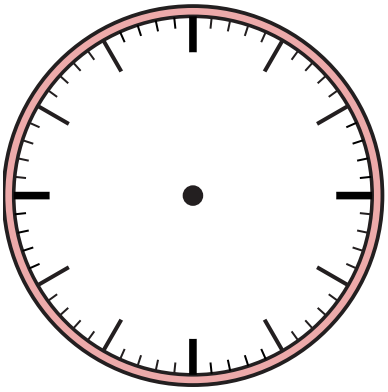

5) 4:44

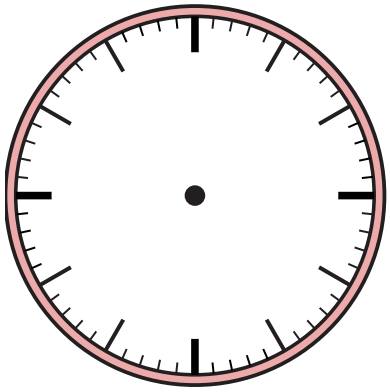

6)

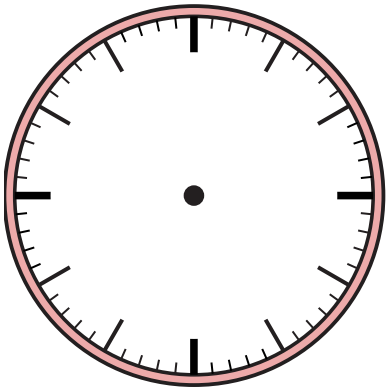

12:53

7) 5:28

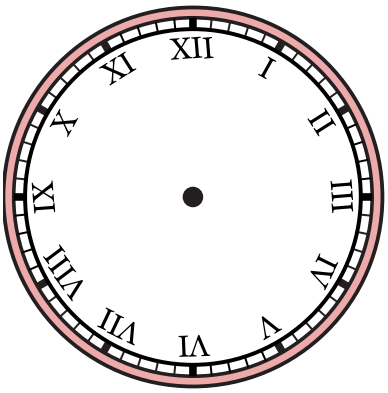

8)

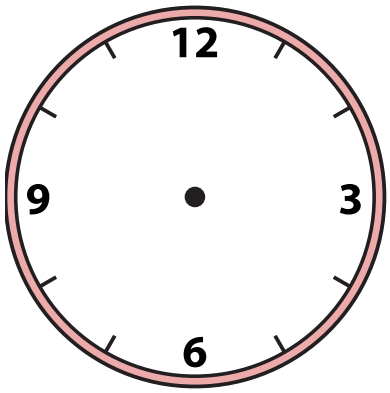

12:04

9) 2:38

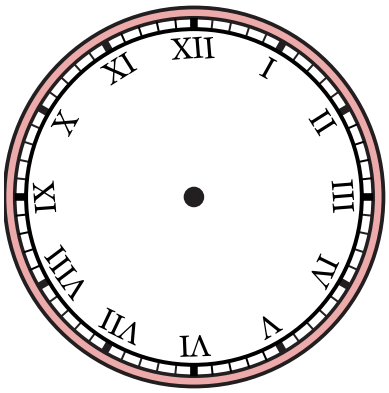

Creating Clocks

Name: **Answer Key**

Draw the hour and minute hand on the clocks so they represent the time shown.

1)

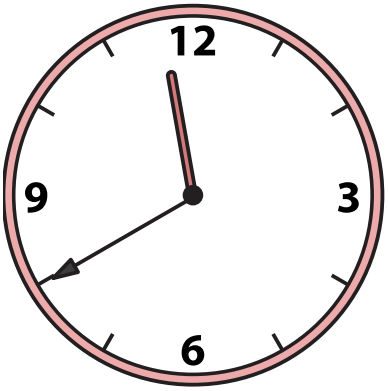

11:40

2) 6:22

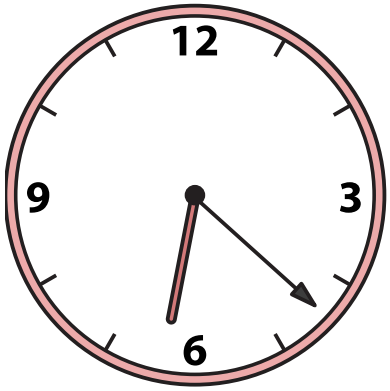

3) 9:35

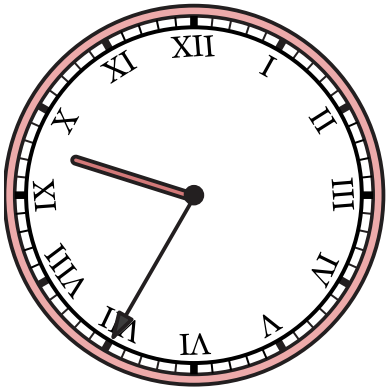

4) 8:01

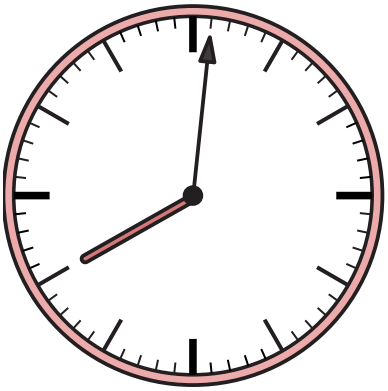

5) 4:44

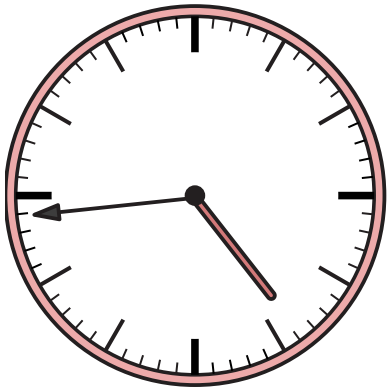

6)

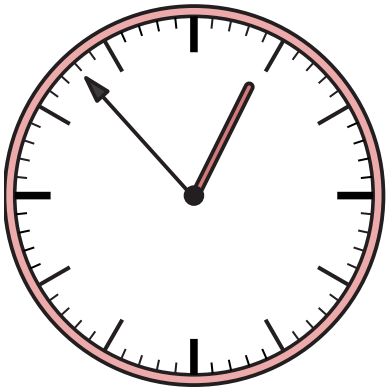

12:53

7) 5:28

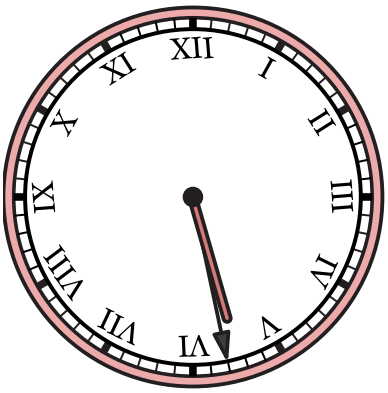

8)

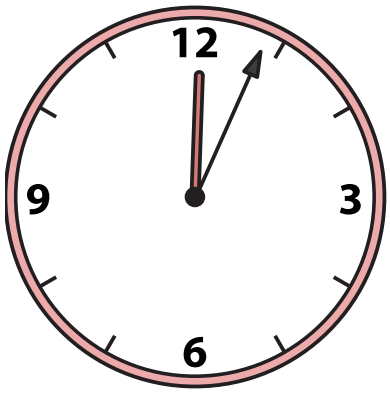

12:04

9) 2:38

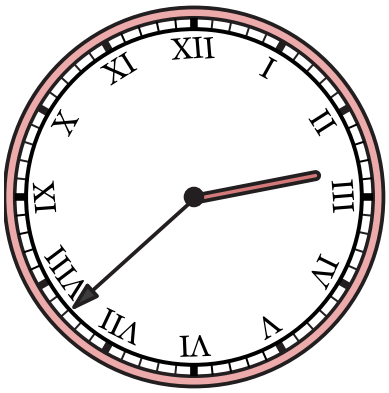

1-9	89	78	67	56	44	33	22	11	0