Draw the hour and minute hand on the clocks so they represent the time shown.

1) 3:00

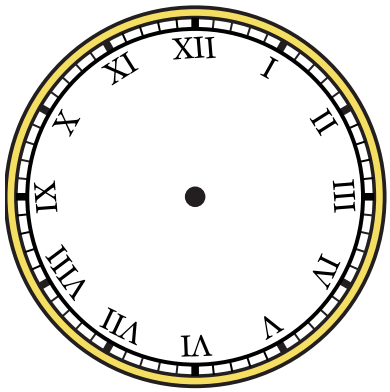

2)

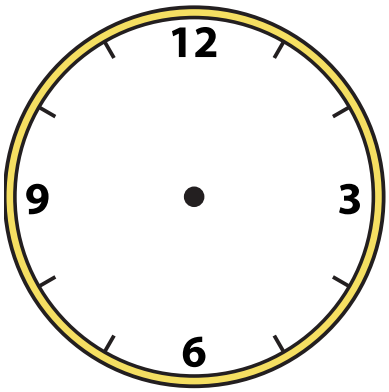

10:30

3) 7:30

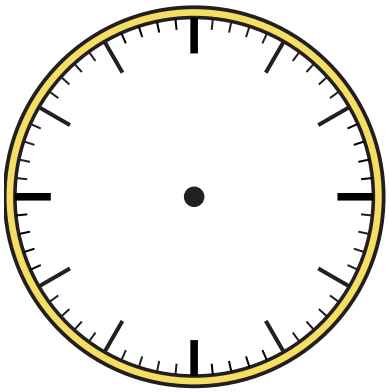

4) 1:45

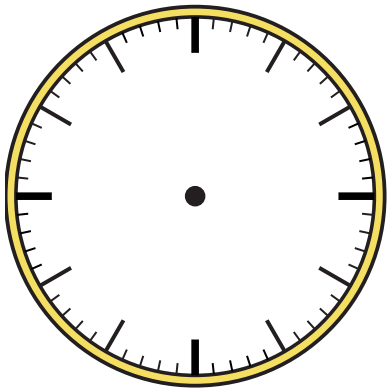

5)

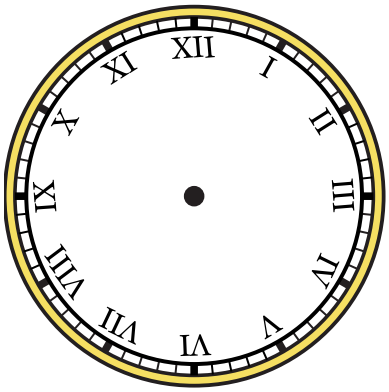

11:15

6)

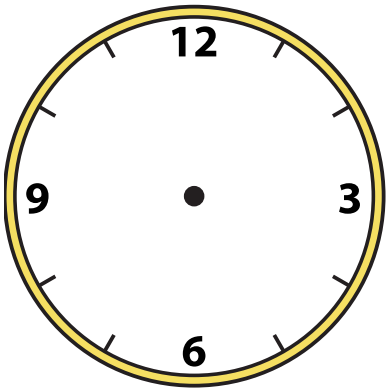

10:00

7)

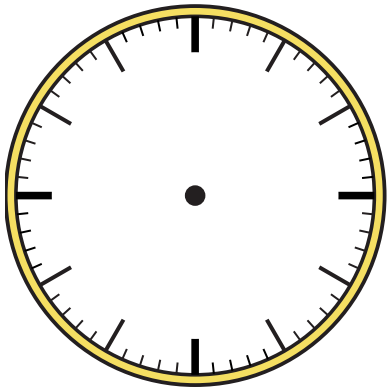

12:30

8) 6:45

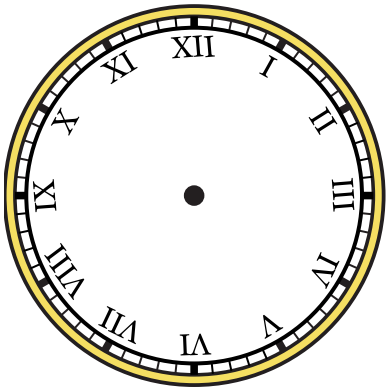

9) 1:15

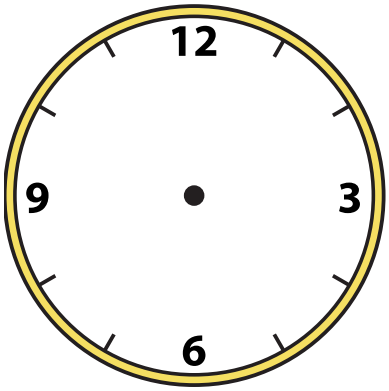

1-9	89	78	67	56	44	33	22	11	0

Draw the hour and minute hand on the clocks so they represent the time shown.

1) 3:00

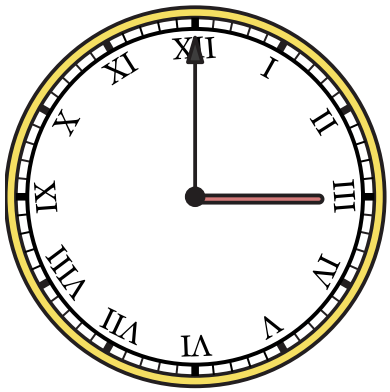

2)

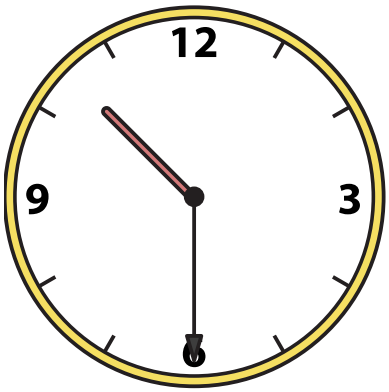

10:30

3) 7:30

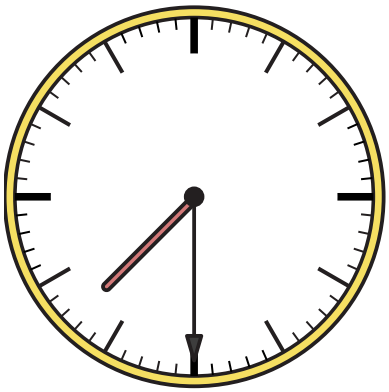

4) 1:45

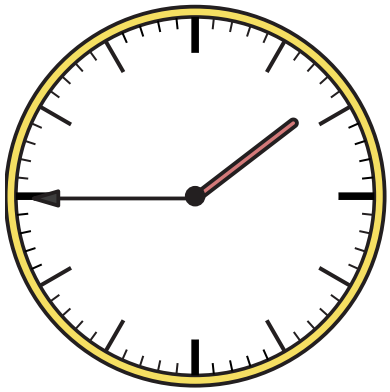

5)

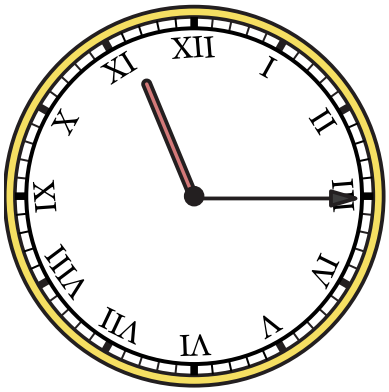

11:15

6)

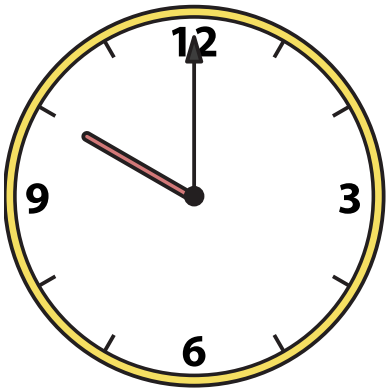

10:00

7)

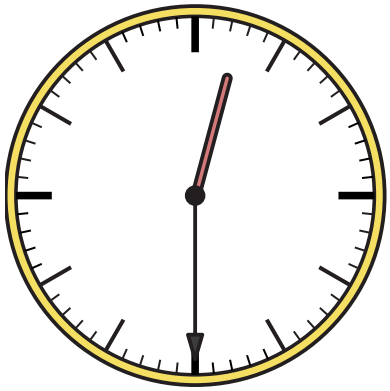

12:30

8) 6:45

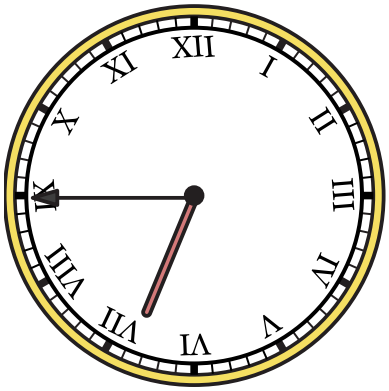

9) 1:15

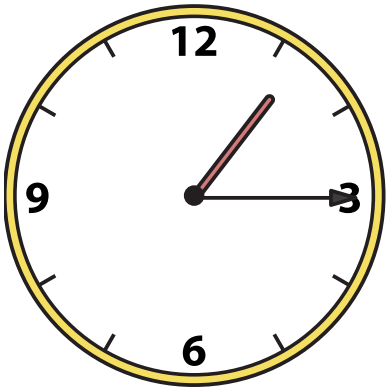

1-9	89	78	67	56	44	33	22	11	0