Draw the hour and minute hand on the clocks so they represent the time shown.

1) 3:15

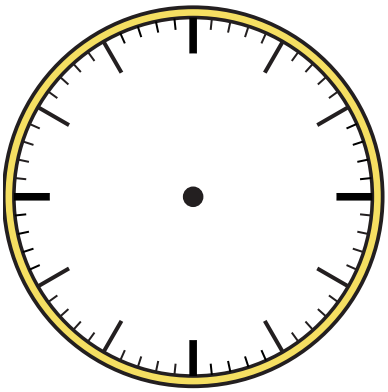

2)

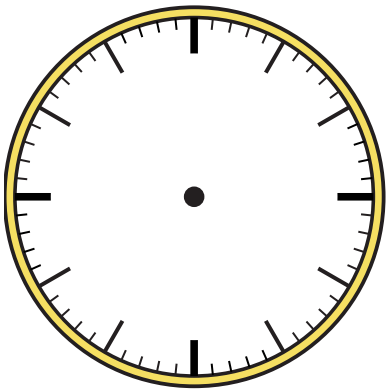

11:30

3)

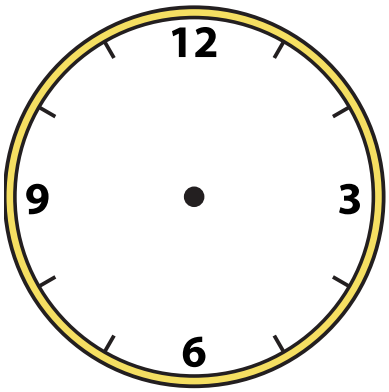

11:45

4) 9:15

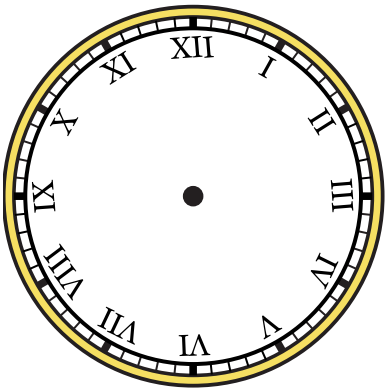

5) 7:30

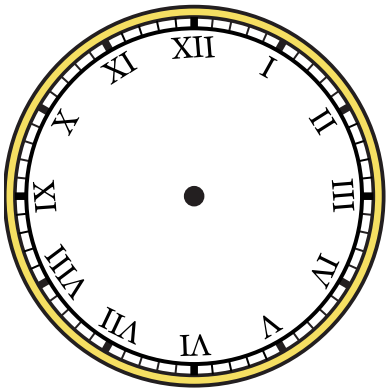

6) 1:30

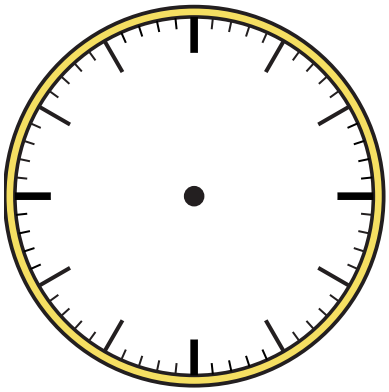

7)

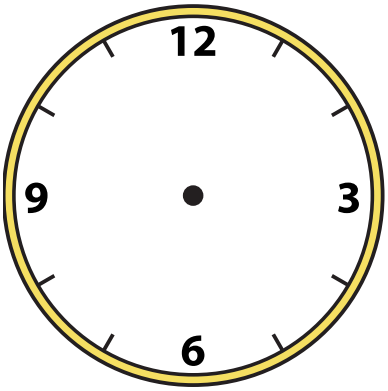

12:15

8) 8:45

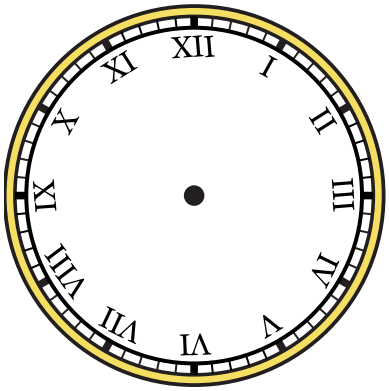

9) 3:00

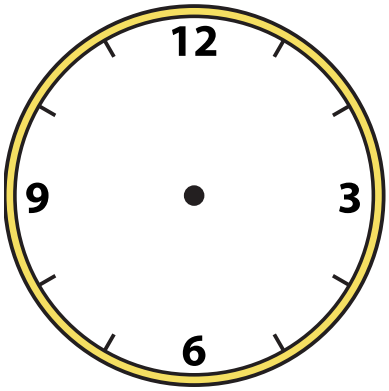

1-9	89	78	67	56	44	33	22	11	0

Draw the hour and minute hand on the clocks so they represent the time shown.

1) 3:15

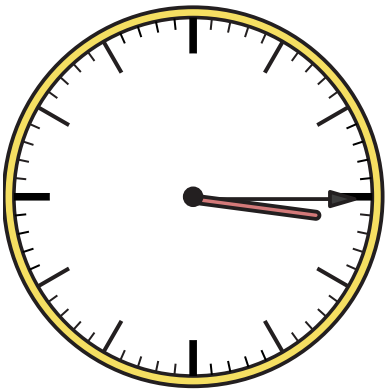

2)

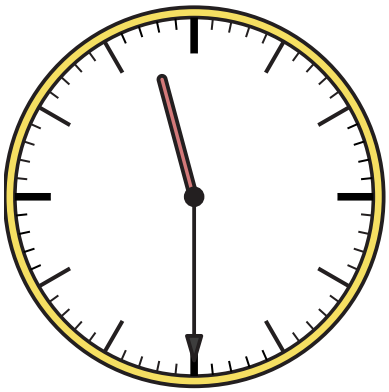

11:30

3)

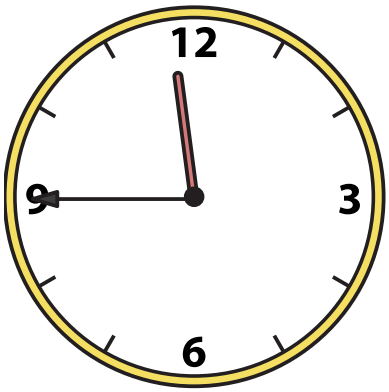

11:45

4) 9:15

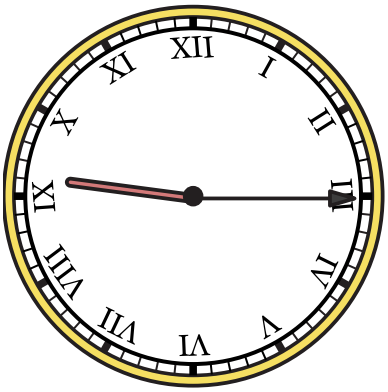

5) 7:30

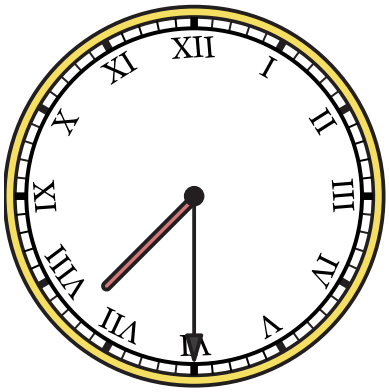

6) 1:30

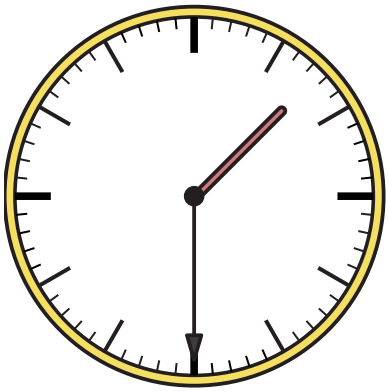

7)

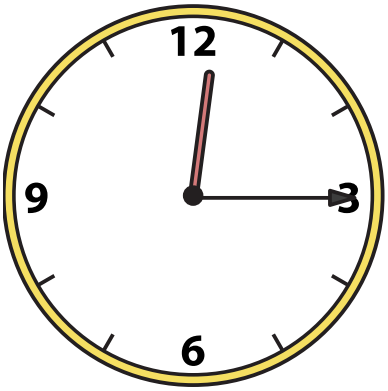

12:15

8) 8:45

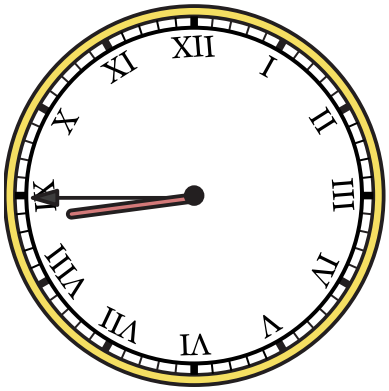

9) 3:00

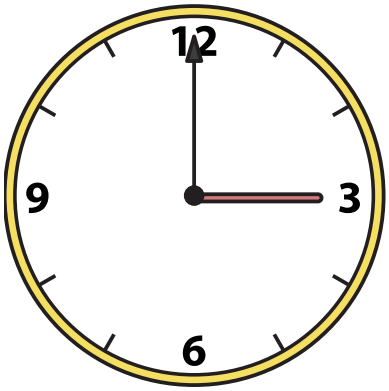

1-9	89	78	67	56	44	33	22	11	0