Draw the hour and minute hand on the clocks so they represent the time shown.

1) 9:15

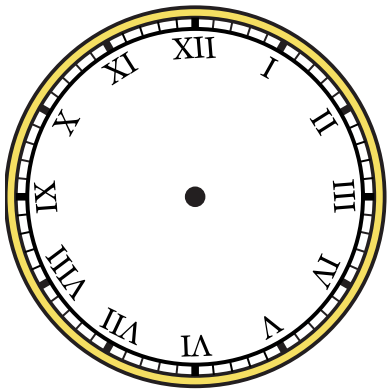

2)

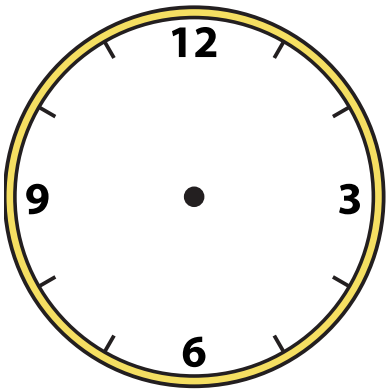

10:45

3)

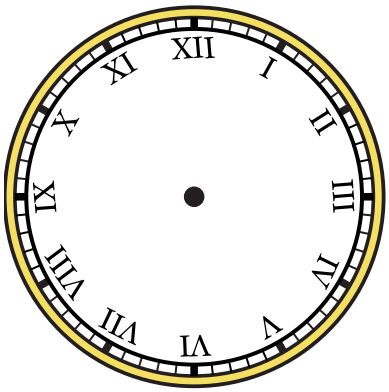

10:15

4) 5:30

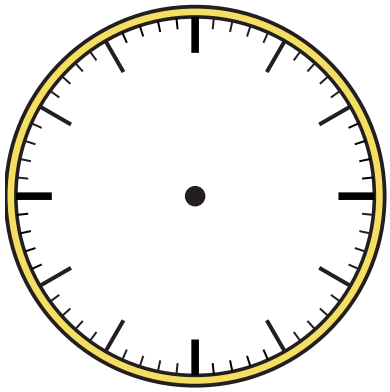

5) 9:30

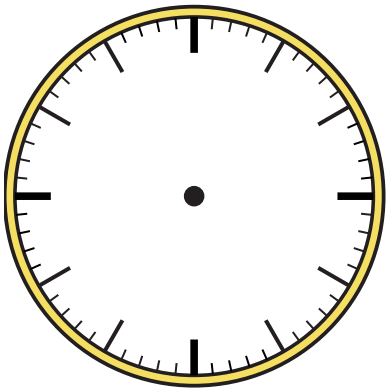

6) 3:00

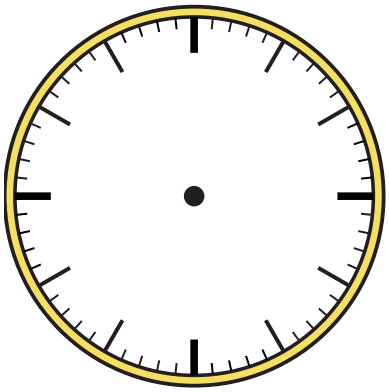

7) 9:45

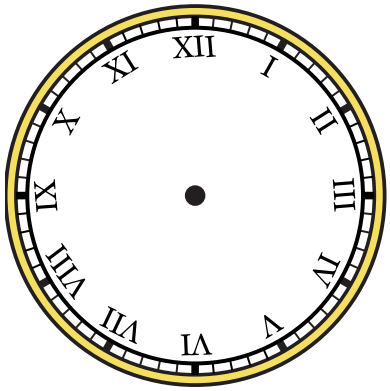

8) 7:30

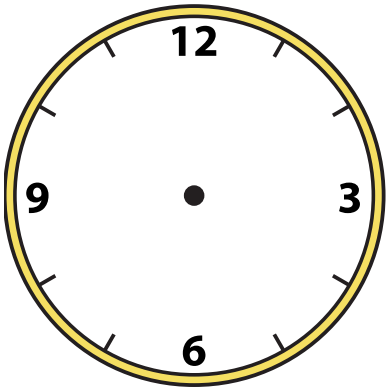

9) 1:00

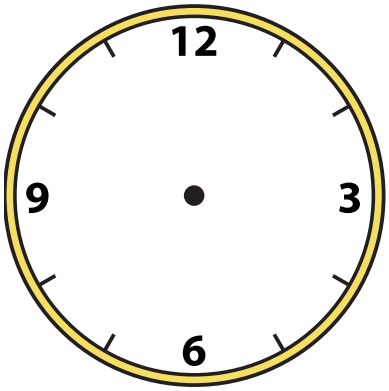

1-9	89	78	67	56	44	33	22	11	0

Draw the hour and minute hand on the clocks so they represent the time shown.

1) 9:15

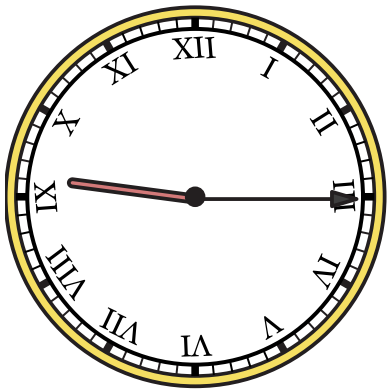

2)

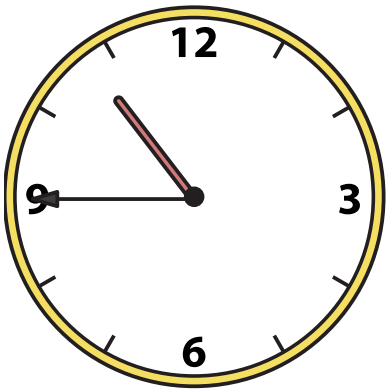

10:45

3)

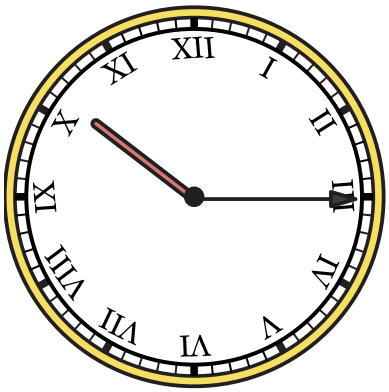

10:15

4) 5:30

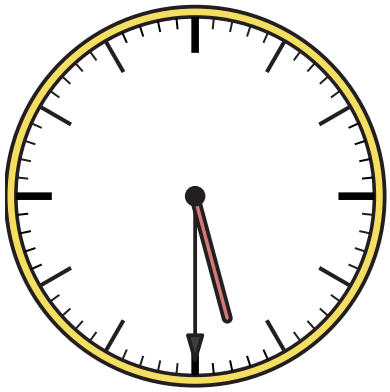

5) 9:30

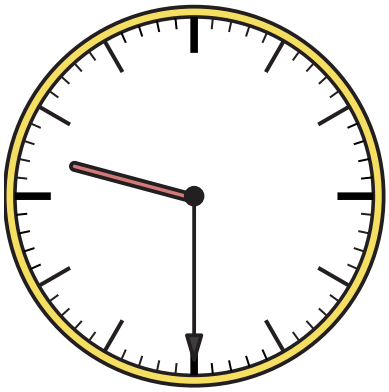

6) 3:00

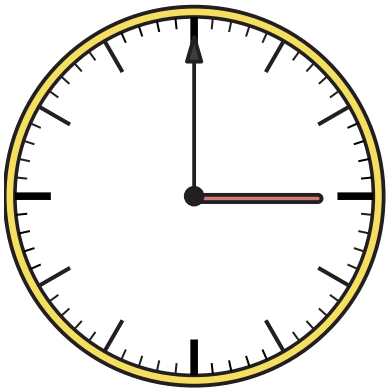

7) 9:45

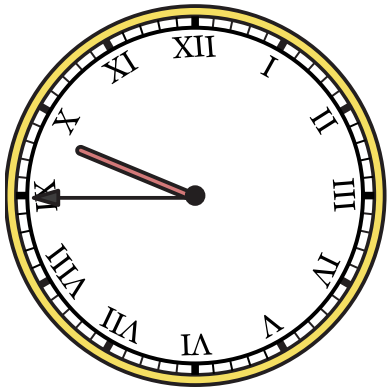

8) 7:30

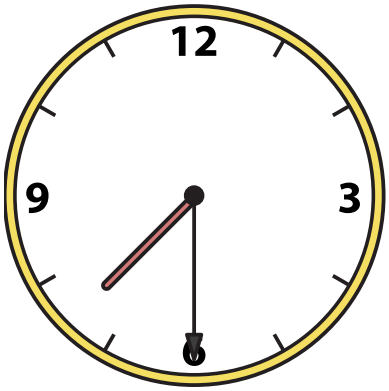

9) 1:00

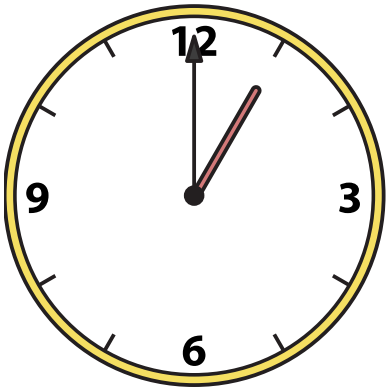

1-9	89	78	67	56	44	33	22	11	0