Draw the hour and minute hand on the clocks so they represent the time shown.

1) 6:00

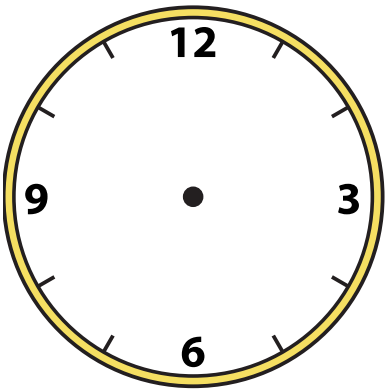

2) 9:15

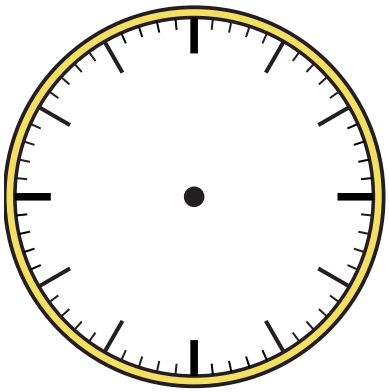

3) 1:00

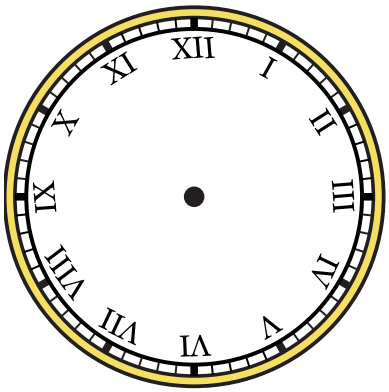

4) 5:00

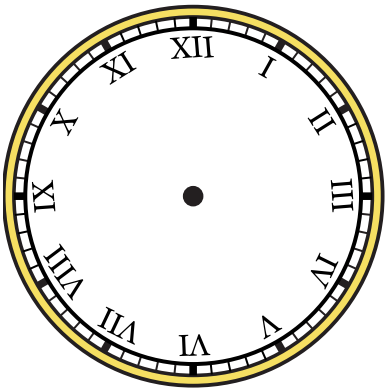

5) 1:30

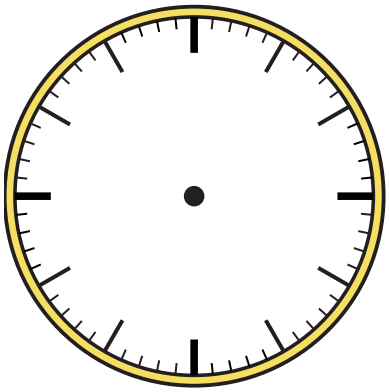

6)

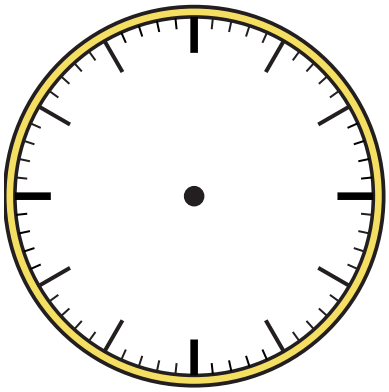

12:30

7)

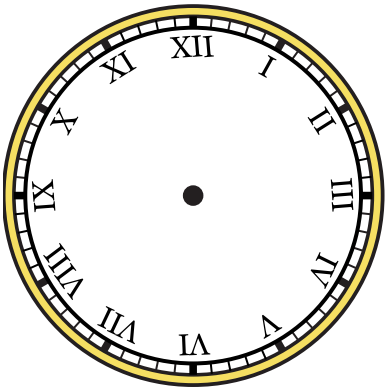

11:45

8) 6:15

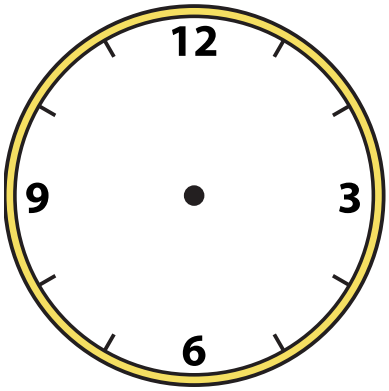

9) 1:45

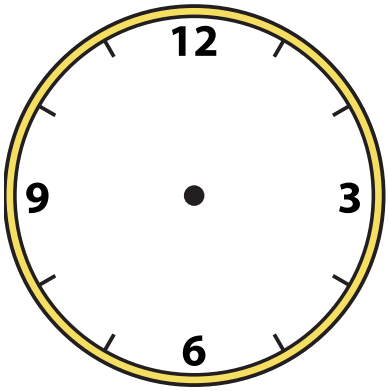

1-9	89	78	67	56	44	33	22	11	0

Draw the hour and minute hand on the clocks so they represent the time shown.

1) 6:00

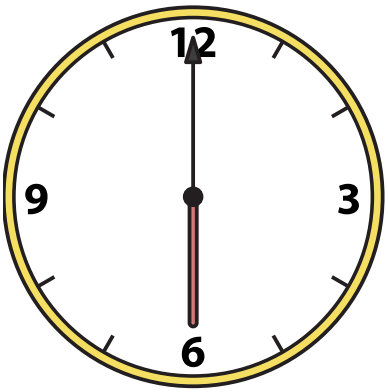

2) 9:15

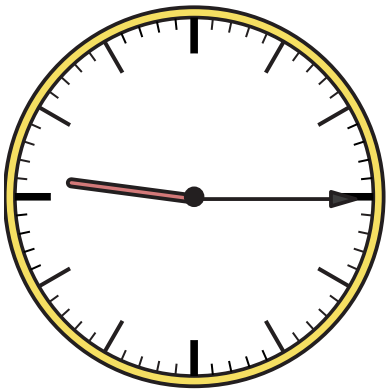

3) 1:00

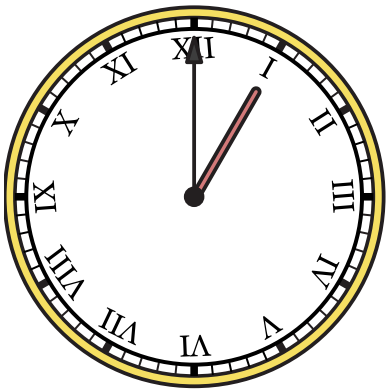

4) 5:00

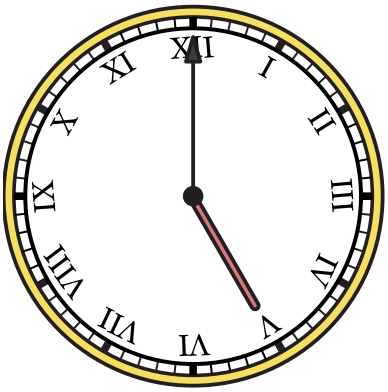

5) 1:30

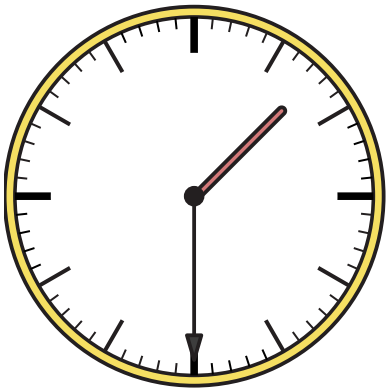

6)

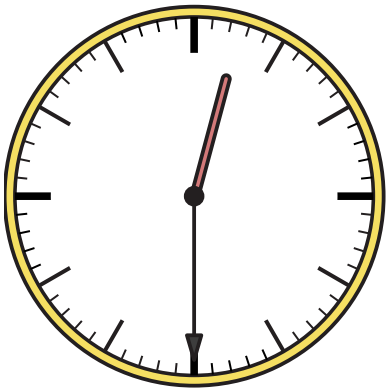

12:30

7)

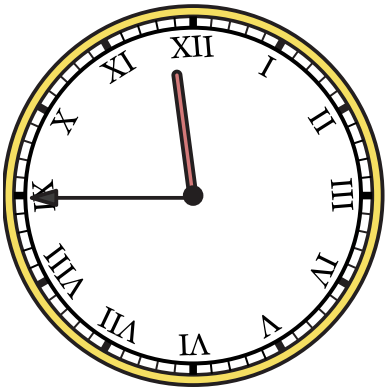

11:45

8) 6:15

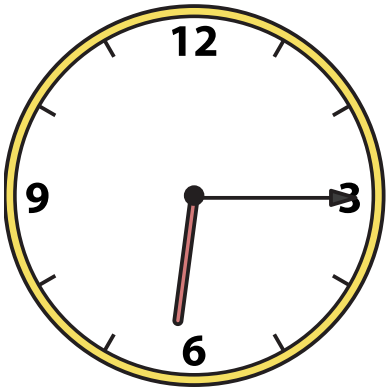

9) 1:45

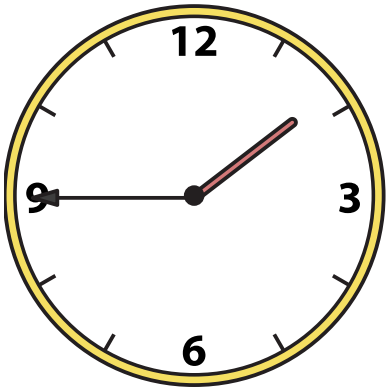

1-9	89	78	67	56	44	33	22	11	0