Rewriting Multiplication Problems

Name:

Determine how you would express the groups shown as a multiplication problem.

Ex)

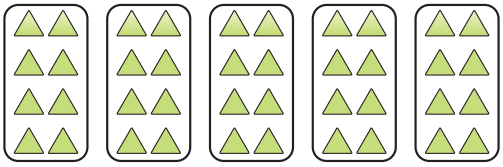

1)

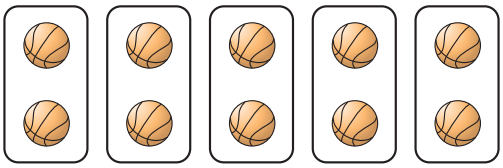

2)

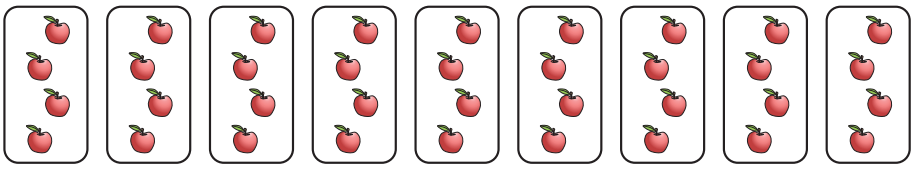

3)

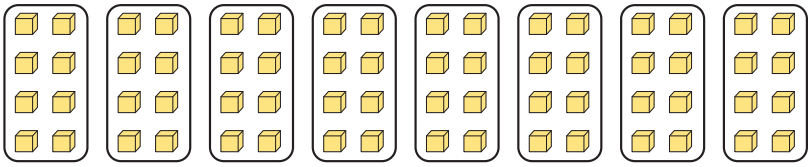

4)

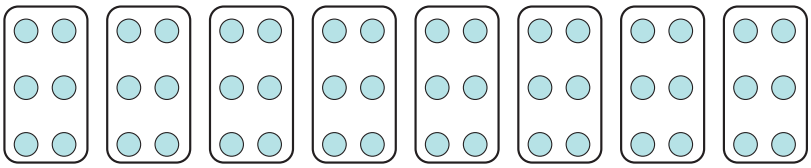

5)

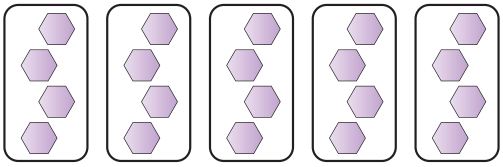

6)

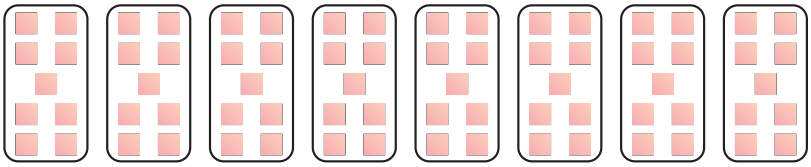

7)

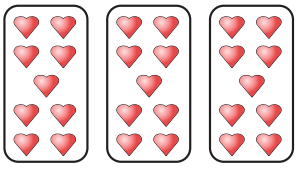

8)

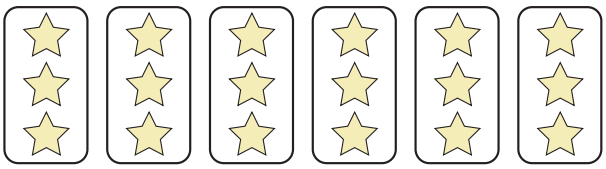

9)

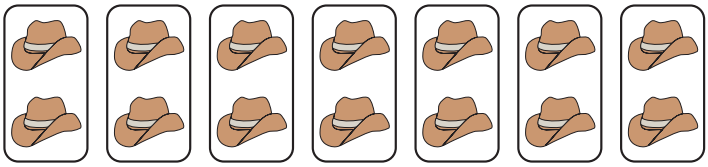

Answers

Ex. 5×8

1. _____
2. _____
3. _____
4. _____
5. _____
6. _____
7. _____
8. _____
9. _____

1-9	89	78	67	56	44	33	22	11	0

Rewriting Multiplication Problems

Name: **Answer Key**

Determine how you would express the groups shown as a multiplication problem.

Ex)

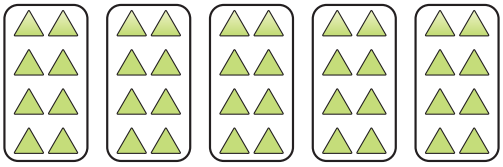

1)

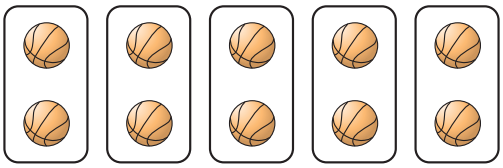

2)

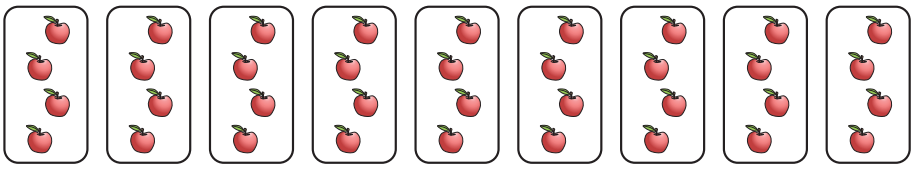

3)

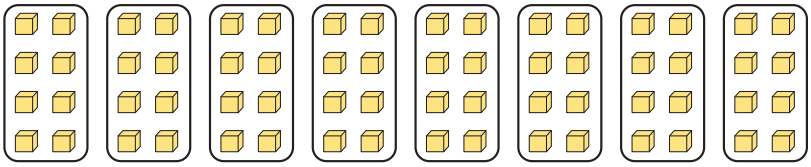

4)

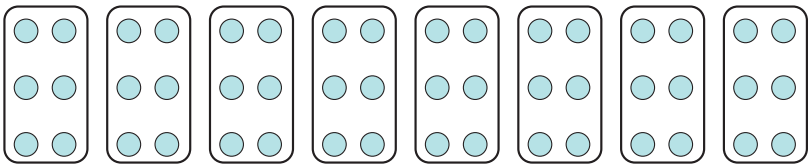

5)

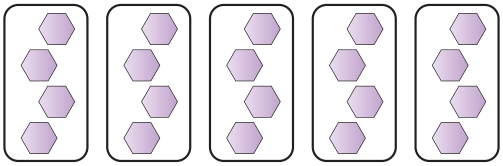

6)

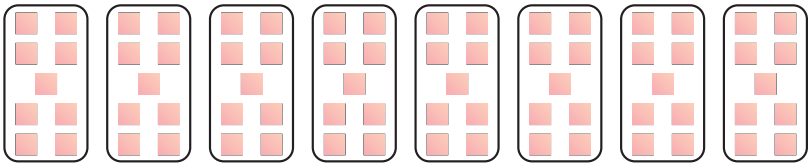

7)

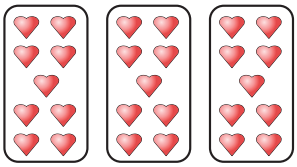

8)

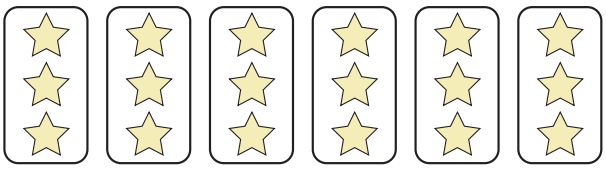

9)

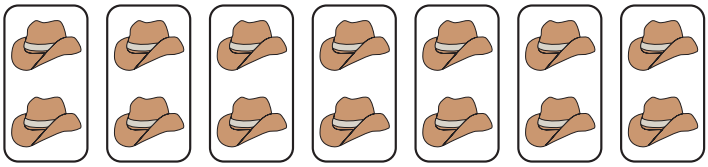

Answers

Ex.	5×8
1.	5×2
2.	9×4
3.	8×8
4.	8×6
5.	5×4
6.	8×9
7.	3×9
8.	6×3
9.	7×2

1-9	89	78	67	56	44	33	22	11	0

Rewriting Multiplication Problems

Name:

Determine how you would express the groups shown as a multiplication problem.

5×4	3×9	~~5×8~~
8×8	6×3	5×2
9×4	8×6	8×9

Ex)

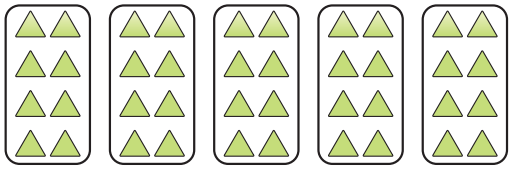

1)

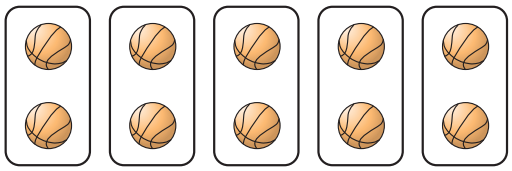

2)

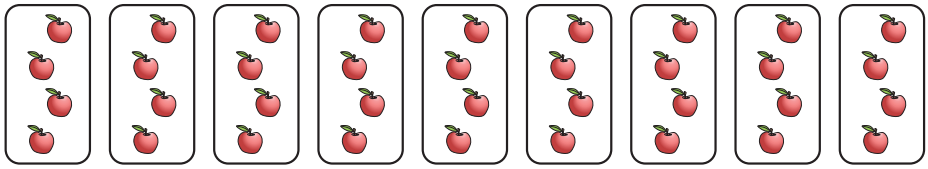

3)

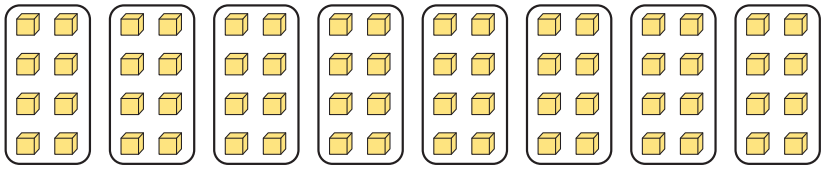

4)

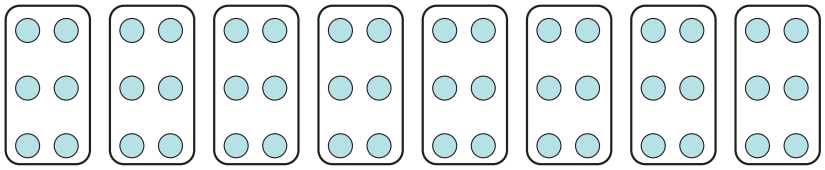

5)

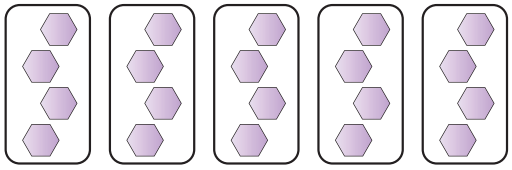

6)

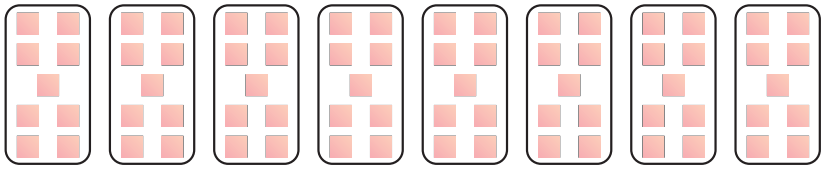

7)

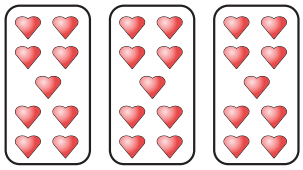

8)

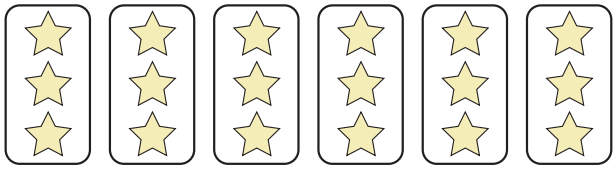

Answers

Ex. 5×8

1. _____
2. _____
3. _____
4. _____
5. _____
6. _____
7. _____
8. _____

1-8	88	75	63	50	38	25	13	0