Rewriting Multiplication Problems

Name:

Determine how you would express the groups shown as a multiplication problem.

Ex)

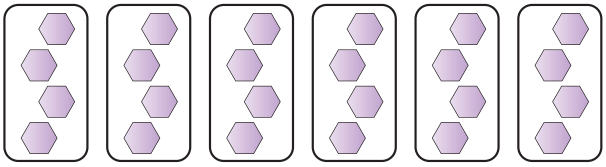

1)

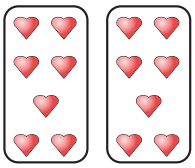

2)

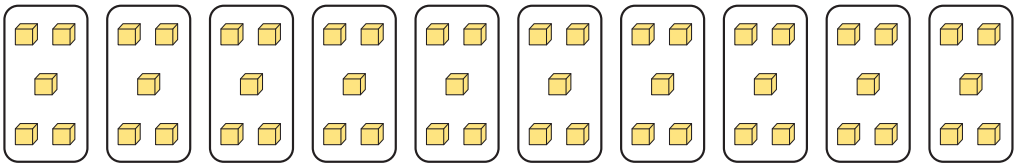

3)

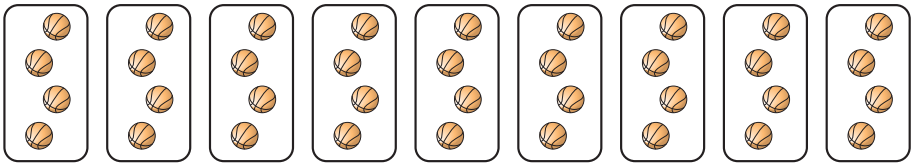

4)

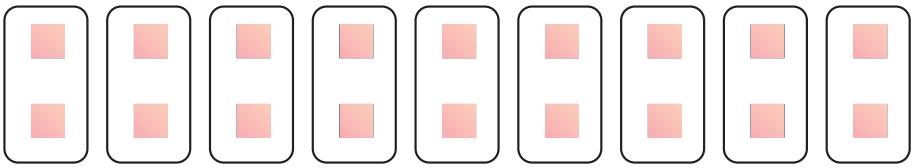

5)

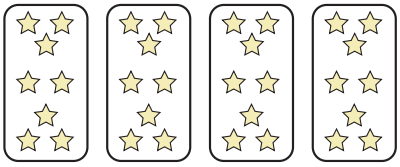

6)

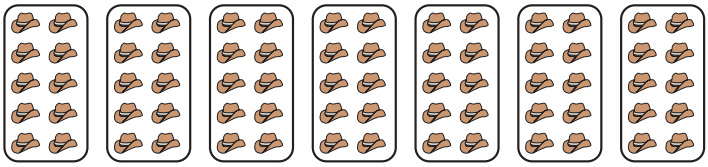

7)

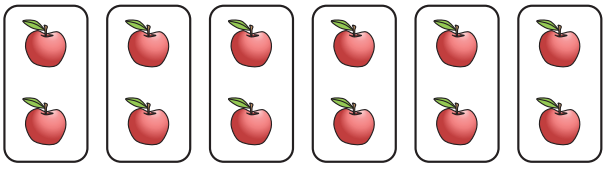

8)

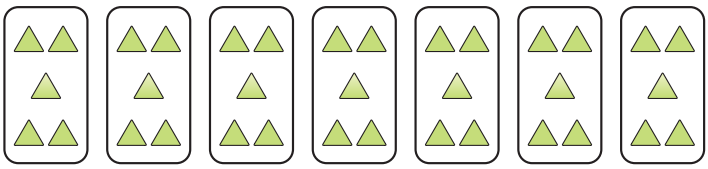

9)

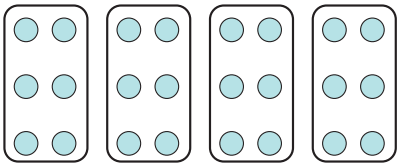

Answers

Ex. 6×4

1. _____
2. _____
3. _____
4. _____
5. _____
6. _____
7. _____
8. _____
9. _____

1-9	89	78	67	56	44	33	22	11	0

Rewriting Multiplication Problems

Name: **Answer Key**

Determine how you would express the groups shown as a multiplication problem.

Ex)

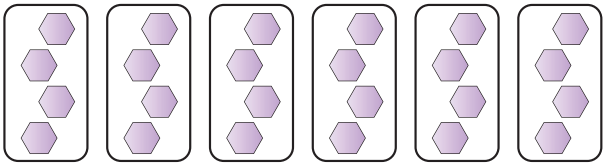

1)

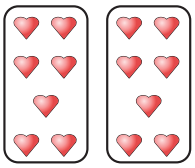

2)

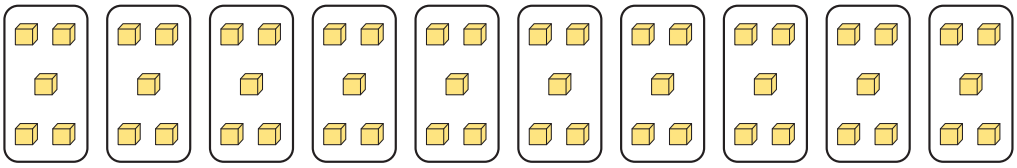

3)

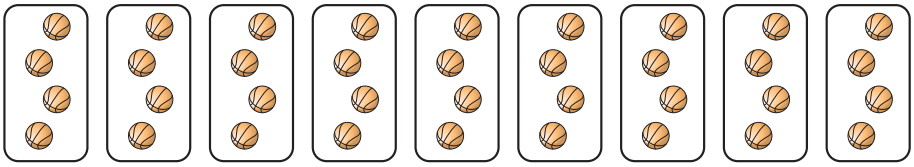

4)

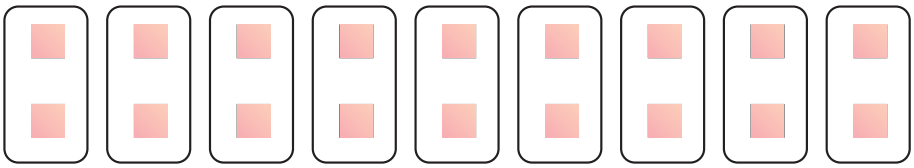

5)

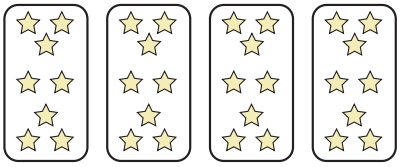

6)

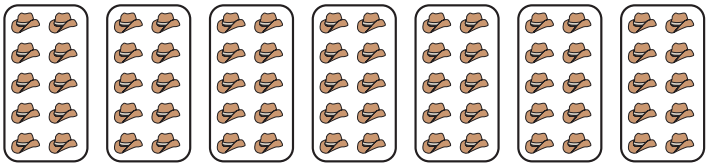

7)

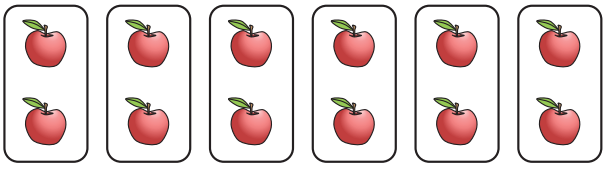

8)

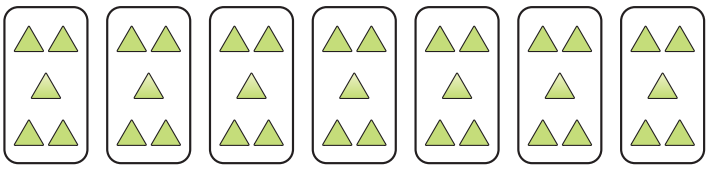

9)

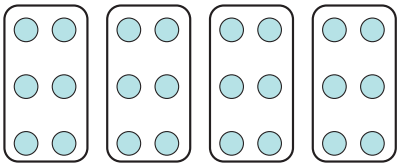

Answers

Ex. 6×4

1. 2×7
2. 10×5
3. 9×4
4. 9×2
5. 4×8
6. 7×10
7. 6×2
8. 7×5
9. 4×6

1-9	89	78	67	56	44	33	22	11	0

Rewriting Multiplication Problems

Name:

Determine how you would express the groups shown as a multiplication problem.

4×8	10×5	7×10
9×4	2×7	~~6×4~~
6×2	9×2	7×5

Ex)

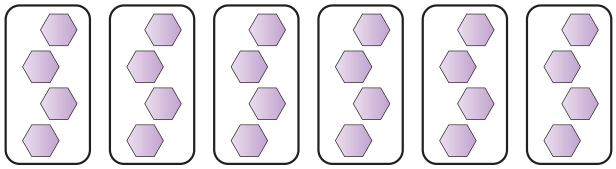

1)

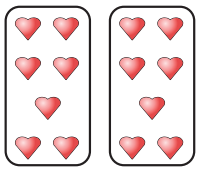

2)

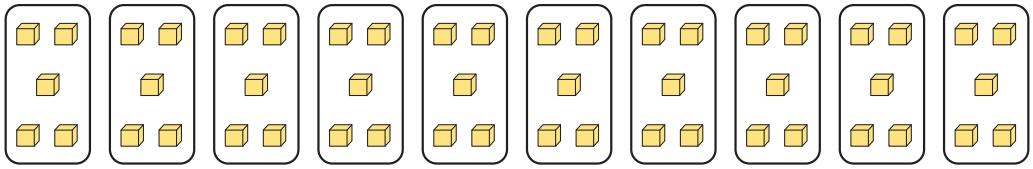

3)

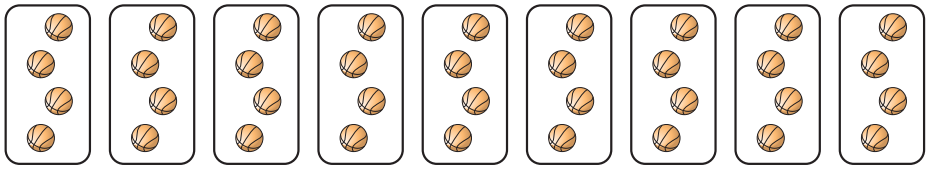

4)

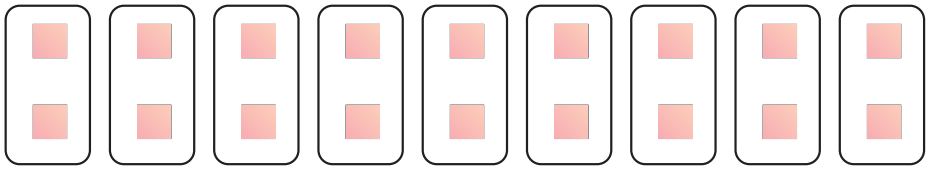

5)

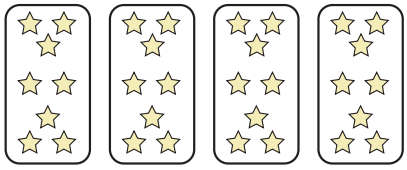

6)

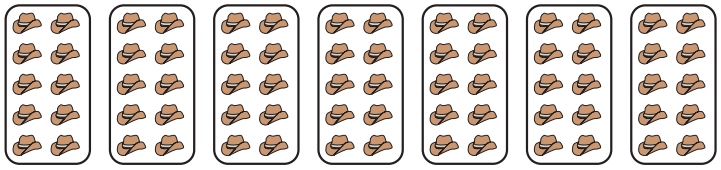

7)

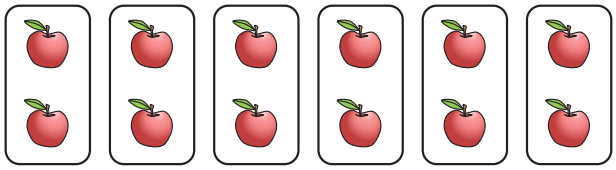

8)

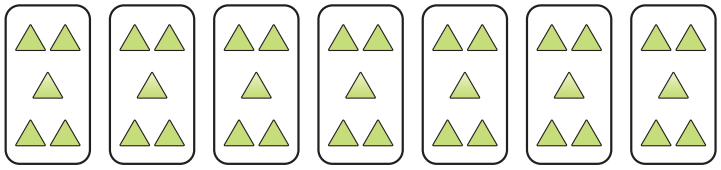

Answers

Ex. 6×4

1. _____
2. _____
3. _____
4. _____
5. _____
6. _____
7. _____
8. _____

1-8	88	75	63	50	38	25	13	0