Finding More and Less

Name:

Compare the number of shapes.

1)

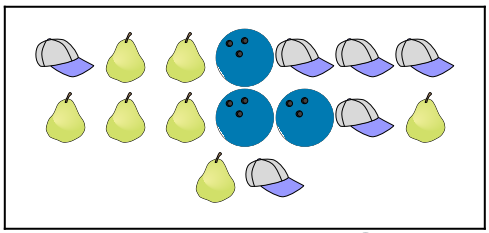

Are there less or less ?

A.

B.

2)

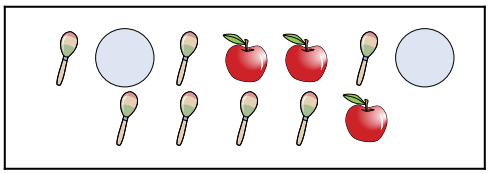

Are there less or less ?

A.

B.

3)

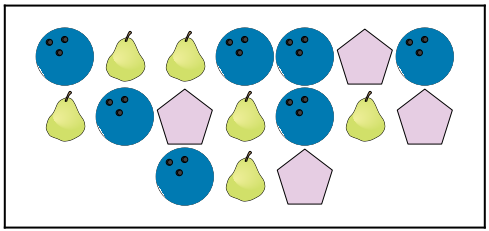

Are there more or more ?

A.

B.

4)

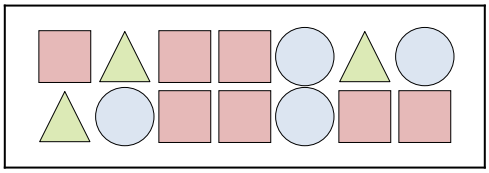

Are there more or more ?

A.

B.

5)

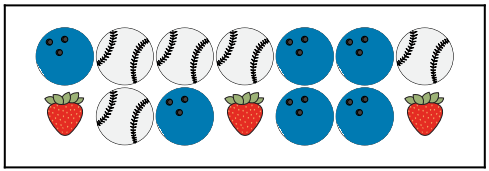

Are there more or more ?

A.

B.

6)

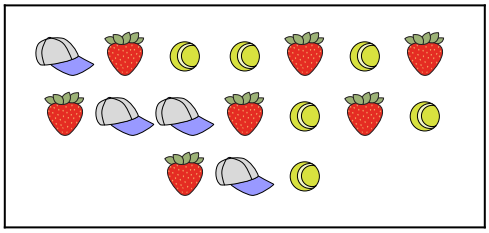

Are there less or less ?

A.

B.

Answers

1. _____

2. _____

3. _____

4. _____

5. _____

6. _____

1-6	83	67	50	33	17	0

Name: **Answer Key**

Compare the number of shapes.

1)

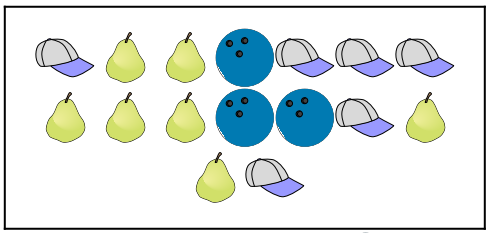

Are there less 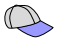 or less 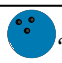 ?

A. 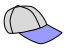

B. 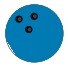

2)

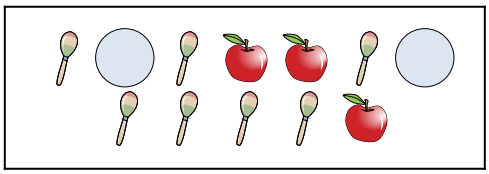

Are there less 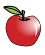 or less 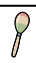 ?

A. 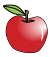

B. 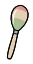

3)

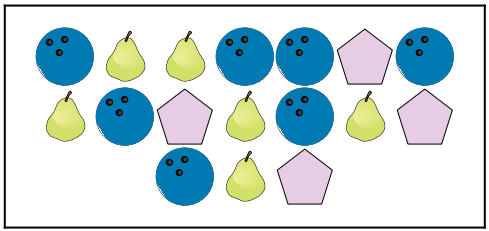

Are there more 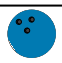 or more 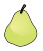 ?

A. 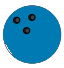

B. 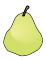

4)

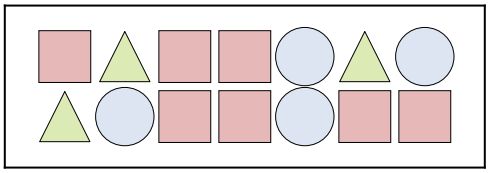

Are there more 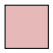 or more 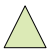 ?

A. 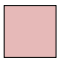

B. 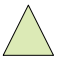

5)

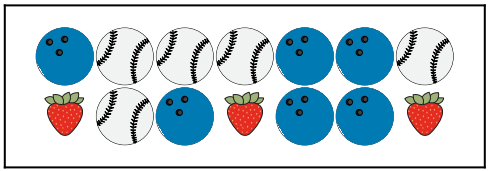

Are there more 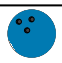 or more 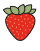 ?

A. 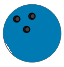

B. 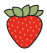

6)

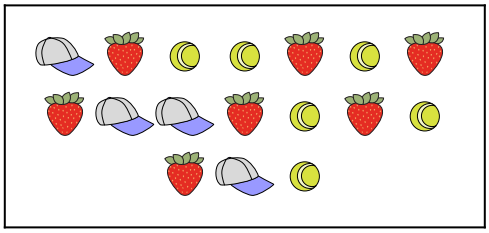

Are there less 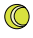 or less 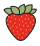 ?

A. 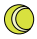

B. 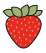

Answers

1. **B**
2. **A**
3. **A**
4. **A**
5. **A**
6. **A**

1-6	83	67	50	33	17	0