Creating Clocks Name:

Draw the hour and minute hand on the clock so it represents the time shown.

1) 2:55

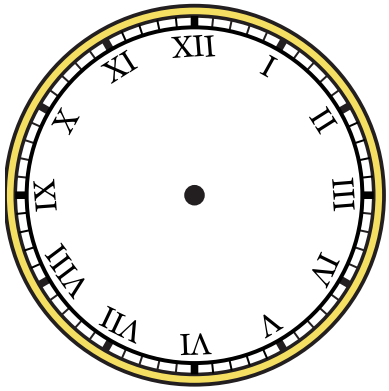

2) 2:20

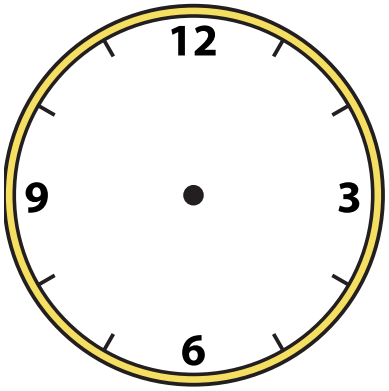

3) 8:00

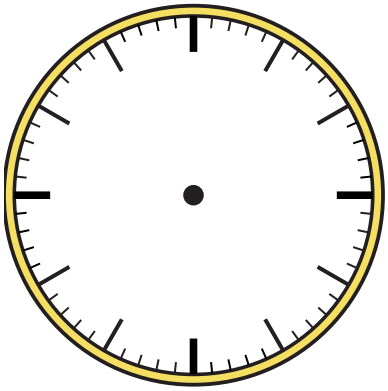

4) 4:25

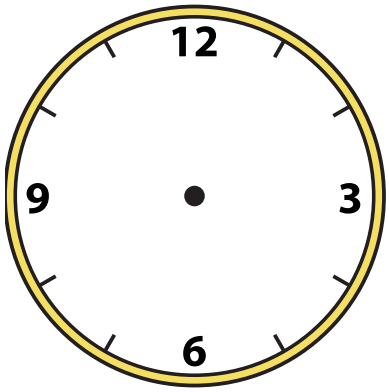

5)

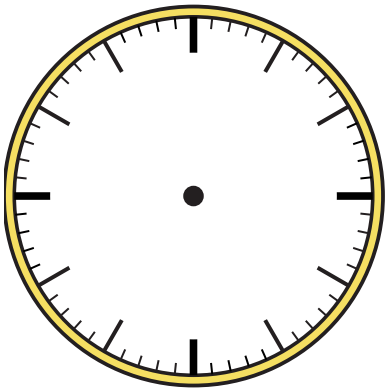

10:50

6)

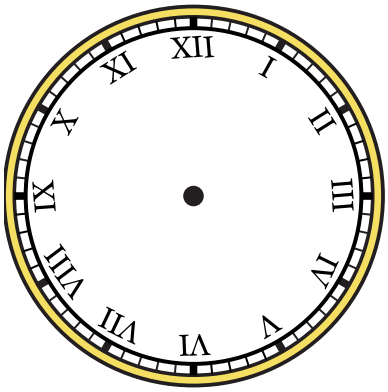

11:20

7) 4:20

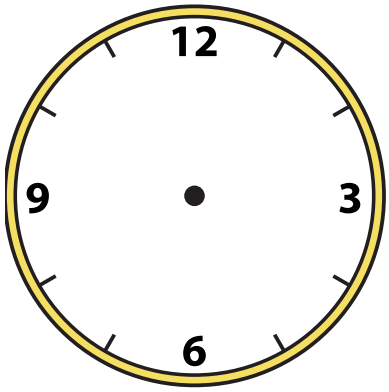

8) 5:40

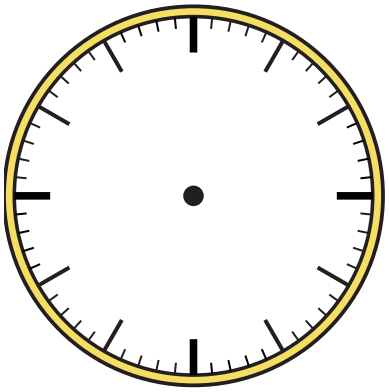

9)

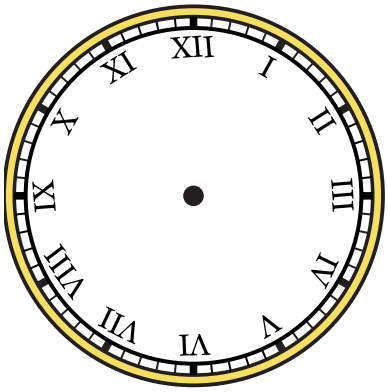

12:25

1-9	89	78	67	56	44	33	22	11	0

Creating Clocks Name: **Answer Key**

Draw the hour and minute hand on the clock so it represents the time shown.

1) 2:55

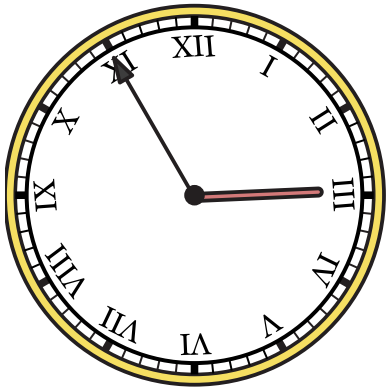

2) 2:20

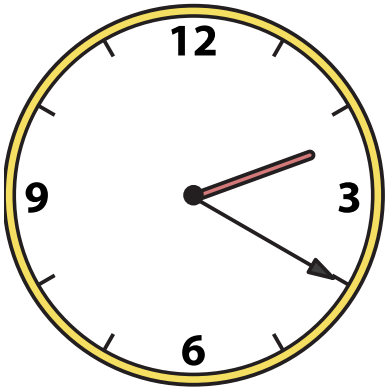

3) 8:00

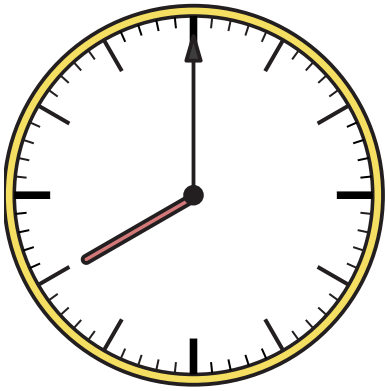

4) 4:25

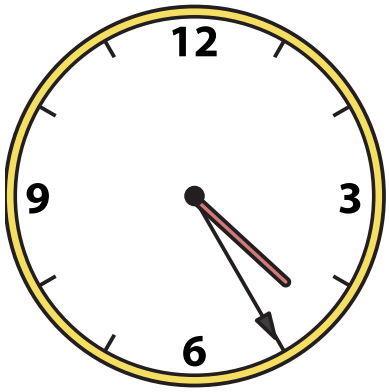

5)

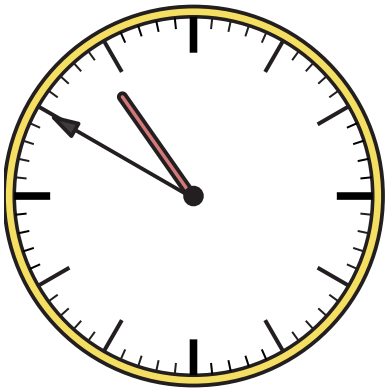

10:50

6)

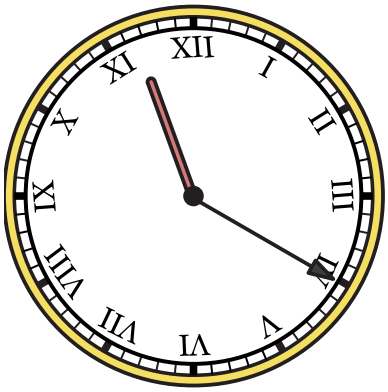

11:20

7) 4:20

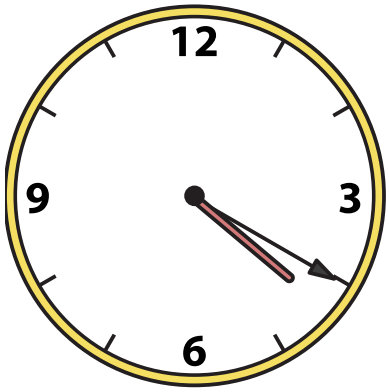

8) 5:40

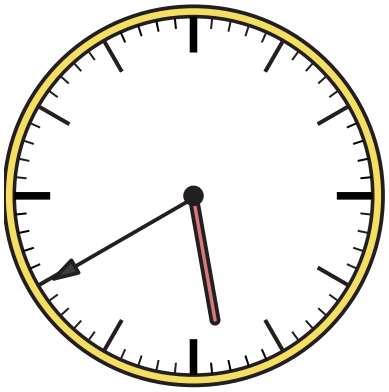

9)

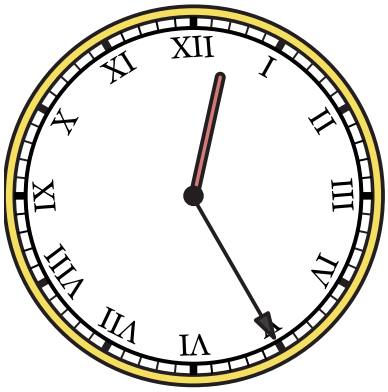

12:25