Creating Clocks Name:

Draw the hour and minute hand on the clock so it represents the time shown.

1) 7:30

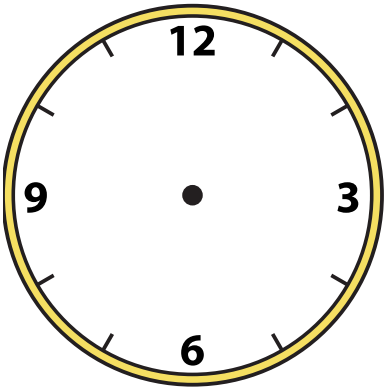

2) 3:30

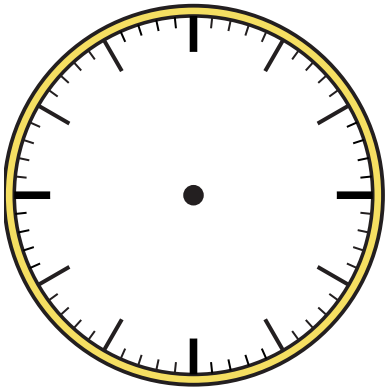

3) 6:30

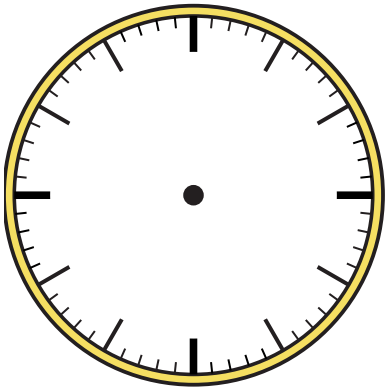

4)

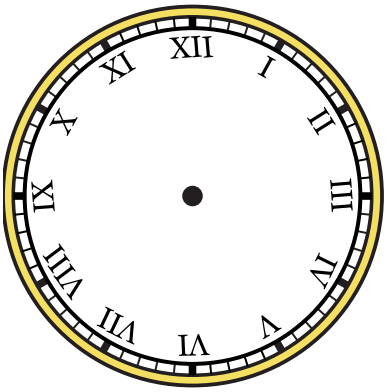

10:15

5)

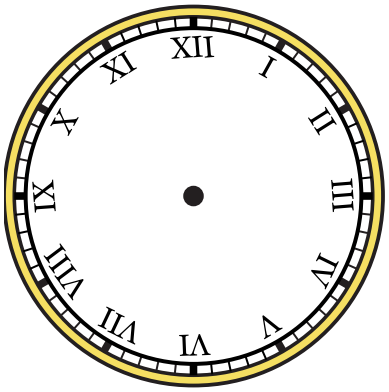

10:45

6) 3:15

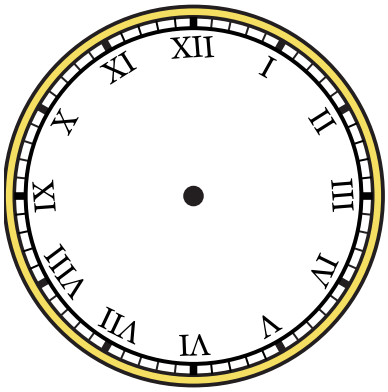

7)

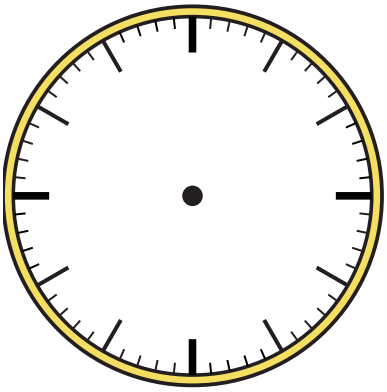

12:15

8) 4:00

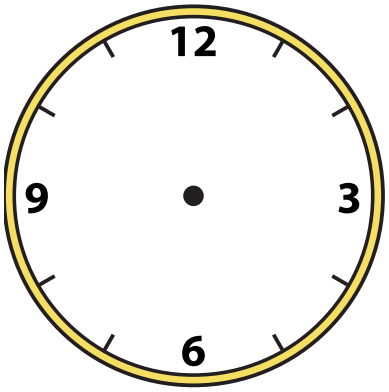

9) 5:00

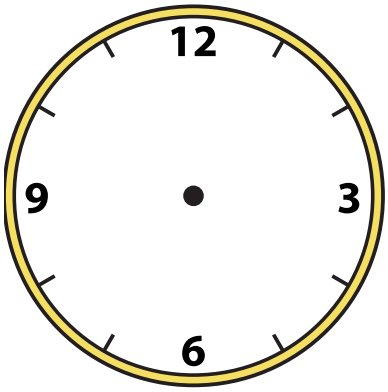

Creating Clocks Name: **Answer Key**

Draw the hour and minute hand on the clock so it represents the time shown.

1) 7:30

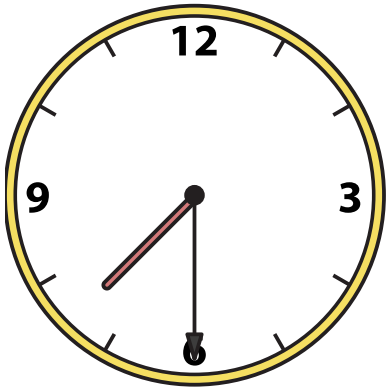

2) 3:30

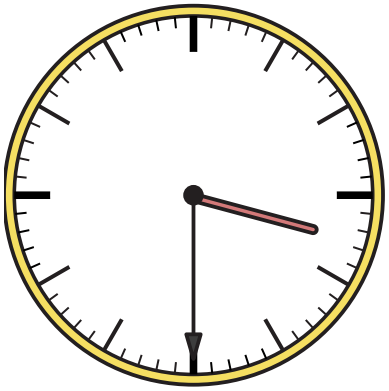

3) 6:30

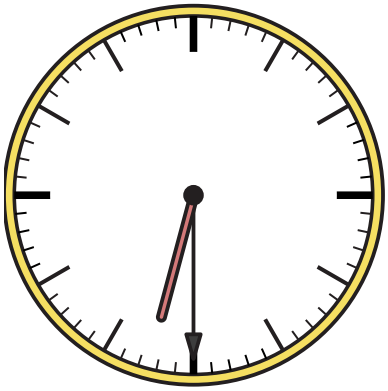

4)

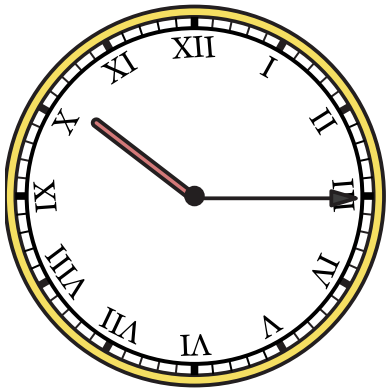

10:15

5)

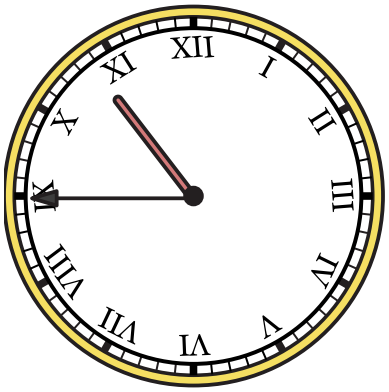

10:45

6) 3:15

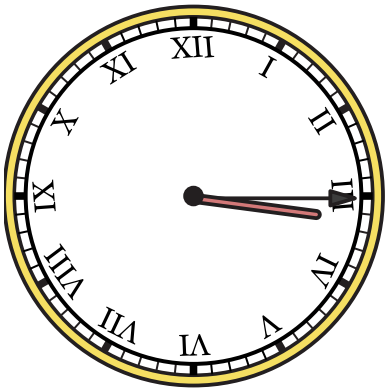

7)

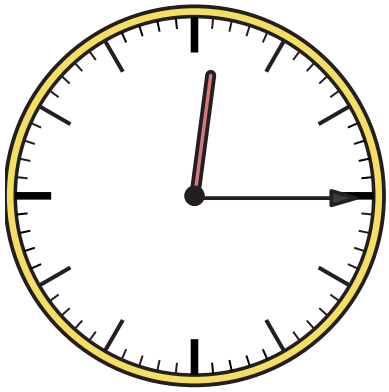

12:15

8) 4:00

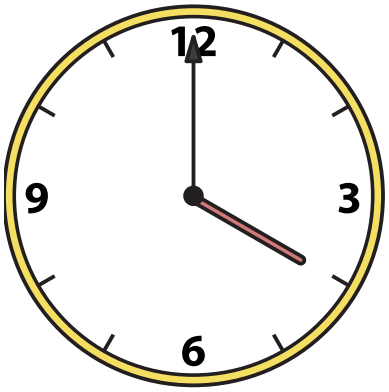

9) 5:00

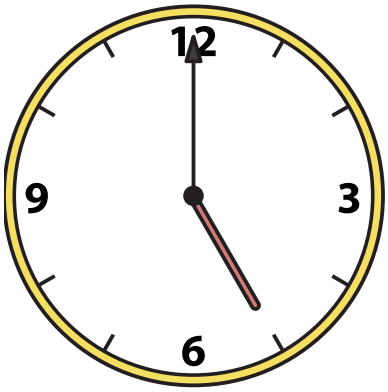