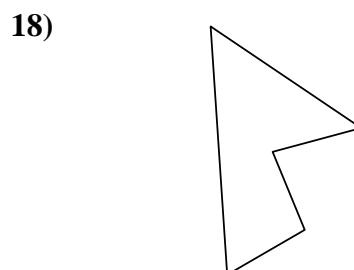
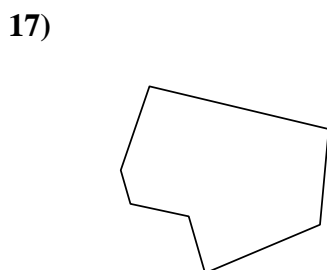
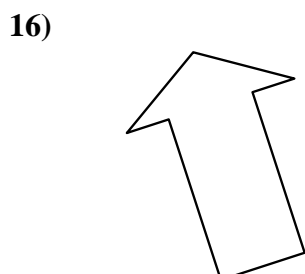
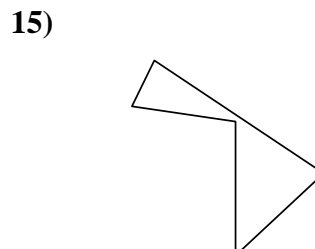
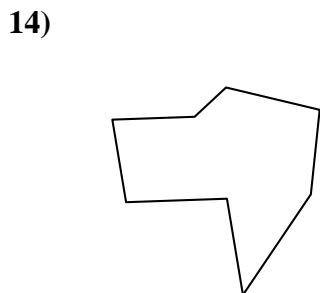
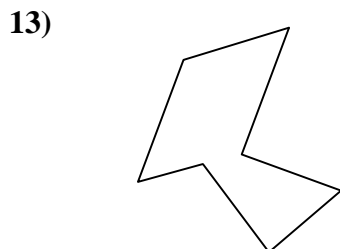
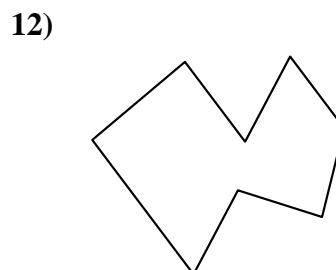
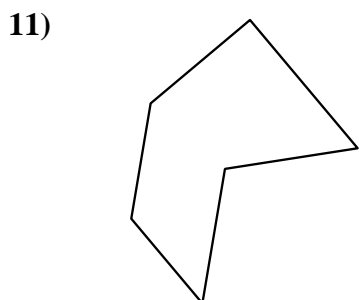
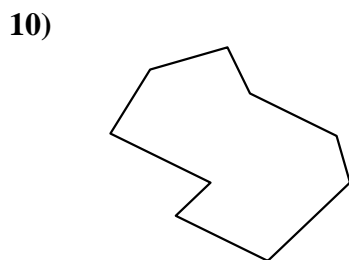
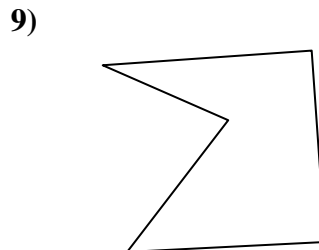
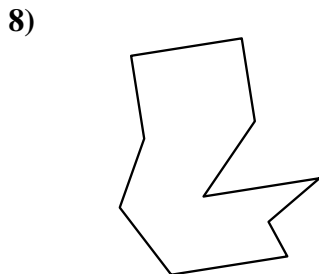
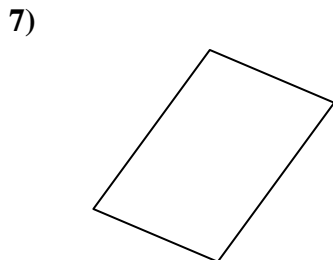
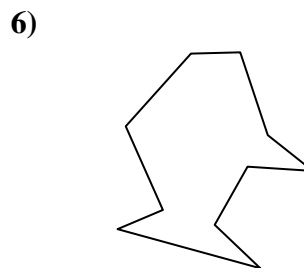
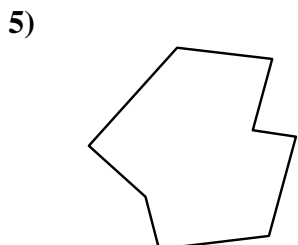
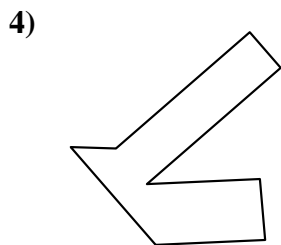
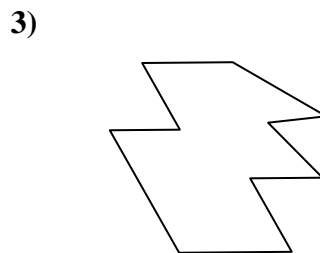
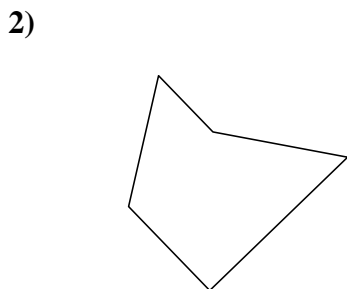
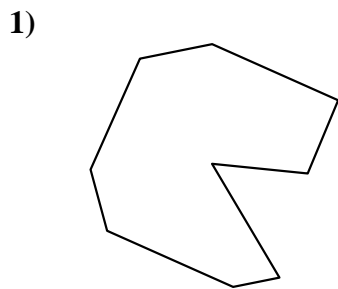




Identify the type of shape shown.

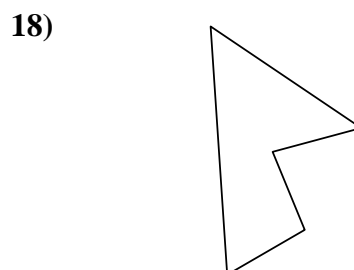
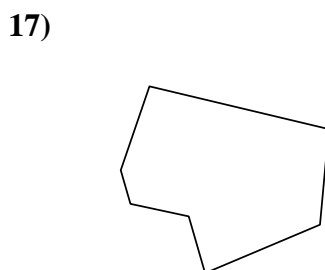
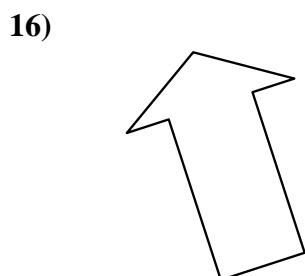
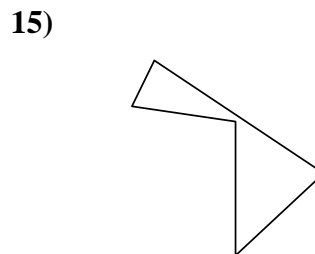
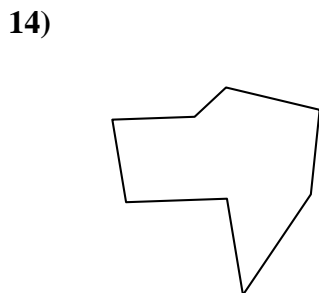
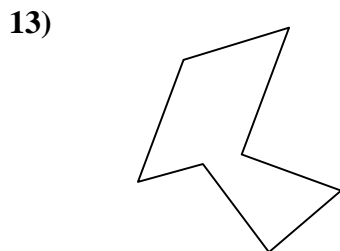
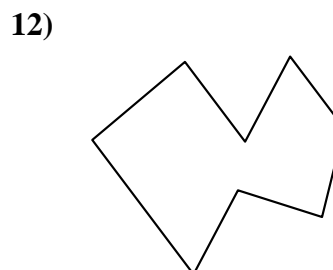
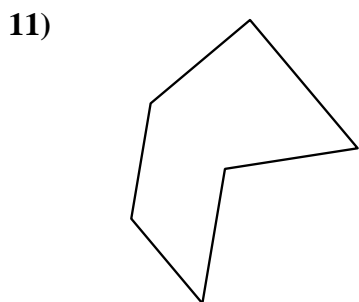
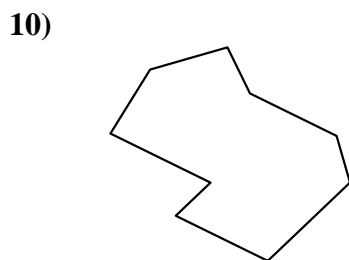
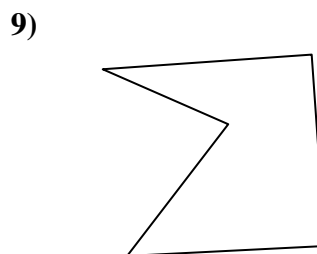
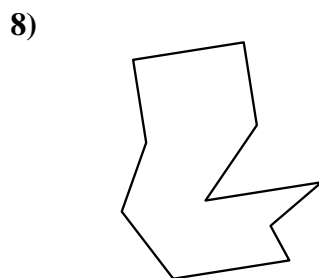

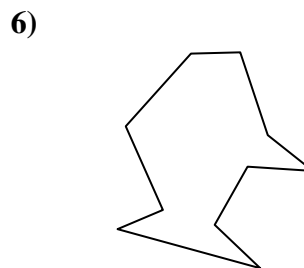
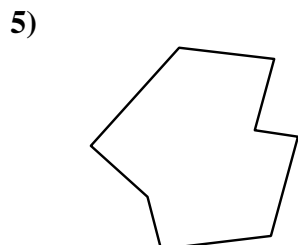
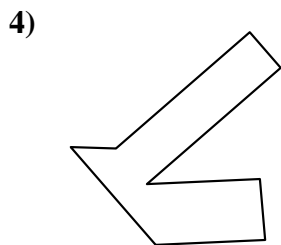
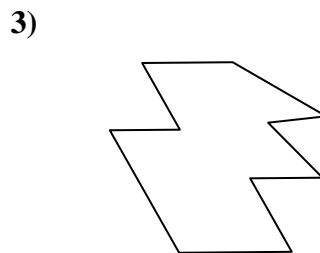
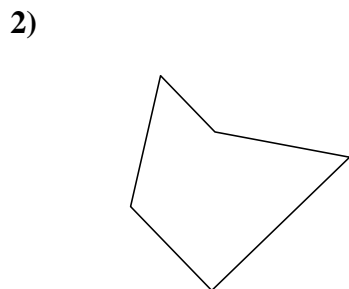
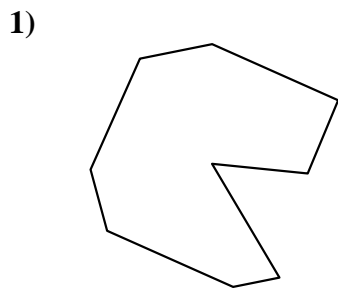
Answers



- 1. \_\_\_\_\_
- 2. \_\_\_\_\_
- 3. \_\_\_\_\_
- 4. \_\_\_\_\_
- 5. \_\_\_\_\_
- 6. \_\_\_\_\_
- 7. \_\_\_\_\_
- 8. \_\_\_\_\_
- 9. \_\_\_\_\_
- 10. \_\_\_\_\_
- 11. \_\_\_\_\_
- 12. \_\_\_\_\_
- 13. \_\_\_\_\_
- 14. \_\_\_\_\_
- 15. \_\_\_\_\_
- 16. \_\_\_\_\_
- 17. \_\_\_\_\_
- 18. \_\_\_\_\_
- 19. \_\_\_\_\_
- 20. \_\_\_\_\_
- 21. \_\_\_\_\_



Identify the type of shape shown.



Answers

1. nonagon

2. pentagon

3. decagon

4. octagon

5. octagon

6. decagon

7. quadrilateral

8. decagon

9. pentagon

10. nonagon

11. hexagon

12. octagon

13. heptagon

14. octagon

15. pentagon

16. heptagon

17. heptagon

18. pentagon

19. nonagon

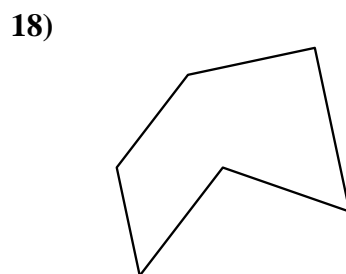
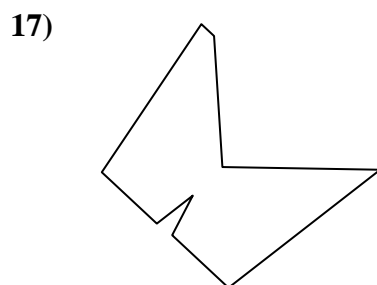

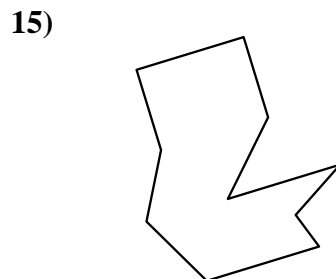
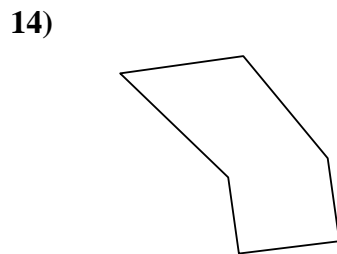
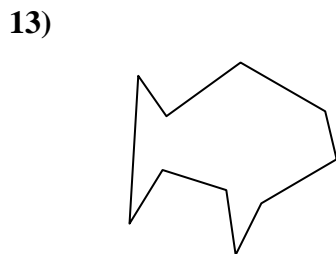
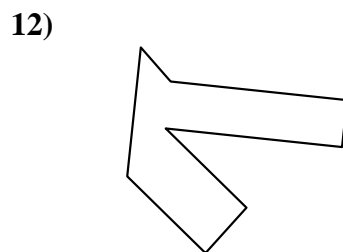
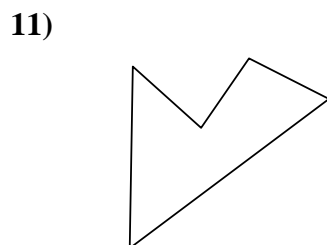
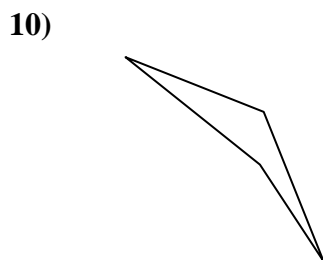
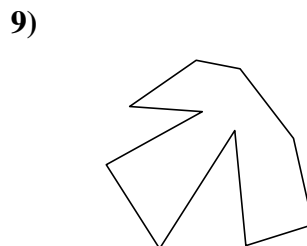
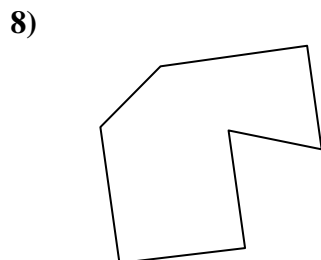
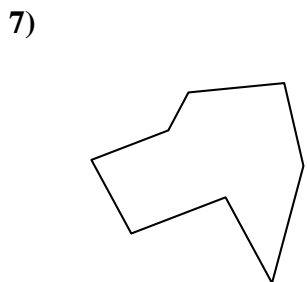

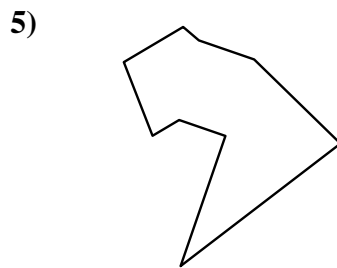
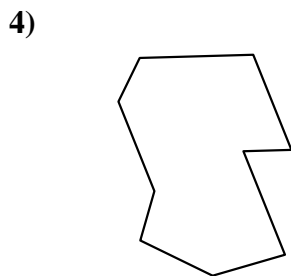
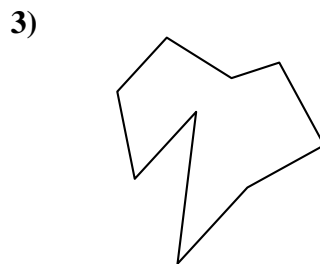
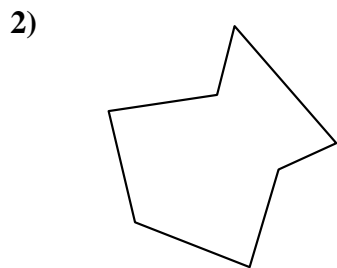
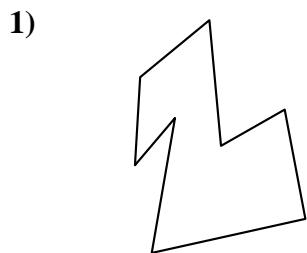
20. nonagon

21. pentagon



Identify the type of shape shown.

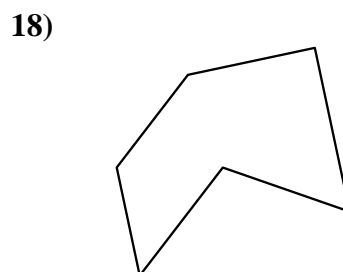
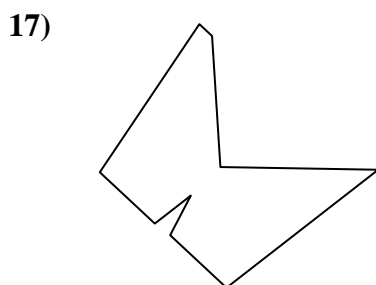

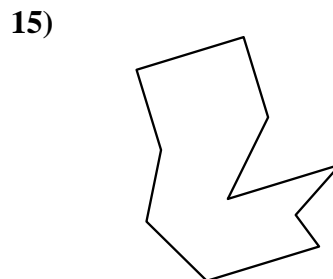
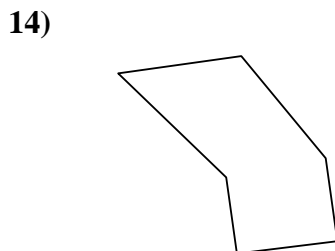
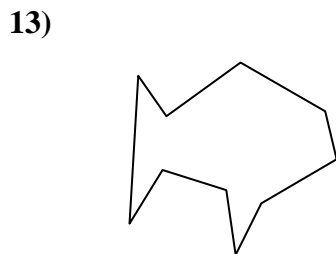
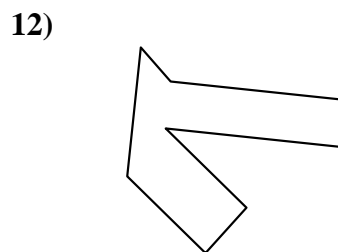
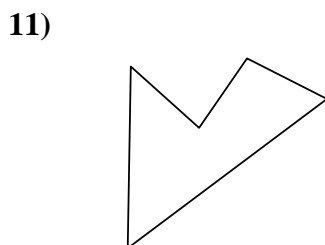
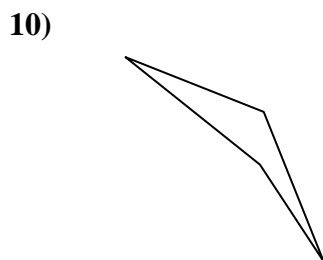

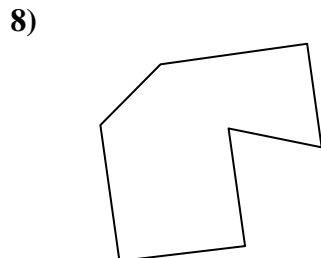
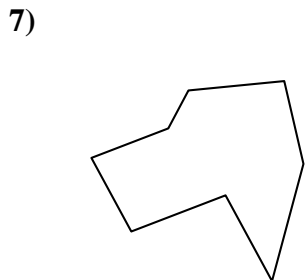


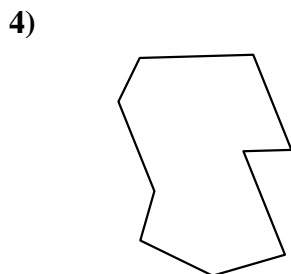

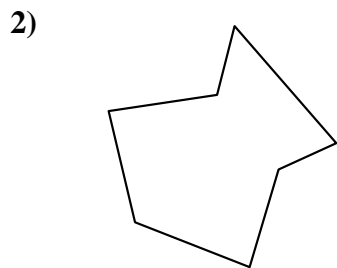
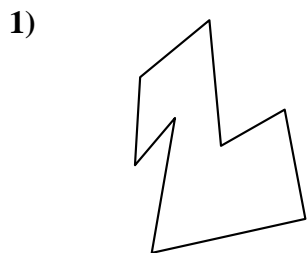
Answers



- 1. \_\_\_\_\_
- 2. \_\_\_\_\_
- 3. \_\_\_\_\_
- 4. \_\_\_\_\_
- 5. \_\_\_\_\_
- 6. \_\_\_\_\_
- 7. \_\_\_\_\_
- 8. \_\_\_\_\_
- 9. \_\_\_\_\_
- 10. \_\_\_\_\_
- 11. \_\_\_\_\_
- 12. \_\_\_\_\_
- 13. \_\_\_\_\_
- 14. \_\_\_\_\_
- 15. \_\_\_\_\_
- 16. \_\_\_\_\_
- 17. \_\_\_\_\_
- 18. \_\_\_\_\_
- 19. \_\_\_\_\_
- 20. \_\_\_\_\_
- 21. \_\_\_\_\_



Identify the type of shape shown.



Answers

1. octagon

2. heptagon

3. nonagon

4. nonagon

5. nonagon

6. hexagon

7. octagon

8. heptagon

9. decagon

10. quadrilateral

11. pentagon

12. octagon

13. decagon

14. hexagon

15. decagon

16. heptagon

17. nonagon

18. hexagon

19. heptagon

20. hexagon

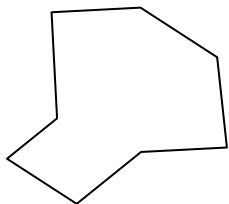
21. quadrilateral



Identify the type of shape shown.

Answers

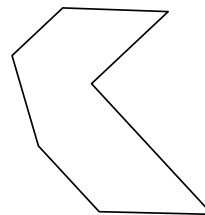
1)



2)




3)

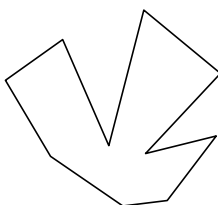


1. \_\_\_\_\_

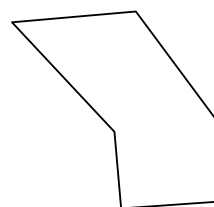
4)



5)

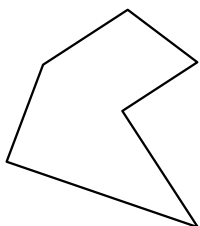


6)

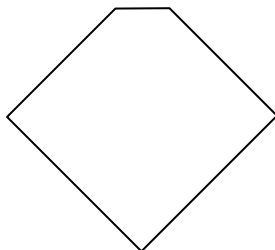


2. \_\_\_\_\_

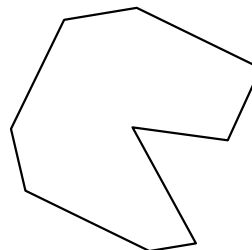
7)



8)

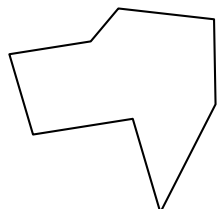


9)

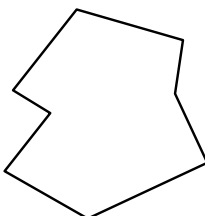


3. \_\_\_\_\_

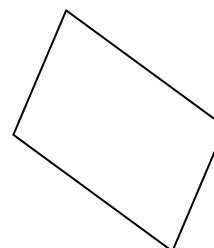
10)



11)

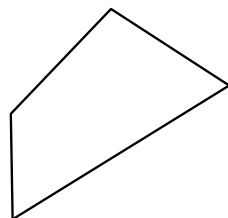


12)

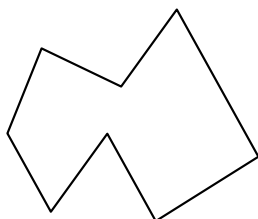


4. \_\_\_\_\_

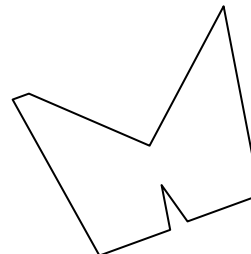
13)



14)

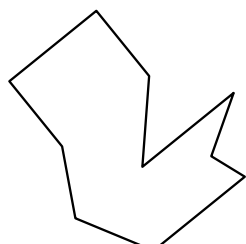


15)




5. \_\_\_\_\_

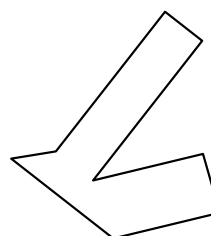
16)



17)



18)



6. \_\_\_\_\_

7. \_\_\_\_\_

8. \_\_\_\_\_

9. \_\_\_\_\_

10. \_\_\_\_\_

11. \_\_\_\_\_

12. \_\_\_\_\_

13. \_\_\_\_\_

14. \_\_\_\_\_

15. \_\_\_\_\_

16. \_\_\_\_\_

17. \_\_\_\_\_

18. \_\_\_\_\_

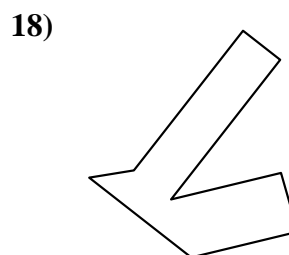
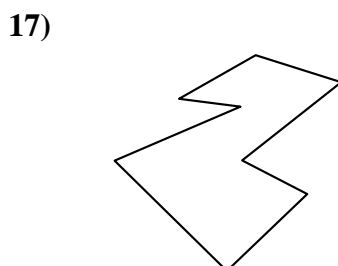
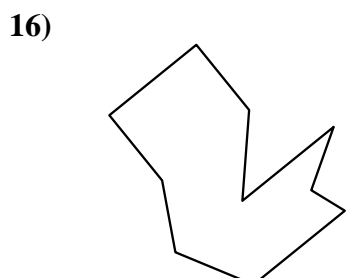
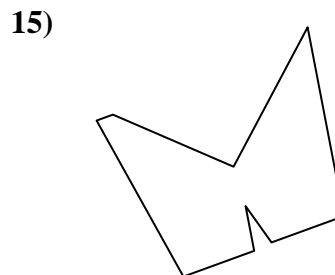

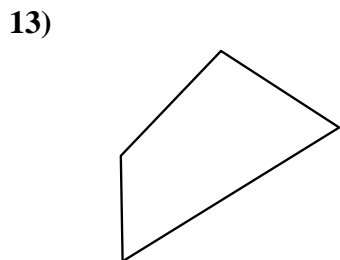
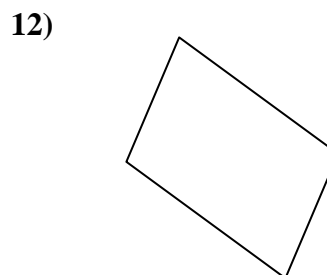
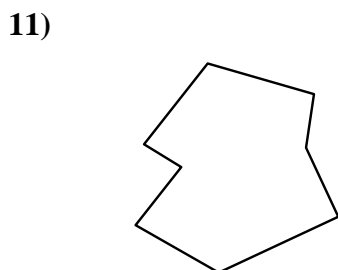
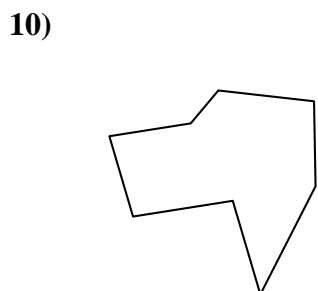
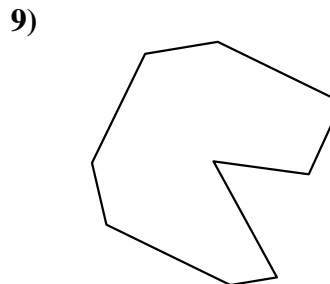
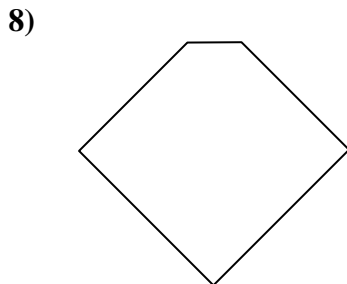
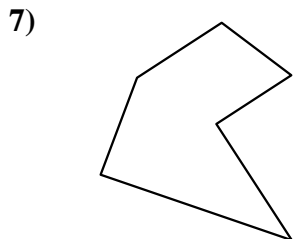
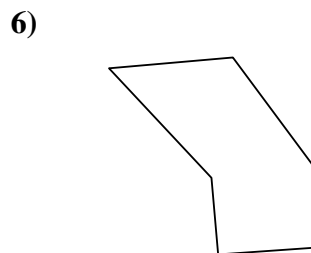
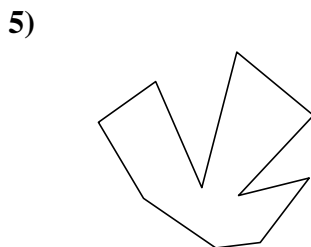
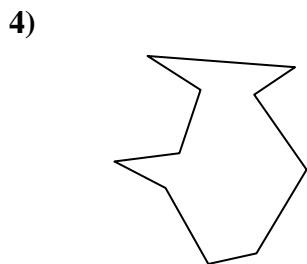
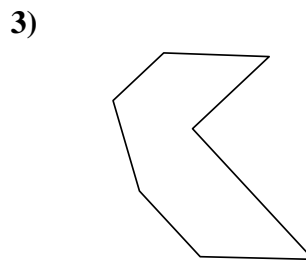
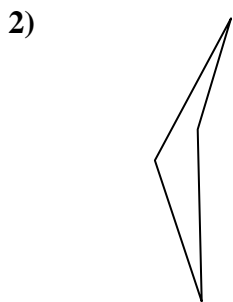
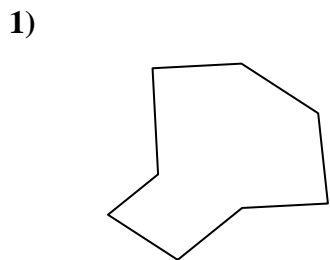
19. \_\_\_\_\_

20. \_\_\_\_\_

21. \_\_\_\_\_



Identify the type of shape shown.



Answers

1. octagon

2. quadrilateral

3. heptagon

4. decagon

5. decagon

6. hexagon

7. hexagon

8. pentagon

9. nonagon

10. octagon

11. octagon

12. quadrilateral

13. quadrilateral

14. octagon

15. nonagon

16. decagon

17. octagon

18. octagon

19. quadrilateral

20. heptagon

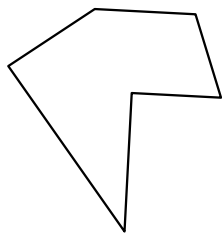
21. nonagon




Identify the type of shape shown.

Answers

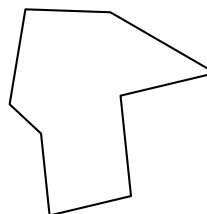
1)



2)

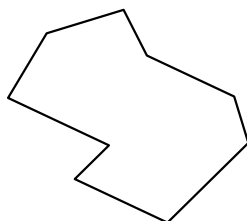


3)

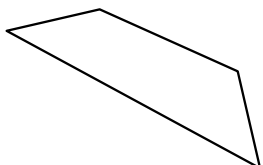


1. \_\_\_\_\_

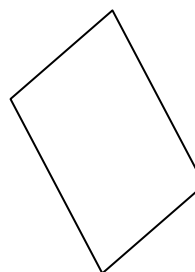
4)



5)



6)



2. \_\_\_\_\_


3. \_\_\_\_\_

4. \_\_\_\_\_

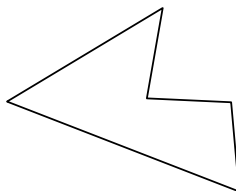
5. \_\_\_\_\_

6. \_\_\_\_\_


7)



8)



9)



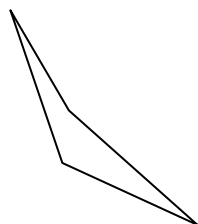
7. \_\_\_\_\_

8. \_\_\_\_\_

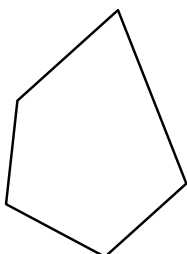
9. \_\_\_\_\_

10. \_\_\_\_\_

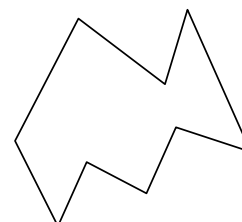
10)



11)



12)



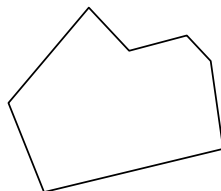
11. \_\_\_\_\_

12. \_\_\_\_\_

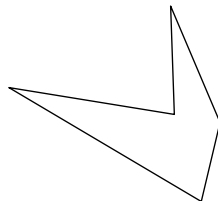
13. \_\_\_\_\_

14. \_\_\_\_\_

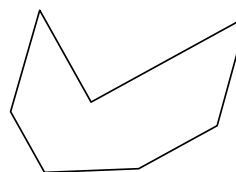
13)



14)



15)

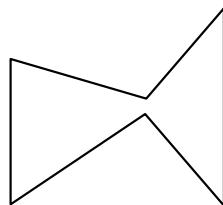


15. \_\_\_\_\_

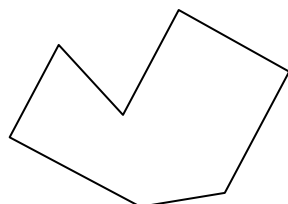
16. \_\_\_\_\_

17. \_\_\_\_\_

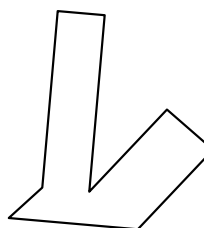
16)



17)



18)



18. \_\_\_\_\_

19. \_\_\_\_\_

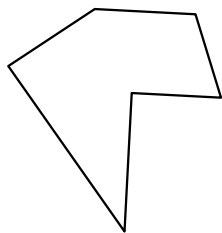
20. \_\_\_\_\_

21. \_\_\_\_\_




Identify the type of shape shown.

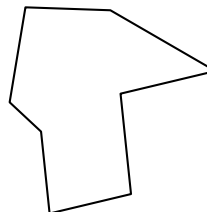
1)



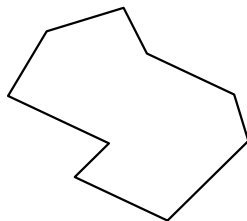
2)



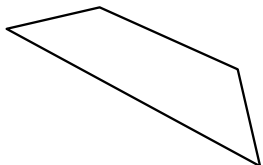
3)



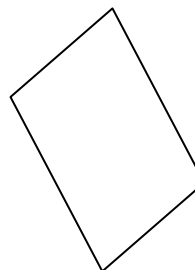
4)




5)



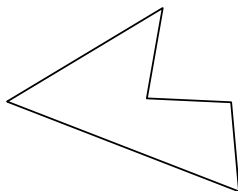
6)




7)



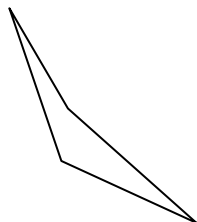
8)



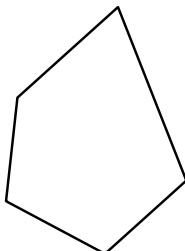
9)



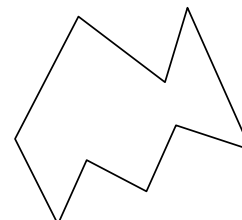
10)



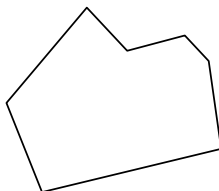
11)



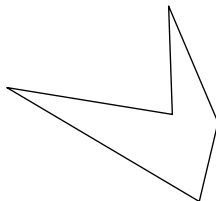
12)



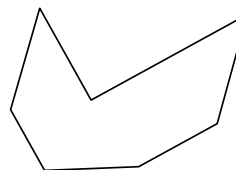
13)




14)



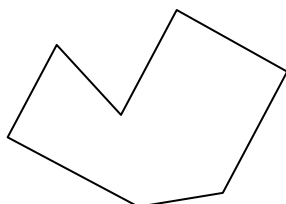
15)



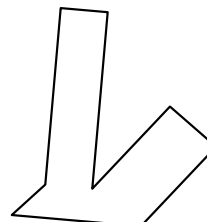
16)



17)



18)



Answers

1. hexagon

2. nonagon

3. octagon

4. nonagon

5. quadrilateral

6. quadrilateral

7. quadrilateral

8. pentagon

9. heptagon

10. quadrilateral

11. pentagon

12. nonagon

13. heptagon

14. pentagon

15. heptagon

16. hexagon

17. heptagon

18. octagon

19. octagon

20. heptagon

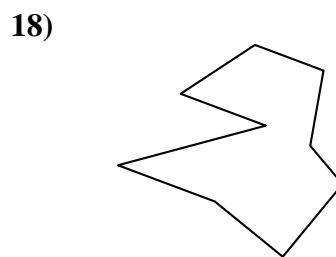

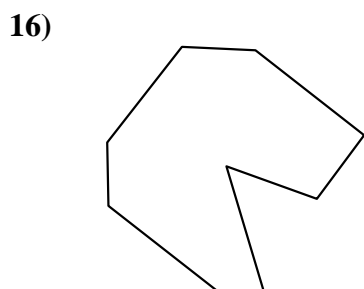
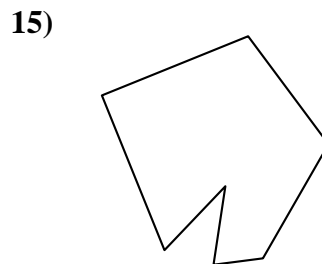
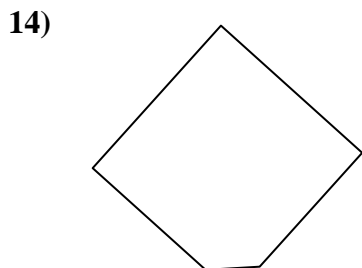
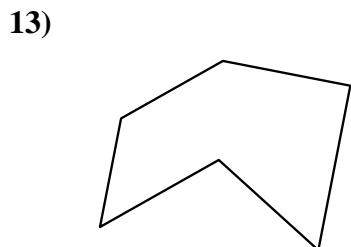
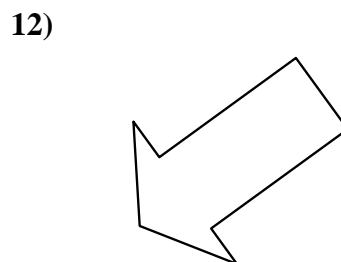
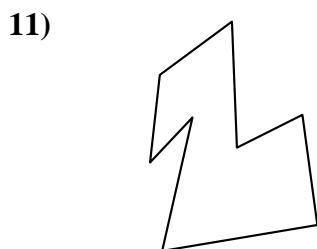
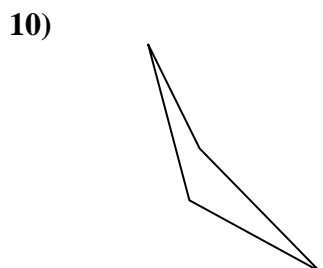
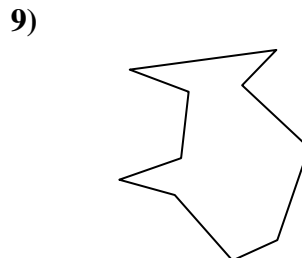
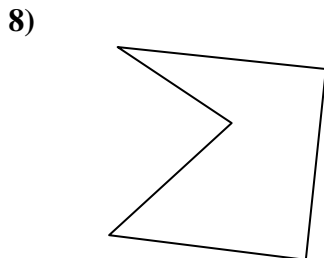
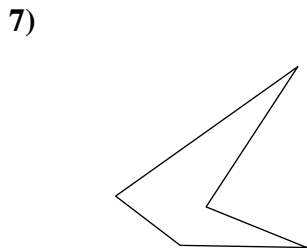
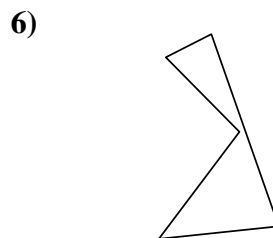
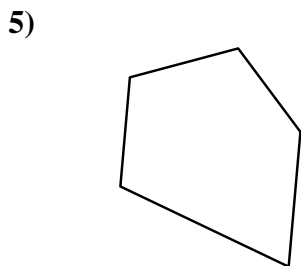
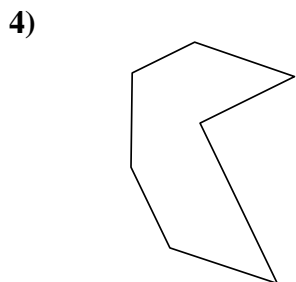
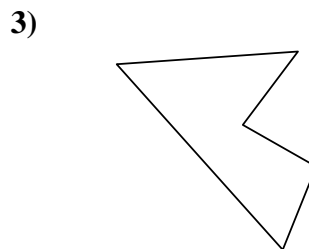

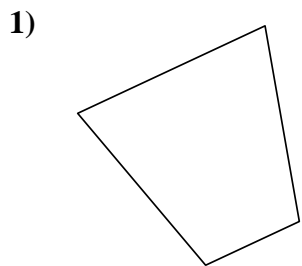
21. octagon





Identify the type of shape shown.

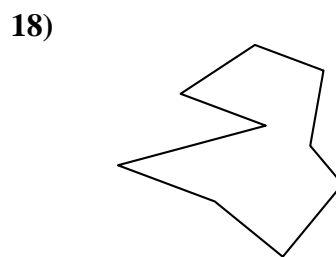

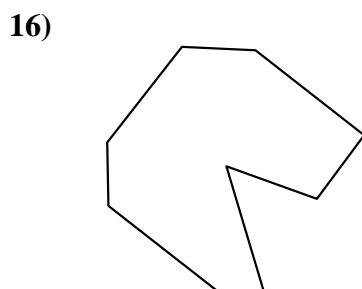
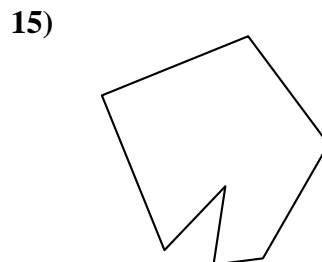
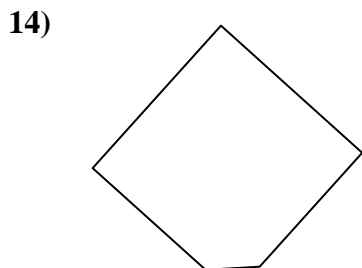
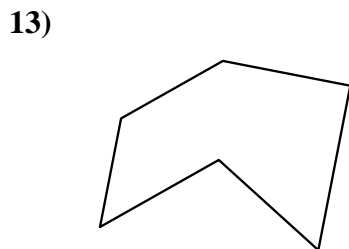
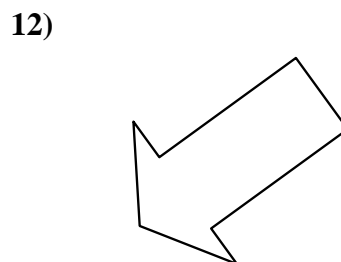
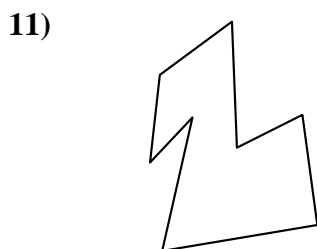
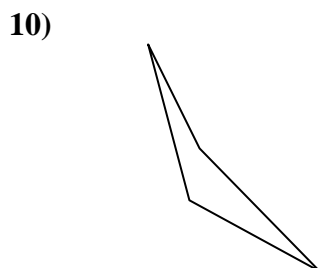
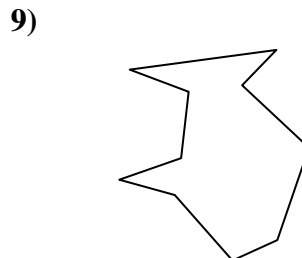
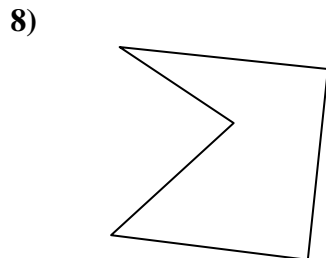
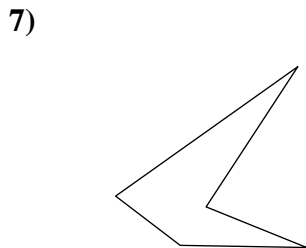
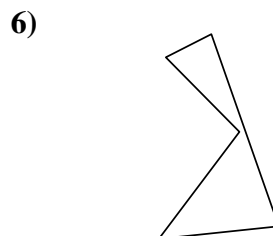
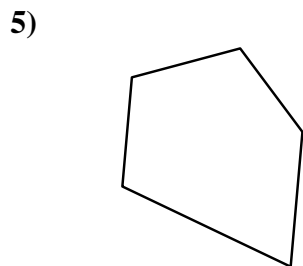
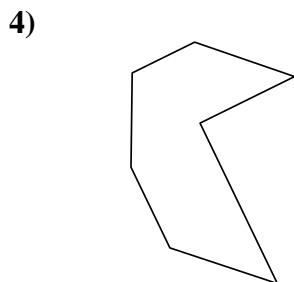
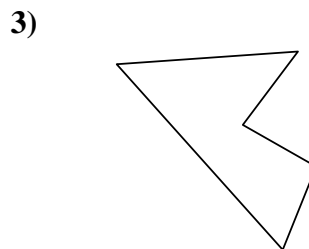

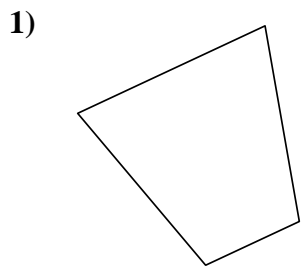
Answers



- 1. \_\_\_\_\_
- 2. \_\_\_\_\_
- 3. \_\_\_\_\_
- 4. \_\_\_\_\_
- 5. \_\_\_\_\_
- 6. \_\_\_\_\_
- 7. \_\_\_\_\_
- 8. \_\_\_\_\_
- 9. \_\_\_\_\_
- 10. \_\_\_\_\_
- 11. \_\_\_\_\_
- 12. \_\_\_\_\_
- 13. \_\_\_\_\_
- 14. \_\_\_\_\_
- 15. \_\_\_\_\_
- 16. \_\_\_\_\_
- 17. \_\_\_\_\_
- 18. \_\_\_\_\_
- 19. \_\_\_\_\_
- 20. \_\_\_\_\_
- 21. \_\_\_\_\_



Identify the type of shape shown.



Answers

1. quadrilateral

2. octagon

3. pentagon

4. heptagon

5. pentagon

6. pentagon

7. pentagon

8. pentagon

9. decagon

10. quadrilateral

11. octagon

12. heptagon

13. hexagon

14. pentagon

15. heptagon

16. nonagon

17. hexagon

18. nonagon

19. decagon

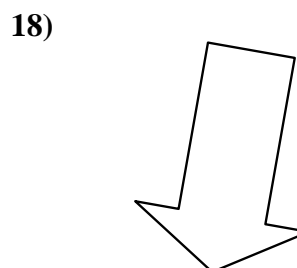
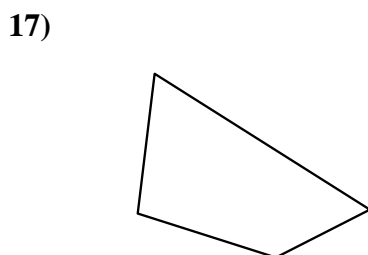
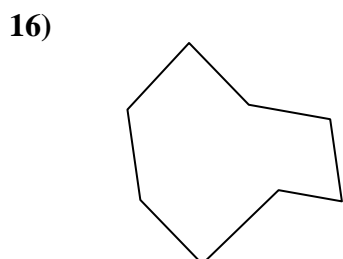
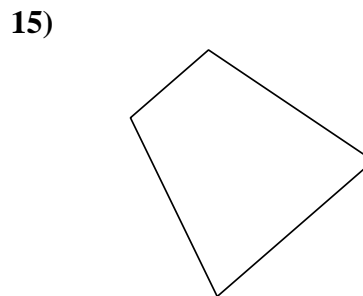
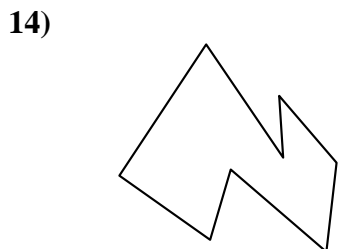
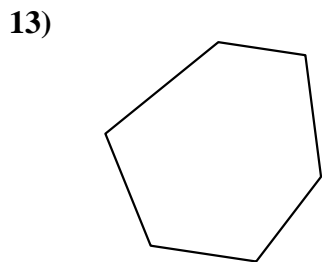
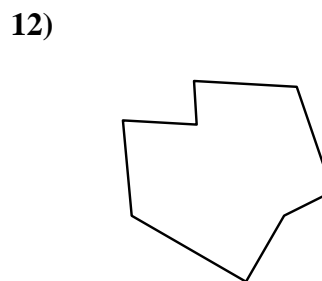
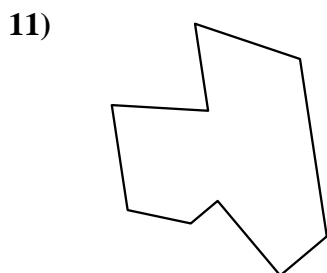
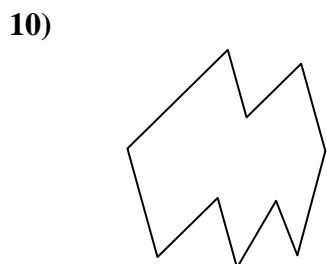
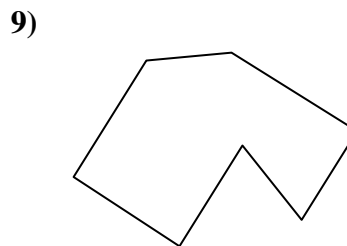

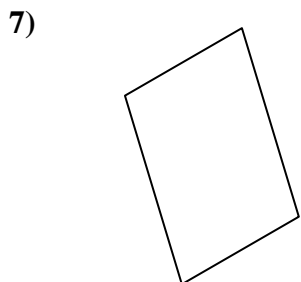
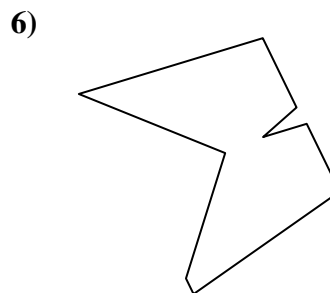
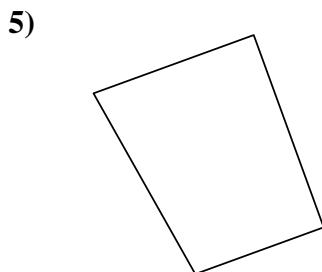
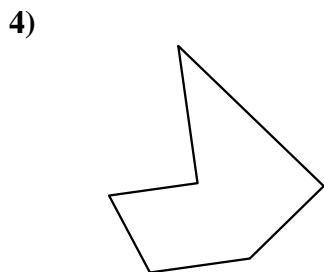
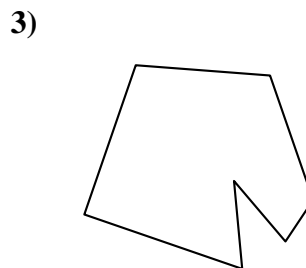
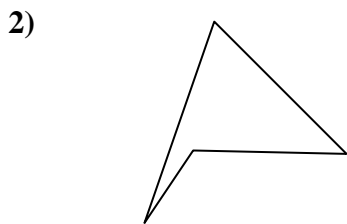
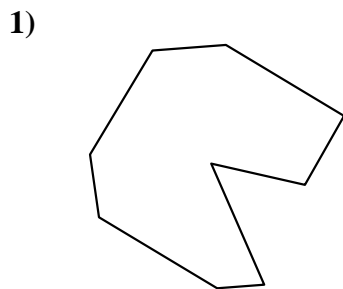
20. quadrilateral

21. nonagon



Identify the type of shape shown.

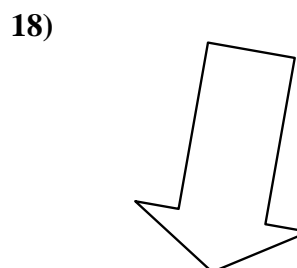
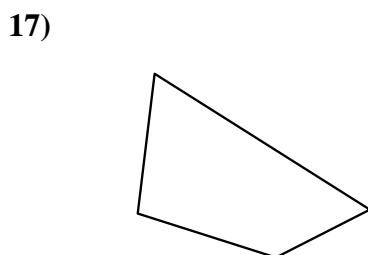
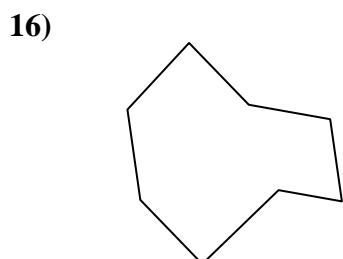
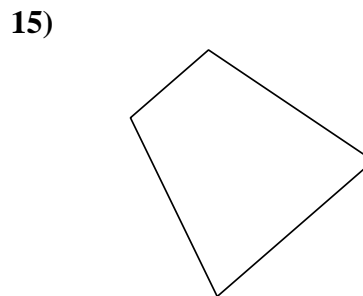
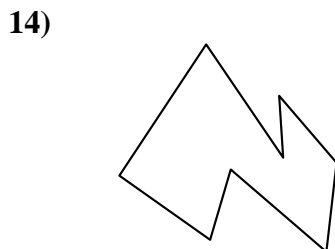
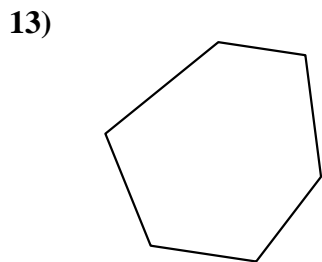
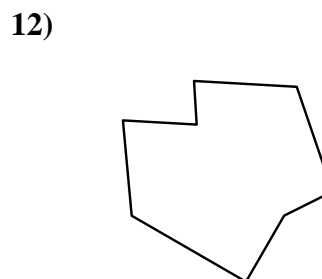
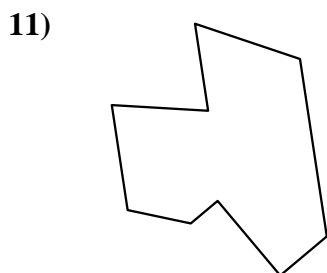
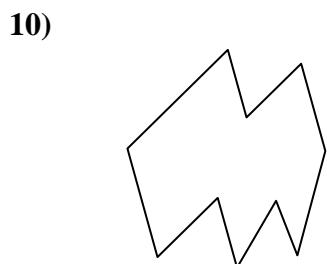
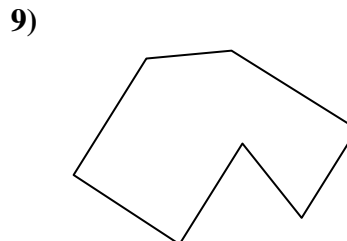

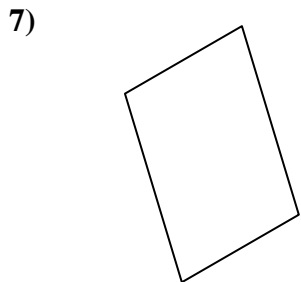
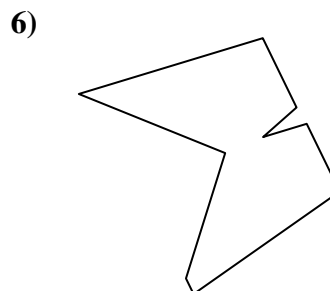
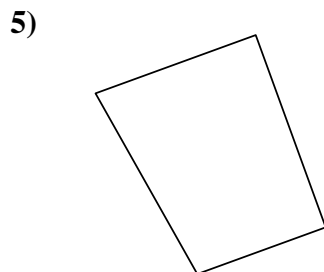
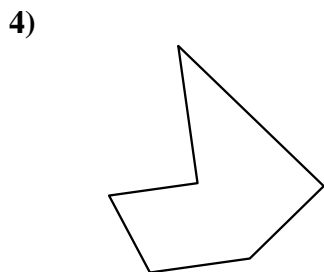
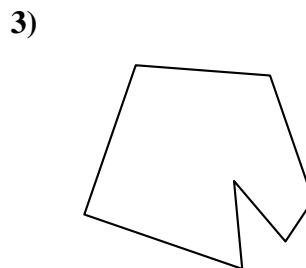
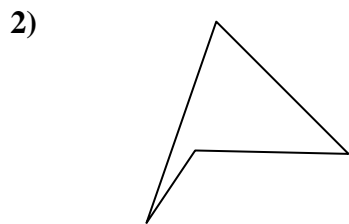
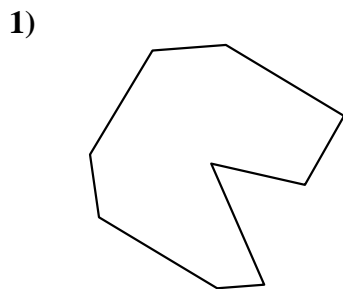
Answers



- 1. \_\_\_\_\_
- 2. \_\_\_\_\_
- 3. \_\_\_\_\_
- 4. \_\_\_\_\_
- 5. \_\_\_\_\_
- 6. \_\_\_\_\_
- 7. \_\_\_\_\_
- 8. \_\_\_\_\_
- 9. \_\_\_\_\_
- 10. \_\_\_\_\_
- 11. \_\_\_\_\_
- 12. \_\_\_\_\_
- 13. \_\_\_\_\_
- 14. \_\_\_\_\_
- 15. \_\_\_\_\_
- 16. \_\_\_\_\_
- 17. \_\_\_\_\_
- 18. \_\_\_\_\_
- 19. \_\_\_\_\_
- 20. \_\_\_\_\_
- 21. \_\_\_\_\_



Identify the type of shape shown.



Answers

1. nonagon

2. quadrilateral

3. heptagon

4. hexagon

5. quadrilateral

6. nonagon

7. quadrilateral

8. nonagon

9. heptagon

10. decagon

11. nonagon

12. octagon

13. hexagon

14. octagon

15. quadrilateral

16. octagon

17. quadrilateral

18. heptagon

19. hexagon

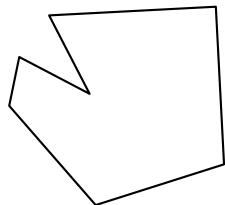
20. pentagon

21. decagon

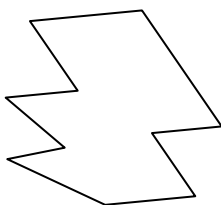


Identify the type of shape shown.

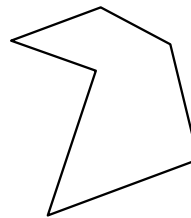
1)



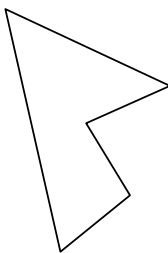
2)



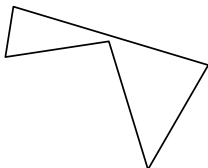
3)



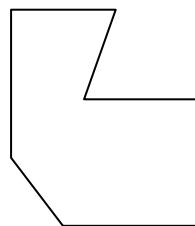
4)




5)



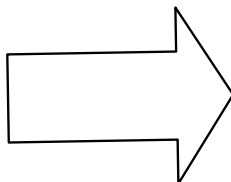
6)



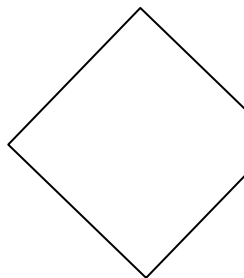
7)



8)



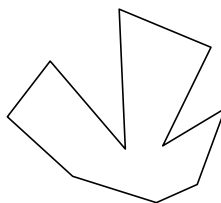
9)



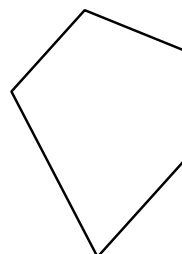
10)



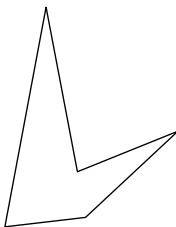
11)



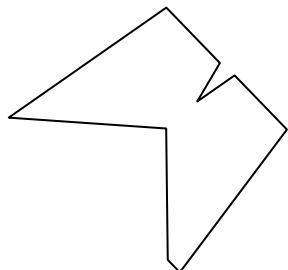
12)




13)



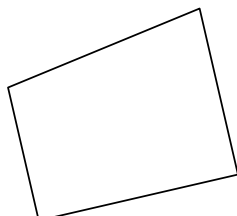
14)



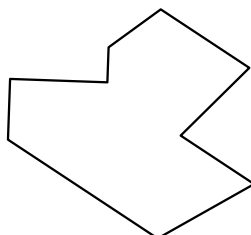
15)




16)



17)



18)



Answers

1. \_\_\_\_\_

2. \_\_\_\_\_

3. \_\_\_\_\_

4. \_\_\_\_\_

5. \_\_\_\_\_

6. \_\_\_\_\_

7. \_\_\_\_\_

8. \_\_\_\_\_

9. \_\_\_\_\_

10. \_\_\_\_\_

11. \_\_\_\_\_

12. \_\_\_\_\_

13. \_\_\_\_\_

14. \_\_\_\_\_

15. \_\_\_\_\_

16. \_\_\_\_\_

17. \_\_\_\_\_

18. \_\_\_\_\_

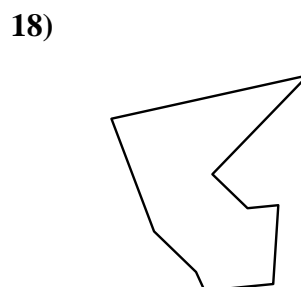
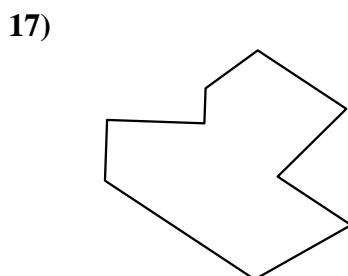
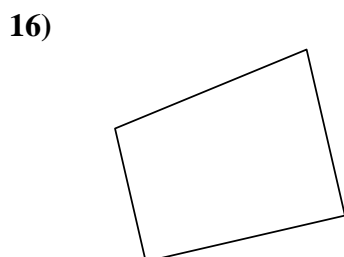

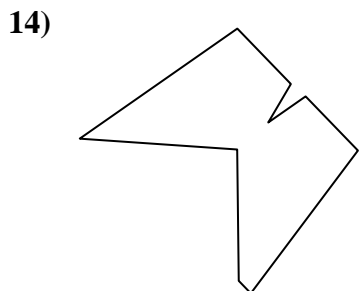

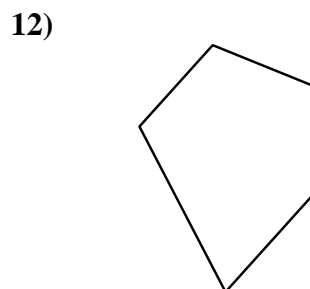
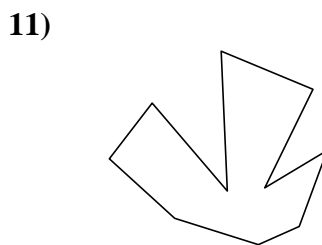
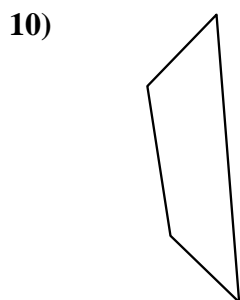
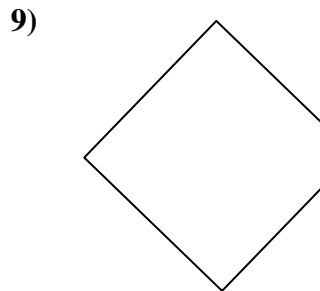
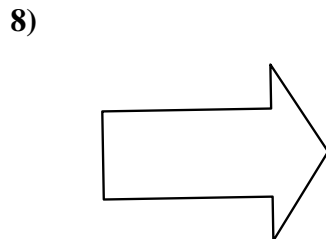
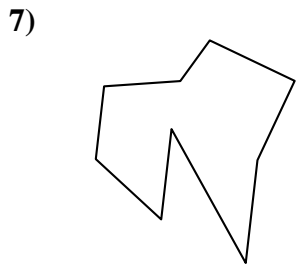
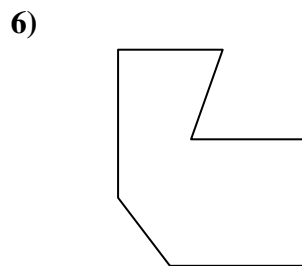
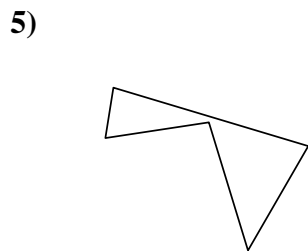
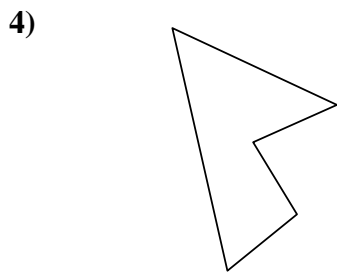
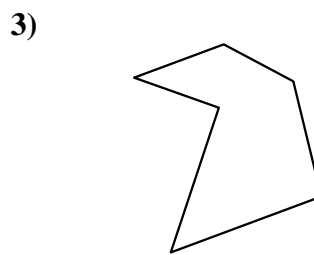

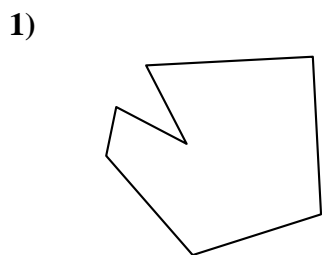
19. \_\_\_\_\_

20. \_\_\_\_\_

21. \_\_\_\_\_



Identify the type of shape shown.



Answers

1. heptagon

2. decagon

3. hexagon

4. pentagon

5. pentagon

6. heptagon

7. nonagon

8. heptagon

9. pentagon

10. quadrilateral

11. decagon

12. pentagon

13. pentagon

14. nonagon

15. octagon

16. quadrilateral

17. nonagon

18. nonagon

19. octagon

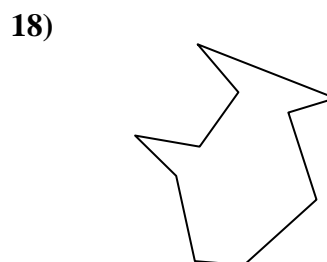
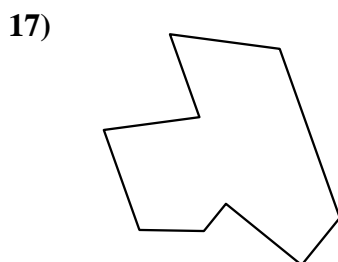
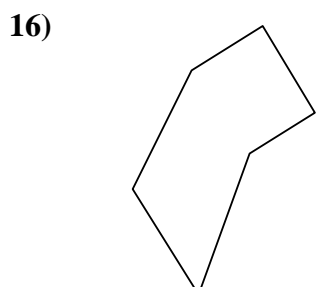
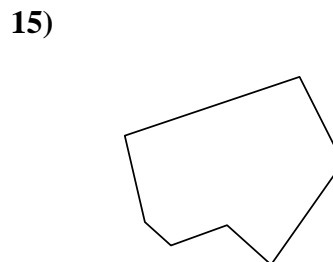
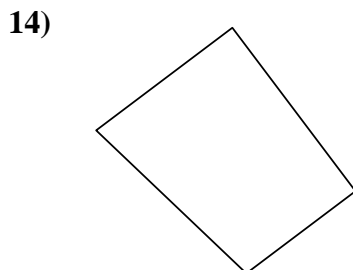
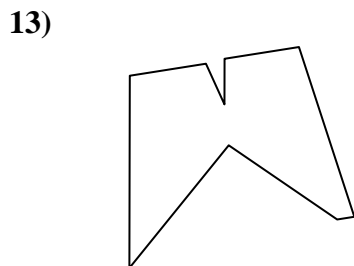
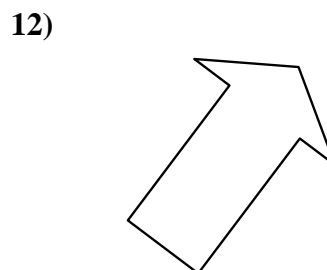
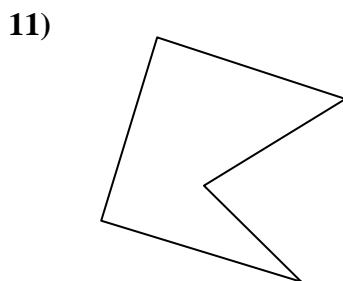
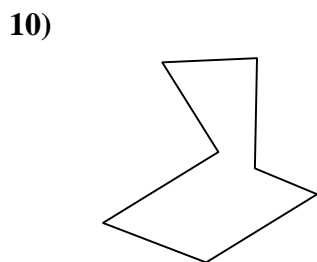

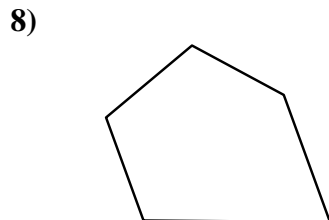
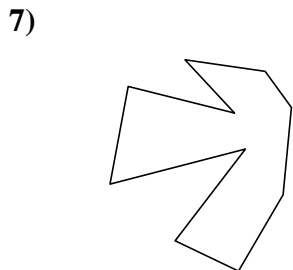
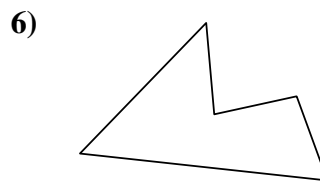
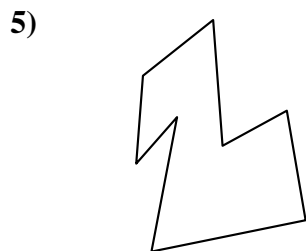
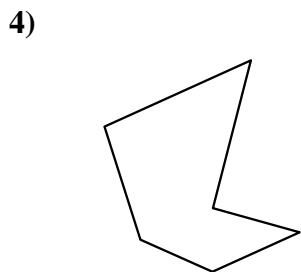


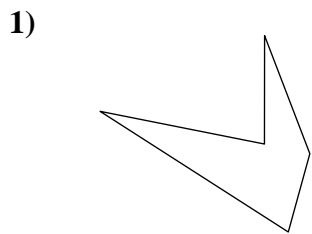
20. quadrilateral

21. octagon



Identify the type of shape shown.

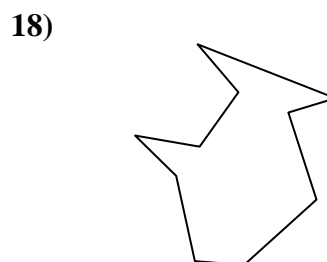
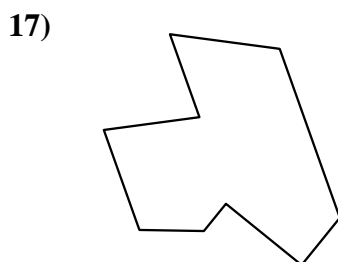
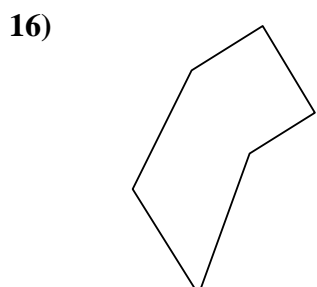
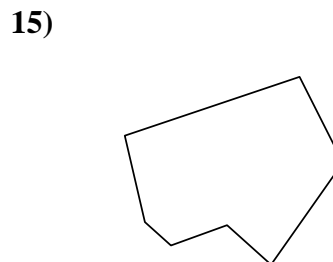
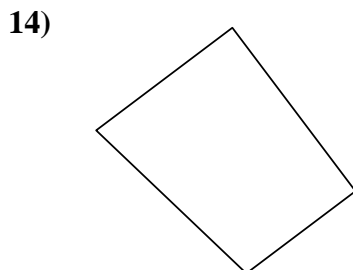
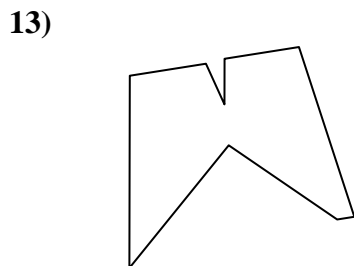
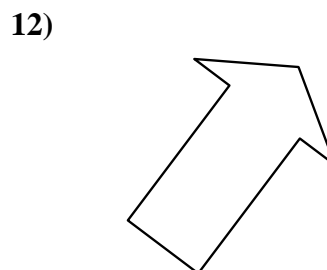
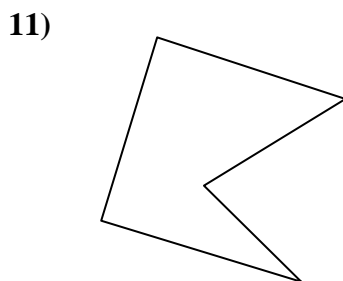
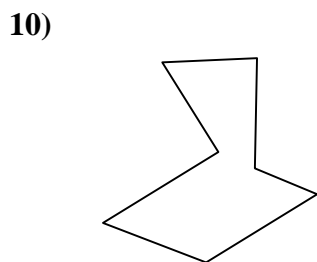

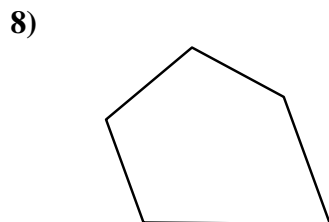
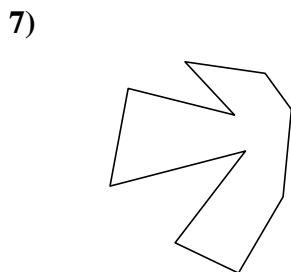
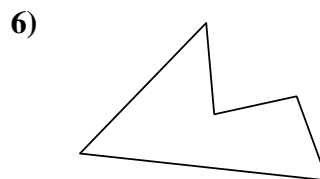
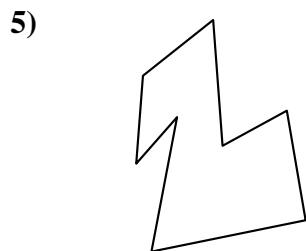
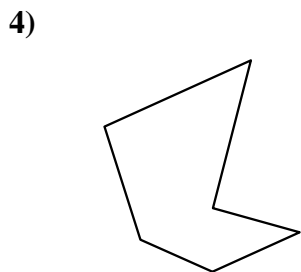



Answers



- 1. \_\_\_\_\_
- 2. \_\_\_\_\_
- 3. \_\_\_\_\_
- 4. \_\_\_\_\_
- 5. \_\_\_\_\_
- 6. \_\_\_\_\_
- 7. \_\_\_\_\_
- 8. \_\_\_\_\_
- 9. \_\_\_\_\_
- 10. \_\_\_\_\_
- 11. \_\_\_\_\_
- 12. \_\_\_\_\_
- 13. \_\_\_\_\_
- 14. \_\_\_\_\_
- 15. \_\_\_\_\_
- 16. \_\_\_\_\_
- 17. \_\_\_\_\_
- 18. \_\_\_\_\_
- 19. \_\_\_\_\_
- 20. \_\_\_\_\_
- 21. \_\_\_\_\_



Identify the type of shape shown.



Answers

1. pentagon

2. heptagon

3. nonagon

4. hexagon

5. octagon

6. pentagon

7. decagon

8. pentagon

9. heptagon

10. heptagon

11. pentagon

12. heptagon

13. nonagon

14. quadrilateral

15. heptagon

16. hexagon

17. nonagon

18. decagon

19. nonagon

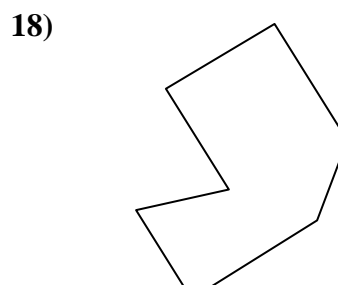
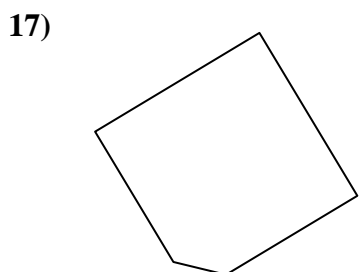

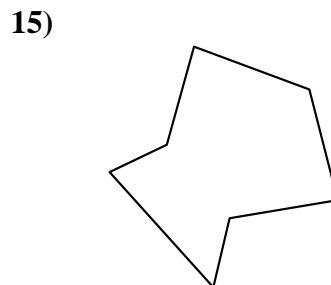

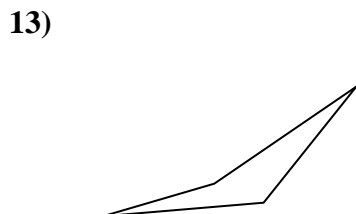
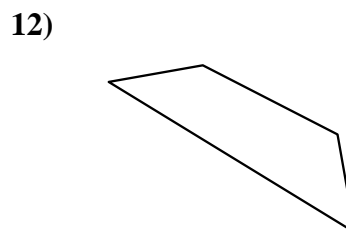
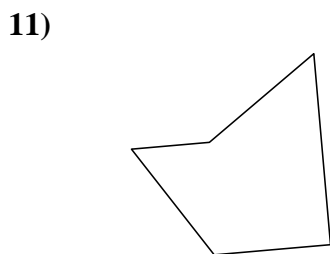
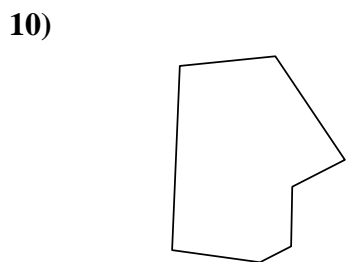
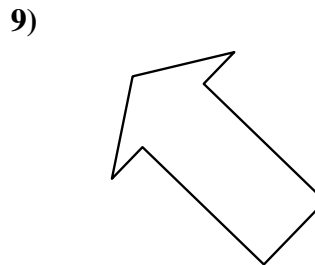
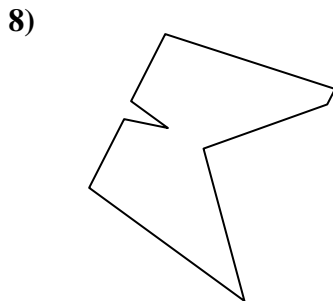
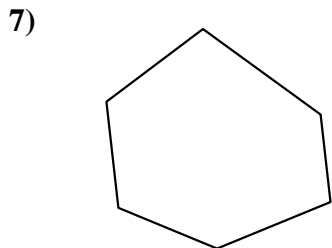
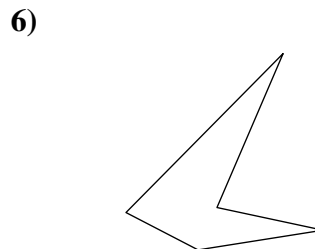
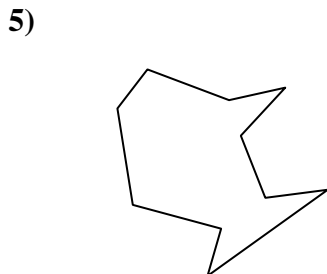
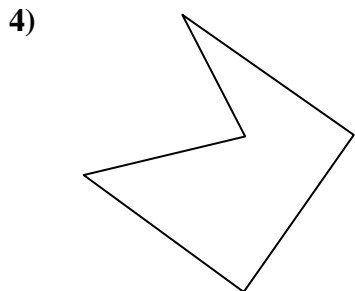
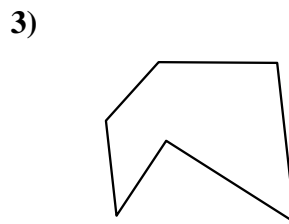
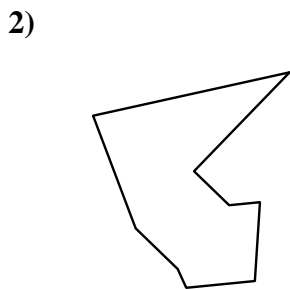
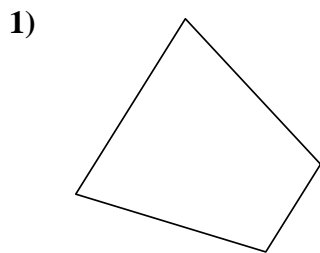
20. hexagon

21. octagon





Identify the type of shape shown.

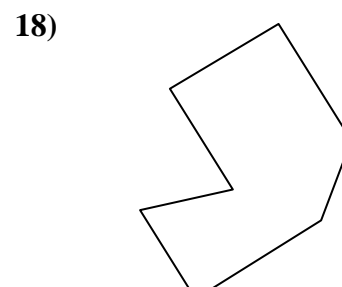
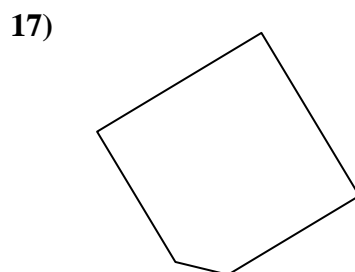

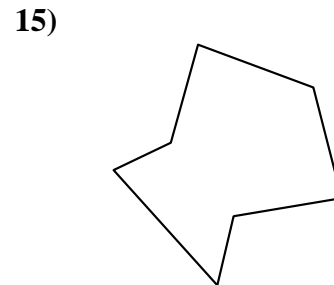

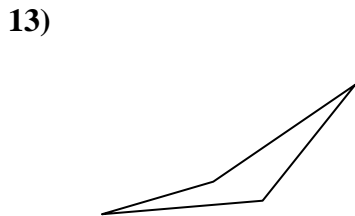
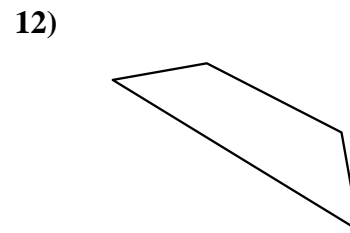
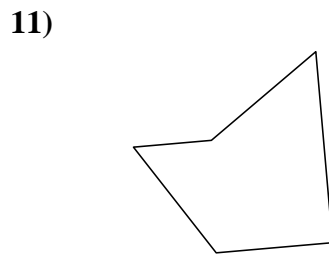
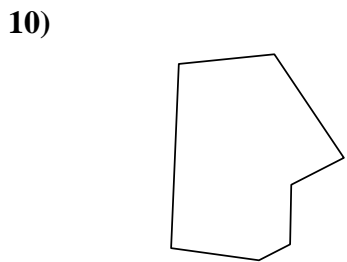
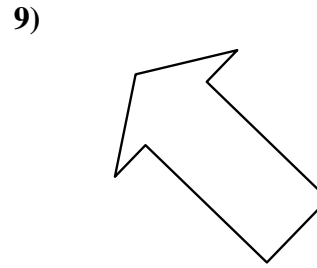
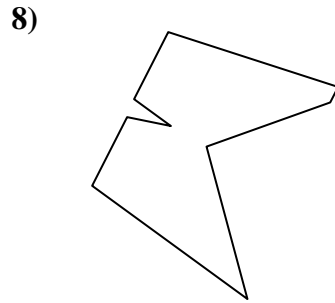
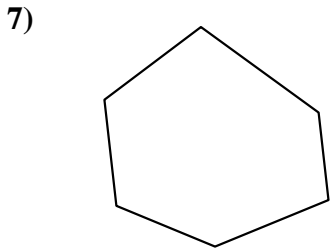
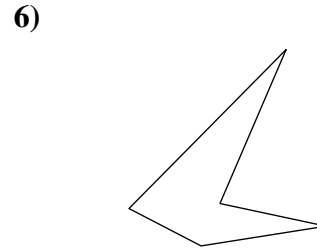
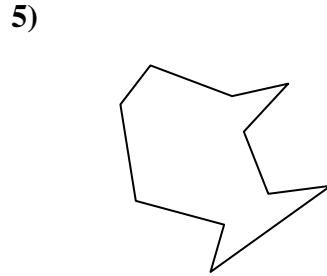
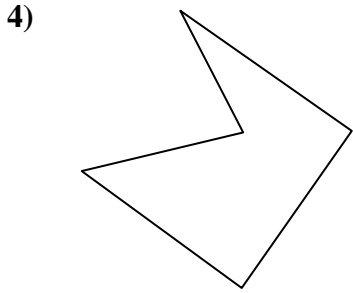
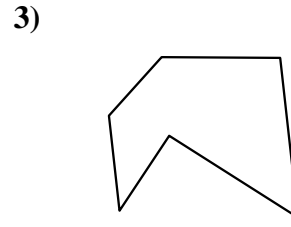
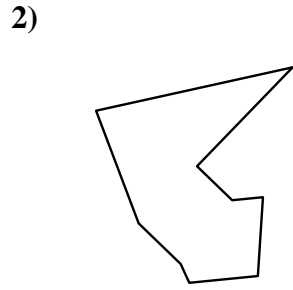
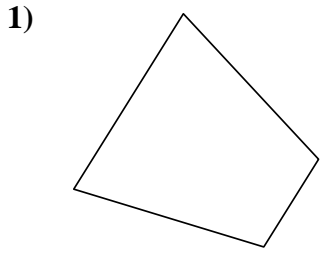


Answers

1. \_\_\_\_\_
2. \_\_\_\_\_
3. \_\_\_\_\_
4. \_\_\_\_\_
5. \_\_\_\_\_
6. \_\_\_\_\_
7. \_\_\_\_\_
8. \_\_\_\_\_
9. \_\_\_\_\_
10. \_\_\_\_\_
11. \_\_\_\_\_
12. \_\_\_\_\_
13. \_\_\_\_\_
14. \_\_\_\_\_
15. \_\_\_\_\_
16. \_\_\_\_\_
17. \_\_\_\_\_
18. \_\_\_\_\_
19. \_\_\_\_\_
20. \_\_\_\_\_
21. \_\_\_\_\_



Identify the type of shape shown.



Answers

1. quadrilateral

2. nonagon

3. hexagon

4. pentagon

5. decagon

6. pentagon

7. hexagon

8. nonagon

9. heptagon

10. heptagon

11. pentagon

12. quadrilateral

13. quadrilateral

14. quadrilateral

15. heptagon

16. hexagon

17. pentagon

18. heptagon

19. heptagon

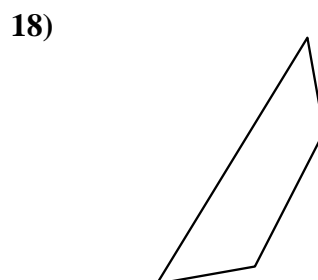
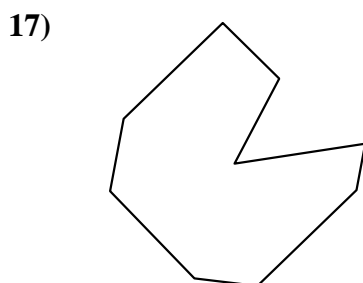
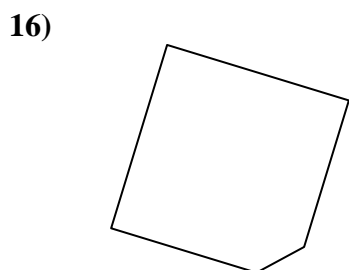
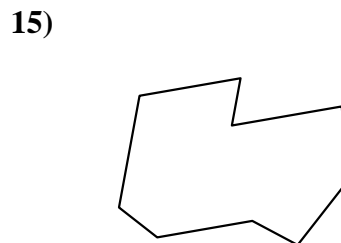
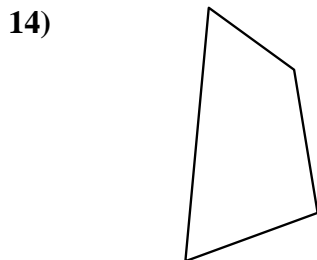
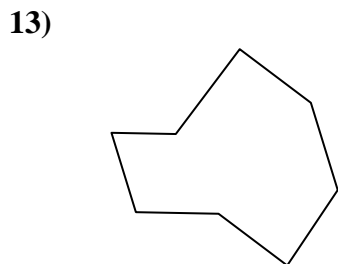
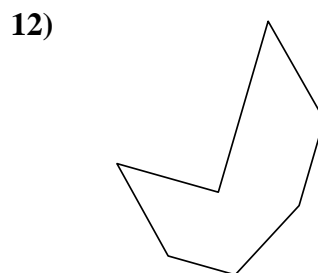
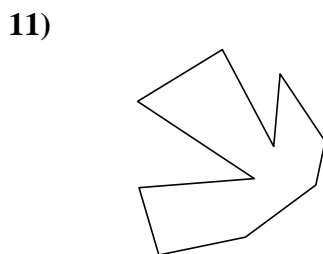
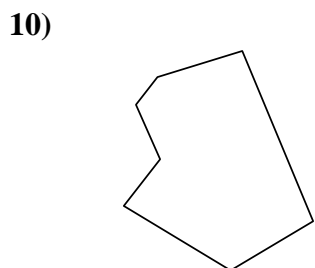
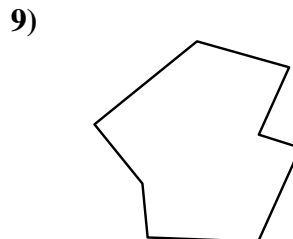
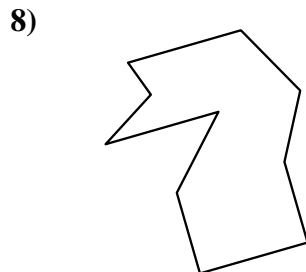
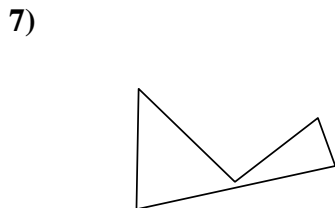
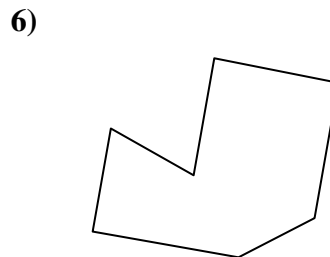
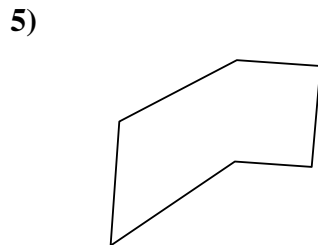
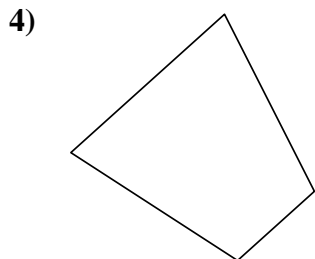
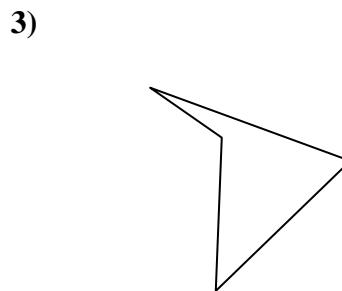
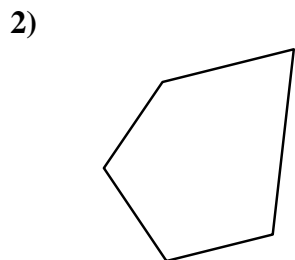
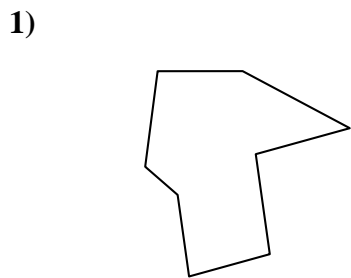
20. octagon

21. hexagon



Identify the type of shape shown.

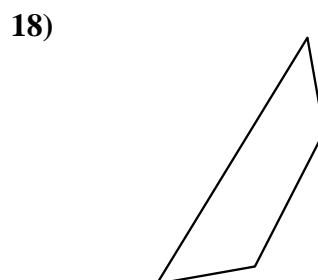
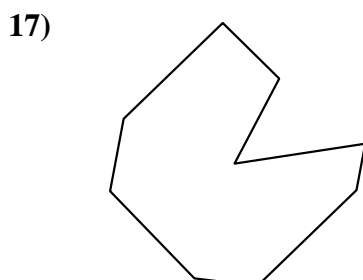
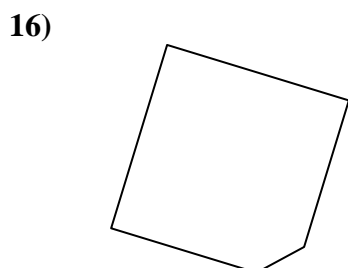
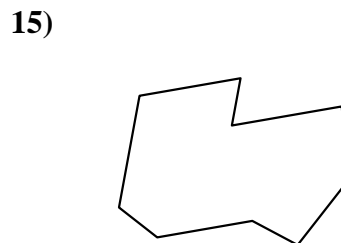
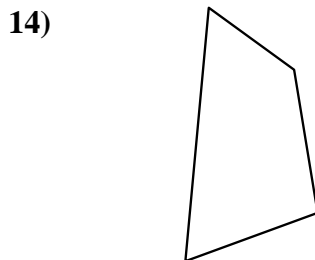
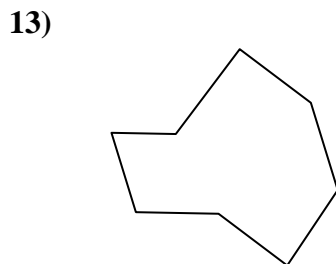
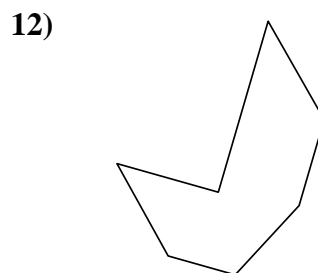
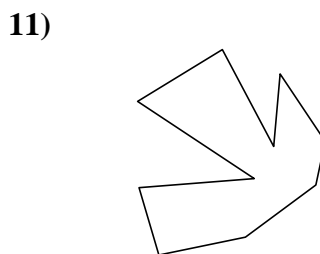
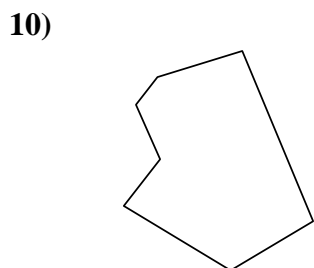
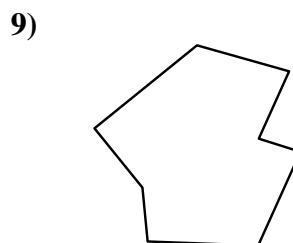
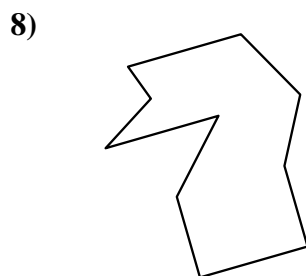
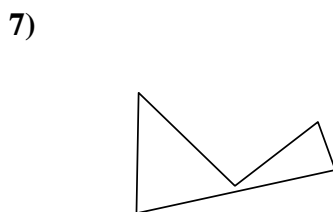
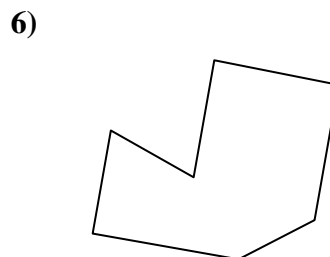
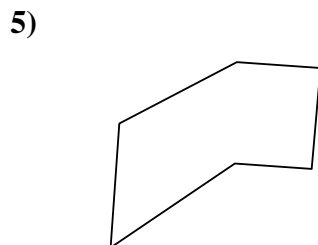
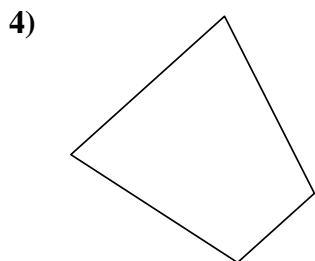
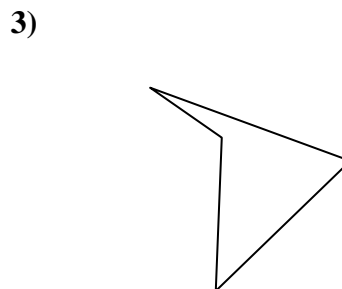
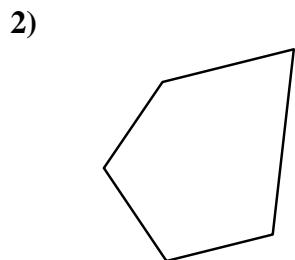
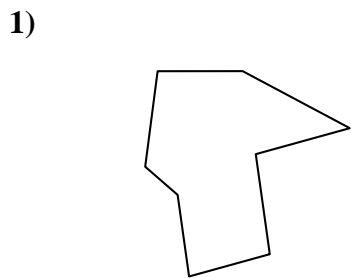
Answers



- 1. \_\_\_\_\_
- 2. \_\_\_\_\_
- 3. \_\_\_\_\_
- 4. \_\_\_\_\_
- 5. \_\_\_\_\_
- 6. \_\_\_\_\_
- 7. \_\_\_\_\_
- 8. \_\_\_\_\_
- 9. \_\_\_\_\_
- 10. \_\_\_\_\_
- 11. \_\_\_\_\_
- 12. \_\_\_\_\_
- 13. \_\_\_\_\_
- 14. \_\_\_\_\_
- 15. \_\_\_\_\_
- 16. \_\_\_\_\_
- 17. \_\_\_\_\_
- 18. \_\_\_\_\_
- 19. \_\_\_\_\_
- 20. \_\_\_\_\_
- 21. \_\_\_\_\_



Identify the type of shape shown.



Answers

1. octagon

2. pentagon

3. quadrilateral

4. quadrilateral

5. hexagon

6. heptagon

7. pentagon

8. decagon

9. octagon

10. heptagon

11. decagon

12. heptagon

13. octagon

14. quadrilateral

15. nonagon

16. pentagon

17. nonagon

18. quadrilateral

19. heptagon

20. hexagon

21. nonagon