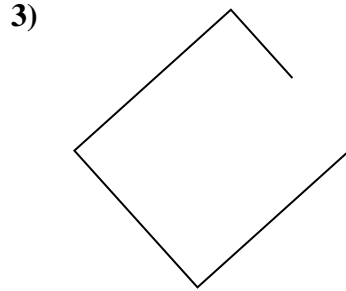
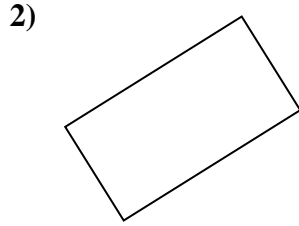
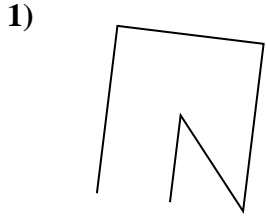


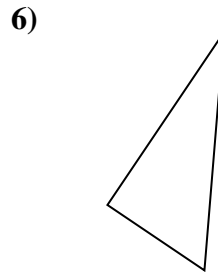
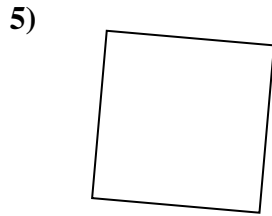



Determine if the figure shown is a 'Triangle', 'Square', 'Rectangle', 'Hexagon' or 'Other'.

Answers



1. \_\_\_\_\_



2. \_\_\_\_\_

3. \_\_\_\_\_

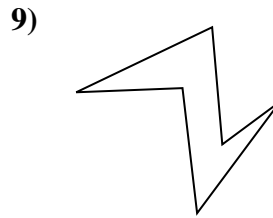
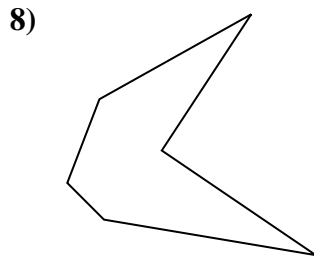
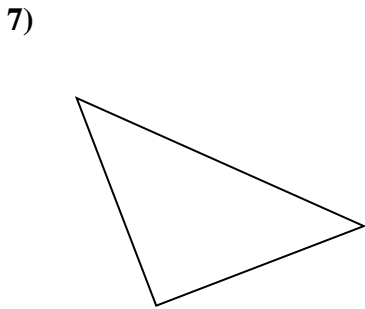
4. \_\_\_\_\_

5. \_\_\_\_\_

6. \_\_\_\_\_

7. \_\_\_\_\_

8. \_\_\_\_\_

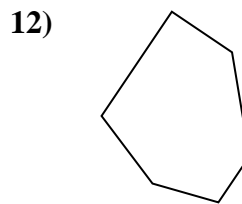
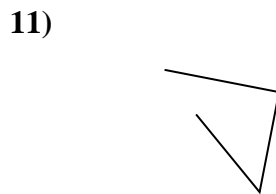
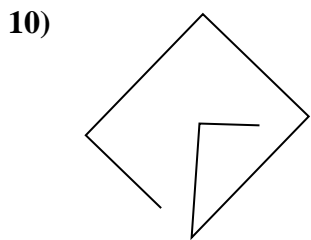


9. \_\_\_\_\_

10. \_\_\_\_\_

11. \_\_\_\_\_

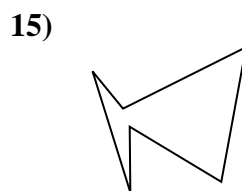
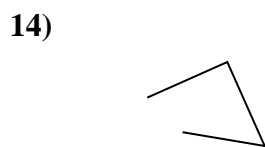

12. \_\_\_\_\_



13. \_\_\_\_\_

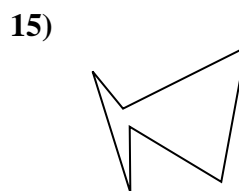
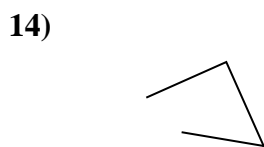

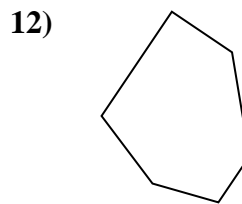
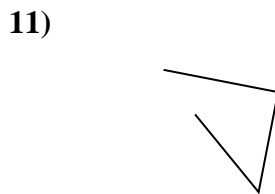
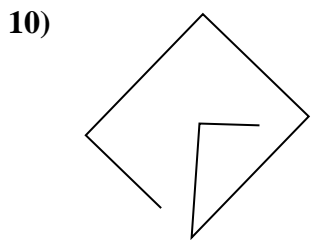
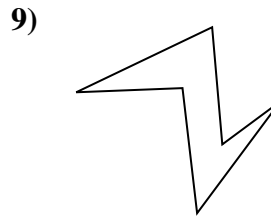
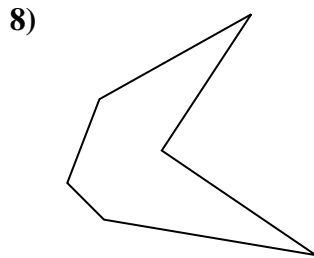
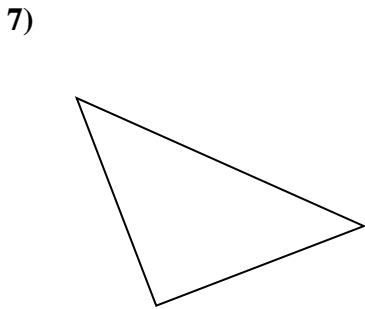
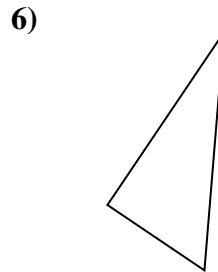
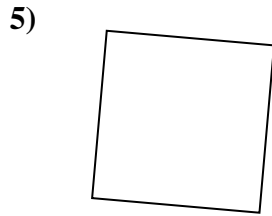

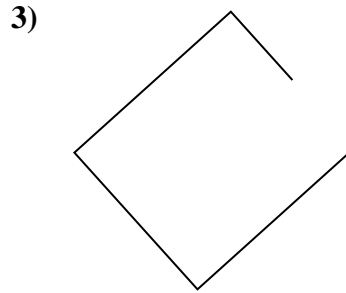
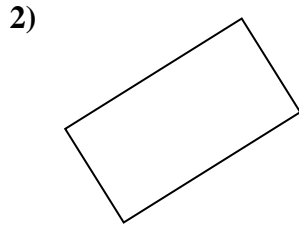
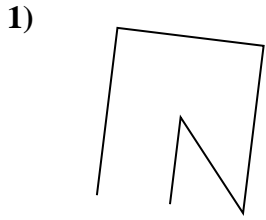
14. \_\_\_\_\_

15. \_\_\_\_\_





Determine if the figure shown is a 'Triangle', 'Square', 'Rectangle', 'Hexagon' or 'Other'.



Answers

1. other

2. rectangle

3. other

4. rectangle

5. square

6. triangle

7. triangle

8. hexagon

9. hexagon

10. other

11. other

12. hexagon

13. rectangle

14. other

15. hexagon