Writing Equations from Ratios

Name:

Solve each problem.

Ex) Every dollar is 10 dimes. Write an equation to express the total number of dimes (Z) in (y) dollars.

1) Every gallon is 4 quarts. Write an equation to express the total number of quarts (Z) in (y) gallons.

2) Every yard is 3 feet. Write an equation to express the total number of feet (Z) in (y) yards.

3) Every dollar is 100 pennies. Write an equation to express the total number of pennies (Z) in (y) dollars.

4) For each pound there are 16 ounces. Write an equation to express the total number of ounces (Z) in (y) pounds.

5) Every pint is 2 cups. Write an equation to express the total number of cups (Z) in (y) pints.

6) Every liter is 1,000 milliliters. Write an equation to express the total number of milliliters (Z) in (y) liters.

7) Every foot is 12 inches. Write an equation to express the total number of inches (Z) in (y) feet.

8) Every cup is 8 ounces. Write an equation to express the total number of ounces (Z) in (y) cups.

9) Every quart is 2 pints. Write an equation to express the total number of pints (Z) in (y) quarts.

10) Every dollar is 4 quarters. Write an equation to express the total number of quarters (Z) in (y) dollars.

11) Every meter is 100 centimeters. Write an equation to express the total number of centimeters (Z) in (y) meters.

12) Every quarter is 5 nickels. Write an equation to express the total number of nickels (Z) in (y) quarters.

13) For each kilogram there are 1,000 grams. Write an equation to express the total number of grams (Z) in (y) kilograms.

14) Every quarter is 25 pennies. Write an equation to express the total number of pennies (Z) in (y) quarters.

15) Every centimeter is 10 millimeters. Write an equation to express the total number of millimeters (Z) in (y) centimeters.

Answers

Ex. $y \times 10 = Z$

1. _____
2. _____
3. _____
4. _____
5. _____
6. _____
7. _____
8. _____
9. _____
10. _____
11. _____
12. _____
13. _____
14. _____
15. _____

1-10	93	87	80	73	67	60	53	47	40	33
11-15	27	20	13	7	0					

Writing Equations from Ratios

Name: **Answer Key**

Solve each problem.

Ex) Every dollar is 10 dimes. Write an equation to express the total number of dimes (Z) in (y) dollars.

1) Every gallon is 4 quarts. Write an equation to express the total number of quarts (Z) in (y) gallons.

2) Every yard is 3 feet. Write an equation to express the total number of feet (Z) in (y) yards.

3) Every dollar is 100 pennies. Write an equation to express the total number of pennies (Z) in (y) dollars.

4) For each pound there are 16 ounces. Write an equation to express the total number of ounces (Z) in (y) pounds.

5) Every pint is 2 cups. Write an equation to express the total number of cups (Z) in (y) pints.

6) Every liter is 1,000 milliliters. Write an equation to express the total number of milliliters (Z) in (y) liters.

7) Every foot is 12 inches. Write an equation to express the total number of inches (Z) in (y) feet.

8) Every cup is 8 ounces. Write an equation to express the total number of ounces (Z) in (y) cups.

9) Every quart is 2 pints. Write an equation to express the total number of pints (Z) in (y) quarts.

10) Every dollar is 4 quarters. Write an equation to express the total number of quarters (Z) in (y) dollars.

11) Every meter is 100 centimeters. Write an equation to express the total number of centimeters (Z) in (y) meters.

12) Every quarter is 5 nickels. Write an equation to express the total number of nickels (Z) in (y) quarters.

13) For each kilogram there are 1,000 grams. Write an equation to express the total number of grams (Z) in (y) kilograms.

14) Every quarter is 25 pennies. Write an equation to express the total number of pennies (Z) in (y) quarters.

15) Every centimeter is 10 millimeters. Write an equation to express the total number of millimeters (Z) in (y) centimeters.

Answers

Ex. $y \times 10 = Z$

1. $y \times 4 = Z$
2. $y \times 3 = Z$
3. $y \times 100 = Z$
4. $y \times 16 = Z$
5. $y \times 2 = Z$
6. $y \times 1{,}000 = Z$
7. $y \times 12 = Z$
8. $y \times 8 = Z$
9. $y \times 2 = Z$
10. $y \times 4 = Z$
11. $y \times 100 = Z$
12. $y \times 5 = Z$
13. $y \times 1{,}000 = Z$
14. $y \times 25 = Z$
15. $y \times 10 = Z$

1-10	93	87	80	73	67	60	53	47	40	33
11-15	27	20	13	7	0					

Writing Equations from Ratios

Name:

Solve each problem.

Ex) For each kilogram there are 1,000 grams. Write an equation to express the total number of grams (Z) in (y) kilograms.

1) Every foot is 12 inches. Write an equation to express the total number of inches (Z) in (y) feet.

2) For each pound there are 16 ounces. Write an equation to express the total number of ounces (Z) in (y) pounds.

3) Every kilometer is 1,000 meters. Write an equation to express the total number of meters (Z) in (y) kilometers.

4) Every quart is 2 pints. Write an equation to express the total number of pints (Z) in (y) quarts.

5) Every quarter is 5 nickels. Write an equation to express the total number of nickels (Z) in (y) quarters.

6) Every dollar is 100 pennies. Write an equation to express the total number of pennies (Z) in (y) dollars.

7) Every yard is 3 feet. Write an equation to express the total number of feet (Z) in (y) yards.

8) Every cup is 8 ounces. Write an equation to express the total number of ounces (Z) in (y) cups.

9) Every dollar is 10 dimes. Write an equation to express the total number of dimes (Z) in (y) dollars.

10) Every liter is 1,000 milliliters. Write an equation to express the total number of milliliters (Z) in (y) liters.

11) Every quarter is 25 pennies. Write an equation to express the total number of pennies (Z) in (y) quarters.

12) Every centimeter is 10 millimeters. Write an equation to express the total number of millimeters (Z) in (y) centimeters.

13) Every dollar is 4 quarters. Write an equation to express the total number of quarters (Z) in (y) dollars.

14) Every meter is 100 centimeters. Write an equation to express the total number of centimeters (Z) in (y) meters.

15) Every gallon is 4 quarts. Write an equation to express the total number of quarts (Z) in (y) gallons.

Answers

Ex. $y \times 1{,}000 = Z$

1. _____
2. _____
3. _____
4. _____
5. _____
6. _____
7. _____
8. _____
9. _____
10. _____
11. _____
12. _____
13. _____
14. _____
15. _____

1-10	93	87	80	73	67	60	53	47	40	33
11-15	27	20	13	7	0					

Writing Equations from Ratios

Name: **Answer Key**

Solve each problem.

Ex) For each kilogram there are 1,000 grams. Write an equation to express the total number of grams (Z) in (y) kilograms.

1) Every foot is 12 inches. Write an equation to express the total number of inches (Z) in (y) feet.

2) For each pound there are 16 ounces. Write an equation to express the total number of ounces (Z) in (y) pounds.

3) Every kilometer is 1,000 meters. Write an equation to express the total number of meters (Z) in (y) kilometers.

4) Every quart is 2 pints. Write an equation to express the total number of pints (Z) in (y) quarts.

5) Every quarter is 5 nickels. Write an equation to express the total number of nickels (Z) in (y) quarters.

6) Every dollar is 100 pennies. Write an equation to express the total number of pennies (Z) in (y) dollars.

7) Every yard is 3 feet. Write an equation to express the total number of feet (Z) in (y) yards.

8) Every cup is 8 ounces. Write an equation to express the total number of ounces (Z) in (y) cups.

9) Every dollar is 10 dimes. Write an equation to express the total number of dimes (Z) in (y) dollars.

10) Every liter is 1,000 milliliters. Write an equation to express the total number of milliliters (Z) in (y) liters.

11) Every quarter is 25 pennies. Write an equation to express the total number of pennies (Z) in (y) quarters.

12) Every centimeter is 10 millimeters. Write an equation to express the total number of millimeters (Z) in (y) centimeters.

13) Every dollar is 4 quarters. Write an equation to express the total number of quarters (Z) in (y) dollars.

14) Every meter is 100 centimeters. Write an equation to express the total number of centimeters (Z) in (y) meters.

15) Every gallon is 4 quarts. Write an equation to express the total number of quarts (Z) in (y) gallons.

Answers

Ex. $y \times 1{,}000 = Z$

1. $y \times 12 = Z$
2. $y \times 16 = Z$
3. $y \times 1{,}000 = Z$
4. $y \times 2 = Z$
5. $y \times 5 = Z$
6. $y \times 100 = Z$
7. $y \times 3 = Z$
8. $y \times 8 = Z$
9. $y \times 10 = Z$
10. $y \times 1{,}000 = Z$
11. $y \times 25 = Z$
12. $y \times 10 = Z$
13. $y \times 4 = Z$
14. $y \times 100 = Z$
15. $y \times 4 = Z$

1-10	93	87	80	73	67	60	53	47	40	33
11-15	27	20	13	7	0					

Writing Equations from Ratios

Name:

Solve each problem.

Ex) Every quarter is 5 nickels. Write an equation to express the total number of nickels (Z) in (y) quarters.

1) Every quarter is 25 pennies. Write an equation to express the total number of pennies (Z) in (y) quarters.

2) Every centimeter is 10 millimeters. Write an equation to express the total number of millimeters (Z) in (y) centimeters.

3) Every gallon is 4 quarts. Write an equation to express the total number of quarts (Z) in (y) gallons.

4) Every meter is 100 centimeters. Write an equation to express the total number of centimeters (Z) in (y) meters.

5) Every kilometer is 1,000 meters. Write an equation to express the total number of meters (Z) in (y) kilometers.

6) Every foot is 12 inches. Write an equation to express the total number of inches (Z) in (y) feet.

7) Every liter is 1,000 milliliters. Write an equation to express the total number of milliliters (Z) in (y) liters.

8) Every pint is 2 cups. Write an equation to express the total number of cups (Z) in (y) pints.

9) Every dollar is 100 pennies. Write an equation to express the total number of pennies (Z) in (y) dollars.

10) Every dollar is 4 quarters. Write an equation to express the total number of quarters (Z) in (y) dollars.

11) Every dollar is 10 dimes. Write an equation to express the total number of dimes (Z) in (y) dollars.

12) Every yard is 3 feet. Write an equation to express the total number of feet (Z) in (y) yards.

13) For each pound there are 16 ounces. Write an equation to express the total number of ounces (Z) in (y) pounds.

14) For each kilogram there are 1,000 grams. Write an equation to express the total number of grams (Z) in (y) kilograms.

15) Every quart is 2 pints. Write an equation to express the total number of pints (Z) in (y) quarts.

Answers

Ex. $y \times 5 = Z$

1. _____
2. _____
3. _____
4. _____
5. _____
6. _____
7. _____
8. _____
9. _____
10. _____
11. _____
12. _____
13. _____
14. _____
15. _____

1-10	93	87	80	73	67	60	53	47	40	33
11-15	27	20	13	7	0					

Writing Equations from Ratios

Name: **Answer Key**

Solve each problem.

Ex) Every quarter is 5 nickels. Write an equation to express the total number of nickels (Z) in (y) quarters.

1) Every quarter is 25 pennies. Write an equation to express the total number of pennies (Z) in (y) quarters.

2) Every centimeter is 10 millimeters. Write an equation to express the total number of millimeters (Z) in (y) centimeters.

3) Every gallon is 4 quarts. Write an equation to express the total number of quarts (Z) in (y) gallons.

4) Every meter is 100 centimeters. Write an equation to express the total number of centimeters (Z) in (y) meters.

5) Every kilometer is 1,000 meters. Write an equation to express the total number of meters (Z) in (y) kilometers.

6) Every foot is 12 inches. Write an equation to express the total number of inches (Z) in (y) feet.

7) Every liter is 1,000 milliliters. Write an equation to express the total number of milliliters (Z) in (y) liters.

8) Every pint is 2 cups. Write an equation to express the total number of cups (Z) in (y) pints.

9) Every dollar is 100 pennies. Write an equation to express the total number of pennies (Z) in (y) dollars.

10) Every dollar is 4 quarters. Write an equation to express the total number of quarters (Z) in (y) dollars.

11) Every dollar is 10 dimes. Write an equation to express the total number of dimes (Z) in (y) dollars.

12) Every yard is 3 feet. Write an equation to express the total number of feet (Z) in (y) yards.

13) For each pound there are 16 ounces. Write an equation to express the total number of ounces (Z) in (y) pounds.

14) For each kilogram there are 1,000 grams. Write an equation to express the total number of grams (Z) in (y) kilograms.

15) Every quart is 2 pints. Write an equation to express the total number of pints (Z) in (y) quarts.

Answers

Ex. $y \times 5 = Z$

1. $y \times 25 = Z$
2. $y \times 10 = Z$
3. $y \times 4 = Z$
4. $y \times 100 = Z$
5. $y \times 1{,}000 = Z$
6. $y \times 12 = Z$
7. $y \times 1{,}000 = Z$
8. $y \times 2 = Z$
9. $y \times 100 = Z$
10. $y \times 4 = Z$
11. $y \times 10 = Z$
12. $y \times 3 = Z$
13. $y \times 16 = Z$
14. $y \times 1{,}000 = Z$
15. $y \times 2 = Z$

1-10	93	87	80	73	67	60	53	47	40	33
11-15	27	20	13	7	0					

Writing Equations from Ratios

Name:

Solve each problem.

Ex) Every quarter is 5 nickels. Write an equation to express the total number of nickels (Z) in (y) quarters.

1) Every dollar is 100 pennies. Write an equation to express the total number of pennies (Z) in (y) dollars.

2) Every quart is 2 pints. Write an equation to express the total number of pints (Z) in (y) quarts.

3) Every yard is 3 feet. Write an equation to express the total number of feet (Z) in (y) yards.

4) Every foot is 12 inches. Write an equation to express the total number of inches (Z) in (y) feet.

5) Every dollar is 10 dimes. Write an equation to express the total number of dimes (Z) in (y) dollars.

6) Every quarter is 25 pennies. Write an equation to express the total number of pennies (Z) in (y) quarters.

7) Every centimeter is 10 millimeters. Write an equation to express the total number of millimeters (Z) in (y) centimeters.

8) Every gallon is 4 quarts. Write an equation to express the total number of quarts (Z) in (y) gallons.

9) Every kilometer is 1,000 meters. Write an equation to express the total number of meters (Z) in (y) kilometers.

10) Every liter is 1,000 milliliters. Write an equation to express the total number of milliliters (Z) in (y) liters.

11) For each pound there are 16 ounces. Write an equation to express the total number of ounces (Z) in (y) pounds.

12) Every pint is 2 cups. Write an equation to express the total number of cups (Z) in (y) pints.

13) Every meter is 100 centimeters. Write an equation to express the total number of centimeters (Z) in (y) meters.

14) Every dollar is 4 quarters. Write an equation to express the total number of quarters (Z) in (y) dollars.

15) Every cup is 8 ounces. Write an equation to express the total number of ounces (Z) in (y) cups.

Answers

Ex. $y \times 5 = Z$

1. _____
2. _____
3. _____
4. _____
5. _____
6. _____
7. _____
8. _____
9. _____
10. _____
11. _____
12. _____
13. _____
14. _____
15. _____

1-10	93	87	80	73	67	60	53	47	40	33
11-15	27	20	13	7	0					

Writing Equations from Ratios

Name: **Answer Key**

Solve each problem.

Ex) Every quarter is 5 nickels. Write an equation to express the total number of nickels (Z) in (y) quarters.

1) Every dollar is 100 pennies. Write an equation to express the total number of pennies (Z) in (y) dollars.

2) Every quart is 2 pints. Write an equation to express the total number of pints (Z) in (y) quarts.

3) Every yard is 3 feet. Write an equation to express the total number of feet (Z) in (y) yards.

4) Every foot is 12 inches. Write an equation to express the total number of inches (Z) in (y) feet.

5) Every dollar is 10 dimes. Write an equation to express the total number of dimes (Z) in (y) dollars.

6) Every quarter is 25 pennies. Write an equation to express the total number of pennies (Z) in (y) quarters.

7) Every centimeter is 10 millimeters. Write an equation to express the total number of millimeters (Z) in (y) centimeters.

8) Every gallon is 4 quarts. Write an equation to express the total number of quarts (Z) in (y) gallons.

9) Every kilometer is 1,000 meters. Write an equation to express the total number of meters (Z) in (y) kilometers.

10) Every liter is 1,000 milliliters. Write an equation to express the total number of milliliters (Z) in (y) liters.

11) For each pound there are 16 ounces. Write an equation to express the total number of ounces (Z) in (y) pounds.

12) Every pint is 2 cups. Write an equation to express the total number of cups (Z) in (y) pints.

13) Every meter is 100 centimeters. Write an equation to express the total number of centimeters (Z) in (y) meters.

14) Every dollar is 4 quarters. Write an equation to express the total number of quarters (Z) in (y) dollars.

15) Every cup is 8 ounces. Write an equation to express the total number of ounces (Z) in (y) cups.

Answers

Ex. $y \times 5 = Z$

1. $y \times 100 = Z$
2. $y \times 2 = Z$
3. $y \times 3 = Z$
4. $y \times 12 = Z$
5. $y \times 10 = Z$
6. $y \times 25 = Z$
7. $y \times 10 = Z$
8. $y \times 4 = Z$
9. $y \times 1{,}000 = Z$
10. $y \times 1{,}000 = Z$
11. $y \times 16 = Z$
12. $y \times 2 = Z$
13. $y \times 100 = Z$
14. $y \times 4 = Z$
15. $y \times 8 = Z$

1-10	93	87	80	73	67	60	53	47	40	33
11-15	27	20	13	7	0					

Writing Equations from Ratios

Name:

Solve each problem.

Ex) For each pound there are 16 ounces. Write an equation to express the total number of ounces (Z) in (y) pounds.

1) Every meter is 100 centimeters. Write an equation to express the total number of centimeters (Z) in (y) meters.

2) Every dollar is 4 quarters. Write an equation to express the total number of quarters (Z) in (y) dollars.

3) Every quart is 2 pints. Write an equation to express the total number of pints (Z) in (y) quarts.

4) Every kilometer is 1,000 meters. Write an equation to express the total number of meters (Z) in (y) kilometers.

5) Every liter is 1,000 milliliters. Write an equation to express the total number of milliliters (Z) in (y) liters.

6) Every dollar is 10 dimes. Write an equation to express the total number of dimes (Z) in (y) dollars.

7) For each kilogram there are 1,000 grams. Write an equation to express the total number of grams (Z) in (y) kilograms.

8) Every pint is 2 cups. Write an equation to express the total number of cups (Z) in (y) pints.

9) Every foot is 12 inches. Write an equation to express the total number of inches (Z) in (y) feet.

10) Every quarter is 5 nickels. Write an equation to express the total number of nickels (Z) in (y) quarters.

11) Every dollar is 100 pennies. Write an equation to express the total number of pennies (Z) in (y) dollars.

12) Every gallon is 4 quarts. Write an equation to express the total number of quarts (Z) in (y) gallons.

13) Every quarter is 25 pennies. Write an equation to express the total number of pennies (Z) in (y) quarters.

14) Every centimeter is 10 millimeters. Write an equation to express the total number of millimeters (Z) in (y) centimeters.

15) Every cup is 8 ounces. Write an equation to express the total number of ounces (Z) in (y) cups.

Answers

Ex. $y \times 16 = Z$

1. _____
2. _____
3. _____
4. _____
5. _____
6. _____
7. _____
8. _____
9. _____
10. _____
11. _____
12. _____
13. _____
14. _____
15. _____

1-10	93	87	80	73	67	60	53	47	40	33
11-15	27	20	13	7	0					

Writing Equations from Ratios Name: **Answer Key**

Solve each problem.

Ex) For each pound there are 16 ounces. Write an equation to express the total number of ounces (Z) in (y) pounds.

1) Every meter is 100 centimeters. Write an equation to express the total number of centimeters (Z) in (y) meters.

2) Every dollar is 4 quarters. Write an equation to express the total number of quarters (Z) in (y) dollars.

3) Every quart is 2 pints. Write an equation to express the total number of pints (Z) in (y) quarts.

4) Every kilometer is 1,000 meters. Write an equation to express the total number of meters (Z) in (y) kilometers.

5) Every liter is 1,000 milliliters. Write an equation to express the total number of milliliters (Z) in (y) liters.

6) Every dollar is 10 dimes. Write an equation to express the total number of dimes (Z) in (y) dollars.

7) For each kilogram there are 1,000 grams. Write an equation to express the total number of grams (Z) in (y) kilograms.

8) Every pint is 2 cups. Write an equation to express the total number of cups (Z) in (y) pints.

9) Every foot is 12 inches. Write an equation to express the total number of inches (Z) in (y) feet.

10) Every quarter is 5 nickels. Write an equation to express the total number of nickels (Z) in (y) quarters.

11) Every dollar is 100 pennies. Write an equation to express the total number of pennies (Z) in (y) dollars.

12) Every gallon is 4 quarts. Write an equation to express the total number of quarts (Z) in (y) gallons.

13) Every quarter is 25 pennies. Write an equation to express the total number of pennies (Z) in (y) quarters.

14) Every centimeter is 10 millimeters. Write an equation to express the total number of millimeters (Z) in (y) centimeters.

15) Every cup is 8 ounces. Write an equation to express the total number of ounces (Z) in (y) cups.

Answers

Ex. $y \times 16 = Z$

1. $y \times 100 = Z$
2. $y \times 4 = Z$
3. $y \times 2 = Z$
4. $y \times 1{,}000 = Z$
5. $y \times 1{,}000 = Z$
6. $y \times 10 = Z$
7. $y \times 1{,}000 = Z$
8. $y \times 2 = Z$
9. $y \times 12 = Z$
10. $y \times 5 = Z$
11. $y \times 100 = Z$
12. $y \times 4 = Z$
13. $y \times 25 = Z$
14. $y \times 10 = Z$
15. $y \times 8 = Z$

1-10	93	87	80	73	67	60	53	47	40	33
11-15	27	20	13	7	0					

Writing Equations from Ratios

Name:

Solve each problem.

Ex) Every gallon is 4 quarts. Write an equation to express the total number of quarts (Z) in (y) gallons.

1) Every yard is 3 feet. Write an equation to express the total number of feet (Z) in (y) yards.

2) Every dollar is 100 pennies. Write an equation to express the total number of pennies (Z) in (y) dollars.

3) Every meter is 100 centimeters. Write an equation to express the total number of centimeters (Z) in (y) meters.

4) Every liter is 1,000 milliliters. Write an equation to express the total number of milliliters (Z) in (y) liters.

5) For each pound there are 16 ounces. Write an equation to express the total number of ounces (Z) in (y) pounds.

6) Every pint is 2 cups. Write an equation to express the total number of cups (Z) in (y) pints.

7) For each kilogram there are 1,000 grams. Write an equation to express the total number of grams (Z) in (y) kilograms.

8) Every dollar is 10 dimes. Write an equation to express the total number of dimes (Z) in (y) dollars.

9) Every dollar is 4 quarters. Write an equation to express the total number of quarters (Z) in (y) dollars.

10) Every centimeter is 10 millimeters. Write an equation to express the total number of millimeters (Z) in (y) centimeters.

11) Every quarter is 25 pennies. Write an equation to express the total number of pennies (Z) in (y) quarters.

12) Every kilometer is 1,000 meters. Write an equation to express the total number of meters (Z) in (y) kilometers.

13) Every foot is 12 inches. Write an equation to express the total number of inches (Z) in (y) feet.

14) Every cup is 8 ounces. Write an equation to express the total number of ounces (Z) in (y) cups.

15) Every quart is 2 pints. Write an equation to express the total number of pints (Z) in (y) quarts.

Answers

Ex. $y \times 4 = Z$

1. _____
2. _____
3. _____
4. _____
5. _____
6. _____
7. _____
8. _____
9. _____
10. _____
11. _____
12. _____
13. _____
14. _____
15. _____

1-10	93	87	80	73	67	60	53	47	40	33
11-15	27	20	13	7	0					

Solve each problem.

Ex) Every gallon is 4 quarts. Write an equation to express the total number of quarts (Z) in (y) gallons.

1) Every yard is 3 feet. Write an equation to express the total number of feet (Z) in (y) yards.

2) Every dollar is 100 pennies. Write an equation to express the total number of pennies (Z) in (y) dollars.

3) Every meter is 100 centimeters. Write an equation to express the total number of centimeters (Z) in (y) meters.

4) Every liter is 1,000 milliliters. Write an equation to express the total number of milliliters (Z) in (y) liters.

5) For each pound there are 16 ounces. Write an equation to express the total number of ounces (Z) in (y) pounds.

6) Every pint is 2 cups. Write an equation to express the total number of cups (Z) in (y) pints.

7) For each kilogram there are 1,000 grams. Write an equation to express the total number of grams (Z) in (y) kilograms.

8) Every dollar is 10 dimes. Write an equation to express the total number of dimes (Z) in (y) dollars.

9) Every dollar is 4 quarters. Write an equation to express the total number of quarters (Z) in (y) dollars.

10) Every centimeter is 10 millimeters. Write an equation to express the total number of millimeters (Z) in (y) centimeters.

11) Every quarter is 25 pennies. Write an equation to express the total number of pennies (Z) in (y) quarters.

12) Every kilometer is 1,000 meters. Write an equation to express the total number of meters (Z) in (y) kilometers.

13) Every foot is 12 inches. Write an equation to express the total number of inches (Z) in (y) feet.

14) Every cup is 8 ounces. Write an equation to express the total number of ounces (Z) in (y) cups.

15) Every quart is 2 pints. Write an equation to express the total number of pints (Z) in (y) quarts.

Answers

Ex. $y \times 4 = Z$

1. $y \times 3 = Z$
2. $y \times 100 = Z$
3. $y \times 100 = Z$
4. $y \times 1{,}000 = Z$
5. $y \times 16 = Z$
6. $y \times 2 = Z$
7. $y \times 1{,}000 = Z$
8. $y \times 10 = Z$
9. $y \times 4 = Z$
10. $y \times 10 = Z$
11. $y \times 25 = Z$
12. $y \times 1{,}000 = Z$
13. $y \times 12 = Z$
14. $y \times 8 = Z$
15. $y \times 2 = Z$

1-10	93	87	80	73	67	60	53	47	40	33
11-15	27	20	13	7	0					

Writing Equations from Ratios

Name:

Solve each problem.

Ex) For each kilogram there are 1,000 grams. Write an equation to express the total number of grams (Z) in (y) kilograms.

1) Every quarter is 25 pennies. Write an equation to express the total number of pennies (Z) in (y) quarters.

2) Every dollar is 100 pennies. Write an equation to express the total number of pennies (Z) in (y) dollars.

3) Every cup is 8 ounces. Write an equation to express the total number of ounces (Z) in (y) cups.

4) Every pint is 2 cups. Write an equation to express the total number of cups (Z) in (y) pints.

5) Every foot is 12 inches. Write an equation to express the total number of inches (Z) in (y) feet.

6) Every quart is 2 pints. Write an equation to express the total number of pints (Z) in (y) quarts.

7) Every yard is 3 feet. Write an equation to express the total number of feet (Z) in (y) yards.

8) Every meter is 100 centimeters. Write an equation to express the total number of centimeters (Z) in (y) meters.

9) Every dollar is 10 dimes. Write an equation to express the total number of dimes (Z) in (y) dollars.

10) Every centimeter is 10 millimeters. Write an equation to express the total number of millimeters (Z) in (y) centimeters.

11) Every dollar is 4 quarters. Write an equation to express the total number of quarters (Z) in (y) dollars.

12) Every kilometer is 1,000 meters. Write an equation to express the total number of meters (Z) in (y) kilometers.

13) Every gallon is 4 quarts. Write an equation to express the total number of quarts (Z) in (y) gallons.

14) Every quarter is 5 nickels. Write an equation to express the total number of nickels (Z) in (y) quarters.

15) For each pound there are 16 ounces. Write an equation to express the total number of ounces (Z) in (y) pounds.

Answers

Ex. $y \times 1{,}000 = Z$

1. _____
2. _____
3. _____
4. _____
5. _____
6. _____
7. _____
8. _____
9. _____
10. _____
11. _____
12. _____
13. _____
14. _____
15. _____

1-10	93	87	80	73	67	60	53	47	40	33
11-15	27	20	13	7	0					

Writing Equations from Ratios

Name: **Answer Key**

Solve each problem.

Ex) For each kilogram there are 1,000 grams. Write an equation to express the total number of grams (Z) in (y) kilograms.

1) Every quarter is 25 pennies. Write an equation to express the total number of pennies (Z) in (y) quarters.

2) Every dollar is 100 pennies. Write an equation to express the total number of pennies (Z) in (y) dollars.

3) Every cup is 8 ounces. Write an equation to express the total number of ounces (Z) in (y) cups.

4) Every pint is 2 cups. Write an equation to express the total number of cups (Z) in (y) pints.

5) Every foot is 12 inches. Write an equation to express the total number of inches (Z) in (y) feet.

6) Every quart is 2 pints. Write an equation to express the total number of pints (Z) in (y) quarts.

7) Every yard is 3 feet. Write an equation to express the total number of feet (Z) in (y) yards.

8) Every meter is 100 centimeters. Write an equation to express the total number of centimeters (Z) in (y) meters.

9) Every dollar is 10 dimes. Write an equation to express the total number of dimes (Z) in (y) dollars.

10) Every centimeter is 10 millimeters. Write an equation to express the total number of millimeters (Z) in (y) centimeters.

11) Every dollar is 4 quarters. Write an equation to express the total number of quarters (Z) in (y) dollars.

12) Every kilometer is 1,000 meters. Write an equation to express the total number of meters (Z) in (y) kilometers.

13) Every gallon is 4 quarts. Write an equation to express the total number of quarts (Z) in (y) gallons.

14) Every quarter is 5 nickels. Write an equation to express the total number of nickels (Z) in (y) quarters.

15) For each pound there are 16 ounces. Write an equation to express the total number of ounces (Z) in (y) pounds.

Answers

Ex. $y \times 1{,}000 = Z$

1. $y \times 25 = Z$
2. $y \times 100 = Z$
3. $y \times 8 = Z$
4. $y \times 2 = Z$
5. $y \times 12 = Z$
6. $y \times 2 = Z$
7. $y \times 3 = Z$
8. $y \times 100 = Z$
9. $y \times 10 = Z$
10. $y \times 10 = Z$
11. $y \times 4 = Z$
12. $y \times 1{,}000 = Z$
13. $y \times 4 = Z$
14. $y \times 5 = Z$
15. $y \times 16 = Z$

1-10	93	87	80	73	67	60	53	47	40	33
11-15	27	20	13	7	0					

Writing Equations from Ratios

Name:

Solve each problem.

Ex) Every dollar is 4 quarters. Write an equation to express the total number of quarters (Z) in (y) dollars.

1) Every kilometer is 1,000 meters. Write an equation to express the total number of meters (Z) in (y) kilometers.

2) Every foot is 12 inches. Write an equation to express the total number of inches (Z) in (y) feet.

3) Every quarter is 5 nickels. Write an equation to express the total number of nickels (Z) in (y) quarters.

4) For each pound there are 16 ounces. Write an equation to express the total number of ounces (Z) in (y) pounds.

5) Every gallon is 4 quarts. Write an equation to express the total number of quarts (Z) in (y) gallons.

6) Every quarter is 25 pennies. Write an equation to express the total number of pennies (Z) in (y) quarters.

7) Every centimeter is 10 millimeters. Write an equation to express the total number of millimeters (Z) in (y) centimeters.

8) Every yard is 3 feet. Write an equation to express the total number of feet (Z) in (y) yards.

9) Every cup is 8 ounces. Write an equation to express the total number of ounces (Z) in (y) cups.

10) Every dollar is 10 dimes. Write an equation to express the total number of dimes (Z) in (y) dollars.

11) Every quart is 2 pints. Write an equation to express the total number of pints (Z) in (y) quarts.

12) Every meter is 100 centimeters. Write an equation to express the total number of centimeters (Z) in (y) meters.

13) Every dollar is 100 pennies. Write an equation to express the total number of pennies (Z) in (y) dollars.

14) Every pint is 2 cups. Write an equation to express the total number of cups (Z) in (y) pints.

15) For each kilogram there are 1,000 grams. Write an equation to express the total number of grams (Z) in (y) kilograms.

Answers

Ex. $y \times 4 = Z$

1. _____
2. _____
3. _____
4. _____
5. _____
6. _____
7. _____
8. _____
9. _____
10. _____
11. _____
12. _____
13. _____
14. _____
15. _____

1-10	93	87	80	73	67	60	53	47	40	33
11-15	27	20	13	7	0					

Writing Equations from Ratios

Name: **Answer Key**

Solve each problem.

Ex) Every dollar is 4 quarters. Write an equation to express the total number of quarters (Z) in (y) dollars.

1) Every kilometer is 1,000 meters. Write an equation to express the total number of meters (Z) in (y) kilometers.

2) Every foot is 12 inches. Write an equation to express the total number of inches (Z) in (y) feet.

3) Every quarter is 5 nickels. Write an equation to express the total number of nickels (Z) in (y) quarters.

4) For each pound there are 16 ounces. Write an equation to express the total number of ounces (Z) in (y) pounds.

5) Every gallon is 4 quarts. Write an equation to express the total number of quarts (Z) in (y) gallons.

6) Every quarter is 25 pennies. Write an equation to express the total number of pennies (Z) in (y) quarters.

7) Every centimeter is 10 millimeters. Write an equation to express the total number of millimeters (Z) in (y) centimeters.

8) Every yard is 3 feet. Write an equation to express the total number of feet (Z) in (y) yards.

9) Every cup is 8 ounces. Write an equation to express the total number of ounces (Z) in (y) cups.

10) Every dollar is 10 dimes. Write an equation to express the total number of dimes (Z) in (y) dollars.

11) Every quart is 2 pints. Write an equation to express the total number of pints (Z) in (y) quarts.

12) Every meter is 100 centimeters. Write an equation to express the total number of centimeters (Z) in (y) meters.

13) Every dollar is 100 pennies. Write an equation to express the total number of pennies (Z) in (y) dollars.

14) Every pint is 2 cups. Write an equation to express the total number of cups (Z) in (y) pints.

15) For each kilogram there are 1,000 grams. Write an equation to express the total number of grams (Z) in (y) kilograms.

Answers

Ex. $y \times 4 = Z$

1. $y \times 1{,}000 = Z$
2. $y \times 12 = Z$
3. $y \times 5 = Z$
4. $y \times 16 = Z$
5. $y \times 4 = Z$
6. $y \times 25 = Z$
7. $y \times 10 = Z$
8. $y \times 3 = Z$
9. $y \times 8 = Z$
10. $y \times 10 = Z$
11. $y \times 2 = Z$
12. $y \times 100 = Z$
13. $y \times 100 = Z$
14. $y \times 2 = Z$
15. $y \times 1{,}000 = Z$

1-10	93	87	80	73	67	60	53	47	40	33
11-15	27	20	13	7	0					

Writing Equations from Ratios

Name:

Solve each problem.

Ex) Every quart is 2 pints. Write an equation to express the total number of pints (Z) in (y) quarts.

1) Every pint is 2 cups. Write an equation to express the total number of cups (Z) in (y) pints.

2) For each kilogram there are 1,000 grams. Write an equation to express the total number of grams (Z) in (y) kilograms.

3) Every quarter is 25 pennies. Write an equation to express the total number of pennies (Z) in (y) quarters.

4) Every dollar is 4 quarters. Write an equation to express the total number of quarters (Z) in (y) dollars.

5) Every meter is 100 centimeters. Write an equation to express the total number of centimeters (Z) in (y) meters.

6) Every centimeter is 10 millimeters. Write an equation to express the total number of millimeters (Z) in (y) centimeters.

7) Every liter is 1,000 milliliters. Write an equation to express the total number of milliliters (Z) in (y) liters.

8) Every cup is 8 ounces. Write an equation to express the total number of ounces (Z) in (y) cups.

9) Every gallon is 4 quarts. Write an equation to express the total number of quarts (Z) in (y) gallons.

10) Every dollar is 10 dimes. Write an equation to express the total number of dimes (Z) in (y) dollars.

11) Every yard is 3 feet. Write an equation to express the total number of feet (Z) in (y) yards.

12) For each pound there are 16 ounces. Write an equation to express the total number of ounces (Z) in (y) pounds.

13) Every kilometer is 1,000 meters. Write an equation to express the total number of meters (Z) in (y) kilometers.

14) Every quarter is 5 nickels. Write an equation to express the total number of nickels (Z) in (y) quarters.

15) Every dollar is 100 pennies. Write an equation to express the total number of pennies (Z) in (y) dollars.

Answers

Ex. $y \times 2 = Z$

1. _____
2. _____
3. _____
4. _____
5. _____
6. _____
7. _____
8. _____
9. _____
10. _____
11. _____
12. _____
13. _____
14. _____
15. _____

1-10	93	87	80	73	67	60	53	47	40	33
11-15	27	20	13	7	0					

Writing Equations from Ratios Name: **Answer Key**

Solve each problem.

Ex) Every quart is 2 pints. Write an equation to express the total number of pints (Z) in (y) quarts.

1) Every pint is 2 cups. Write an equation to express the total number of cups (Z) in (y) pints.

2) For each kilogram there are 1,000 grams. Write an equation to express the total number of grams (Z) in (y) kilograms.

3) Every quarter is 25 pennies. Write an equation to express the total number of pennies (Z) in (y) quarters.

4) Every dollar is 4 quarters. Write an equation to express the total number of quarters (Z) in (y) dollars.

5) Every meter is 100 centimeters. Write an equation to express the total number of centimeters (Z) in (y) meters.

6) Every centimeter is 10 millimeters. Write an equation to express the total number of millimeters (Z) in (y) centimeters.

7) Every liter is 1,000 milliliters. Write an equation to express the total number of milliliters (Z) in (y) liters.

8) Every cup is 8 ounces. Write an equation to express the total number of ounces (Z) in (y) cups.

9) Every gallon is 4 quarts. Write an equation to express the total number of quarts (Z) in (y) gallons.

10) Every dollar is 10 dimes. Write an equation to express the total number of dimes (Z) in (y) dollars.

11) Every yard is 3 feet. Write an equation to express the total number of feet (Z) in (y) yards.

12) For each pound there are 16 ounces. Write an equation to express the total number of ounces (Z) in (y) pounds.

13) Every kilometer is 1,000 meters. Write an equation to express the total number of meters (Z) in (y) kilometers.

14) Every quarter is 5 nickels. Write an equation to express the total number of nickels (Z) in (y) quarters.

15) Every dollar is 100 pennies. Write an equation to express the total number of pennies (Z) in (y) dollars.

Answers

Ex. $y \times 2 = Z$

1. $y \times 2 = Z$
2. $y \times 1{,}000 = Z$
3. $y \times 25 = Z$
4. $y \times 4 = Z$
5. $y \times 100 = Z$
6. $y \times 10 = Z$
7. $y \times 1{,}000 = Z$
8. $y \times 8 = Z$
9. $y \times 4 = Z$
10. $y \times 10 = Z$
11. $y \times 3 = Z$
12. $y \times 16 = Z$
13. $y \times 1{,}000 = Z$
14. $y \times 5 = Z$
15. $y \times 100 = Z$

1-10	93	87	80	73	67	60	53	47	40	33
11-15	27	20	13	7	0					

Writing Equations from Ratios

Name:

Solve each problem.

Ex) For each pound there are 16 ounces. Write an equation to express the total number of ounces (Z) in (y) pounds.

1) Every dollar is 10 dimes. Write an equation to express the total number of dimes (Z) in (y) dollars.

2) Every cup is 8 ounces. Write an equation to express the total number of ounces (Z) in (y) cups.

3) Every dollar is 4 quarters. Write an equation to express the total number of quarters (Z) in (y) dollars.

4) Every pint is 2 cups. Write an equation to express the total number of cups (Z) in (y) pints.

5) For each kilogram there are 1,000 grams. Write an equation to express the total number of grams (Z) in (y) kilograms.

6) Every quart is 2 pints. Write an equation to express the total number of pints (Z) in (y) quarts.

7) Every foot is 12 inches. Write an equation to express the total number of inches (Z) in (y) feet.

8) Every dollar is 100 pennies. Write an equation to express the total number of pennies (Z) in (y) dollars.

9) Every liter is 1,000 milliliters. Write an equation to express the total number of milliliters (Z) in (y) liters.

10) Every quarter is 25 pennies. Write an equation to express the total number of pennies (Z) in (y) quarters.

11) Every gallon is 4 quarts. Write an equation to express the total number of quarts (Z) in (y) gallons.

12) Every meter is 100 centimeters. Write an equation to express the total number of centimeters (Z) in (y) meters.

13) Every kilometer is 1,000 meters. Write an equation to express the total number of meters (Z) in (y) kilometers.

14) Every centimeter is 10 millimeters. Write an equation to express the total number of millimeters (Z) in (y) centimeters.

15) Every quarter is 5 nickels. Write an equation to express the total number of nickels (Z) in (y) quarters.

Answers

Ex. $y \times 16 = Z$

1. _____
2. _____
3. _____
4. _____
5. _____
6. _____
7. _____
8. _____
9. _____
10. _____
11. _____
12. _____
13. _____
14. _____
15. _____

1-10	93	87	80	73	67	60	53	47	40	33
11-15	27	20	13	7	0					

Writing Equations from Ratios Name: **Answer Key**

Solve each problem.

Ex) For each pound there are 16 ounces. Write an equation to express the total number of ounces (Z) in (y) pounds.

1) Every dollar is 10 dimes. Write an equation to express the total number of dimes (Z) in (y) dollars.

2) Every cup is 8 ounces. Write an equation to express the total number of ounces (Z) in (y) cups.

3) Every dollar is 4 quarters. Write an equation to express the total number of quarters (Z) in (y) dollars.

4) Every pint is 2 cups. Write an equation to express the total number of cups (Z) in (y) pints.

5) For each kilogram there are 1,000 grams. Write an equation to express the total number of grams (Z) in (y) kilograms.

6) Every quart is 2 pints. Write an equation to express the total number of pints (Z) in (y) quarts.

7) Every foot is 12 inches. Write an equation to express the total number of inches (Z) in (y) feet.

8) Every dollar is 100 pennies. Write an equation to express the total number of pennies (Z) in (y) dollars.

9) Every liter is 1,000 milliliters. Write an equation to express the total number of milliliters (Z) in (y) liters.

10) Every quarter is 25 pennies. Write an equation to express the total number of pennies (Z) in (y) quarters.

11) Every gallon is 4 quarts. Write an equation to express the total number of quarts (Z) in (y) gallons.

12) Every meter is 100 centimeters. Write an equation to express the total number of centimeters (Z) in (y) meters.

13) Every kilometer is 1,000 meters. Write an equation to express the total number of meters (Z) in (y) kilometers.

14) Every centimeter is 10 millimeters. Write an equation to express the total number of millimeters (Z) in (y) centimeters.

15) Every quarter is 5 nickels. Write an equation to express the total number of nickels (Z) in (y) quarters.

Answers

Ex. $y \times 16 = Z$

1. $y \times 10 = Z$
2. $y \times 8 = Z$
3. $y \times 4 = Z$
4. $y \times 2 = Z$
5. $y \times 1{,}000 = Z$
6. $y \times 2 = Z$
7. $y \times 12 = Z$
8. $y \times 100 = Z$
9. $y \times 1{,}000 = Z$
10. $y \times 25 = Z$
11. $y \times 4 = Z$
12. $y \times 100 = Z$
13. $y \times 1{,}000 = Z$
14. $y \times 10 = Z$
15. $y \times 5 = Z$

1-10	93	87	80	73	67	60	53	47	40	33
11-15	27	20	13	7	0					