Reading a Pie Graph

Name:

Use the graph to solve.

Favorite Game Character

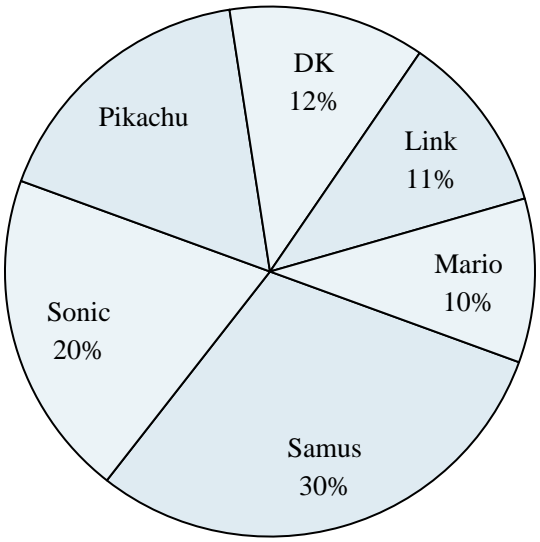

1) Which character was the most popular?

2) What percent of people said Samus was their favorite?

3) Which character was the least popular?

4) Which two characters did about half the people say was their favorite?

5) What percent of people said either Pikachu or DK was their favorite?

Class Election Results

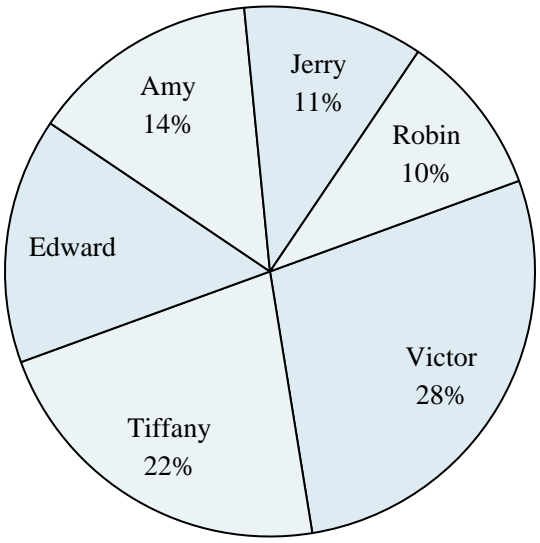

6) Who got the least number of votes?

7) Who won the election?

8) What percent of people voted for either Robin or Tiffany?

9) Which two candidates had about half the votes?

10) What percent of people voted for Jerry?

Answers

1. _____
2. _____
3. _____
4. _____
5. _____
6. _____
7. _____
8. _____
9. _____
10. _____

1-10	90	80	70	60	50	40	30	20	10	0

Reading a Pie Graph

Name: **Answer Key**

Use the graph to solve.

Favorite Game Character

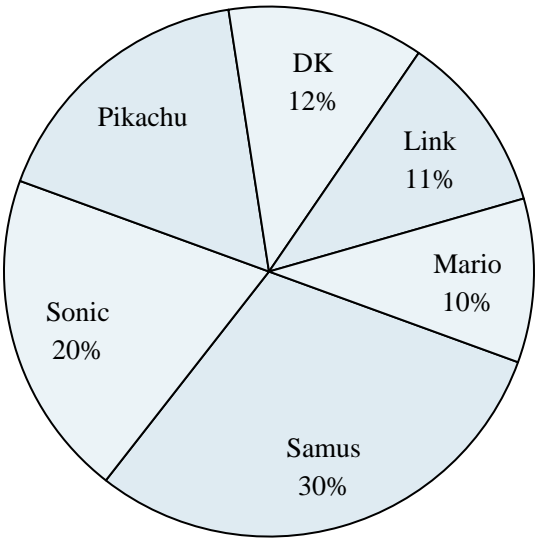

1) Which character was the most popular?

2) What percent of people said Samus was their favorite?

3) Which character was the least popular?

4) Which two characters did about half the people say was their favorite?

5) What percent of people said either Pikachu or DK was their favorite?

Class Election Results

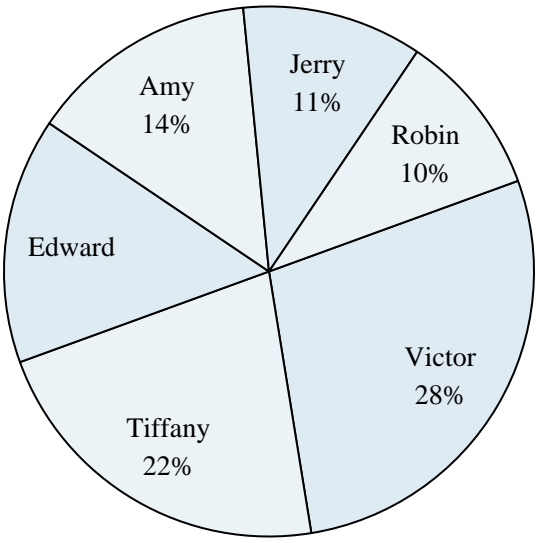

6) Who got the least number of votes?

7) Who won the election?

8) What percent of people voted for either Robin or Tiffany?

9) Which two candidates had about half the votes?

10) What percent of people voted for Jerry?

Answers

1. **Samus**
2. **30%**
3. **Mario**
4. **Samus & Sonic**
5. **29%**
6. **Robin**
7. **Victor**
8. **32%**
9. **Victor & Tiffany**
10. **11%**

1-10	90	80	70	60	50	40	30	20	10	0