Use the numberlines to find the absolute value.

1)

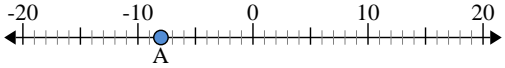

a. What is the value of 'A'?

b. How far is 'A' from 0 (absolute value)?

2)

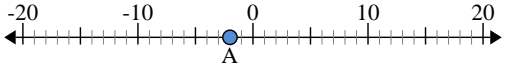

a. What is the value of 'A'?

b. How far is 'A' from 0 (absolute value)?

3)

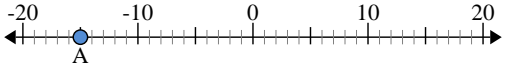

a. What is the value of 'A'?

Answers

1. _____ _____
2. _____ _____
3. _____ _____
4. _____ _____
5. _____ _____
6. _____ _____
7. _____ _____
8. _____ _____
9. _____ _____
10. _____ _____

1-10	90	80	70	60	50	40	30	20	10	0

Understanding Absolute Value

Name: **Answer Key**

Use the numberlines to find the absolute value.

1)

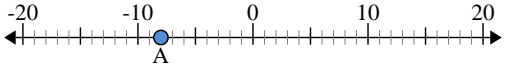

a. What is the value of 'A'?

b. How far is 'A' from 0 (absolute value)?

2)

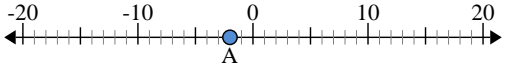

a. What is the value of 'A'?

b. How far is 'A' from 0 (absolute value)?

3)

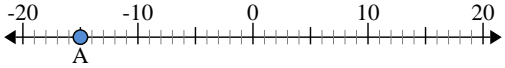

a. What is the value of 'A'?

Answers

1.	-8	8
2.	-2	2
3.	-15	15
4.	-13	13
5.	20	20
6.	14	14
7.	0	0
8.	4	4
9.	19	19
10.	3	3

1-10	90	80	70	60	50	40	30	20	10	0