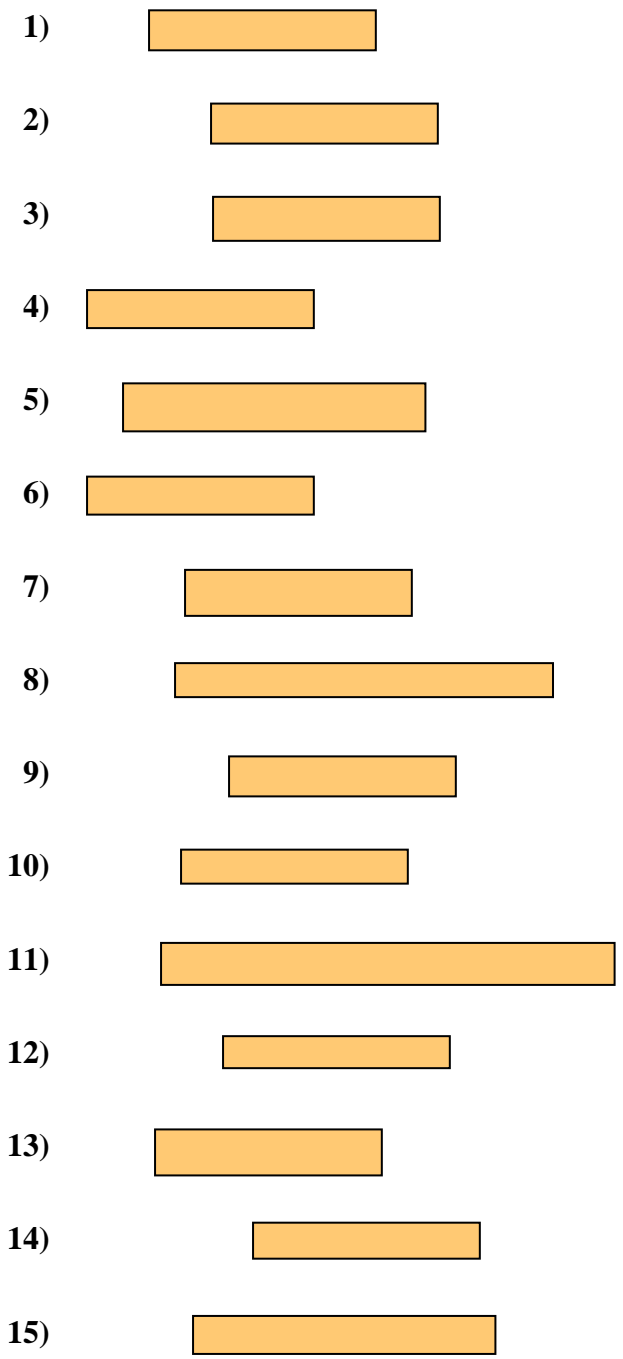

Measure each of the bars (in centimeters) and then generate a line plot based on the information.

Line Plot

Answers

1. _____
2. _____
3. _____
4. _____
5. _____
6. _____
7. _____
8. _____
9. _____
10. _____
11. _____
12. _____
13. _____
14. _____
15. _____

1-10	93	87	80	73	67	60	53	47	40	33
11-15	27	20	13	7	0					

Name: **Answer Key**

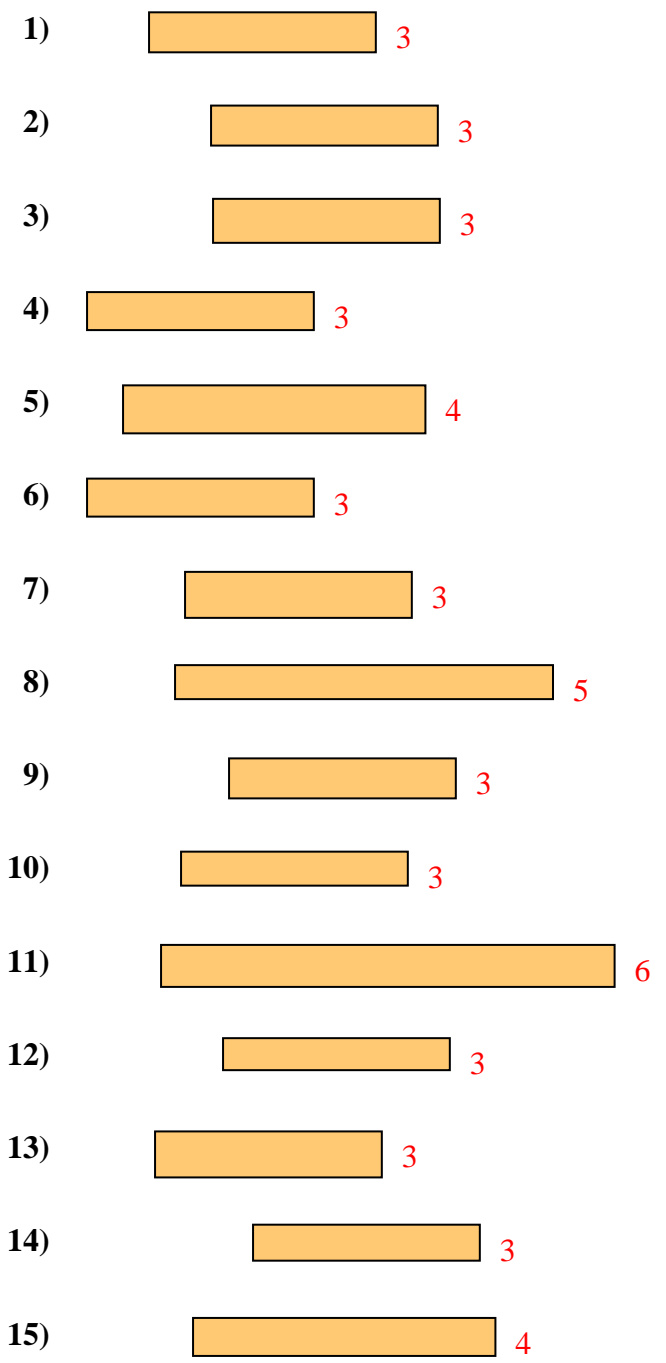

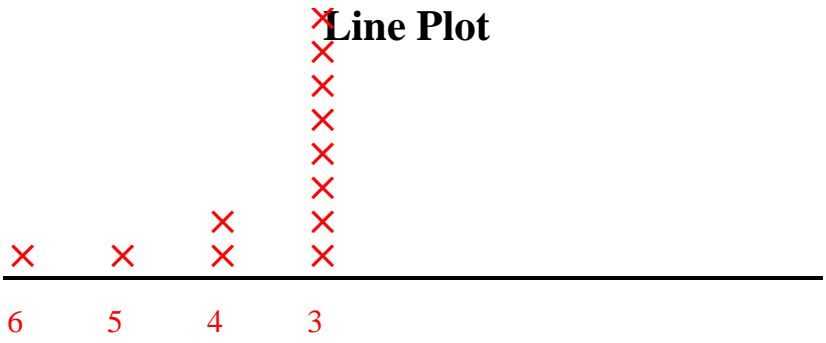

Measure each of the bars (in centimeters) and then generate a line plot based on the information.

Answers

1. 3
2. 3
3. 3
4. 3
5. 4
6. 3
7. 3
8. 5
9. 3
10. 3
11. 6
12. 3
13. 3
14. 3
15. 4

1-10	93	87	80	73	67	60	53	47	40	33
11-15	27	20	13	7	0					