Dividing Unit Fractions with a Numberline

Name:

Use the numberline to solve each problem. The first is marked for you.

1)

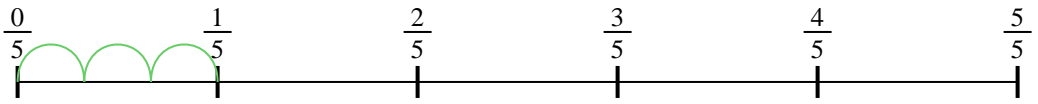

$\frac{1}{5} \div 3$

2)

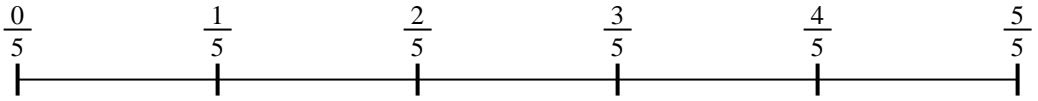

$\frac{1}{5} \div 2$

3)

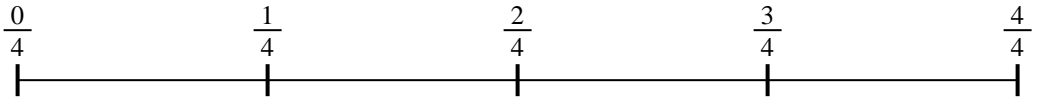

$\frac{1}{4} \div 3$

4)

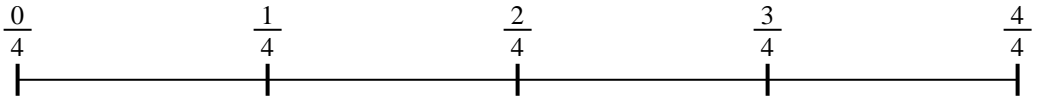

$\frac{1}{4} \div 4$

5)

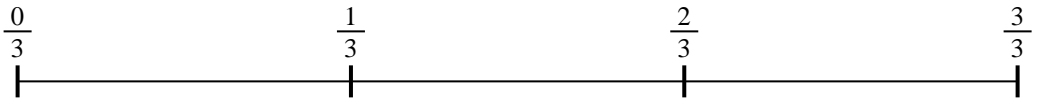

$\frac{1}{3} \div 4$

6)

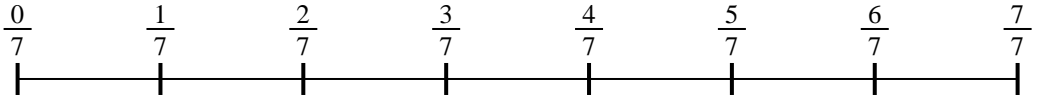

$\frac{1}{7} \div 6$

7)

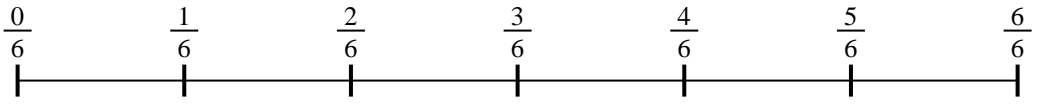

$\frac{1}{6} \div 4$

8)

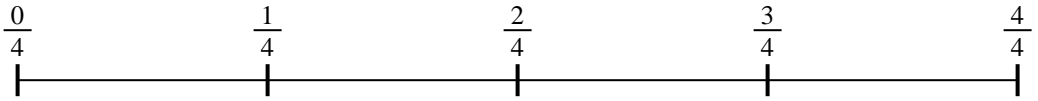

$\frac{1}{4} \div 6$

9)

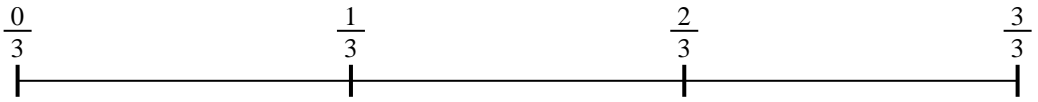

$\frac{1}{3} \div 2$

Answers

1. _____
2. _____
3. _____
4. _____
5. _____
6. _____
7. _____
8. _____
9. _____

1-9	89	78	67	56	44	33	22	11	0

Dividing Unit Fractions with a Numberline Name: **Answer Key**

Use the numberline to solve each problem. The first is marked for you.

1)

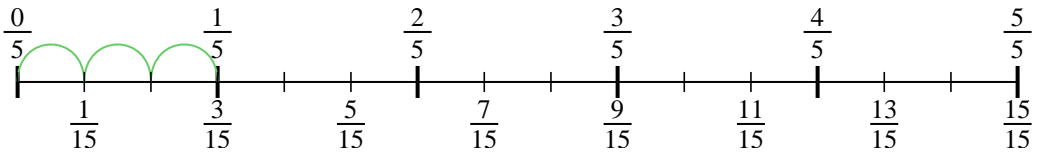

$\frac{1}{5} \div 3$

2)

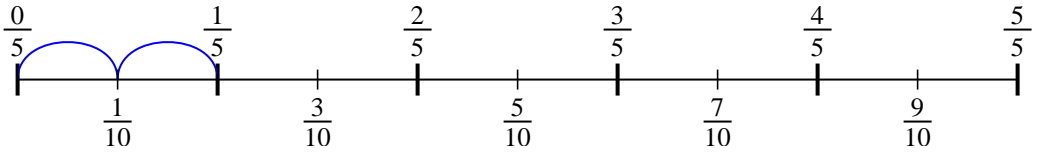

$\frac{1}{5} \div 2$

3)

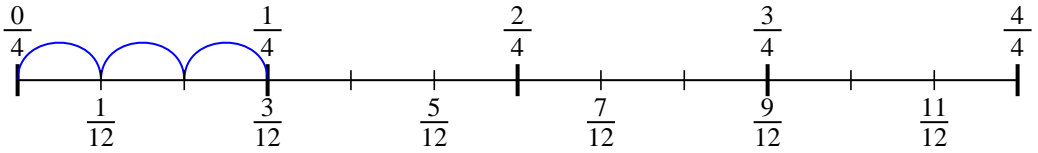

$\frac{1}{4} \div 3$

4)

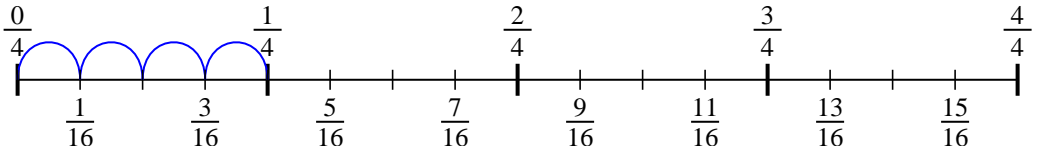

$\frac{1}{4} \div 4$

5)

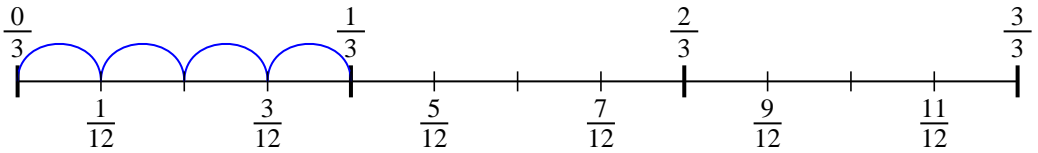

$\frac{1}{3} \div 4$

6)

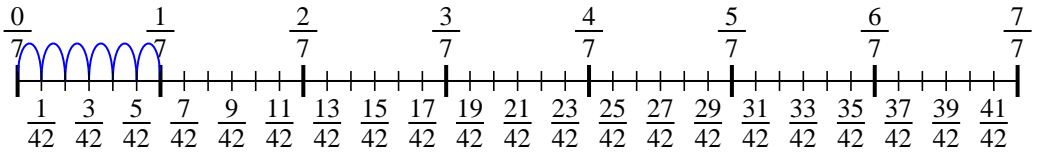

$\frac{1}{7} \div 6$

7)

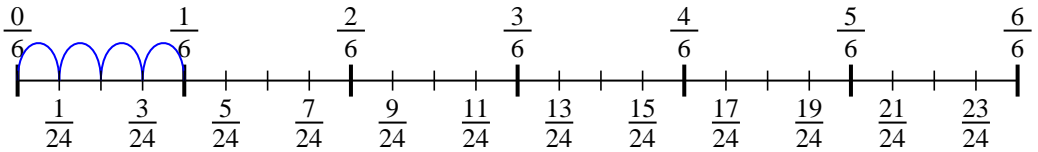

$\frac{1}{6} \div 4$

8)

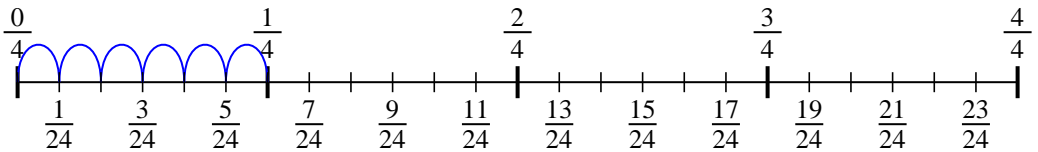

$\frac{1}{4} \div 6$

9)

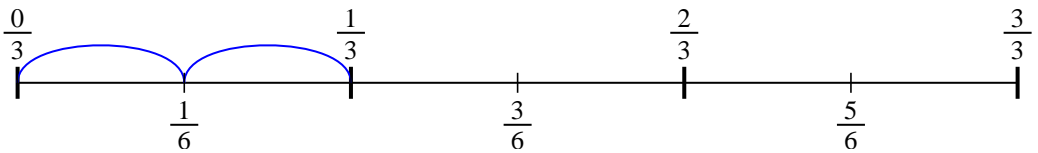

$\frac{1}{3} \div 2$

Answers

1. $\frac{1}{15}$
2. $\frac{1}{10}$
3. $\frac{1}{12}$
4. $\frac{1}{16}$
5. $\frac{1}{12}$
6. $\frac{1}{42}$
7. $\frac{1}{24}$
8. $\frac{1}{24}$
9. $\frac{1}{6}$

1-9	89	78	67	56	44	33	22	11	0

Dividing Unit Fractions with a Numberline

Name:

Use the numberline to solve each problem. The first is marked for you.

$1/16$	$1/15$	$1/12$	$1/42$
$1/12$	$1/10$	$1/24$	$1/6$
$1/24$			

1)

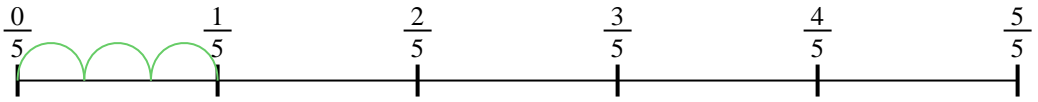

$1/5 \div 3$

2)

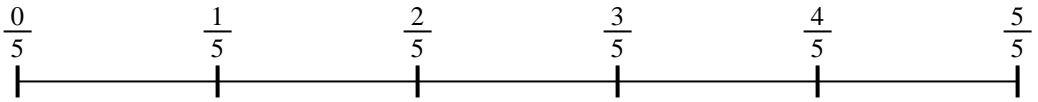

$1/5 \div 2$

3)

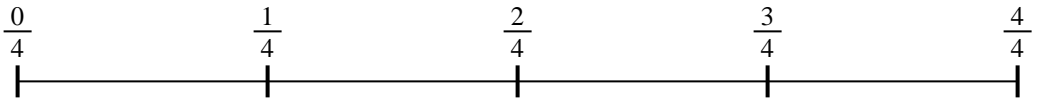

$1/4 \div 3$

4)

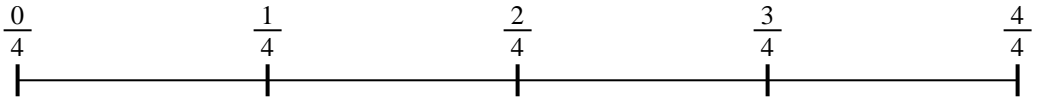

$1/4 \div 4$

5)

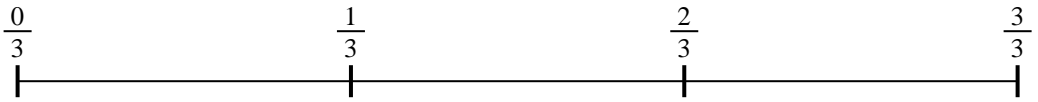

$1/3 \div 4$

6)

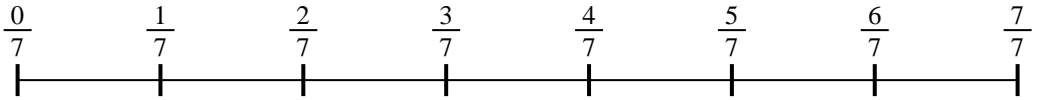

$1/7 \div 6$

7)

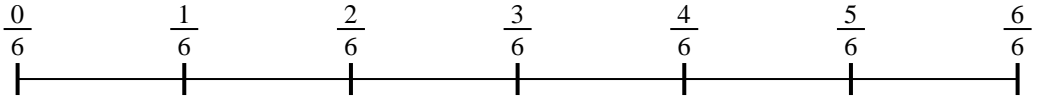

$1/6 \div 4$

8)

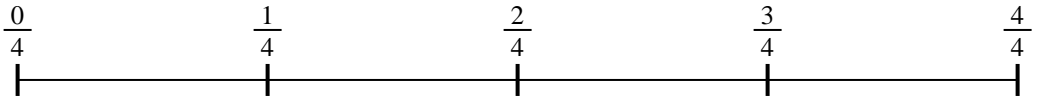

$1/4 \div 6$

9)

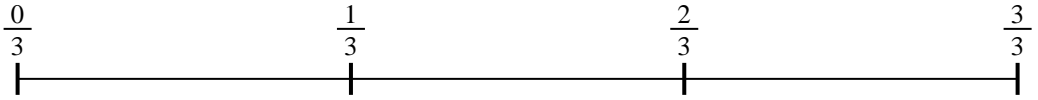

$1/3 \div 2$

Answers

1. _____
2. _____
3. _____
4. _____
5. _____
6. _____
7. _____
8. _____
9. _____

1-9	89	78	67	56	44	33	22	11	0