Fraction Location on Numberline

Name:

Solve each problem.

Ex)

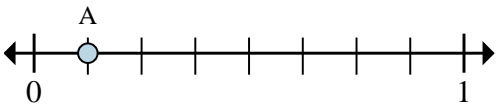

a. This numberline is divided into how many pieces?

b. What is the location of A (written as a fraction)?

1)

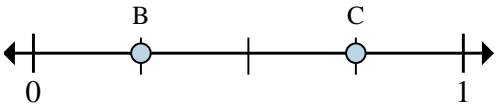

a. On this numberline what is the value of 1 written as a fraction?

b. On this numberline from B to C is how far (written as a fraction)?

2)

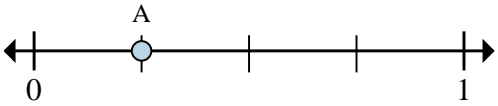

a. This numberline is divided into how many pieces?

b. What is the location of A (written as a fraction)?

3)

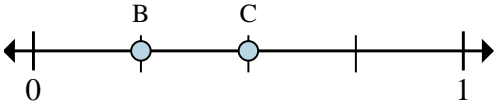

a. On this numberline what is the value of 0 written as a fraction?

b. On this numberline from B to C is how far (written as a fraction)?

4)

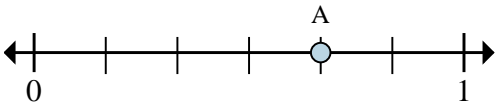

a. This numberline is divided into how many pieces?

b. What is the location of A (written as a fraction)?

5)

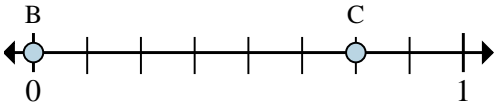

a. On this numberline what is the value of 1 written as a fraction?

b. On this numberline from B to C is how far (written as a fraction)?

6)

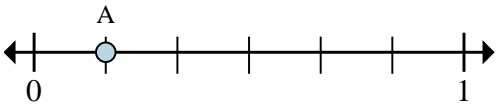

a. This numberline is divided into how many pieces?

b. What is the location of A (written as a fraction)?

7)

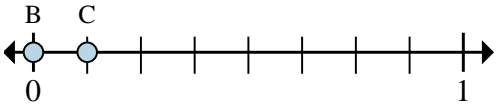

a. On this numberline what is the value of 1 written as a fraction?

b. On this numberline from B to C is how far (written as a fraction)?

Answers

Ex.	8	$\frac{1}{8}$
1.		
2.		
3.		
4.		
5.		
6.		
7.		

Fraction Location on Numberline

Name: **Answer Key**

Solve each problem.

Ex)

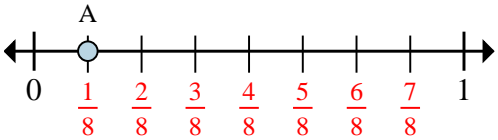

a. This numberline is divided into how many pieces?

b. What is the location of A (written as a fraction)?

1)

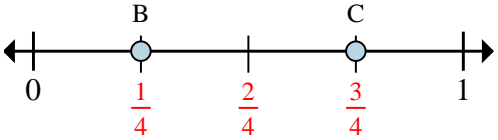

a. On this numberline what is the value of 1 written as a fraction?

b. On this numberline from B to C is how far (written as a fraction)?

2)

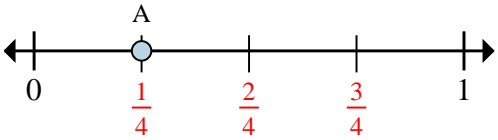

a. This numberline is divided into how many pieces?

b. What is the location of A (written as a fraction)?

3)

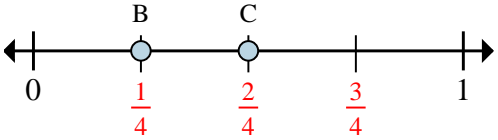

a. On this numberline what is the value of 0 written as a fraction?

b. On this numberline from B to C is how far (written as a fraction)?

4)

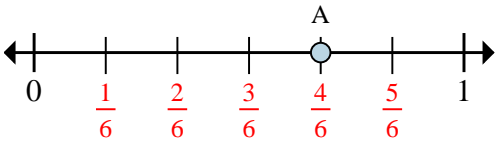

a. This numberline is divided into how many pieces?

b. What is the location of A (written as a fraction)?

5)

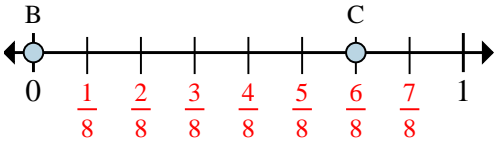

a. On this numberline what is the value of 1 written as a fraction?

b. On this numberline from B to C is how far (written as a fraction)?

6)

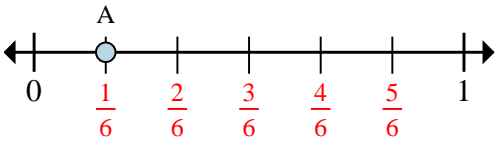

a. This numberline is divided into how many pieces?

b. What is the location of A (written as a fraction)?

7)

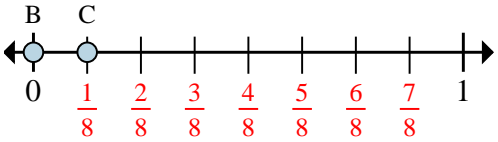

a. On this numberline what is the value of 1 written as a fraction?

b. On this numberline from B to C is how far (written as a fraction)?

Answers

Ex.	8	1/8
1.	4/4	2/4
2.	4	1/4
3.	0/4	1/4
4.	6	4/6
5.	8/8	6/8
6.	6	1/6
7.	8/8	1/8