Multiplying Unit Fractions with Numberline Name:

Use the numberline to solve.

1)

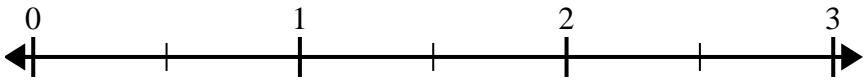

$5 \times \frac{1}{2} =$

2)

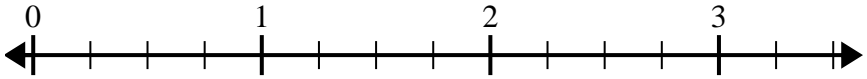

$9 \times \frac{1}{4} =$

3)

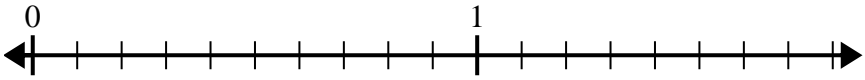

$8 \times \frac{1}{10} =$

4)

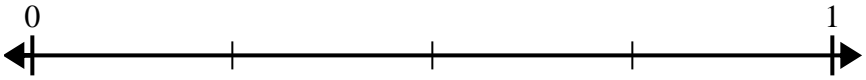

$2 \times \frac{1}{4} =$

5)

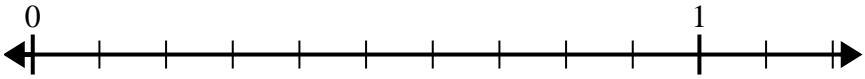

$5 \times \frac{1}{10} =$

6)

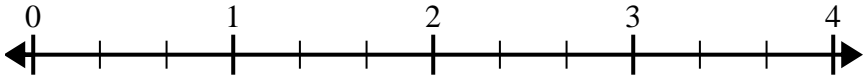

$7 \times \frac{1}{3} =$

7)

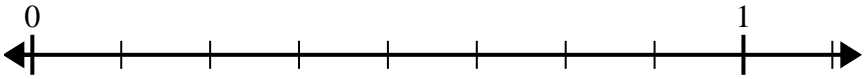

$\frac{1}{8} \times 4 =$

8)

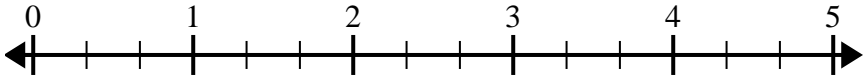

$6 \times \frac{1}{3} =$

9)

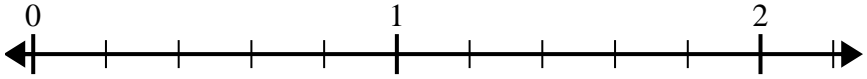

$5 \times \frac{1}{5} =$

10)

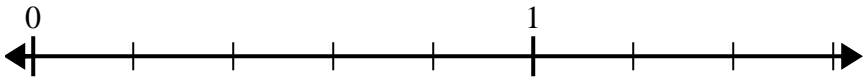

$6 \times \frac{1}{5} =$

Answers

1. _____
2. _____
3. _____
4. _____
5. _____
6. _____
7. _____
8. _____
9. _____
10. _____

1-10	90	80	70	60	50	40	30	20	10	0

Multiplying Unit Fractions with Numberline

Name: **Answer Key**

Use the numberline to solve.

1)

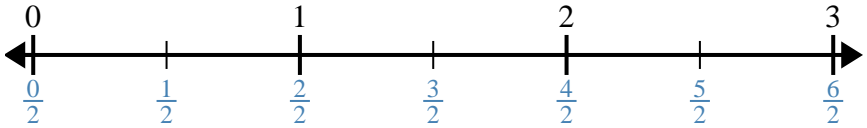

$5 \times \frac{1}{2} = 2\frac{1}{2}$

2)

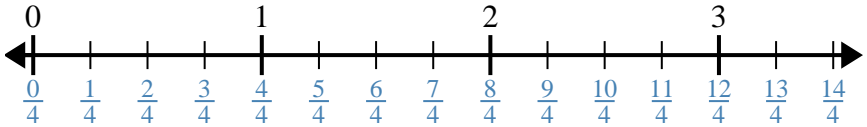

$9 \times \frac{1}{4} = 2\frac{1}{4}$

3)

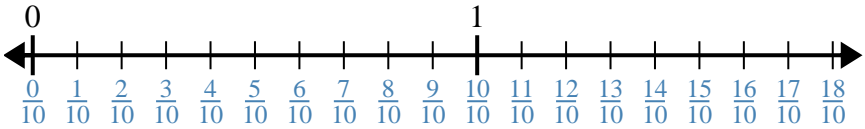

$8 \times \frac{1}{10} = \frac{8}{10}$

4)

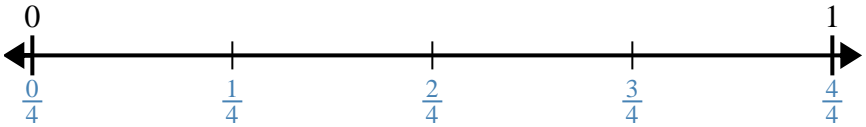

$2 \times \frac{1}{4} = \frac{2}{4}$

5)

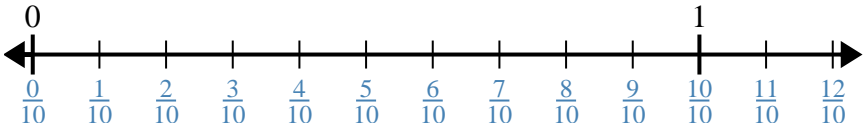

$5 \times \frac{1}{10} = \frac{5}{10}$

6)

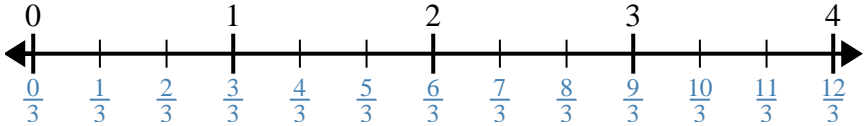

$7 \times \frac{1}{3} = 2\frac{1}{3}$

7)

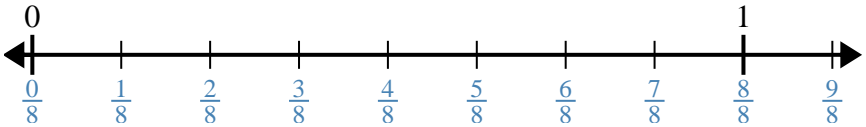

$\frac{1}{8} \times 4 = \frac{4}{8}$

8)

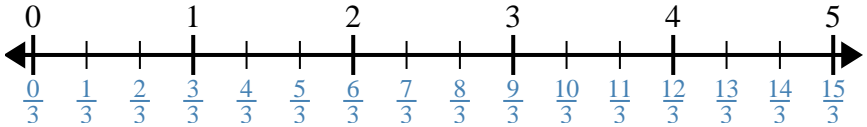

$6 \times \frac{1}{3} = 2\frac{0}{3}$

9)

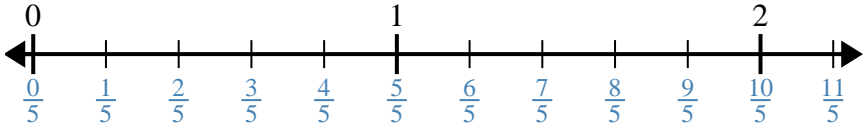

$5 \times \frac{1}{5} = 1\frac{0}{5}$

10)

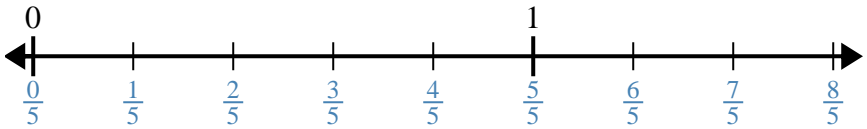

$6 \times \frac{1}{5} = 1\frac{1}{5}$

Answers

1. $2\frac{1}{2}$
2. $2\frac{1}{4}$
3. $\frac{8}{10}$
4. $\frac{2}{4}$
5. $\frac{5}{10}$
6. $2\frac{1}{3}$
7. $\frac{4}{8}$
8. $2\frac{0}{3}$
9. $1\frac{0}{5}$
10. $1\frac{1}{5}$

1-10	90	80	70	60	50	40	30	20	10	0

Multiplying Unit Fractions with Numberline

Name:

Use the numberline to solve.

$^{4}/_{8}$	$2^{1}/_{2}$	$1^{1}/_{5}$	$2^{1}/_{4}$
$2^{0}/_{3}$	$^{8}/_{10}$	$1^{0}/_{5}$	$2^{1}/_{3}$
$^{5}/_{10}$	$^{2}/_{4}$		

1)

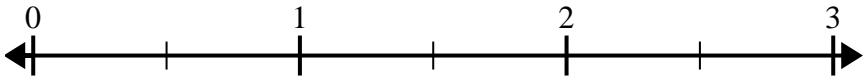

$5 \times \frac{1}{2} =$

2)

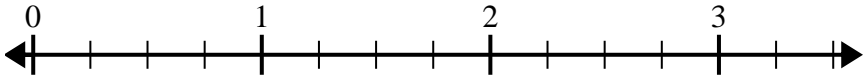

$9 \times \frac{1}{4} =$

3)

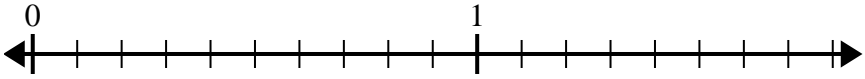

$8 \times \frac{1}{10} =$

4)

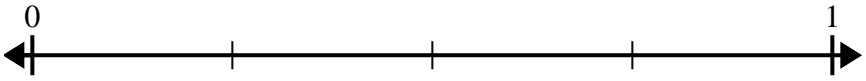

$2 \times \frac{1}{4} =$

5)

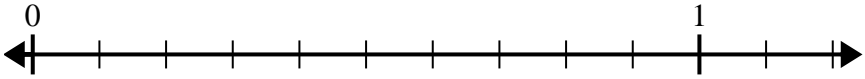

$5 \times \frac{1}{10} =$

6)

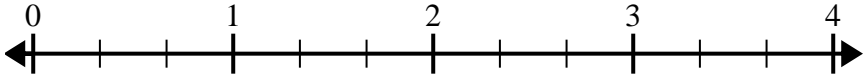

$7 \times \frac{1}{3} =$

7)

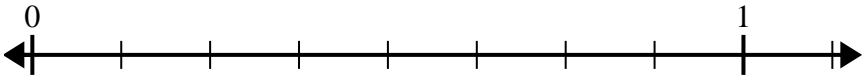

$\frac{1}{8} \times 4 =$

8)

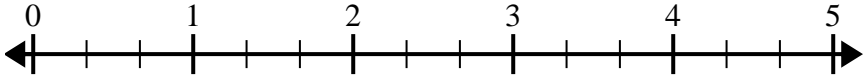

$6 \times \frac{1}{3} =$

9)

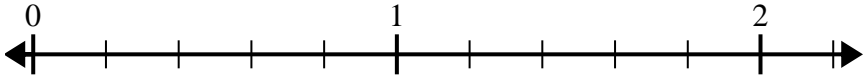

$5 \times \frac{1}{5} =$

10)

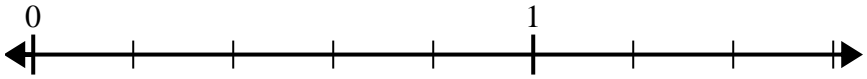

$6 \times \frac{1}{5} =$

Answers

1. _____
2. _____
3. _____
4. _____
5. _____
6. _____
7. _____
8. _____
9. _____
10. _____

1-10	90	80	70	60	50	40	30	20	10	0

Multiplying Unit Fractions with Numberline Name:

Use the numberline to solve.

1)

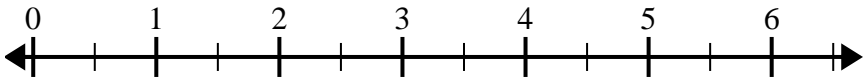

$9 \times \frac{1}{2} =$

2)

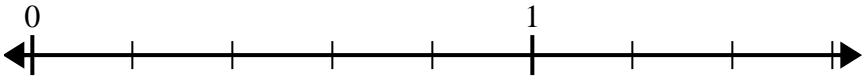

$\frac{1}{5} \times 4 =$

3)

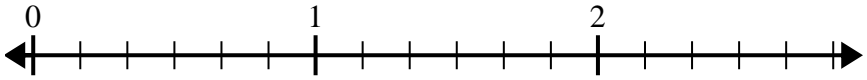

$8 \times \frac{1}{6} =$

4)

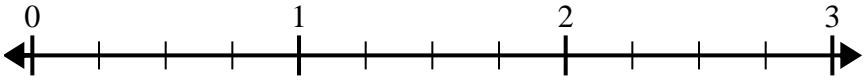

$\frac{1}{4} \times 3 =$

5)

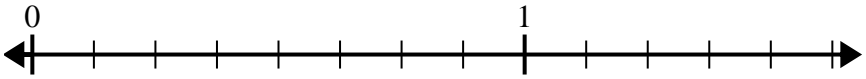

$\frac{1}{8} \times 7 =$

6)

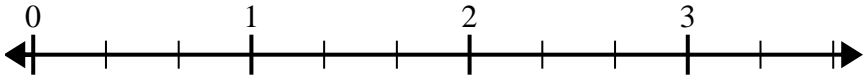

$3 \times \frac{1}{3} =$

7)

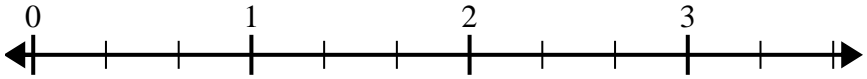

$6 \times \frac{1}{3} =$

8)

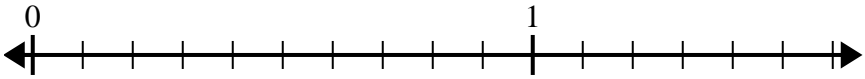

$6 \times \frac{1}{10} =$

9)

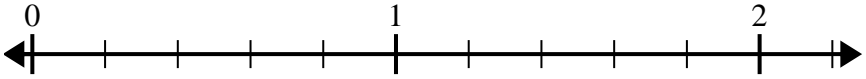

$\frac{1}{5} \times 2 =$

10)

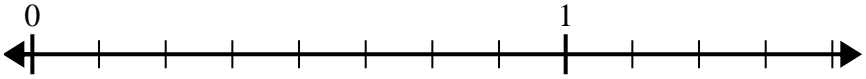

$6 \times \frac{1}{8} =$

Answers

1. _____
2. _____
3. _____
4. _____
5. _____
6. _____
7. _____
8. _____
9. _____
10. _____

1-10	90	80	70	60	50	40	30	20	10	0

Multiplying Unit Fractions with Numberline

Name: **Answer Key**

Use the numberline to solve.

1)

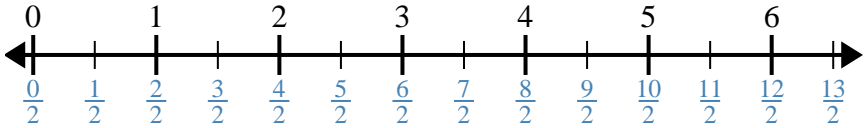

$9 \times \frac{1}{2} = 4\frac{1}{2}$

2)

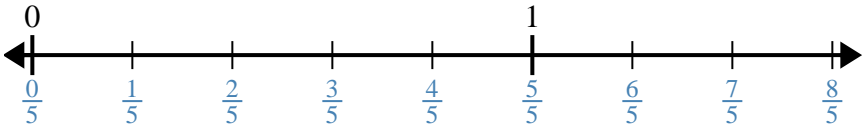

$\frac{1}{5} \times 4 = \frac{4}{5}$

3)

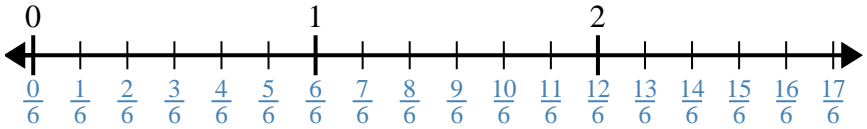

$8 \times \frac{1}{6} = 1\frac{2}{6}$

4)

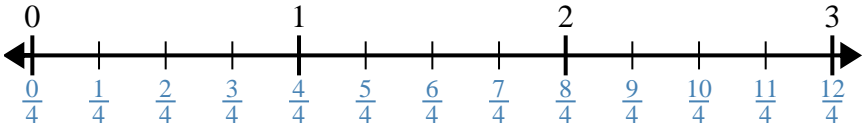

$\frac{1}{4} \times 3 = \frac{3}{4}$

5)

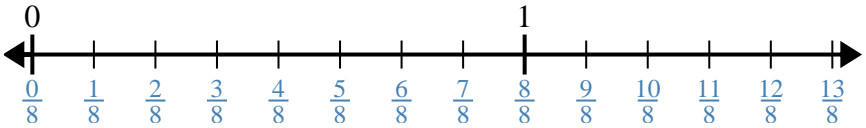

$\frac{1}{8} \times 7 = \frac{7}{8}$

6)

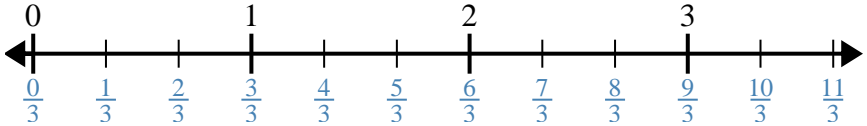

$3 \times \frac{1}{3} = 1\frac{0}{3}$

7)

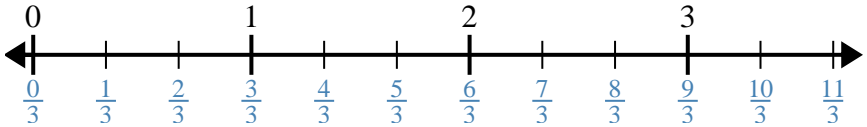

$6 \times \frac{1}{3} = 2\frac{0}{3}$

8)

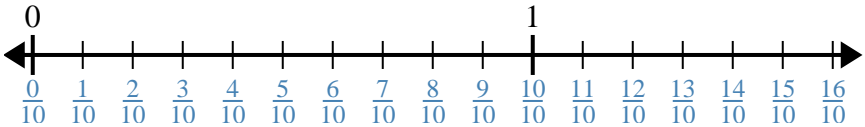

$6 \times \frac{1}{10} = \frac{6}{10}$

9)

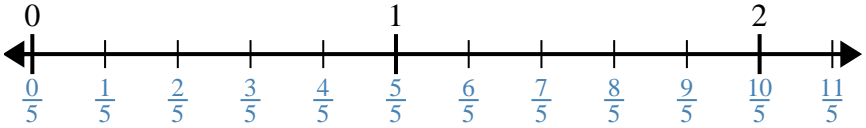

$\frac{1}{5} \times 2 = \frac{2}{5}$

10)

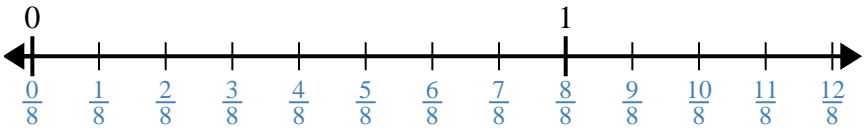

$6 \times \frac{1}{8} = \frac{6}{8}$

Answers

1. $4\frac{1}{2}$
2. $\frac{4}{5}$
3. $1\frac{2}{6}$
4. $\frac{3}{4}$
5. $\frac{7}{8}$
6. $1\frac{0}{3}$
7. $2\frac{0}{3}$
8. $\frac{6}{10}$
9. $\frac{2}{5}$
10. $\frac{6}{8}$

1-10	90	80	70	60	50	40	30	20	10	0

Multiplying Unit Fractions with Numberline

Name:

Use the numberline to solve.

$1\frac{2}{6}$	$4\frac{1}{2}$	$\frac{4}{5}$	$2\frac{0}{3}$
$\frac{3}{4}$	$1\frac{0}{3}$	$\frac{6}{8}$	$\frac{2}{5}$
$\frac{6}{10}$	$\frac{7}{8}$		

1)

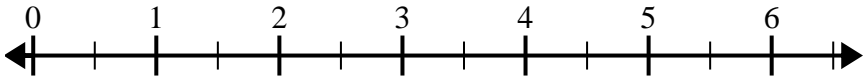

$9 \times \frac{1}{2} =$

2)

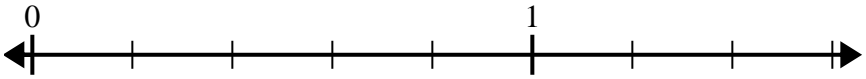

$\frac{1}{5} \times 4 =$

3)

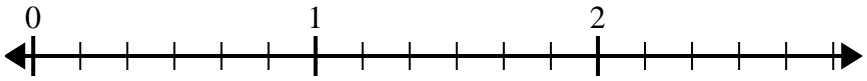

$8 \times \frac{1}{6} =$

4)

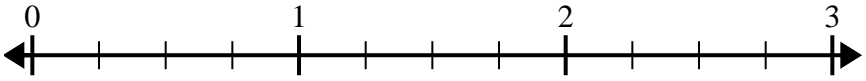

$\frac{1}{4} \times 3 =$

5)

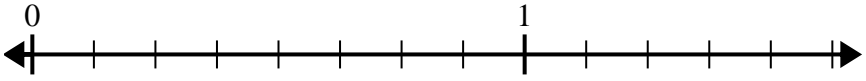

$\frac{1}{8} \times 7 =$

6)

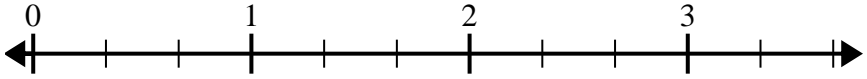

$3 \times \frac{1}{3} =$

7)

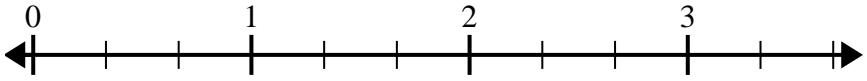

$6 \times \frac{1}{3} =$

8)

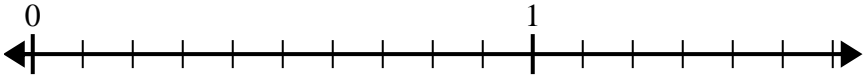

$6 \times \frac{1}{10} =$

9)

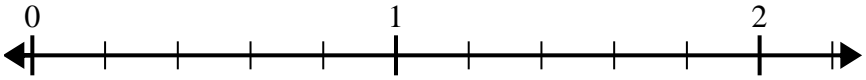

$\frac{1}{5} \times 2 =$

10)

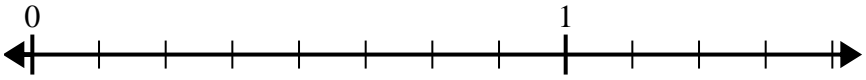

$6 \times \frac{1}{8} =$

Answers

1. _____
2. _____
3. _____
4. _____
5. _____
6. _____
7. _____
8. _____
9. _____
10. _____

1-10	90	80	70	60	50	40	30	20	10	0

Multiplying Unit Fractions with Numberline Name:

Use the numberline to solve.

1)

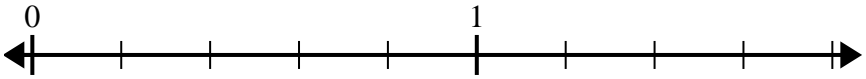

$\frac{1}{5} \times 4 =$

2)

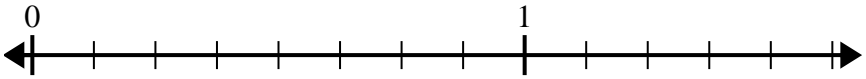

$\frac{1}{8} \times 3 =$

3)

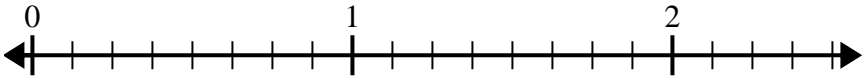

$10 \times \frac{1}{8} =$

4)

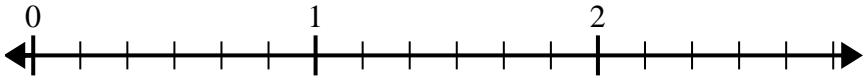

$\frac{1}{6} \times 8 =$

5)

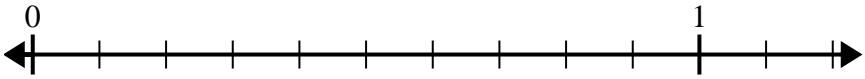

$\frac{1}{10} \times 6 =$

6)

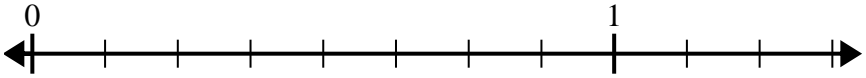

$\frac{1}{8} \times 5 =$

7)

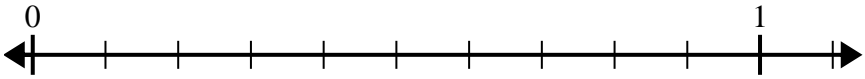

$\frac{1}{10} \times 7 =$

8)

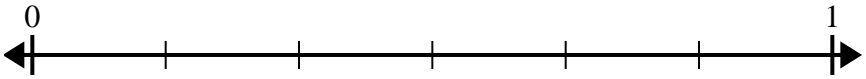

$\frac{1}{6} \times 5 =$

9)

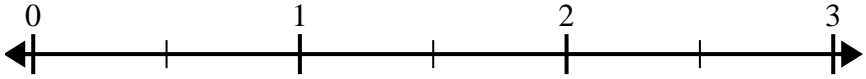

$4 \times \frac{1}{2} =$

10)

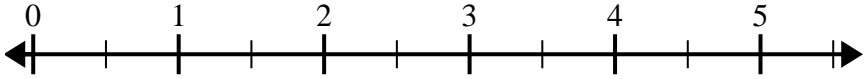

$\frac{1}{2} \times 5 =$

Answers

1. _____
2. _____
3. _____
4. _____
5. _____
6. _____
7. _____
8. _____
9. _____
10. _____

1-10	90	80	70	60	50	40	30	20	10	0

Multiplying Unit Fractions with Numberline

Name: **Answer Key**

Use the numberline to solve.

1)

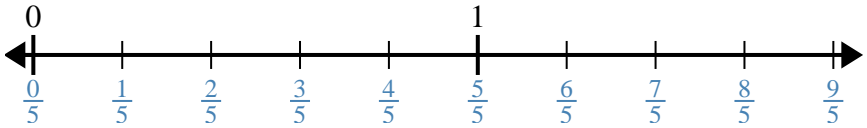

$\frac{1}{5} \times 4 = \frac{4}{5}$

2)

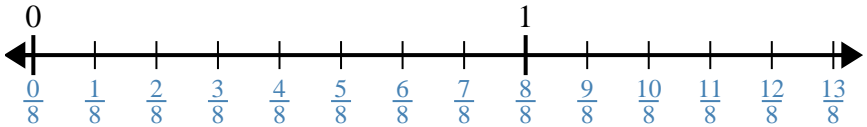

$\frac{1}{8} \times 3 = \frac{3}{8}$

3)

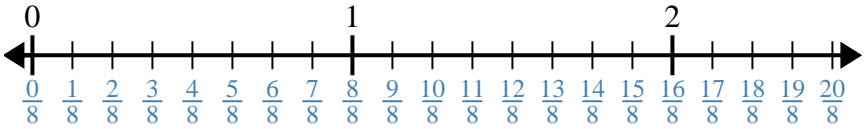

$10 \times \frac{1}{8} = 1\frac{2}{8}$

4)

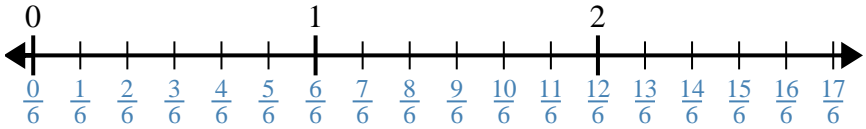

$\frac{1}{6} \times 8 = 1\frac{2}{6}$

5)

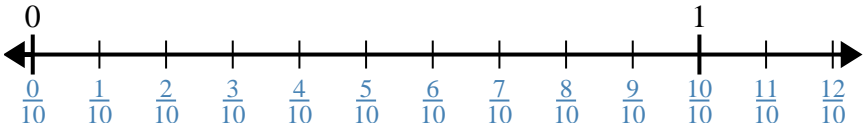

$\frac{1}{10} \times 6 = \frac{6}{10}$

6)

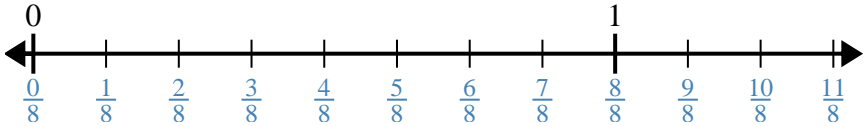

$\frac{1}{8} \times 5 = \frac{5}{8}$

7)

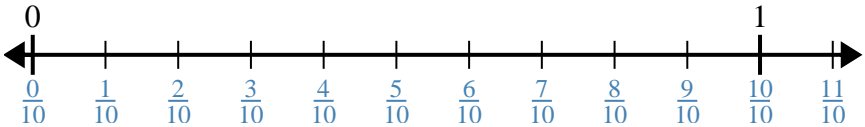

$\frac{1}{10} \times 7 = \frac{7}{10}$

8)

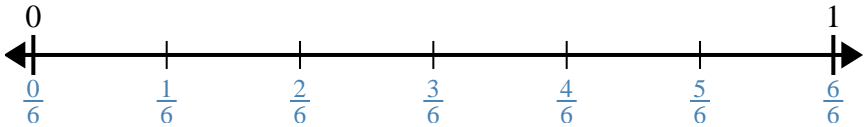

$\frac{1}{6} \times 5 = \frac{5}{6}$

9)

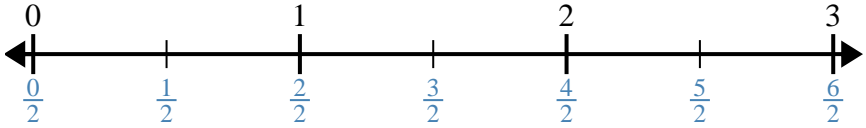

$4 \times \frac{1}{2} = 2\frac{0}{2}$

10)

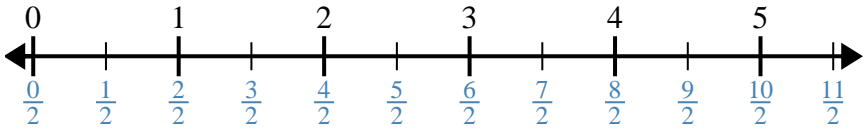

$\frac{1}{2} \times 5 = 2\frac{1}{2}$

Answers

1. $4/5$
2. $3/8$
3. $1\,2/8$
4. $1\,2/6$
5. $6/10$
6. $5/8$
7. $7/10$
8. $5/6$
9. $2\,0/2$
10. $2\,1/2$

1-10	90	80	70	60	50	40	30	20	10	0

Multiplying Unit Fractions with Numberline Name:

Use the numberline to solve.

$2\frac{1}{2}$	$\frac{5}{6}$	$1\frac{2}{8}$	$\frac{5}{8}$
$\frac{4}{5}$	$2\frac{0}{2}$	$\frac{7}{10}$	$\frac{3}{8}$
$1\frac{2}{6}$	$\frac{6}{10}$		

1)

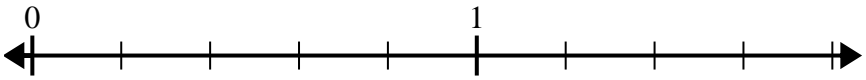

$\frac{1}{5} \times 4 =$

2)

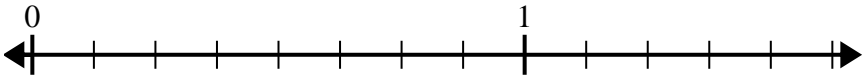

$\frac{1}{8} \times 3 =$

3)

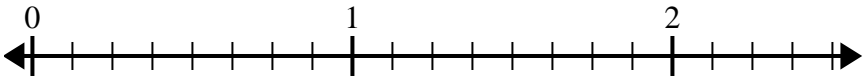

$10 \times \frac{1}{8} =$

4)

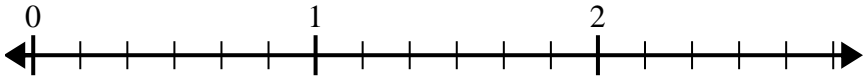

$\frac{1}{6} \times 8 =$

5)

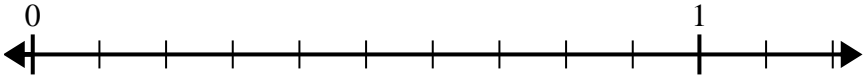

$\frac{1}{10} \times 6 =$

6)

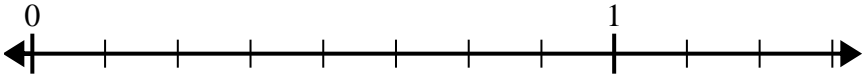

$\frac{1}{8} \times 5 =$

7)

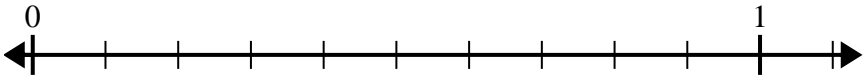

$\frac{1}{10} \times 7 =$

8)

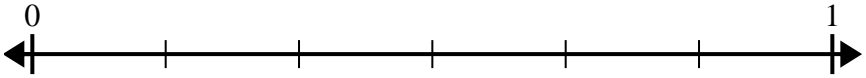

$\frac{1}{6} \times 5 =$

9)

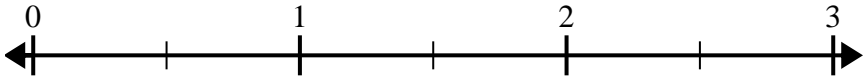

$4 \times \frac{1}{2} =$

10)

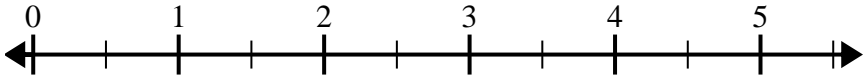

$\frac{1}{2} \times 5 =$

Answers

1. _____
2. _____
3. _____
4. _____
5. _____
6. _____
7. _____
8. _____
9. _____
10. _____

1-10	90	80	70	60	50	40	30	20	10	0

Multiplying Unit Fractions with Numberline Name:

Use the numberline to solve.

1)

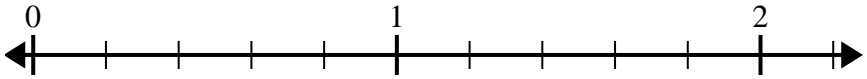

$6 \times \frac{1}{5} =$

2)

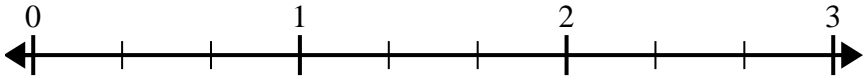

$\frac{1}{3} \times 8 =$

3)

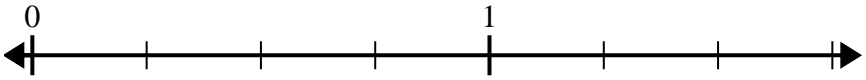

$3 \times \frac{1}{4} =$

4)

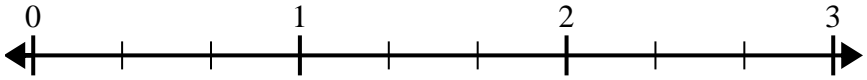

$\frac{1}{3} \times 6 =$

5)

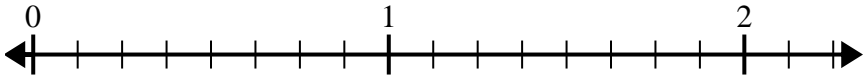

$8 \times \frac{1}{8} =$

6)

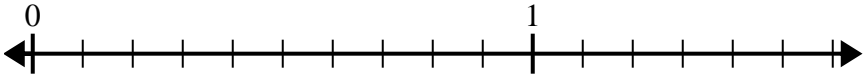

$\frac{1}{10} \times 6 =$

7)

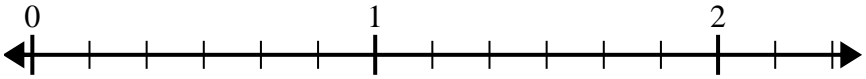

$\frac{1}{6} \times 4 =$

8)

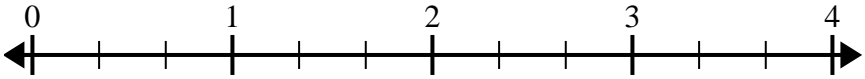

$10 \times \frac{1}{3} =$

9)

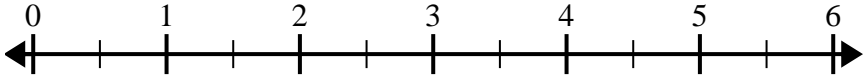

$7 \times \frac{1}{2} =$

10)

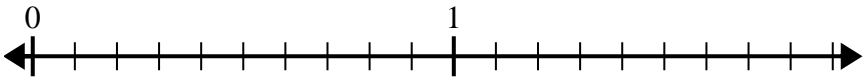

$7 \times \frac{1}{10} =$

Answers

1. _____
2. _____
3. _____
4. _____
5. _____
6. _____
7. _____
8. _____
9. _____
10. _____

1-10	90	80	70	60	50	40	30	20	10	0

Multiplying Unit Fractions with Numberline

Name: **Answer Key**

Use the numberline to solve.

1)

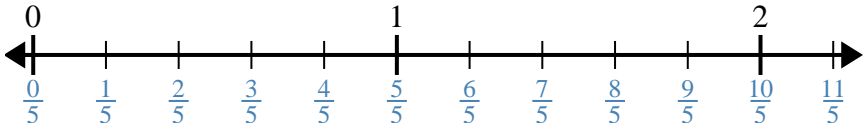

$6 \times \frac{1}{5} = 1\frac{1}{5}$

2)

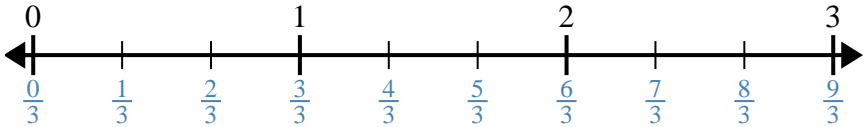

$\frac{1}{3} \times 8 = 2\frac{2}{3}$

3)

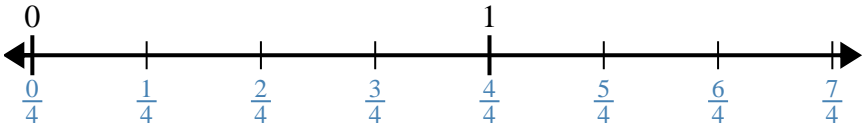

$3 \times \frac{1}{4} = \frac{3}{4}$

4)

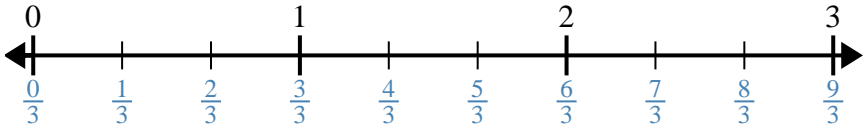

$\frac{1}{3} \times 6 = 2\frac{0}{3}$

5)

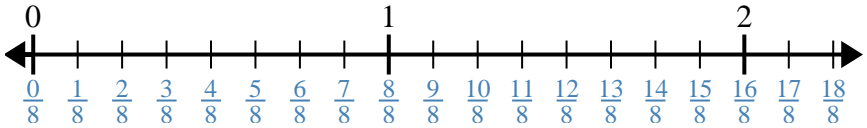

$8 \times \frac{1}{8} = 1\frac{0}{8}$

6)

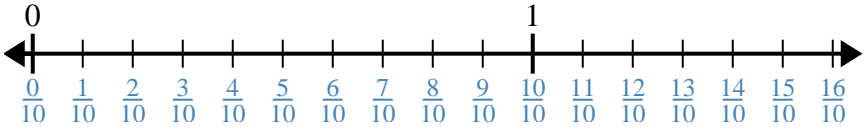

$\frac{1}{10} \times 6 = \frac{6}{10}$

7)

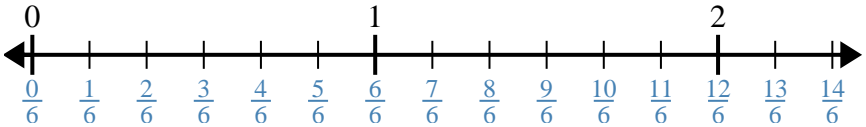

$\frac{1}{6} \times 4 = \frac{4}{6}$

8)

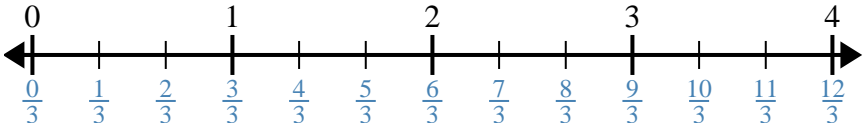

$10 \times \frac{1}{3} = 3\frac{1}{3}$

9)

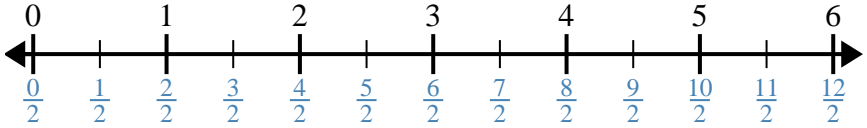

$7 \times \frac{1}{2} = 3\frac{1}{2}$

10)

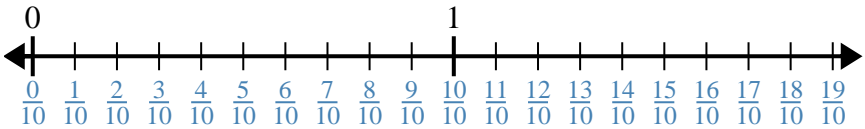

$7 \times \frac{1}{10} = \frac{7}{10}$

Answers

1. $1\frac{1}{5}$
2. $2\frac{2}{3}$
3. $\frac{3}{4}$
4. $2\frac{0}{3}$
5. $1\frac{0}{8}$
6. $\frac{6}{10}$
7. $\frac{4}{6}$
8. $3\frac{1}{3}$
9. $3\frac{1}{2}$
10. $\frac{7}{10}$

1-10	90	80	70	60	50	40	30	20	10	0

Multiplying Unit Fractions with Numberline Name:

Use the numberline to solve.

$1\frac{1}{5}$	$1\frac{0}{8}$	$2\frac{2}{3}$	$\frac{7}{10}$
$\frac{6}{10}$	$\frac{4}{6}$	$3\frac{1}{3}$	$\frac{3}{4}$
$3\frac{1}{2}$	$2\frac{0}{3}$		

1)

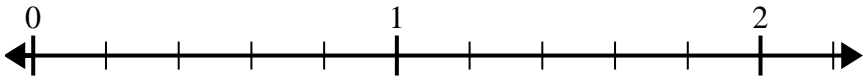

$6 \times \frac{1}{5} =$

2)

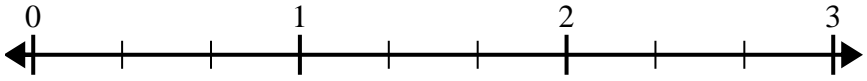

$\frac{1}{3} \times 8 =$

3)

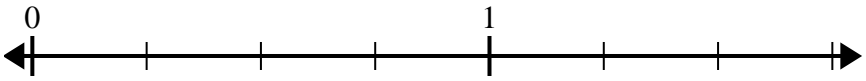

$3 \times \frac{1}{4} =$

4)

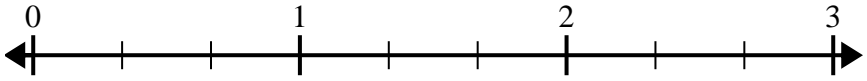

$\frac{1}{3} \times 6 =$

5)

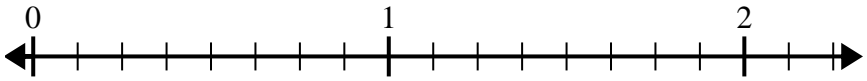

$8 \times \frac{1}{8} =$

6)

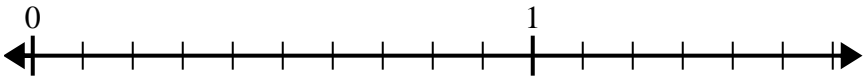

$\frac{1}{10} \times 6 =$

7)

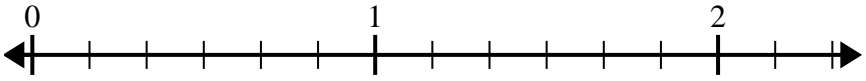

$\frac{1}{6} \times 4 =$

8)

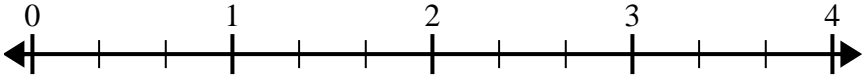

$10 \times \frac{1}{3} =$

9)

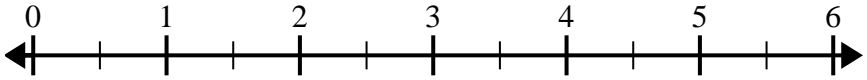

$7 \times \frac{1}{2} =$

10)

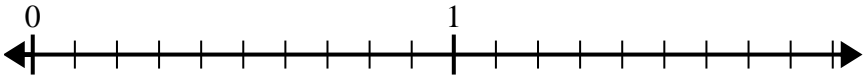

$7 \times \frac{1}{10} =$

Answers

1. _____
2. _____
3. _____
4. _____
5. _____
6. _____
7. _____
8. _____
9. _____
10. _____

1-10	90	80	70	60	50	40	30	20	10	0

Multiplying Unit Fractions with Numberline Name:

Use the numberline to solve.

1)

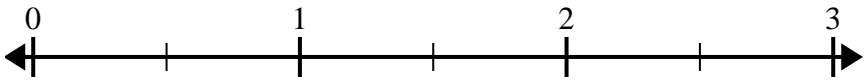

$\frac{1}{2} \times 4 =$

2)

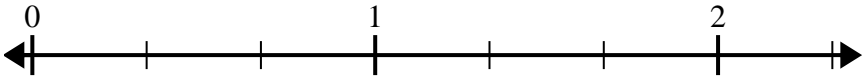

$\frac{1}{3} \times 2 =$

3)

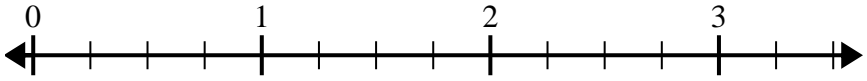

$4 \times \frac{1}{4} =$

4)

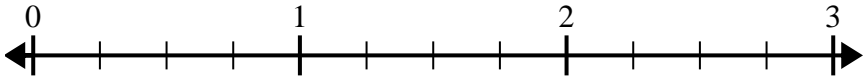

$\frac{1}{4} \times 5 =$

5)

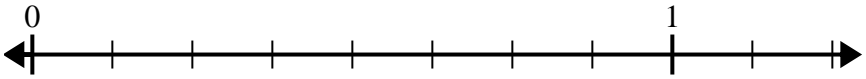

$6 \times \frac{1}{8} =$

6)

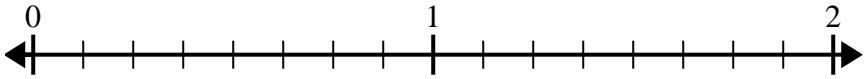

$\frac{1}{8} \times 9 =$

7)

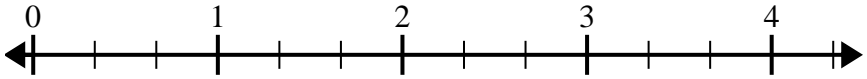

$\frac{1}{3} \times 7 =$

8)

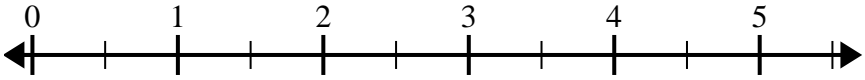

$\frac{1}{2} \times 10 =$

9)

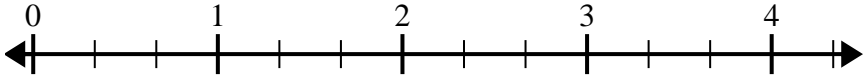

$\frac{1}{3} \times 9 =$

10)

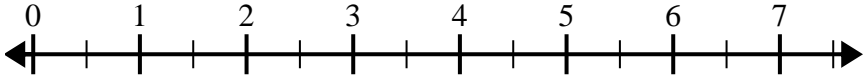

$6 \times \frac{1}{2} =$

Answers

1. _____
2. _____
3. _____
4. _____
5. _____
6. _____
7. _____
8. _____
9. _____
10. _____

1-10	90	80	70	60	50	40	30	20	10	0

Multiplying Unit Fractions with Numberline

Name: **Answer Key**

Use the numberline to solve.

1)

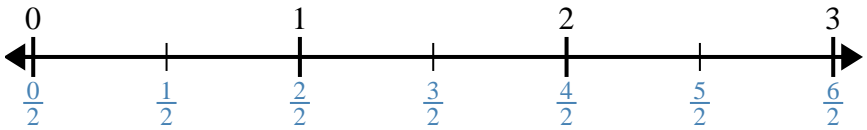

$\frac{1}{2} \times 4 = 2\frac{0}{2}$

2)

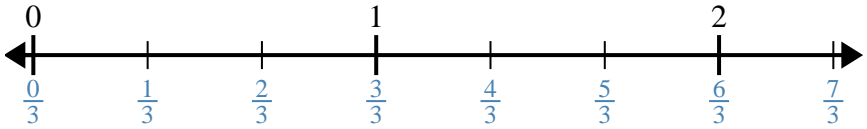

$\frac{1}{3} \times 2 = \frac{2}{3}$

3)

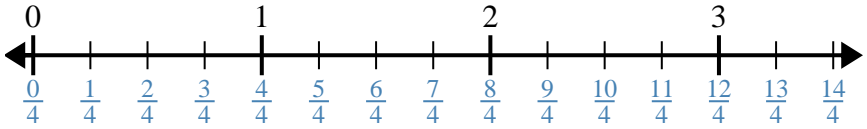

$4 \times \frac{1}{4} = 1\frac{0}{4}$

4)

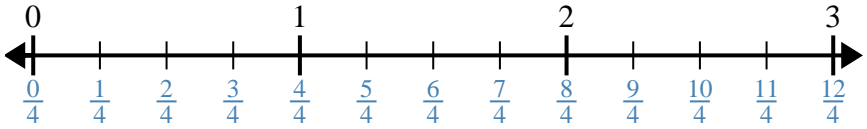

$\frac{1}{4} \times 5 = 1\frac{1}{4}$

5)

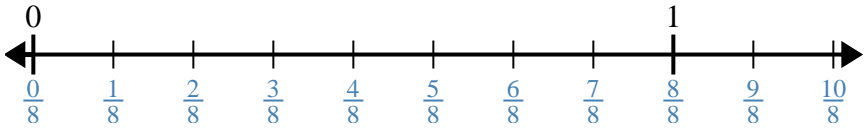

$6 \times \frac{1}{8} = \frac{6}{8}$

6)

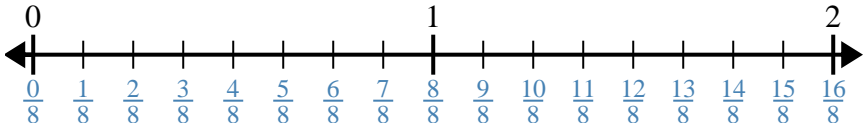

$\frac{1}{8} \times 9 = 1\frac{1}{8}$

7)

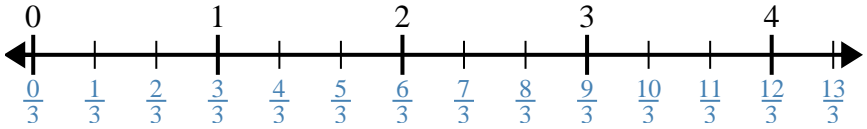

$\frac{1}{3} \times 7 = 2\frac{1}{3}$

8)

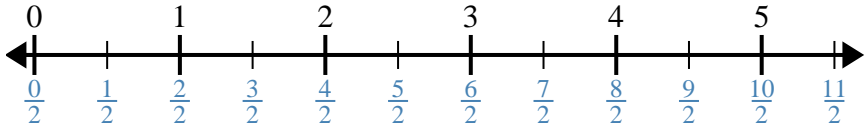

$\frac{1}{2} \times 10 = 5\frac{0}{2}$

9)

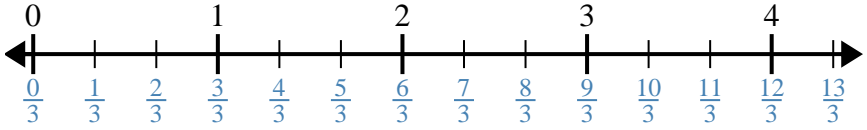

$\frac{1}{3} \times 9 = 3\frac{0}{3}$

10)

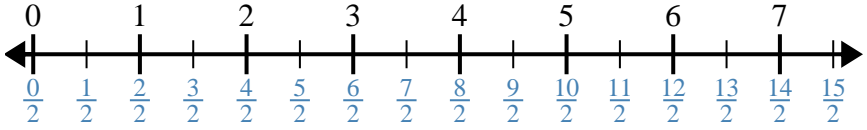

$6 \times \frac{1}{2} = 3\frac{0}{2}$

Answers

1. $2\frac{0}{2}$
2. $\frac{2}{3}$
3. $1\frac{0}{4}$
4. $1\frac{1}{4}$
5. $\frac{6}{8}$
6. $1\frac{1}{8}$
7. $2\frac{1}{3}$
8. $5\frac{0}{2}$
9. $3\frac{0}{3}$
10. $3\frac{0}{2}$

1-10	90	80	70	60	50	40	30	20	10	0

Multiplying Unit Fractions with Numberline Name:

Use the numberline to solve.

$1\frac{1}{8}$	$\frac{2}{3}$	$5\frac{0}{2}$	$3\frac{0}{3}$
$2\frac{0}{2}$	$2\frac{1}{3}$	$3\frac{0}{2}$	$\frac{6}{8}$
$1\frac{1}{4}$	$1\frac{0}{4}$		

1)

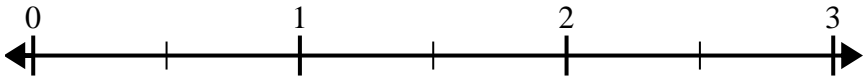

$\frac{1}{2} \times 4 =$

2)

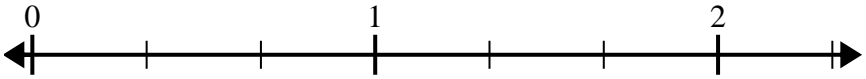

$\frac{1}{3} \times 2 =$

3)

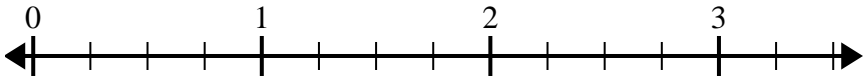

$4 \times \frac{1}{4} =$

4)

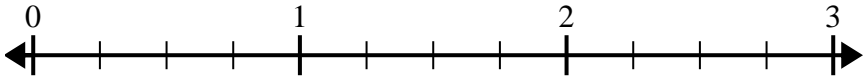

$\frac{1}{4} \times 5 =$

5)

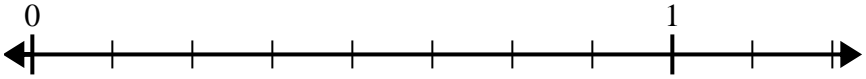

$6 \times \frac{1}{8} =$

6)

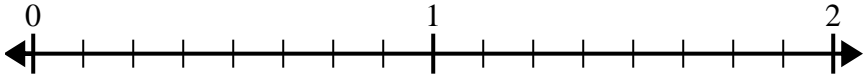

$\frac{1}{8} \times 9 =$

7)

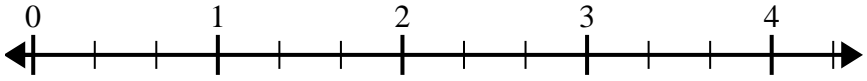

$\frac{1}{3} \times 7 =$

8)

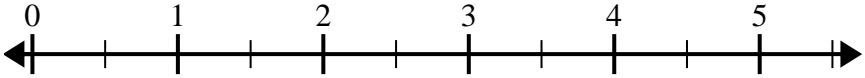

$\frac{1}{2} \times 10 =$

9)

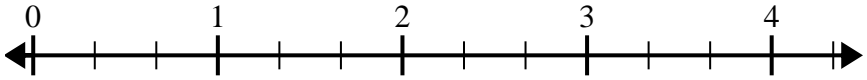

$\frac{1}{3} \times 9 =$

10)

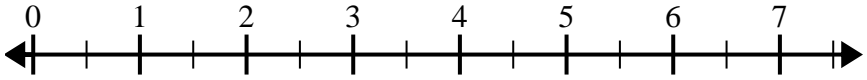

$6 \times \frac{1}{2} =$

Answers

1. _____
2. _____
3. _____
4. _____
5. _____
6. _____
7. _____
8. _____
9. _____
10. _____

1-10	90	80	70	60	50	40	30	20	10	0

Multiplying Unit Fractions with Numberline Name:

Use the numberline to solve.

1)

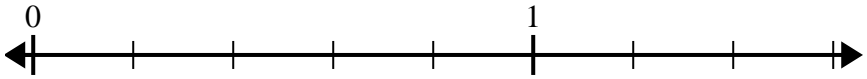

$7 \times \frac{1}{5} =$

2)

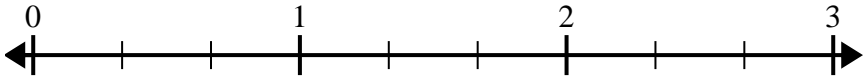

$\frac{1}{3} \times 3 =$

3)

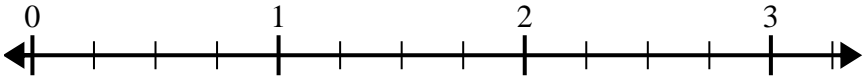

$10 \times \frac{1}{4} =$

4)

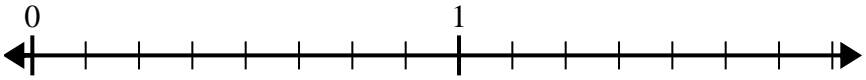

$\frac{1}{8} \times 6 =$

5)

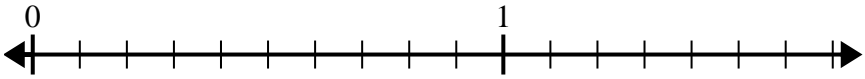

$6 \times \frac{1}{10} =$

6)

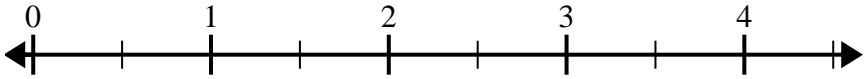

$2 \times \frac{1}{2} =$

7)

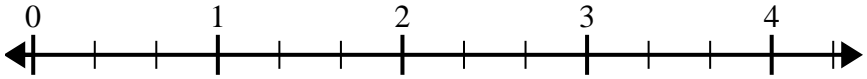

$\frac{1}{3} \times 5 =$

8)

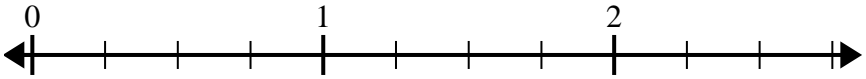

$3 \times \frac{1}{4} =$

9)

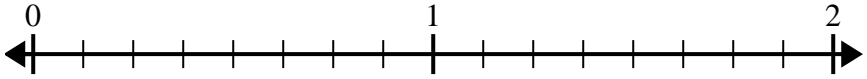

$9 \times \frac{1}{8} =$

10)

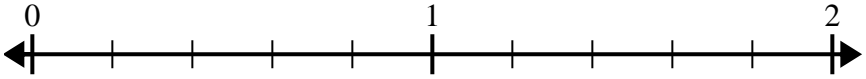

$\frac{1}{5} \times 2 =$

Answers

1. _____
2. _____
3. _____
4. _____
5. _____
6. _____
7. _____
8. _____
9. _____
10. _____

1-10	90	80	70	60	50	40	30	20	10	0

Multiplying Unit Fractions with Numberline

Name: **Answer Key**

Use the numberline to solve.

1)

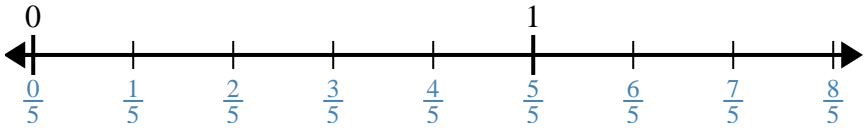

$7 \times \frac{1}{5} = 1\frac{2}{5}$

2)

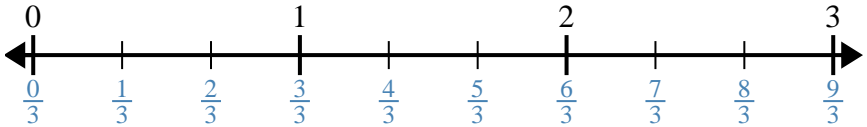

$\frac{1}{3} \times 3 = 1\frac{0}{3}$

3)

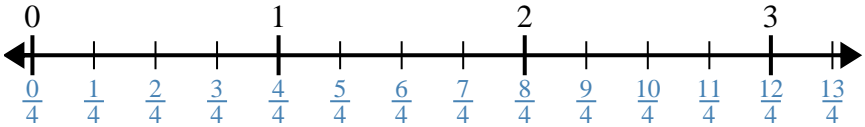

$10 \times \frac{1}{4} = 2\frac{2}{4}$

4)

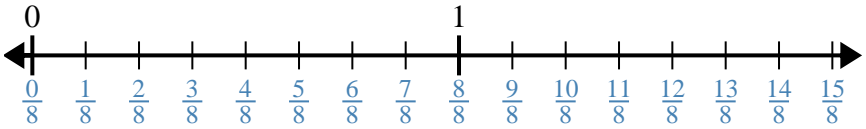

$\frac{1}{8} \times 6 = \frac{6}{8}$

5)

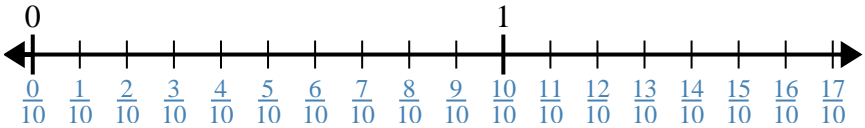

$6 \times \frac{1}{10} = \frac{6}{10}$

6)

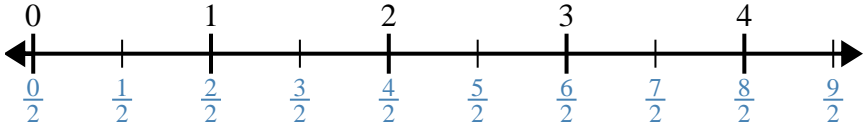

$2 \times \frac{1}{2} = 1\frac{0}{2}$

7)

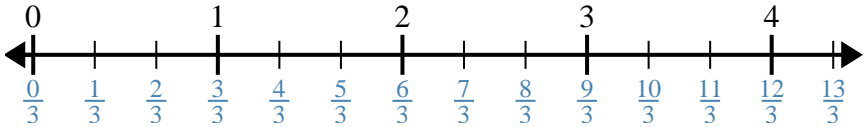

$\frac{1}{3} \times 5 = 1\frac{2}{3}$

8)

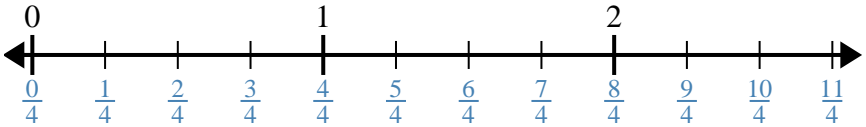

$3 \times \frac{1}{4} = \frac{3}{4}$

9)

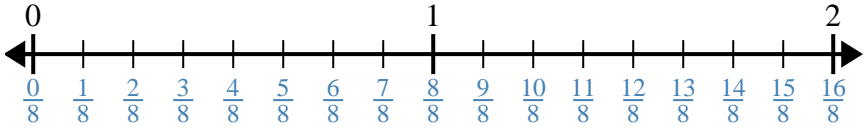

$9 \times \frac{1}{8} = 1\frac{1}{8}$

10)

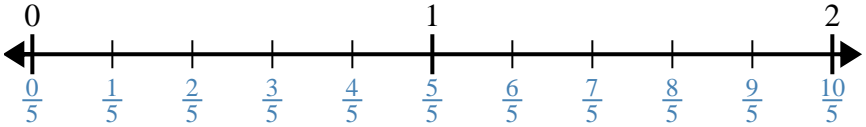

$\frac{1}{5} \times 2 = \frac{2}{5}$

Answers

1. $1\frac{2}{5}$
2. $1\frac{0}{3}$
3. $2\frac{2}{4}$
4. $\frac{6}{8}$
5. $\frac{6}{10}$
6. $1\frac{0}{2}$
7. $1\frac{2}{3}$
8. $\frac{3}{4}$
9. $1\frac{1}{8}$
10. $\frac{2}{5}$

1-10	90	80	70	60	50	40	30	20	10	0

Multiplying Unit Fractions with Numberline Name:

Use the numberline to solve.

$1\frac{0}{3}$	$1\frac{0}{2}$	$\frac{6}{10}$	$\frac{2}{5}$
$1\frac{2}{5}$	$\frac{6}{8}$	$\frac{3}{4}$	$1\frac{1}{8}$
$1\frac{2}{3}$	$2\frac{2}{4}$		

1)

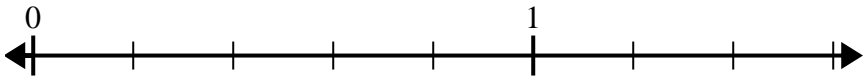

$7 \times \frac{1}{5} =$

2)

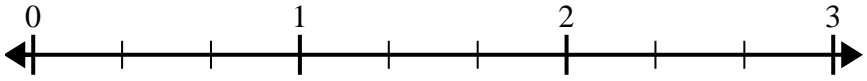

$\frac{1}{3} \times 3 =$

3)

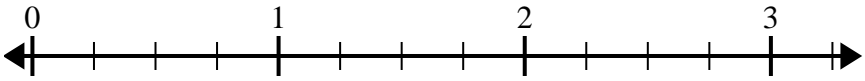

$10 \times \frac{1}{4} =$

4)

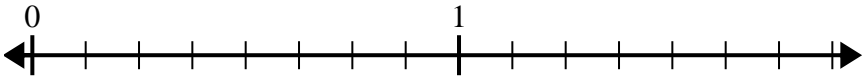

$\frac{1}{8} \times 6 =$

5)

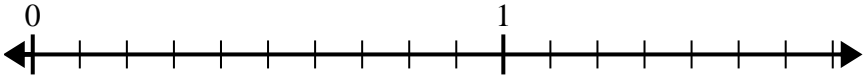

$6 \times \frac{1}{10} =$

6)

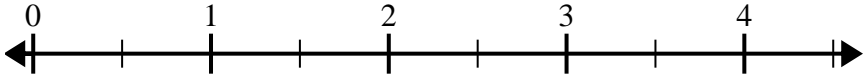

$2 \times \frac{1}{2} =$

7)

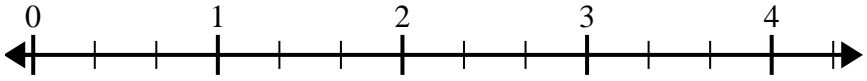

$\frac{1}{3} \times 5 =$

8)

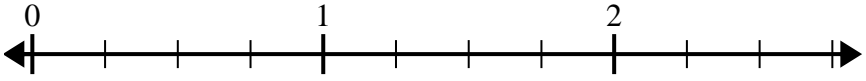

$3 \times \frac{1}{4} =$

9)

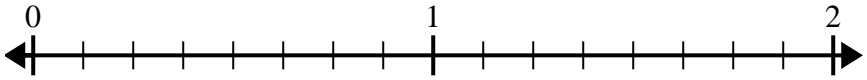

$9 \times \frac{1}{8} =$

10)

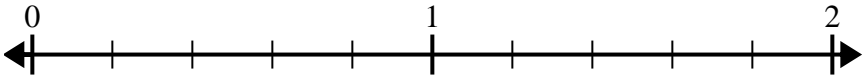

$\frac{1}{5} \times 2 =$

Answers

1. _____
2. _____
3. _____
4. _____
5. _____
6. _____
7. _____
8. _____
9. _____
10. _____

1-10	90	80	70	60	50	40	30	20	10	0

Multiplying Unit Fractions with Numberline Name:

Use the numberline to solve.

1)

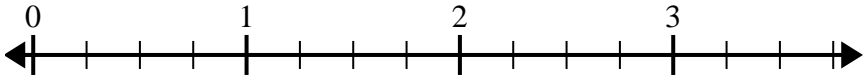

$\frac{1}{4} \times 5 =$

2)

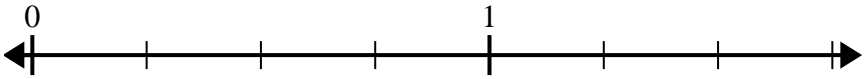

$\frac{1}{4} \times 2 =$

3)

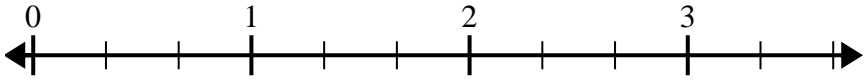

$8 \times \frac{1}{3} =$

4)

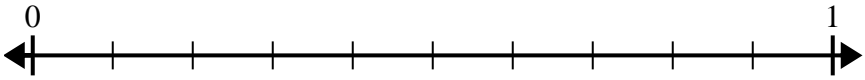

$\frac{1}{10} \times 8 =$

5)

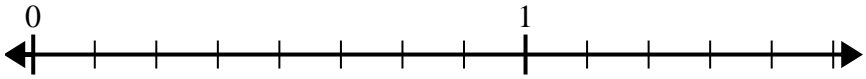

$8 \times \frac{1}{8} =$

6)

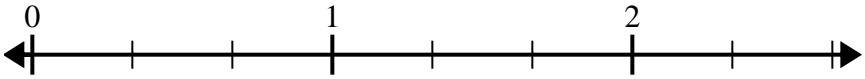

$\frac{1}{3} \times 2 =$

7)

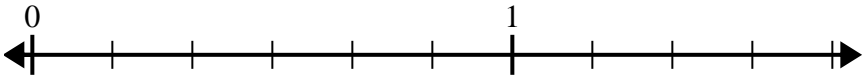

$3 \times \frac{1}{6} =$

8)

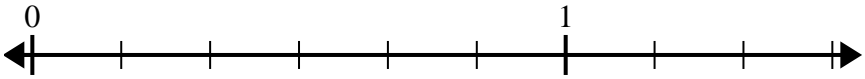

$2 \times \frac{1}{6} =$

9)

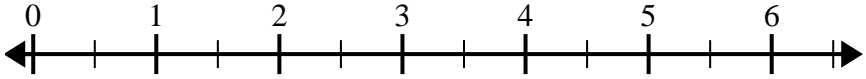

$7 \times \frac{1}{2} =$

10)

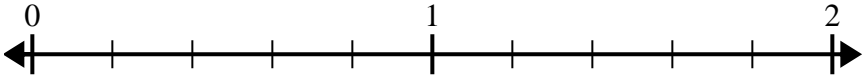

$2 \times \frac{1}{5} =$

Answers

1. _____
2. _____
3. _____
4. _____
5. _____
6. _____
7. _____
8. _____
9. _____
10. _____

1-10	90	80	70	60	50	40	30	20	10	0

Multiplying Unit Fractions with Numberline

Name: **Answer Key**

Use the numberline to solve.

1)

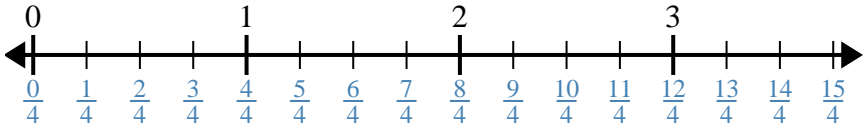

$\frac{1}{4} \times 5 = 1\frac{1}{4}$

2)

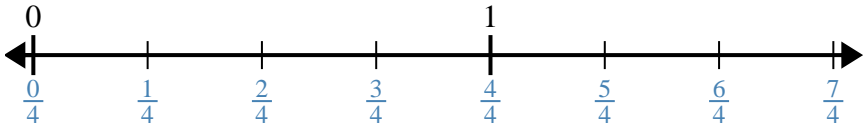

$\frac{1}{4} \times 2 = \frac{2}{4}$

3)

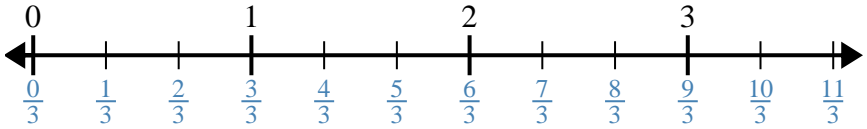

$8 \times \frac{1}{3} = 2\frac{2}{3}$

4)

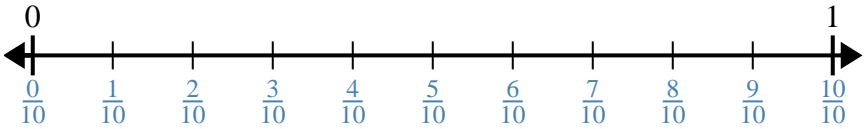

$\frac{1}{10} \times 8 = \frac{8}{10}$

5)

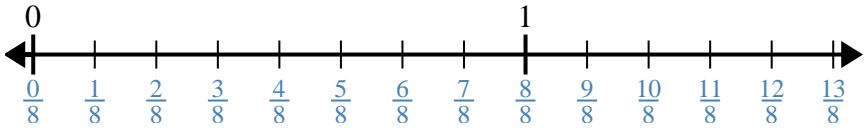

$8 \times \frac{1}{8} = 1\frac{0}{8}$

6)

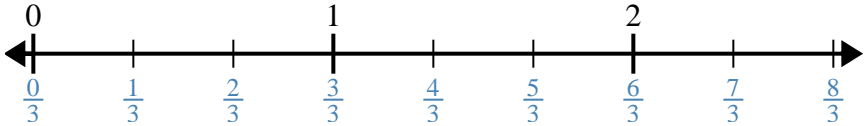

$\frac{1}{3} \times 2 = \frac{2}{3}$

7)

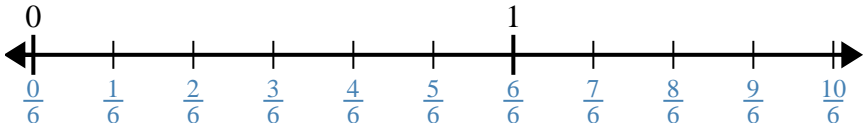

$3 \times \frac{1}{6} = \frac{3}{6}$

8)

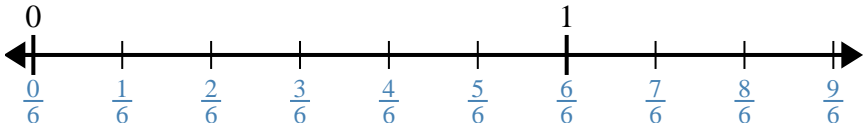

$2 \times \frac{1}{6} = \frac{2}{6}$

9)

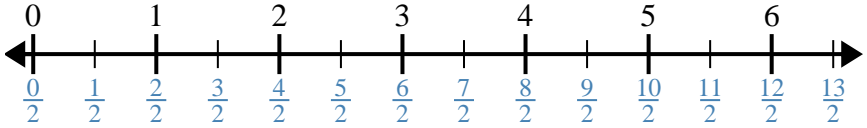

$7 \times \frac{1}{2} = 3\frac{1}{2}$

10)

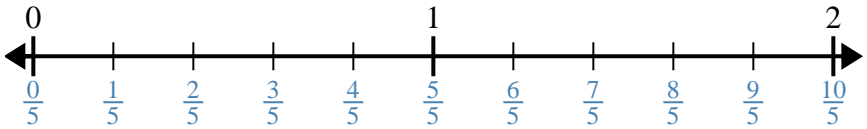

$2 \times \frac{1}{5} = \frac{2}{5}$

Answers

1. $1\frac{1}{4}$
2. $\frac{2}{4}$
3. $2\frac{2}{3}$
4. $\frac{8}{10}$
5. $1\frac{0}{8}$
6. $\frac{2}{3}$
7. $\frac{3}{6}$
8. $\frac{2}{6}$
9. $3\frac{1}{2}$
10. $\frac{2}{5}$

1-10	90	80	70	60	50	40	30	20	10	0

Multiplying Unit Fractions with Numberline Name:

Use the numberline to solve.

$^{2}/_{3}$	$2^{2}/_{3}$	$3^{1}/_{2}$	$^{2}/_{6}$
$^{2}/_{4}$	$^{2}/_{5}$	$^{8}/_{10}$	$1^{0}/_{8}$
$^{3}/_{6}$	$1^{1}/_{4}$		

1)

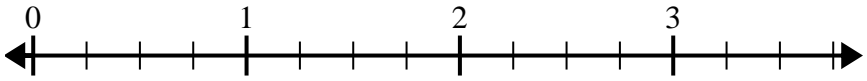

$\frac{1}{4} \times 5 =$

2)

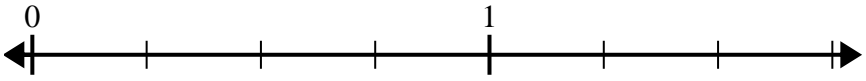

$\frac{1}{4} \times 2 =$

3)

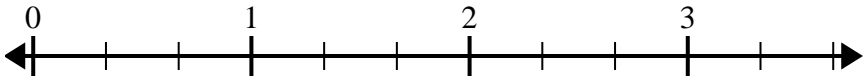

$8 \times \frac{1}{3} =$

4)

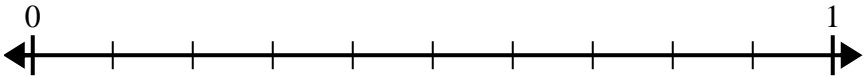

$\frac{1}{10} \times 8 =$

5)

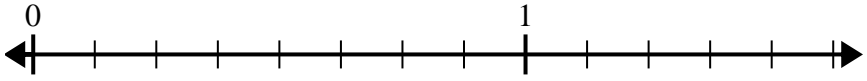

$8 \times \frac{1}{8} =$

6)

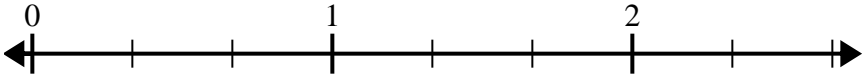

$\frac{1}{3} \times 2 =$

7)

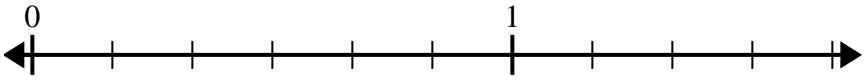

$3 \times \frac{1}{6} =$

8)

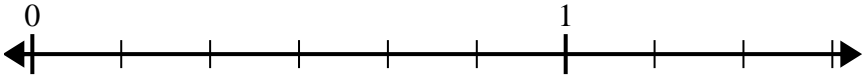

$2 \times \frac{1}{6} =$

9)

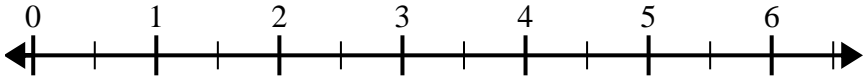

$7 \times \frac{1}{2} =$

10)

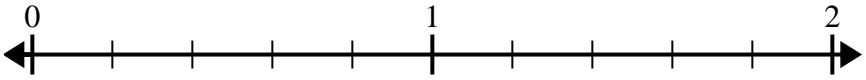

$2 \times \frac{1}{5} =$

Answers

1. _____
2. _____
3. _____
4. _____
5. _____
6. _____
7. _____
8. _____
9. _____
10. _____

1-10	90	80	70	60	50	40	30	20	10	0

Multiplying Unit Fractions with Numberline Name:

Use the numberline to solve.

1)

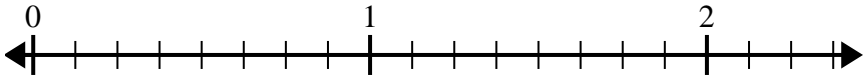

$9 \times \frac{1}{8} =$

2)

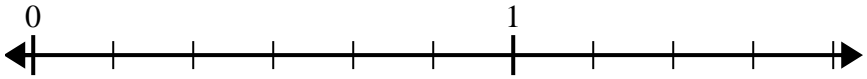

$\frac{1}{6} \times 7 =$

3)

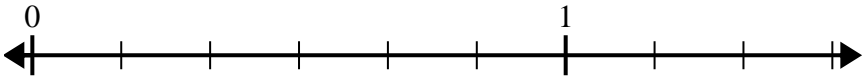

$2 \times \frac{1}{6} =$

4)

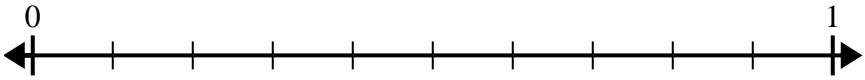

$7 \times \frac{1}{10} =$

5)

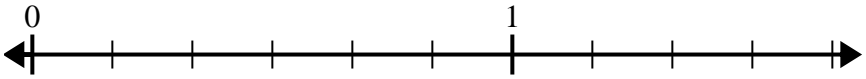

$\frac{1}{6} \times 4 =$

6)

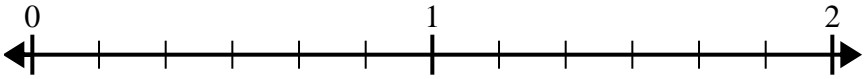

$\frac{1}{6} \times 5 =$

7)

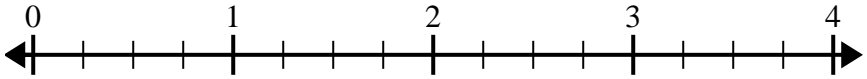

$\frac{1}{4} \times 6 =$

8)

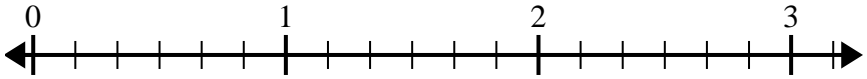

$9 \times \frac{1}{6} =$

9)

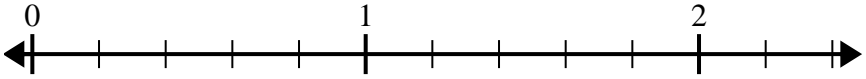

$2 \times \frac{1}{5} =$

10)

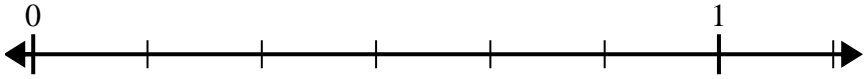

$6 \times \frac{1}{6} =$

Answers

1. _____
2. _____
3. _____
4. _____
5. _____
6. _____
7. _____
8. _____
9. _____
10. _____

1-10	90	80	70	60	50	40	30	20	10	0

Multiplying Unit Fractions with Numberline Name: **Answer Key**

Use the numberline to solve.

1)

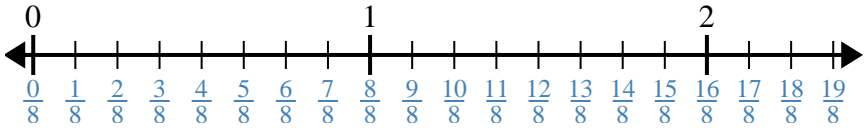

$9 \times \frac{1}{8} = 1\frac{1}{8}$

2)

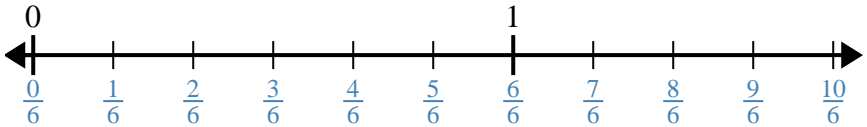

$\frac{1}{6} \times 7 = 1\frac{1}{6}$

3)

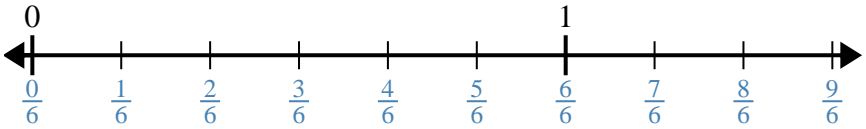

$2 \times \frac{1}{6} = \frac{2}{6}$

4)

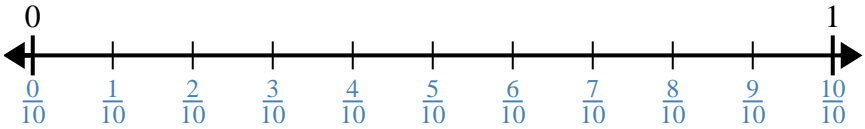

$7 \times \frac{1}{10} = \frac{7}{10}$

5)

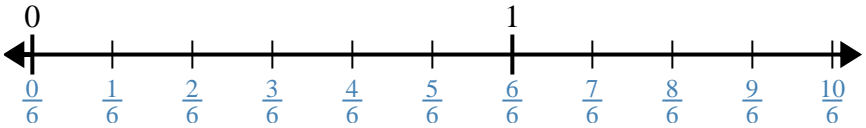

$\frac{1}{6} \times 4 = \frac{4}{6}$

6)

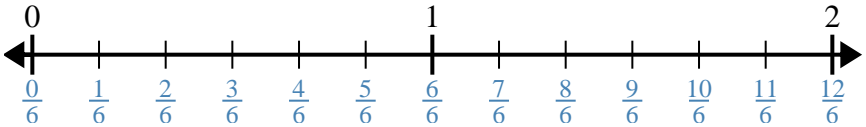

$\frac{1}{6} \times 5 = \frac{5}{6}$

7)

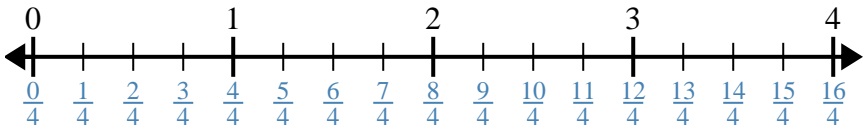

$\frac{1}{4} \times 6 = 1\frac{2}{4}$

8)

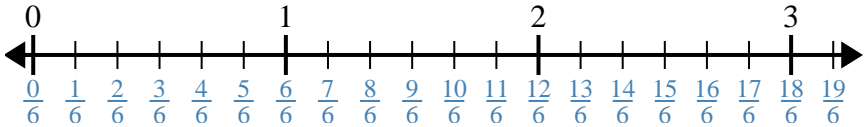

$9 \times \frac{1}{6} = 1\frac{3}{6}$

9)

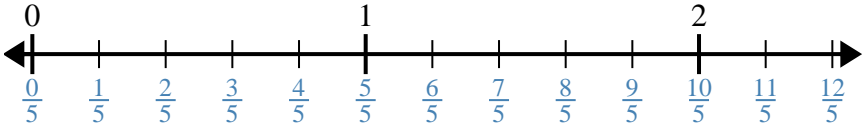

$2 \times \frac{1}{5} = \frac{2}{5}$

10)

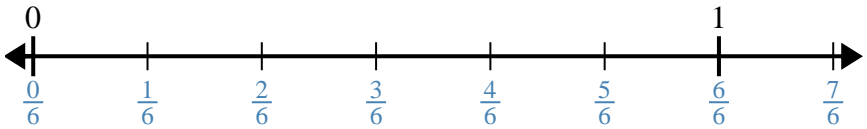

$6 \times \frac{1}{6} = 1\frac{0}{6}$

Answers

1. $1\frac{1}{8}$
2. $1\frac{1}{6}$
3. $\frac{2}{6}$
4. $\frac{7}{10}$
5. $\frac{4}{6}$
6. $\frac{5}{6}$
7. $1\frac{2}{4}$
8. $1\frac{3}{6}$
9. $\frac{2}{5}$
10. $1\frac{0}{6}$

1-10	90	80	70	60	50	40	30	20	10	0

Multiplying Unit Fractions with Numberline Name:

Use the numberline to solve.

$1\frac{2}{4}$	$1\frac{3}{6}$	$\frac{4}{6}$	$1\frac{1}{8}$
$\frac{7}{10}$	$\frac{2}{5}$	$\frac{5}{6}$	$1\frac{1}{6}$
$1\frac{0}{6}$	$\frac{2}{6}$		

1)

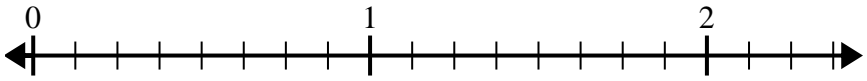

$9 \times \frac{1}{8} =$

2)

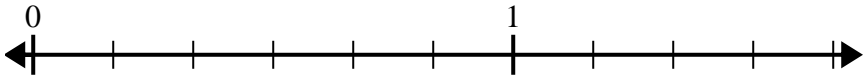

$\frac{1}{6} \times 7 =$

3)

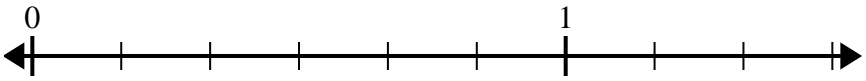

$2 \times \frac{1}{6} =$

4)

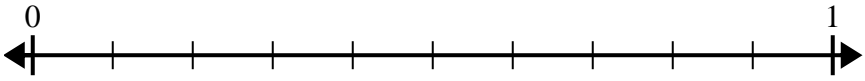

$7 \times \frac{1}{10} =$

5)

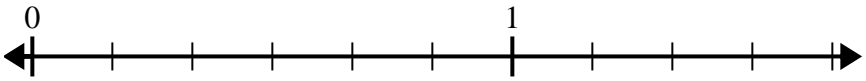

$\frac{1}{6} \times 4 =$

6)

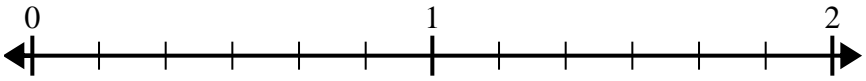

$\frac{1}{6} \times 5 =$

7)

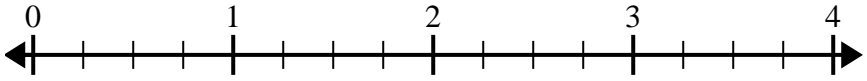

$\frac{1}{4} \times 6 =$

8)

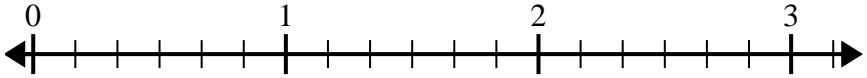

$9 \times \frac{1}{6} =$

9)

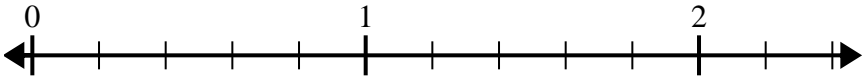

$2 \times \frac{1}{5} =$

10)

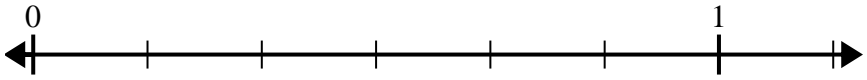

$6 \times \frac{1}{6} =$

Answers

1. _____
2. _____
3. _____
4. _____
5. _____
6. _____
7. _____
8. _____
9. _____
10. _____

1-10	90	80	70	60	50	40	30	20	10	0

Multiplying Unit Fractions with Numberline Name:

Use the numberline to solve.

1)

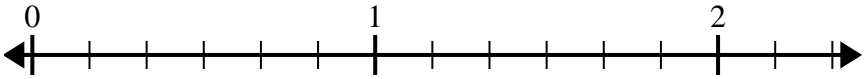

$5 \times \frac{1}{6} =$

2)

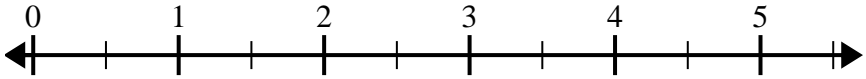

$6 \times \frac{1}{2} =$

3)

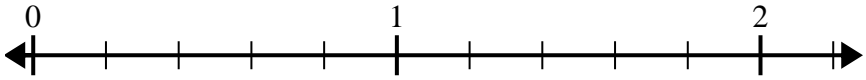

$\frac{1}{5} \times 7 =$

4)

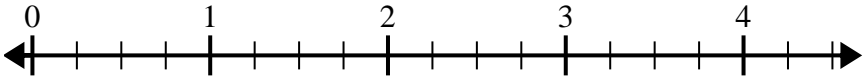

$10 \times \frac{1}{4} =$

5)

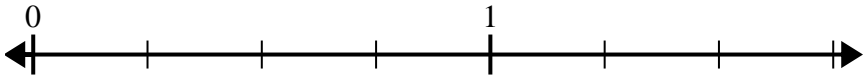

$\frac{1}{4} \times 6 =$

6)

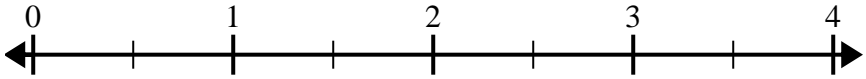

$\frac{1}{2} \times 5 =$

7)

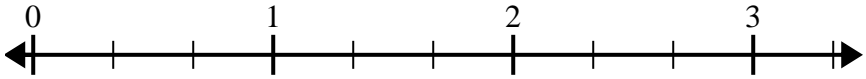

$\frac{1}{3} \times 4 =$

8)

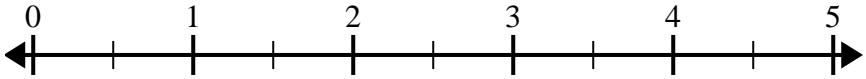

$\frac{1}{2} \times 2 =$

9)

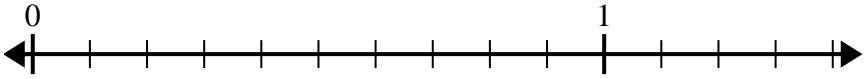

$5 \times \frac{1}{10} =$

10)

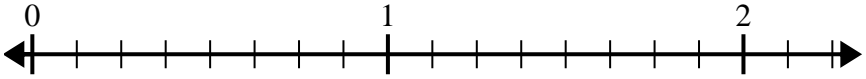

$\frac{1}{8} \times 2 =$

Answers

1. _____
2. _____
3. _____
4. _____
5. _____
6. _____
7. _____
8. _____
9. _____
10. _____

1-10	90	80	70	60	50	40	30	20	10	0

Multiplying Unit Fractions with Numberline Name: **Answer Key**

Use the numberline to solve.

1)

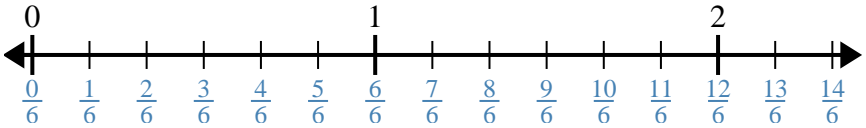

$5 \times \frac{1}{6} = \frac{5}{6}$

2)

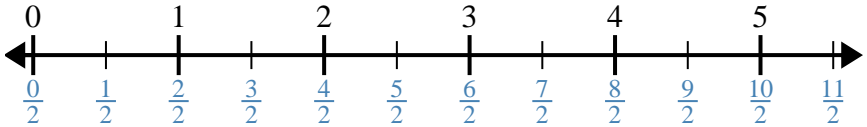

$6 \times \frac{1}{2} = 3\frac{0}{2}$

3)

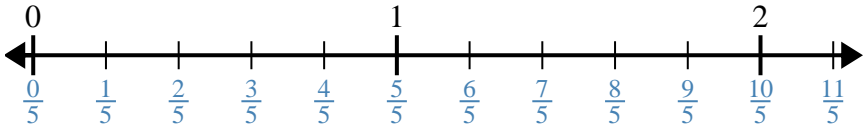

$\frac{1}{5} \times 7 = 1\frac{2}{5}$

4)

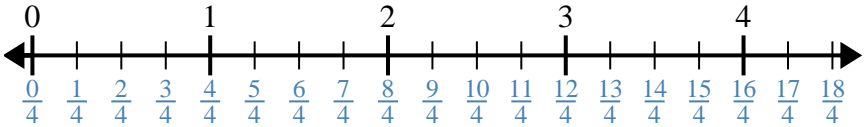

$10 \times \frac{1}{4} = 2\frac{2}{4}$

5)

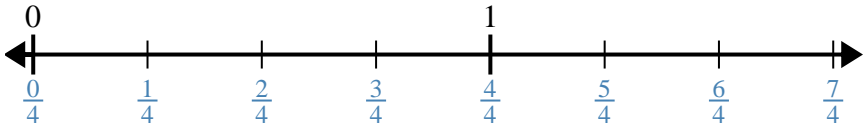

$\frac{1}{4} \times 6 = 1\frac{2}{4}$

6)

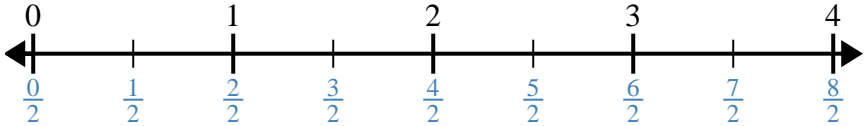

$\frac{1}{2} \times 5 = 2\frac{1}{2}$

7)

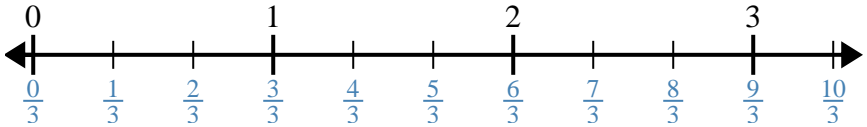

$\frac{1}{3} \times 4 = 1\frac{1}{3}$

8)

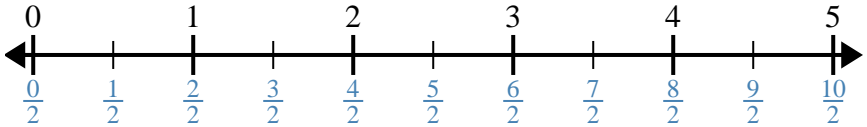

$\frac{1}{2} \times 2 = 1\frac{0}{2}$

9)

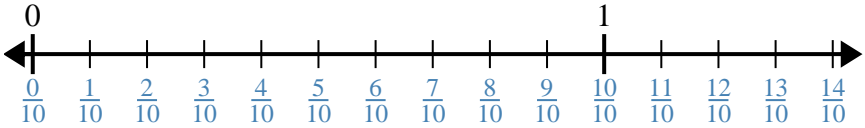

$5 \times \frac{1}{10} = \frac{5}{10}$

10)

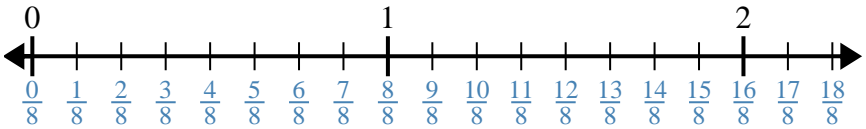

$\frac{1}{8} \times 2 = \frac{2}{8}$

Answers

1. $\frac{5}{6}$
2. $3\frac{0}{2}$
3. $1\frac{2}{5}$
4. $2\frac{2}{4}$
5. $1\frac{2}{4}$
6. $2\frac{1}{2}$
7. $1\frac{1}{3}$
8. $1\frac{0}{2}$
9. $\frac{5}{10}$
10. $\frac{2}{8}$

1-10	90	80	70	60	50	40	30	20	10	0

Multiplying Unit Fractions with Numberline Name:

Use the numberline to solve.

$1\frac{1}{3}$	$\frac{5}{10}$	$1\frac{2}{5}$	$1\frac{2}{4}$
$\frac{2}{8}$	$\frac{5}{6}$	$1\frac{0}{2}$	$3\frac{0}{2}$
$2\frac{2}{4}$	$2\frac{1}{2}$		

1)

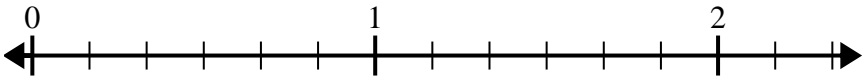

$5 \times \frac{1}{6} =$

2)

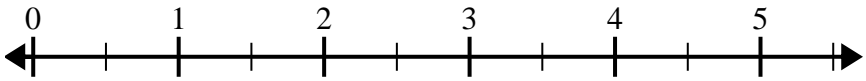

$6 \times \frac{1}{2} =$

3)

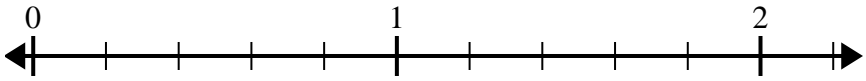

$\frac{1}{5} \times 7 =$

4)

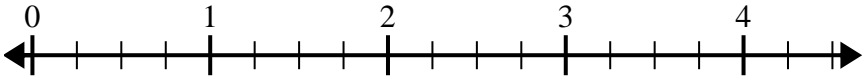

$10 \times \frac{1}{4} =$

5)

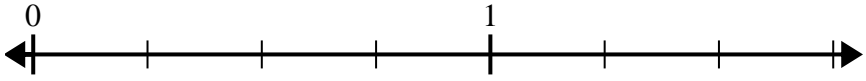

$\frac{1}{4} \times 6 =$

6)

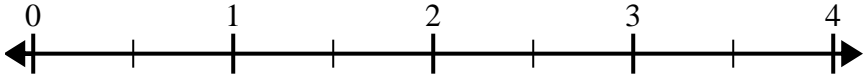

$\frac{1}{2} \times 5 =$

7)

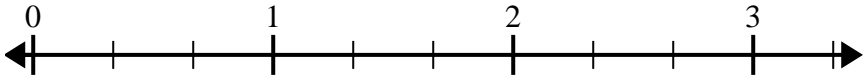

$\frac{1}{3} \times 4 =$

8)

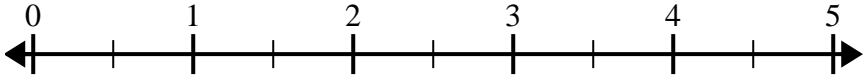

$\frac{1}{2} \times 2 =$

9)

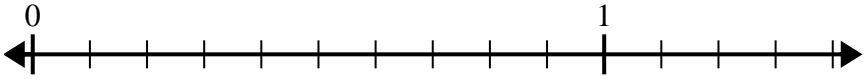

$5 \times \frac{1}{10} =$

10)

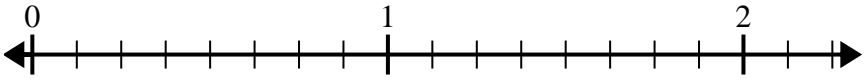

$\frac{1}{8} \times 2 =$

Answers

1. _____
2. _____
3. _____
4. _____
5. _____
6. _____
7. _____
8. _____
9. _____
10. _____

1-10	90	80	70	60	50	40	30	20	10	0

Multiplying Unit Fractions with Numberline Name:

Use the numberline to solve.

1)

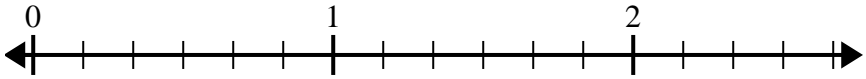

$\frac{1}{6} \times 7 =$

2)

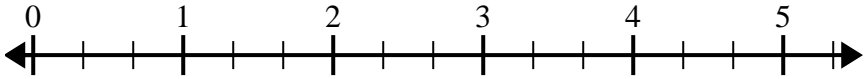

$\frac{1}{3} \times 6 =$

3)

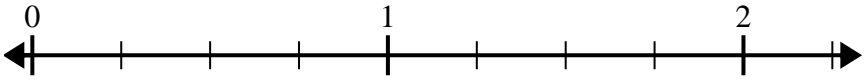

$\frac{1}{4} \times 3 =$

4)

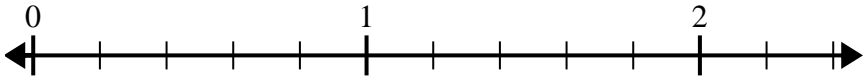

$7 \times \frac{1}{5} =$

5)

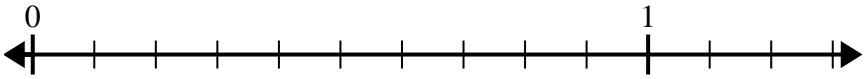

$5 \times \frac{1}{10} =$

6)

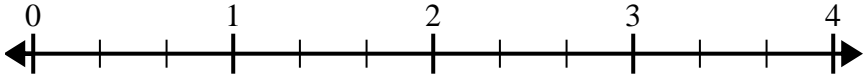

$8 \times \frac{1}{3} =$

7)

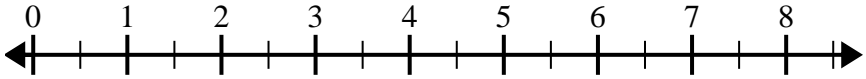

$\frac{1}{2} \times 7 =$

8)

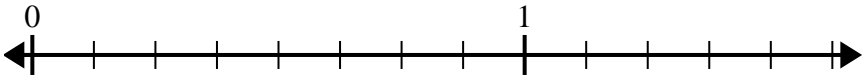

$7 \times \frac{1}{8} =$

9)

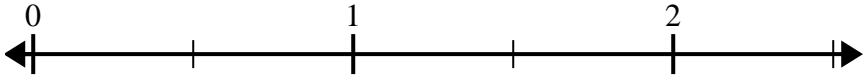

$\frac{1}{2} \times 3 =$

10)

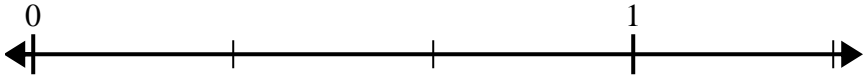

$3 \times \frac{1}{3} =$

Answers

1. _____
2. _____
3. _____
4. _____
5. _____
6. _____
7. _____
8. _____
9. _____
10. _____

1-10	90	80	70	60	50	40	30	20	10	0

Multiplying Unit Fractions with Numberline

Name: **Answer Key**

Use the numberline to solve.

1)

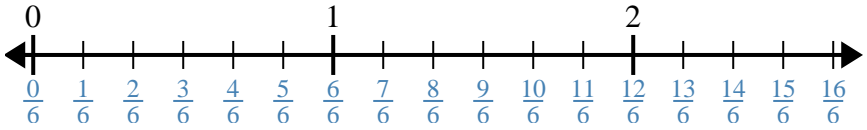

$\frac{1}{6} \times 7 = 1\frac{1}{6}$

2)

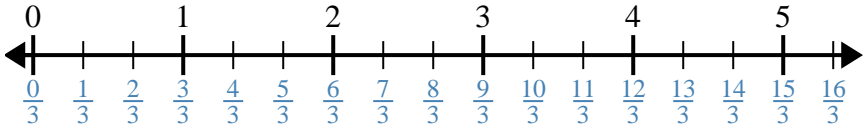

$\frac{1}{3} \times 6 = 2\frac{0}{3}$

3)

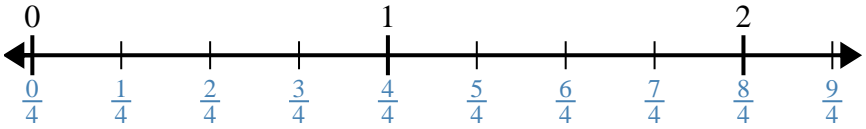

$\frac{1}{4} \times 3 = \frac{3}{4}$

4)

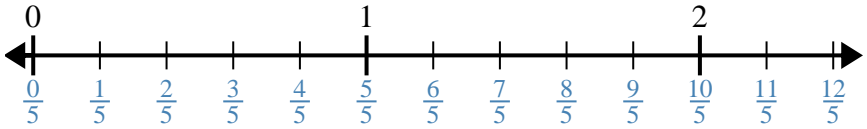

$7 \times \frac{1}{5} = 1\frac{2}{5}$

5)

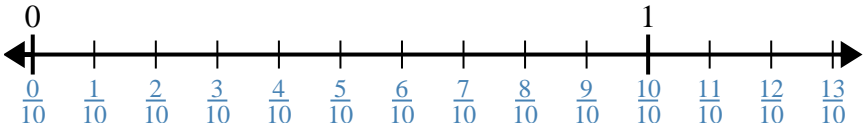

$5 \times \frac{1}{10} = \frac{5}{10}$

6)

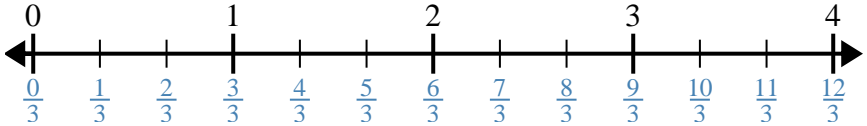

$8 \times \frac{1}{3} = 2\frac{2}{3}$

7)

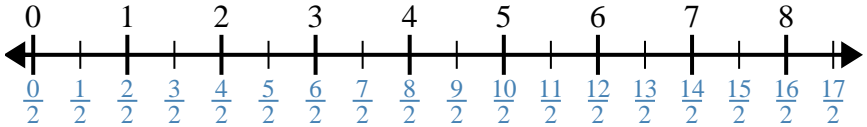

$\frac{1}{2} \times 7 = 3\frac{1}{2}$

8)

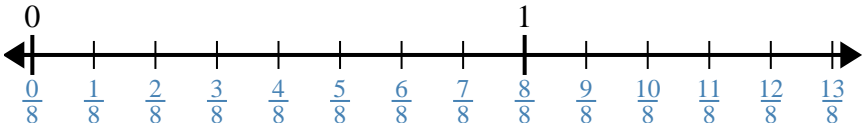

$7 \times \frac{1}{8} = \frac{7}{8}$

9)

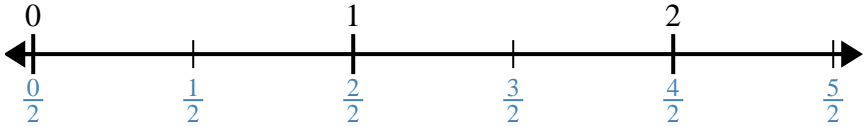

$\frac{1}{2} \times 3 = 1\frac{1}{2}$

10)

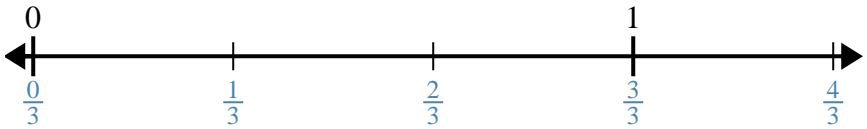

$3 \times \frac{1}{3} = 1\frac{0}{3}$

Answers

1. $1\frac{1}{6}$
2. $2\frac{0}{3}$
3. $\frac{3}{4}$
4. $1\frac{2}{5}$
5. $\frac{5}{10}$
6. $2\frac{2}{3}$
7. $3\frac{1}{2}$
8. $\frac{7}{8}$
9. $1\frac{1}{2}$
10. $1\frac{0}{3}$

1-10	90	80	70	60	50	40	30	20	10	0

Multiplying Unit Fractions with Numberline Name:

Use the numberline to solve.

$5/10$	$1\frac{1}{6}$	$1\frac{2}{5}$	$2\frac{0}{3}$
$1\frac{0}{3}$	$1\frac{1}{2}$	$3\frac{1}{2}$	$3/4$
$7/8$	$2\frac{2}{3}$		

1)

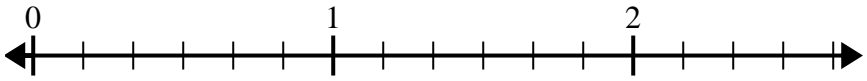

$\frac{1}{6} \times 7 =$

2)

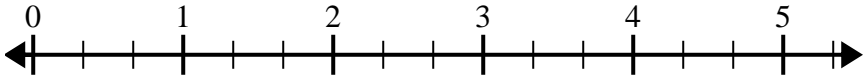

$\frac{1}{3} \times 6 =$

3)

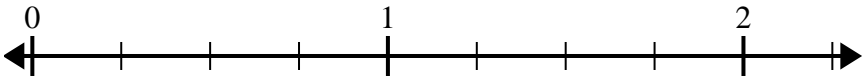

$\frac{1}{4} \times 3 =$

4)

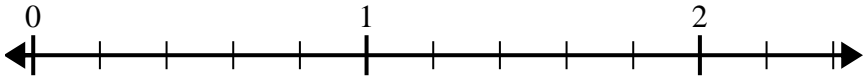

$7 \times \frac{1}{5} =$

5)

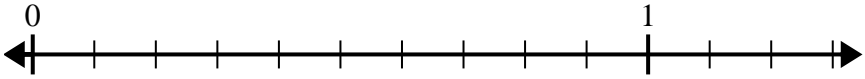

$5 \times \frac{1}{10} =$

6)

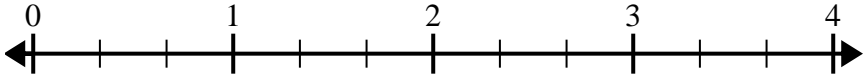

$8 \times \frac{1}{3} =$

7)

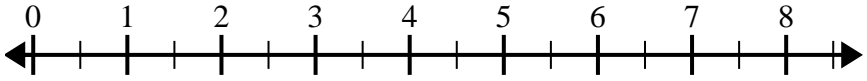

$\frac{1}{2} \times 7 =$

8)

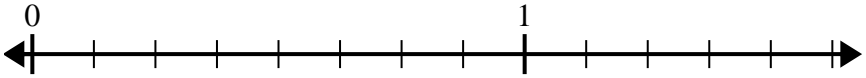

$7 \times \frac{1}{8} =$

9)

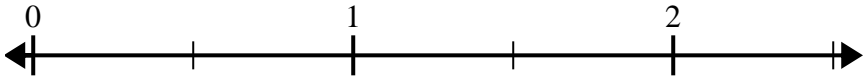

$\frac{1}{2} \times 3 =$

10)

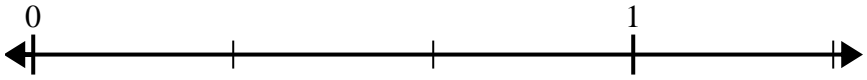

$3 \times \frac{1}{3} =$

Answers

1. _____
2. _____
3. _____
4. _____
5. _____
6. _____
7. _____
8. _____
9. _____
10. _____

1-10	90	80	70	60	50	40	30	20	10	0