Expressing Fractions as Words

Name:

**Write the shaded amount in word form.**

**Ex)**

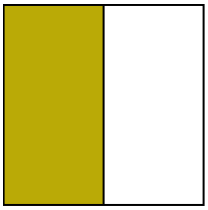

**1)**

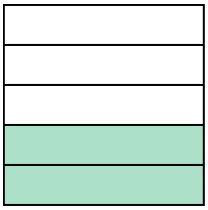

**2)**

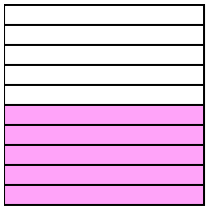

**3)**

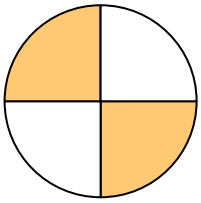

**4)**

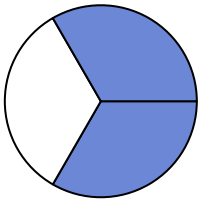

**5)**

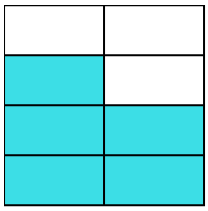

**6)**

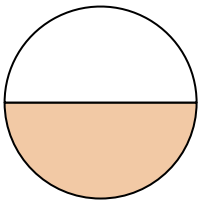

**7)**

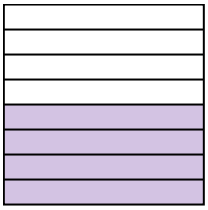

**8)**

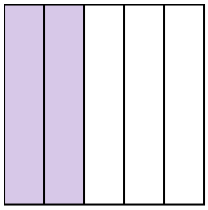

**9)**

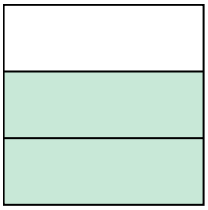

**10)**

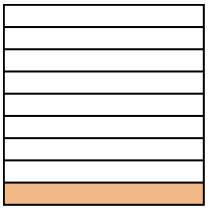

**11)**

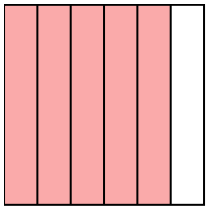

**12)**

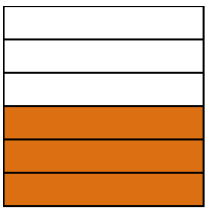

**13)**

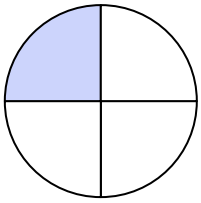

**14)**

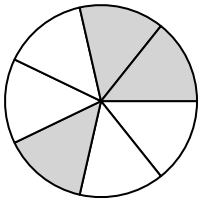

## Answers

Ex. one-half

1. _____
2. _____
3. _____
4. _____
5. _____
6. _____
7. _____
8. _____
9. _____
10. _____
11. _____
12. _____
13. _____
14. _____



| | | | | | | | | | | |
|---|---|---|---|---|---|---|---|---|---|---|
| 1-10 | 93 | 86 | 79 | 71 | 64 | 57 | 50 | 43 | 36 | 29 |
| 11-14 | 21 | 14 | 7 | 0 | | | | | | |

Expressing Fractions as Words

Name: **Answer Key**

**Write the shaded amount in word form.**

**Ex)**

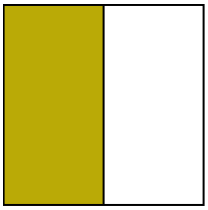

**1)**

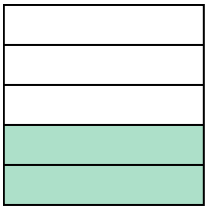

**2)**

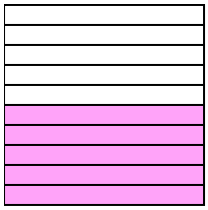

**3)**

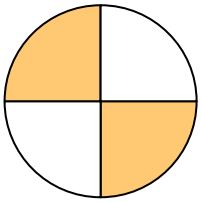

**4)**

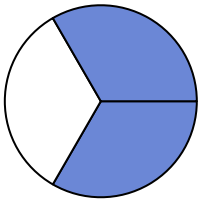

**5)**

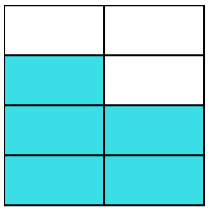

**6)**

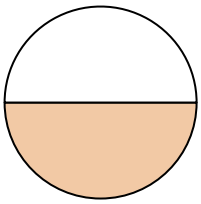

**7)**

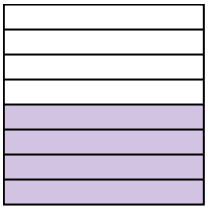

**8)**

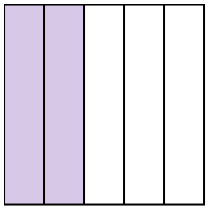

**9)**

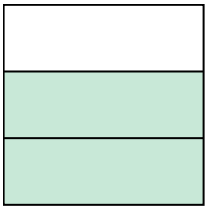

**10)**

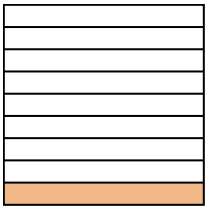

**11)**

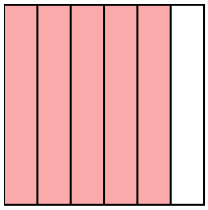

**12)**

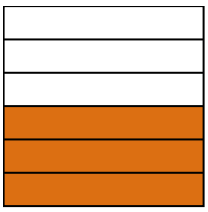

**13)**

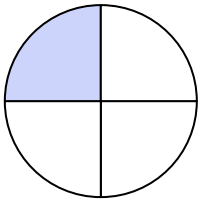

**14)**

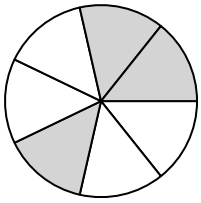

## Answers

Ex. one-half

1. two-fifths
2. five-tenths
3. two-fourths
4. two-thirds
5. five-sevenths
6. one-half
7. four-eighths
8. two-fifths
9. two-thirds
10. one-ninth
11. five-sixths
12. three-sixths
13. one-fourth
14. three-sevenths



| | | | | | | | | | | |
|---|---|---|---|---|---|---|---|---|---|---|
| 1-10 | 93 | 86 | 79 | 71 | 64 | 57 | 50 | 43 | 36 | 29 |
| 11-14 | 21 | 14 | 7 | 0 | | | | | | |