Expressing Fractions as Words Name:

Write the shaded amount in word form.

Ex) 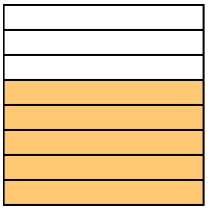

1) 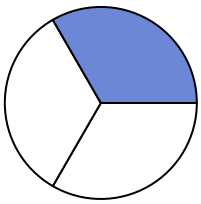

2) 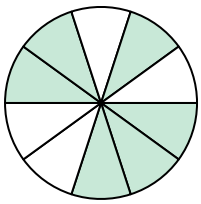

3) 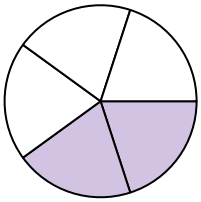

4) 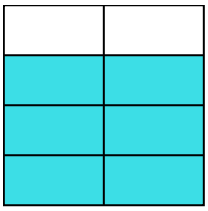

5) 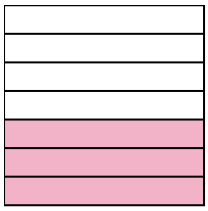

6) 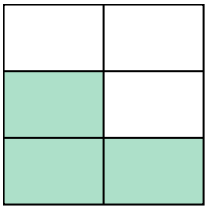

7) 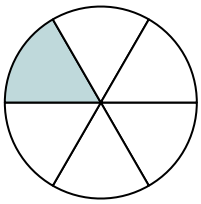

8) 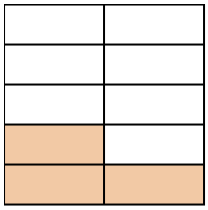

9) 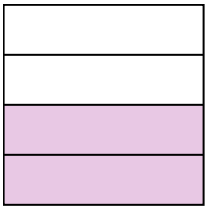

10) 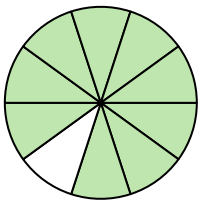

11) 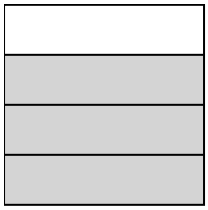

12) 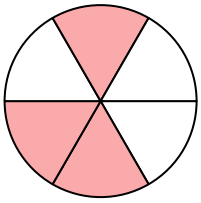

13) 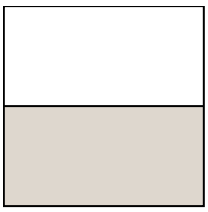

14) 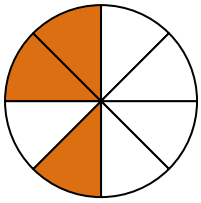

Answers

Ex. five-eighths

1. _____
2. _____
3. _____
4. _____
5. _____
6. _____
7. _____
8. _____
9. _____
10. _____
11. _____
12. _____
13. _____
14. _____

1-10	93	86	79	71	64	57	50	43	36	29
11-14	21	14	7	0						

Expressing Fractions as Words

Name: **Answer Key**

Write the shaded amount in word form.

Ex)

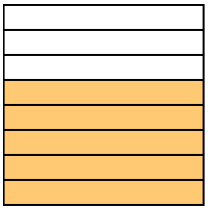

1)

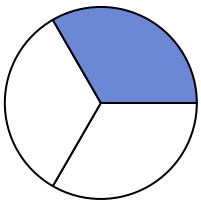

2)

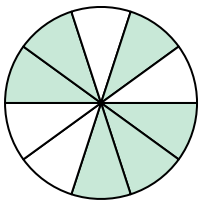

3)

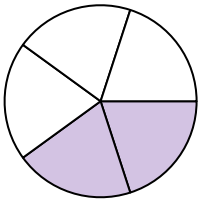

4)

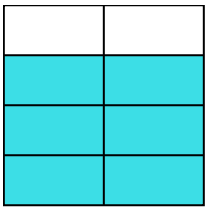

5)

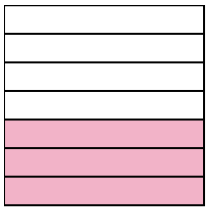

6)

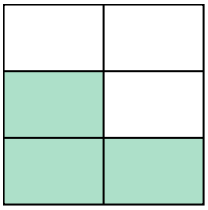

7)

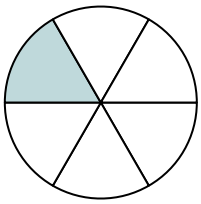

8)

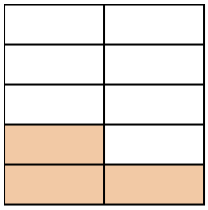

9)

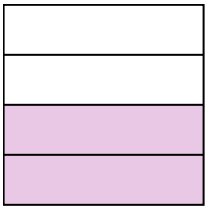

10)

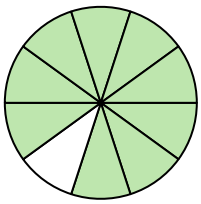

11)

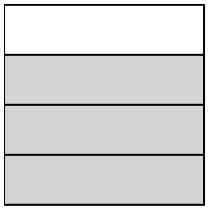

12)

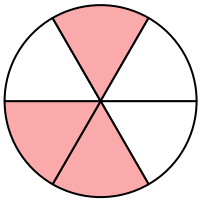

13)

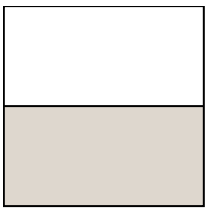

14)

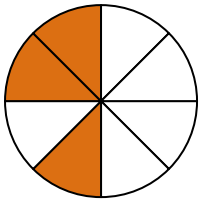

Answers

Ex. five-eighths

1. one-third
2. six-tenths
3. two-fifths
4. six-sevenths
5. three-sevenths
6. three-fifths
7. one-sixth
8. three-ninths
9. two-fourths
10. nine-tenths
11. three-fourths
12. three-sixths
13. one-half
14. three-eighths

1-10	93	86	79	71	64	57	50	43	36	29
11-14	21	14	7	0						