Comparing Fractions (Numeric) Name:

Compare using '>' , '<' or '='.

Ex) $\frac{3}{6} > \frac{1}{6}$

1) $\frac{4}{5}$ $\frac{4}{4}$

2) $\frac{1}{10}$ $\frac{4}{5}$

3) $\frac{3}{4}$ $\frac{1}{4}$

4) $\frac{1}{3}$ $\frac{1}{8}$

5) $\frac{2}{5}$ $\frac{1}{6}$

6) $\frac{4}{6}$ $\frac{1}{6}$

7) $\frac{4}{12}$ $\frac{4}{8}$

8) $\frac{3}{5}$ $\frac{5}{12}$

9) $\frac{10}{12}$ $\frac{2}{12}$

10) $\frac{4}{5}$ $\frac{4}{10}$

11) $\frac{2}{5}$ $\frac{3}{6}$

12) $\frac{3}{6}$ $\frac{4}{6}$

13) $\frac{1}{10}$ $\frac{1}{4}$

14) $\frac{1}{8}$ $\frac{4}{6}$

15) $\frac{5}{8}$ $\frac{1}{8}$

16) $\frac{2}{5}$ $\frac{2}{4}$

17) $\frac{1}{4}$ $\frac{11}{12}$

18) $\frac{1}{3}$ $\frac{2}{3}$

19) $\frac{1}{6}$ $\frac{1}{5}$

20) $\frac{2}{10}$ $\frac{2}{8}$

Answers

Ex. >

1. _____
2. _____
3. _____
4. _____
5. _____
6. _____
7. _____
8. _____
9. _____
10. _____
11. _____
12. _____
13. _____
14. _____
15. _____
16. _____
17. _____
18. _____
19. _____
20. _____

1-10	95	90	85	80	75	70	65	60	55	50
11-20	45	40	35	30	25	20	15	10	5	0

Comparing Fractions (Numeric) Name: **Answer Key**

Compare using '>' , '<' or '='.

Ex) $\frac{3}{6} > \frac{1}{6}$

1) $\frac{4}{5} < \frac{4}{4}$

2) $\frac{1}{10} < \frac{4}{5}$

3) $\frac{3}{4} > \frac{1}{4}$

4) $\frac{1}{3} > \frac{1}{8}$

5) $\frac{2}{5} > \frac{1}{6}$

6) $\frac{4}{6} > \frac{1}{6}$

7) $\frac{4}{12} < \frac{4}{8}$

8) $\frac{3}{5} > \frac{5}{12}$

9) $\frac{10}{12} > \frac{2}{12}$

10) $\frac{4}{5} > \frac{4}{10}$

11) $\frac{2}{5} < \frac{3}{6}$

12) $\frac{3}{6} < \frac{4}{6}$

13) $\frac{1}{10} < \frac{1}{4}$

14) $\frac{1}{8} < \frac{4}{6}$

15) $\frac{5}{8} > \frac{1}{8}$

16) $\frac{2}{5} < \frac{2}{4}$

17) $\frac{1}{4} < \frac{11}{12}$

18) $\frac{1}{3} < \frac{2}{3}$

19) $\frac{1}{6} < \frac{1}{5}$

20) $\frac{2}{10} < \frac{2}{8}$

Answers

Ex. >
1. <
2. <
3. >
4. >
5. >
6. >
7. <
8. >
9. >
10. >
11. <
12. <
13. <
14. <
15. >
16. <
17. <
18. <
19. <
20. <

1-10	95	90	85	80	75	70	65	60	55	50
11-20	45	40	35	30	25	20	15	10	5	0

Comparing Fractions (Numeric) Name:

Compare using '>' , '<' or '='.

Ex) $\frac{2}{6} < \frac{5}{6}$

1) $\frac{1}{4}$ $\frac{1}{5}$

2) $\frac{1}{5}$ $\frac{3}{10}$

3) $\frac{1}{4}$ $\frac{3}{4}$

4) $\frac{5}{12}$ $\frac{5}{5}$

5) $\frac{7}{12}$ $\frac{3}{6}$

6) $\frac{1}{3}$ $\frac{2}{3}$

7) $\frac{2}{3}$ $\frac{2}{8}$

8) $\frac{1}{5}$ $\frac{1}{4}$

9) $\frac{2}{12}$ $\frac{5}{12}$

10) $\frac{3}{5}$ $\frac{3}{8}$

11) $\frac{6}{8}$ $\frac{1}{3}$

12) $\frac{6}{10}$ $\frac{8}{10}$

13) $\frac{2}{6}$ $\frac{2}{4}$

14) $\frac{1}{4}$ $\frac{6}{10}$

15) $\frac{7}{12}$ $\frac{6}{12}$

16) $\frac{7}{8}$ $\frac{7}{10}$

17) $\frac{3}{5}$ $\frac{2}{10}$

18) $\frac{7}{12}$ $\frac{11}{12}$

19) $\frac{5}{8}$ $\frac{5}{6}$

20) $\frac{1}{5}$ $\frac{3}{4}$

Answers

Ex. <

1. _____
2. _____
3. _____
4. _____
5. _____
6. _____
7. _____
8. _____
9. _____
10. _____
11. _____
12. _____
13. _____
14. _____
15. _____
16. _____
17. _____
18. _____
19. _____
20. _____

1-10	95	90	85	80	75	70	65	60	55	50
11-20	45	40	35	30	25	20	15	10	5	0

Comparing Fractions (Numeric) Name: **Answer Key**

Compare using '>' , '<' or '='.

Ex) $\frac{2}{6} < \frac{5}{6}$

1) $\frac{1}{4} > \frac{1}{5}$

2) $\frac{1}{5} < \frac{3}{10}$

3) $\frac{1}{4} < \frac{3}{4}$

4) $\frac{5}{12} < \frac{5}{5}$

5) $\frac{7}{12} > \frac{3}{6}$

6) $\frac{1}{3} < \frac{2}{3}$

7) $\frac{2}{3} > \frac{2}{8}$

8) $\frac{1}{5} < \frac{1}{4}$

9) $\frac{2}{12} < \frac{5}{12}$

10) $\frac{3}{5} > \frac{3}{8}$

11) $\frac{6}{8} > \frac{1}{3}$

12) $\frac{6}{10} < \frac{8}{10}$

13) $\frac{2}{6} < \frac{2}{4}$

14) $\frac{1}{4} < \frac{6}{10}$

15) $\frac{7}{12} > \frac{6}{12}$

16) $\frac{7}{8} > \frac{7}{10}$

17) $\frac{3}{5} > \frac{2}{10}$

18) $\frac{7}{12} < \frac{11}{12}$

19) $\frac{5}{8} < \frac{5}{6}$

20) $\frac{1}{5} < \frac{3}{4}$

Answers

Ex. <
1. >
2. <
3. <
4. <
5. >
6. <
7. >
8. <
9. <
10. >
11. >
12. <
13. <
14. <
15. >
16. >
17. >
18. <
19. <
20. <

1-10	95	90	85	80	75	70	65	60	55	50
11-20	45	40	35	30	25	20	15	10	5	0

Comparing Fractions (Numeric) Name:

Compare using '>' , '<' or '='.

Ex) $\frac{6}{12} > \frac{4}{12}$

1) $\frac{3}{4}$ $\frac{3}{5}$

2) $\frac{1}{5}$ $\frac{2}{3}$

3) $\frac{2}{8}$ $\frac{5}{8}$

4) $\frac{2}{3}$ $\frac{2}{5}$

5) $\frac{1}{3}$ $\frac{6}{8}$

6) $\frac{1}{5}$ $\frac{2}{5}$

7) $\frac{1}{3}$ $\frac{1}{4}$

8) $\frac{1}{3}$ $\frac{3}{5}$

9) $\frac{4}{8}$ $\frac{5}{8}$

10) $\frac{4}{10}$ $\frac{4}{4}$

11) $\frac{2}{10}$ $\frac{4}{5}$

12) $\frac{2}{4}$ $\frac{3}{4}$

13) $\frac{9}{12}$ $\frac{9}{3}$

14) $\frac{1}{6}$ $\frac{5}{8}$

15) $\frac{2}{3}$ $\frac{1}{3}$

16) $\frac{1}{6}$ $\frac{1}{3}$

17) $\frac{6}{8}$ $\frac{1}{12}$

18) $\frac{2}{4}$ $\frac{1}{4}$

19) $\frac{4}{8}$ $\frac{4}{5}$

20) $\frac{4}{8}$ $\frac{2}{3}$

Answers

Ex. >

1. _____
2. _____
3. _____
4. _____
5. _____
6. _____
7. _____
8. _____
9. _____
10. _____
11. _____
12. _____
13. _____
14. _____
15. _____
16. _____
17. _____
18. _____
19. _____
20. _____

1-10	95	90	85	80	75	70	65	60	55	50
11-20	45	40	35	30	25	20	15	10	5	0

Comparing Fractions (Numeric) Name: **Answer Key**

Compare using '>' , '<' or '='.

Ex) $\frac{6}{12} > \frac{4}{12}$

1) $\frac{3}{4} > \frac{3}{5}$

2) $\frac{1}{5} < \frac{2}{3}$

3) $\frac{2}{8} < \frac{5}{8}$

4) $\frac{2}{3} > \frac{2}{5}$

5) $\frac{1}{3} < \frac{6}{8}$

6) $\frac{1}{5} < \frac{2}{5}$

7) $\frac{1}{3} > \frac{1}{4}$

8) $\frac{1}{3} < \frac{3}{5}$

9) $\frac{4}{8} < \frac{5}{8}$

10) $\frac{4}{10} < \frac{4}{4}$

11) $\frac{2}{10} < \frac{4}{5}$

12) $\frac{2}{4} < \frac{3}{4}$

13) $\frac{9}{12} < \frac{9}{3}$

14) $\frac{1}{6} < \frac{5}{8}$

15) $\frac{2}{3} > \frac{1}{3}$

16) $\frac{1}{6} < \frac{1}{3}$

17) $\frac{6}{8} > \frac{1}{12}$

18) $\frac{2}{4} > \frac{1}{4}$

19) $\frac{4}{8} < \frac{4}{5}$

20) $\frac{4}{8} < \frac{2}{3}$

Answers

Ex. >
1. >
2. <
3. <
4. >
5. <
6. <
7. >
8. <
9. <
10. <
11. <
12. <
13. <
14. <
15. >
16. <
17. >
18. >
19. <
20. <

1-10	95	90	85	80	75	70	65	60	55	50
11-20	45	40	35	30	25	20	15	10	5	0

Comparing Fractions (Numeric) Name:

Compare using '>' , '<' or '='.

Ex) $\frac{1}{4}$ < $\frac{2}{4}$

1) $\frac{9}{12}$ $\frac{9}{4}$

2) $\frac{2}{5}$ $\frac{10}{12}$

3) $\frac{5}{8}$ $\frac{1}{8}$

4) $\frac{3}{12}$ $\frac{3}{10}$

5) $\frac{2}{6}$ $\frac{3}{4}$

6) $\frac{3}{8}$ $\frac{4}{8}$

7) $\frac{3}{12}$ $\frac{3}{8}$

8) $\frac{6}{12}$ $\frac{2}{8}$

9) $\frac{5}{6}$ $\frac{3}{6}$

10) $\frac{5}{8}$ $\frac{5}{3}$

11) $\frac{7}{12}$ $\frac{4}{6}$

12) $\frac{4}{5}$ $\frac{1}{5}$

13) $\frac{1}{6}$ $\frac{1}{4}$

14) $\frac{4}{8}$ $\frac{2}{3}$

15) $\frac{2}{5}$ $\frac{4}{5}$

16) $\frac{5}{6}$ $\frac{5}{4}$

17) $\frac{1}{10}$ $\frac{7}{12}$

18) $\frac{2}{3}$ $\frac{1}{3}$

19) $\frac{2}{3}$ $\frac{2}{10}$

20) $\frac{4}{5}$ $\frac{4}{12}$

Answers

Ex. <

1. _____
2. _____
3. _____
4. _____
5. _____
6. _____
7. _____
8. _____
9. _____
10. _____
11. _____
12. _____
13. _____
14. _____
15. _____
16. _____
17. _____
18. _____
19. _____
20. _____

1-10	95	90	85	80	75	70	65	60	55	50
11-20	45	40	35	30	25	20	15	10	5	0

Comparing Fractions (Numeric) Name: **Answer Key**

Compare using '>' , '<' or '='.

Ex) $\frac{1}{4} < \frac{2}{4}$

1) $\frac{9}{12} < \frac{9}{4}$

2) $\frac{2}{5} < \frac{10}{12}$

3) $\frac{5}{8} > \frac{1}{8}$

4) $\frac{3}{12} < \frac{3}{10}$

5) $\frac{2}{6} < \frac{3}{4}$

6) $\frac{3}{8} < \frac{4}{8}$

7) $\frac{3}{12} < \frac{3}{8}$

8) $\frac{6}{12} > \frac{2}{8}$

9) $\frac{5}{6} > \frac{3}{6}$

10) $\frac{5}{8} < \frac{5}{3}$

11) $\frac{7}{12} < \frac{4}{6}$

12) $\frac{4}{5} > \frac{1}{5}$

13) $\frac{1}{6} < \frac{1}{4}$

14) $\frac{4}{8} < \frac{2}{3}$

15) $\frac{2}{5} < \frac{4}{5}$

16) $\frac{5}{6} < \frac{5}{4}$

17) $\frac{1}{10} < \frac{7}{12}$

18) $\frac{2}{3} > \frac{1}{3}$

19) $\frac{2}{3} > \frac{2}{10}$

20) $\frac{4}{5} > \frac{4}{12}$

Answers

Ex. <
1. <
2. <
3. >
4. <
5. <
6. <
7. <
8. >
9. >
10. <
11. <
12. >
13. <
14. <
15. <
16. <
17. <
18. >
19. >
20. >

1-10	95	90	85	80	75	70	65	60	55	50
11-20	45	40	35	30	25	20	15	10	5	0

Comparing Fractions (Numeric) Name:

Compare using '>' , '<' or '='.

Ex) $\frac{1}{5} < \frac{4}{5}$

1) $\frac{3}{12} \quad \frac{3}{10}$

2) $\frac{2}{3} \quad \frac{1}{4}$

3) $\frac{1}{6} \quad \frac{5}{6}$

4) $\frac{7}{8} \quad \frac{7}{6}$

5) $\frac{1}{5} \quad \frac{1}{6}$

6) $\frac{2}{6} \quad \frac{5}{6}$

7) $\frac{3}{5} \quad \frac{3}{4}$

8) $\frac{6}{10} \quad \frac{2}{5}$

9) $\frac{5}{8} \quad \frac{3}{8}$

10) $\frac{1}{12} \quad \frac{1}{4}$

11) $\frac{2}{3} \quad \frac{3}{12}$

12) $\frac{10}{12} \quad \frac{2}{12}$

13) $\frac{2}{4} \quad \frac{2}{12}$

14) $\frac{2}{6} \quad \frac{2}{12}$

15) $\frac{4}{5} \quad \frac{1}{5}$

16) $\frac{2}{5} \quad \frac{2}{10}$

17) $\frac{3}{12} \quad \frac{2}{4}$

18) $\frac{2}{8} \quad \frac{1}{8}$

19) $\frac{8}{10} \quad \frac{8}{3}$

20) $\frac{1}{4} \quad \frac{3}{5}$

Answers

Ex. <

1. _____
2. _____
3. _____
4. _____
5. _____
6. _____
7. _____
8. _____
9. _____
10. _____
11. _____
12. _____
13. _____
14. _____
15. _____
16. _____
17. _____
18. _____
19. _____
20. _____

1-10	95	90	85	80	75	70	65	60	55	50
11-20	45	40	35	30	25	20	15	10	5	0

Comparing Fractions (Numeric) Name: **Answer Key**

Compare using '>' , '<' or '='.

Ex) $\frac{1}{5} < \frac{4}{5}$

1) $\frac{3}{12} < \frac{3}{10}$

2) $\frac{2}{3} > \frac{1}{4}$

3) $\frac{1}{6} < \frac{5}{6}$

4) $\frac{7}{8} < \frac{7}{6}$

5) $\frac{1}{5} > \frac{1}{6}$

6) $\frac{2}{6} < \frac{5}{6}$

7) $\frac{3}{5} < \frac{3}{4}$

8) $\frac{6}{10} > \frac{2}{5}$

9) $\frac{5}{8} > \frac{3}{8}$

10) $\frac{1}{12} < \frac{1}{4}$

11) $\frac{2}{3} > \frac{3}{12}$

12) $\frac{10}{12} > \frac{2}{12}$

13) $\frac{2}{4} > \frac{2}{12}$

14) $\frac{2}{6} > \frac{2}{12}$

15) $\frac{4}{5} > \frac{1}{5}$

16) $\frac{2}{5} > \frac{2}{10}$

17) $\frac{3}{12} < \frac{2}{4}$

18) $\frac{2}{8} > \frac{1}{8}$

19) $\frac{8}{10} < \frac{8}{3}$

20) $\frac{1}{4} < \frac{3}{5}$

Answers

Ex. <
1. <
2. >
3. <
4. <
5. >
6. <
7. <
8. >
9. >
10. <
11. >
12. >
13. >
14. >
15. >
16. >
17. <
18. >
19. <
20. <

1-10	95	90	85	80	75	70	65	60	55	50
11-20	45	40	35	30	25	20	15	10	5	0

Comparing Fractions (Numeric) Name:

Compare using '>' , '<' or '='.

Ex) $\frac{1}{8} < \frac{6}{8}$

1) $\frac{5}{10}$ $\frac{5}{3}$

2) $\frac{1}{5}$ $\frac{5}{6}$

3) $\frac{4}{8}$ $\frac{3}{8}$

4) $\frac{2}{6}$ $\frac{2}{10}$

5) $\frac{2}{5}$ $\frac{2}{3}$

6) $\frac{5}{12}$ $\frac{4}{12}$

7) $\frac{2}{3}$ $\frac{2}{5}$

8) $\frac{6}{8}$ $\frac{4}{5}$

9) $\frac{3}{8}$ $\frac{4}{8}$

10) $\frac{3}{4}$ $\frac{3}{10}$

11) $\frac{2}{4}$ $\frac{3}{8}$

12) $\frac{3}{10}$ $\frac{4}{10}$

13) $\frac{5}{10}$ $\frac{5}{4}$

14) $\frac{3}{5}$ $\frac{1}{3}$

15) $\frac{1}{3}$ $\frac{2}{3}$

16) $\frac{1}{10}$ $\frac{1}{5}$

17) $\frac{9}{10}$ $\frac{6}{12}$

18) $\frac{1}{10}$ $\frac{9}{10}$

19) $\frac{6}{8}$ $\frac{6}{6}$

20) $\frac{1}{10}$ $\frac{2}{5}$

Answers

Ex. <

1. _____
2. _____
3. _____
4. _____
5. _____
6. _____
7. _____
8. _____
9. _____
10. _____
11. _____
12. _____
13. _____
14. _____
15. _____
16. _____
17. _____
18. _____
19. _____
20. _____

1-10	95	90	85	80	75	70	65	60	55	50
11-20	45	40	35	30	25	20	15	10	5	0

Comparing Fractions (Numeric) Name: **Answer Key**

Compare using '>' , '<' or '='.

Ex) $\frac{1}{8} < \frac{6}{8}$

1) $\frac{5}{10} < \frac{5}{3}$

2) $\frac{1}{5} < \frac{5}{6}$

3) $\frac{4}{8} > \frac{3}{8}$

4) $\frac{2}{6} > \frac{2}{10}$

5) $\frac{2}{5} < \frac{2}{3}$

6) $\frac{5}{12} > \frac{4}{12}$

7) $\frac{2}{3} > \frac{2}{5}$

8) $\frac{6}{8} < \frac{4}{5}$

9) $\frac{3}{8} < \frac{4}{8}$

10) $\frac{3}{4} > \frac{3}{10}$

11) $\frac{2}{4} > \frac{3}{8}$

12) $\frac{3}{10} < \frac{4}{10}$

13) $\frac{5}{10} < \frac{5}{4}$

14) $\frac{3}{5} > \frac{1}{3}$

15) $\frac{1}{3} < \frac{2}{3}$

16) $\frac{1}{10} < \frac{1}{5}$

17) $\frac{9}{10} > \frac{6}{12}$

18) $\frac{1}{10} < \frac{9}{10}$

19) $\frac{6}{8} < \frac{6}{6}$

20) $\frac{1}{10} < \frac{2}{5}$

Answers

Ex. <
1. <
2. <
3. >
4. >
5. <
6. >
7. >
8. <
9. <
10. >
11. >
12. <
13. <
14. >
15. <
16. <
17. >
18. <
19. <
20. <

1-10	95	90	85	80	75	70	65	60	55	50
11-20	45	40	35	30	25	20	15	10	5	0

Comparing Fractions (Numeric) Name:

Compare using '>' , '<' or '='.

Ex) $\frac{2}{12}$ > $\frac{1}{12}$

1) $\frac{5}{12}$ $\frac{5}{5}$

2) $\frac{1}{4}$ $\frac{1}{8}$

3) $\frac{2}{5}$ $\frac{3}{5}$

4) $\frac{1}{4}$ $\frac{1}{5}$

5) $\frac{3}{6}$ $\frac{3}{4}$

6) $\frac{9}{10}$ $\frac{4}{10}$

7) $\frac{4}{12}$ $\frac{4}{6}$

8) $\frac{8}{10}$ $\frac{2}{3}$

9) $\frac{8}{10}$ $\frac{5}{10}$

10) $\frac{3}{12}$ $\frac{3}{10}$

11) $\frac{1}{8}$ $\frac{6}{10}$

12) $\frac{2}{3}$ $\frac{1}{3}$

13) $\frac{3}{5}$ $\frac{3}{10}$

14) $\frac{2}{5}$ $\frac{1}{6}$

15) $\frac{2}{8}$ $\frac{6}{8}$

16) $\frac{3}{5}$ $\frac{3}{6}$

17) $\frac{11}{12}$ $\frac{2}{3}$

18) $\frac{8}{12}$ $\frac{2}{12}$

19) $\frac{5}{10}$ $\frac{5}{12}$

20) $\frac{2}{4}$ $\frac{3}{5}$

Answers

Ex. >

1. _____
2. _____
3. _____
4. _____
5. _____
6. _____
7. _____
8. _____
9. _____
10. _____
11. _____
12. _____
13. _____
14. _____
15. _____
16. _____
17. _____
18. _____
19. _____
20. _____

1-10	95	90	85	80	75	70	65	60	55	50
11-20	45	40	35	30	25	20	15	10	5	0

Comparing Fractions (Numeric) Name: **Answer Key**

Compare using '>' , '<' or '='.

Ex) $\frac{2}{12} > \frac{1}{12}$

1) $\frac{5}{12} < \frac{5}{5}$

2) $\frac{1}{4} > \frac{1}{8}$

3) $\frac{2}{5} < \frac{3}{5}$

4) $\frac{1}{4} > \frac{1}{5}$

5) $\frac{3}{6} < \frac{3}{4}$

6) $\frac{9}{10} > \frac{4}{10}$

7) $\frac{4}{12} < \frac{4}{6}$

8) $\frac{8}{10} > \frac{2}{3}$

9) $\frac{8}{10} > \frac{5}{10}$

10) $\frac{3}{12} < \frac{3}{10}$

11) $\frac{1}{8} < \frac{6}{10}$

12) $\frac{2}{3} > \frac{1}{3}$

13) $\frac{3}{5} > \frac{3}{10}$

14) $\frac{2}{5} > \frac{1}{6}$

15) $\frac{2}{8} < \frac{6}{8}$

16) $\frac{3}{5} > \frac{3}{6}$

17) $\frac{11}{12} > \frac{2}{3}$

18) $\frac{8}{12} > \frac{2}{12}$

19) $\frac{5}{10} > \frac{5}{12}$

20) $\frac{2}{4} < \frac{3}{5}$

Answers

Ex. >
1. <
2. >
3. <
4. >
5. <
6. >
7. <
8. >
9. >
10. <
11. <
12. >
13. >
14. >
15. <
16. >
17. >
18. >
19. >
20. <

1-10	95	90	85	80	75	70	65	60	55	50
11-20	45	40	35	30	25	20	15	10	5	0

Comparing Fractions (Numeric) Name:

Compare using '>' , '<' or '='.

Ex) $\frac{3}{5}$ > $\frac{2}{5}$

1) $\frac{1}{3}$ $\frac{1}{5}$

2) $\frac{2}{3}$ $\frac{7}{10}$

3) $\frac{3}{4}$ $\frac{1}{4}$

4) $\frac{4}{6}$ $\frac{4}{5}$

5) $\frac{8}{12}$ $\frac{4}{10}$

6) $\frac{8}{10}$ $\frac{7}{10}$

7) $\frac{4}{6}$ $\frac{4}{4}$

8) $\frac{2}{12}$ $\frac{1}{4}$

9) $\frac{8}{10}$ $\frac{2}{10}$

10) $\frac{3}{5}$ $\frac{3}{12}$

11) $\frac{1}{5}$ $\frac{1}{3}$

12) $\frac{1}{4}$ $\frac{3}{4}$

13) $\frac{1}{6}$ $\frac{1}{4}$

14) $\frac{1}{8}$ $\frac{4}{10}$

15) $\frac{5}{12}$ $\frac{2}{12}$

16) $\frac{3}{6}$ $\frac{3}{3}$

17) $\frac{6}{12}$ $\frac{3}{5}$

18) $\frac{6}{10}$ $\frac{5}{10}$

19) $\frac{8}{10}$ $\frac{8}{8}$

20) $\frac{4}{12}$ $\frac{6}{8}$

Answers

Ex. >

1. _____
2. _____
3. _____
4. _____
5. _____
6. _____
7. _____
8. _____
9. _____
10. _____
11. _____
12. _____
13. _____
14. _____
15. _____
16. _____
17. _____
18. _____
19. _____
20. _____

1-10	95	90	85	80	75	70	65	60	55	50
11-20	45	40	35	30	25	20	15	10	5	0

Comparing Fractions (Numeric) Name: **Answer Key**

Compare using '>' , '<' or '='.

Ex) $\frac{3}{5} > \frac{2}{5}$

1) $\frac{1}{3} > \frac{1}{5}$

2) $\frac{2}{3} < \frac{7}{10}$

3) $\frac{3}{4} > \frac{1}{4}$

4) $\frac{4}{6} < \frac{4}{5}$

5) $\frac{8}{12} > \frac{4}{10}$

6) $\frac{8}{10} > \frac{7}{10}$

7) $\frac{4}{6} < \frac{4}{4}$

8) $\frac{2}{12} < \frac{1}{4}$

9) $\frac{8}{10} > \frac{2}{10}$

10) $\frac{3}{5} > \frac{3}{12}$

11) $\frac{1}{5} < \frac{1}{3}$

12) $\frac{1}{4} < \frac{3}{4}$

13) $\frac{1}{6} < \frac{1}{4}$

14) $\frac{1}{8} < \frac{4}{10}$

15) $\frac{5}{12} > \frac{2}{12}$

16) $\frac{3}{6} < \frac{3}{3}$

17) $\frac{6}{12} < \frac{3}{5}$

18) $\frac{6}{10} > \frac{5}{10}$

19) $\frac{8}{10} < \frac{8}{8}$

20) $\frac{4}{12} < \frac{6}{8}$

Answers

Ex. >
1. >
2. <
3. >
4. <
5. >
6. >
7. <
8. <
9. >
10. >
11. <
12. <
13. <
14. <
15. >
16. <
17. <
18. >
19. <
20. <

1-10	95	90	85	80	75	70	65	60	55	50
11-20	45	40	35	30	25	20	15	10	5	0

Comparing Fractions (Numeric) Name:

Compare using '>' , '<' or '='.

Ex) $\frac{2}{8} < \frac{3}{8}$

1) $\frac{1}{4}$ $\frac{1}{12}$

2) $\frac{2}{5}$ $\frac{2}{4}$

3) $\frac{2}{5}$ $\frac{1}{5}$

4) $\frac{9}{12}$ $\frac{9}{4}$

5) $\frac{2}{3}$ $\frac{3}{8}$

6) $\frac{3}{4}$ $\frac{2}{4}$

7) $\frac{3}{6}$ $\frac{3}{8}$

8) $\frac{2}{6}$ $\frac{10}{12}$

9) $\frac{4}{6}$ $\frac{5}{6}$

10) $\frac{10}{12}$ $\frac{10}{3}$

11) $\frac{5}{8}$ $\frac{4}{5}$

12) $\frac{9}{12}$ $\frac{6}{12}$

13) $\frac{3}{6}$ $\frac{3}{12}$

14) $\frac{3}{5}$ $\frac{6}{10}$

15) $\frac{3}{12}$ $\frac{1}{12}$

16) $\frac{4}{8}$ $\frac{4}{5}$

17) $\frac{2}{4}$ $\frac{5}{8}$

18) $\frac{3}{6}$ $\frac{4}{6}$

19) $\frac{1}{3}$ $\frac{1}{12}$

20) $\frac{10}{12}$ $\frac{6}{10}$

Answers

Ex. <

1. _____
2. _____
3. _____
4. _____
5. _____
6. _____
7. _____
8. _____
9. _____
10. _____
11. _____
12. _____
13. _____
14. _____
15. _____
16. _____
17. _____
18. _____
19. _____
20. _____

1-10	95	90	85	80	75	70	65	60	55	50
11-20	45	40	35	30	25	20	15	10	5	0

Comparing Fractions (Numeric) Name: **Answer Key**

Compare using '>' , '<' or '='.

Ex) $\frac{2}{8} < \frac{3}{8}$

1) $\frac{1}{4} > \frac{1}{12}$

2) $\frac{2}{5} < \frac{2}{4}$

3) $\frac{2}{5} > \frac{1}{5}$

4) $\frac{9}{12} < \frac{9}{4}$

5) $\frac{2}{3} > \frac{3}{8}$

6) $\frac{3}{4} > \frac{2}{4}$

7) $\frac{3}{6} > \frac{3}{8}$

8) $\frac{2}{6} < \frac{10}{12}$

9) $\frac{4}{6} < \frac{5}{6}$

10) $\frac{10}{12} < \frac{10}{3}$

11) $\frac{5}{8} < \frac{4}{5}$

12) $\frac{9}{12} > \frac{6}{12}$

13) $\frac{3}{6} > \frac{3}{12}$

14) $\frac{3}{5} = \frac{6}{10}$

15) $\frac{3}{12} > \frac{1}{12}$

16) $\frac{4}{8} < \frac{4}{5}$

17) $\frac{2}{4} < \frac{5}{8}$

18) $\frac{3}{6} < \frac{4}{6}$

19) $\frac{1}{3} > \frac{1}{12}$

20) $\frac{10}{12} > \frac{6}{10}$

Answers

Ex. <

1. >

2. <

3. >

4. <

5. >

6. >

7. >

8. <

9. <

10. <

11. <

12. >

13. >

14. =

15. >

16. <

17. <

18. <

19. >

20. >

1-10	95	90	85	80	75	70	65	60	55	50
11-20	45	40	35	30	25	20	15	10	5	0

Comparing Fractions (Numeric) Name:

Compare using '>' , '<' or '='.

Ex) $\frac{1}{6} < \frac{3}{6}$

1) $\frac{8}{10} \quad \frac{8}{6}$

2) $\frac{4}{5} \quad \frac{5}{8}$

3) $\frac{1}{10} \quad \frac{6}{10}$

4) $\frac{7}{12} \quad \frac{7}{5}$

5) $\frac{2}{3} \quad \frac{3}{5}$

6) $\frac{2}{5} \quad \frac{1}{5}$

7) $\frac{1}{8} \quad \frac{1}{4}$

8) $\frac{8}{12} \quad \frac{1}{5}$

9) $\frac{3}{4} \quad \frac{2}{4}$

10) $\frac{1}{3} \quad \frac{1}{5}$

11) $\frac{2}{3} \quad \frac{1}{5}$

12) $\frac{2}{8} \quad \frac{6}{8}$

13) $\frac{2}{6} \quad \frac{2}{5}$

14) $\frac{2}{3} \quad \frac{10}{12}$

15) $\frac{4}{5} \quad \frac{2}{5}$

16) $\frac{2}{4} \quad \frac{2}{10}$

17) $\frac{1}{10} \quad \frac{1}{3}$

18) $\frac{7}{8} \quad \frac{2}{8}$

19) $\frac{3}{6} \quad \frac{3}{3}$

20) $\frac{2}{10} \quad \frac{4}{8}$

Answers

Ex. <

1. _____
2. _____
3. _____
4. _____
5. _____
6. _____
7. _____
8. _____
9. _____
10. _____
11. _____
12. _____
13. _____
14. _____
15. _____
16. _____
17. _____
18. _____
19. _____
20. _____

1-10	95	90	85	80	75	70	65	60	55	50
11-20	45	40	35	30	25	20	15	10	5	0

Comparing Fractions (Numeric) Name: **Answer Key**

Compare using '>' , '<' or '='.

Ex) $\frac{1}{6} < \frac{3}{6}$

1) $\frac{8}{10} < \frac{8}{6}$

2) $\frac{4}{5} > \frac{5}{8}$

3) $\frac{1}{10} < \frac{6}{10}$

4) $\frac{7}{12} < \frac{7}{5}$

5) $\frac{2}{3} > \frac{3}{5}$

6) $\frac{2}{5} > \frac{1}{5}$

7) $\frac{1}{8} < \frac{1}{4}$

8) $\frac{8}{12} > \frac{1}{5}$

9) $\frac{3}{4} > \frac{2}{4}$

10) $\frac{1}{3} > \frac{1}{5}$

11) $\frac{2}{3} > \frac{1}{5}$

12) $\frac{2}{8} < \frac{6}{8}$

13) $\frac{2}{6} < \frac{2}{5}$

14) $\frac{2}{3} < \frac{10}{12}$

15) $\frac{4}{5} > \frac{2}{5}$

16) $\frac{2}{4} > \frac{2}{10}$

17) $\frac{1}{10} < \frac{1}{3}$

18) $\frac{7}{8} > \frac{2}{8}$

19) $\frac{3}{6} < \frac{3}{3}$

20) $\frac{2}{10} < \frac{4}{8}$

Answers

Ex. <
1. <
2. >
3. <
4. <
5. >
6. >
7. <
8. >
9. >
10. >
11. >
12. <
13. <
14. <
15. >
16. >
17. <
18. >
19. <
20. <

1-10	95	90	85	80	75	70	65	60	55	50
11-20	45	40	35	30	25	20	15	10	5	0