Counting Shapes

Name:

**Count the number of shapes shown.**

1) 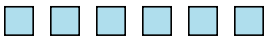

2) 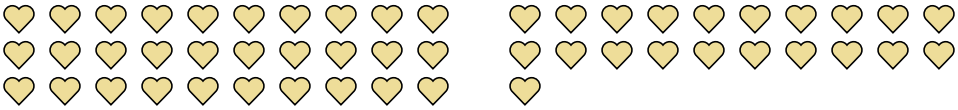

3) 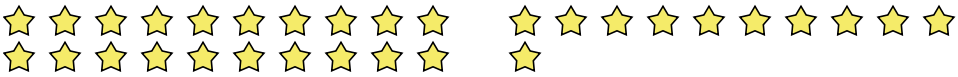

4) 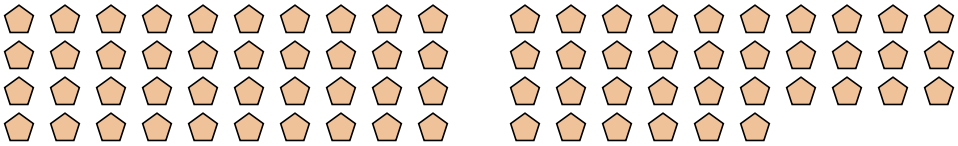

5) 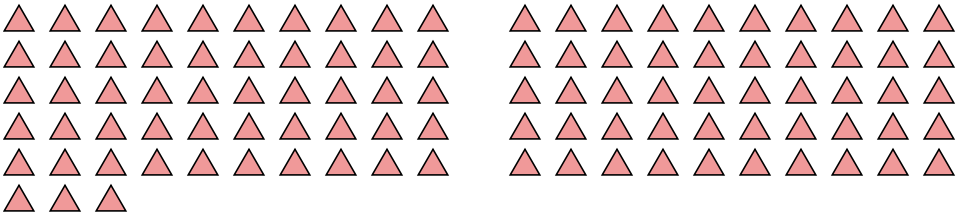

**Answers**

1. _____

2. _____

3. _____

4. _____

5. _____



| 1-5 | 80 | 60 | 40 | 20 | 0 |
|---|---|---|---|---|---|

Counting Shapes

Name: **Answer Key**

**Count the number of shapes shown.**

1) 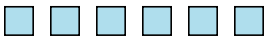

2) 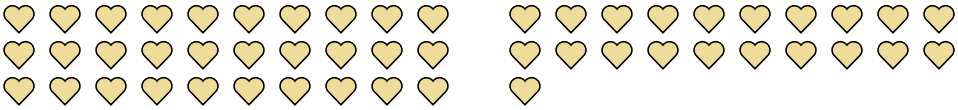

3) 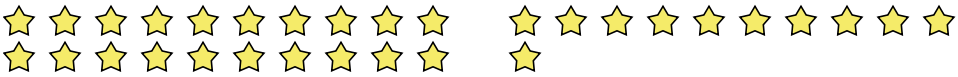

4) 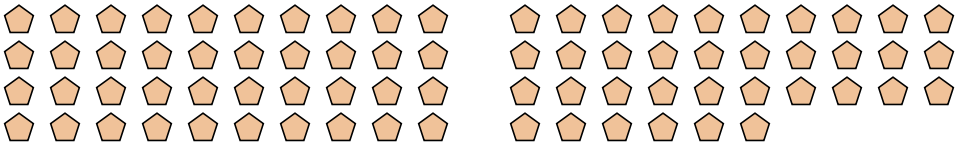

5) 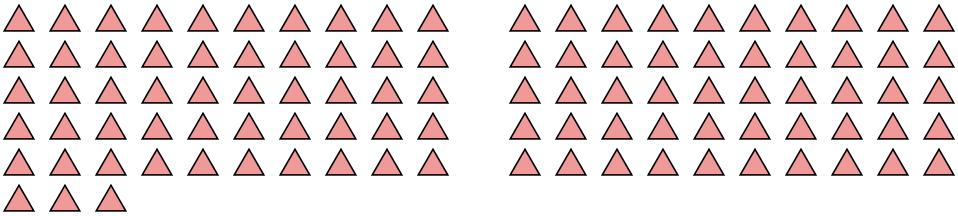

**Answers**

1. **6**
2. **51**
3. **31**
4. **76**
5. **103**



| 1-5 | 80 | 60 | 40 | 20 | 0 |
|---|---|---|---|---|---|