Estimating Capacity (Metric) Name:

Determine which letter best represents the volume.

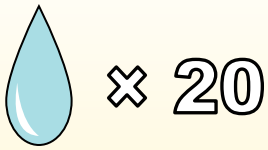

Milliliter

A milliliter is equal to about 20 drops of water.

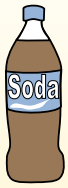

Liter

Many large soda bottles are either 1 or 2 liters.
1 Liter = 1,000 Milliliters

1)

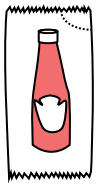

Ketchup in a packet
A. 1 milliliter
B. 50 milliliters
C. 1 liter
D. 500 milliliters

2)

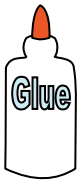

Glue in a bottle
A. 120 milliliters
B. 3 milliliters
C. 2 liters
D. 5 liters

3)

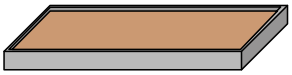

Flour in a pan of brownies
A. 3 liters
B. 10 milliliters
C. 16 liters
D. 0.5 liters

4)

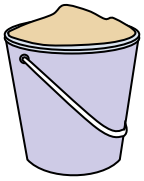

Sand in a pail
A. 1 milliliter
B. 20 liters
C. 4 liters
D. 4 milliliters

5)

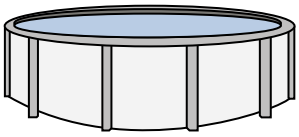

Water in a pool
A. 12000 milliliters
B. 800 liters
C. 12000 liters
D. 800 milliliters

6)

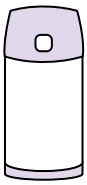

Liquid in a thermos
A. 440 milliliters
B. 20 liters
C. 3 liters
D. 20 milliliters

7)

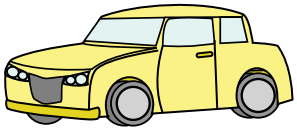

Gas tank in a car
A. 15 milliliters
B. 60 liters
C. 3 liters
D. 70 milliliters

8)

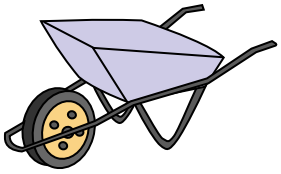

Sand a wheel barrow holds
A. 50 milliliters
B. 170 liters
C. 500 milliliters
D. 3 liters

9)

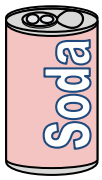

Soda in a can
A. 350 liters
B. 2 liters
C. 2 milliliters
D. 350 milliliters

Answers

1. _____
2. _____
3. _____
4. _____
5. _____
6. _____
7. _____
8. _____
9. _____

1-9	89	78	67	56	44	33	22	11	0

Estimating Capacity (Metric) Name: **Answer Key**

Determine which letter best represents the volume.

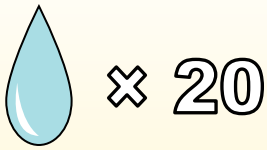

Milliliter

A milliliter is equal to about 20 drops of water.

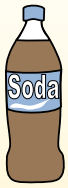

Liter

Many large soda bottles are either 1 or 2 liters.
1 Liter = 1,000 Milliliters

1)

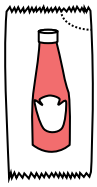

Ketchup in a packet
A. 1 milliliter
B. 50 milliliters
C. 1 liter
D. 500 milliliters

2)

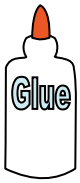

Glue in a bottle
A. 120 milliliters
B. 3 milliliters
C. 2 liters
D. 5 liters

3)

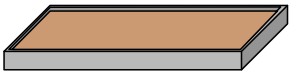

Flour in a pan of brownies
A. 3 liters
B. 10 milliliters
C. 16 liters
D. 0.5 liters

4)

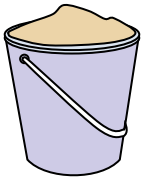

Sand in a pail
A. 1 milliliter
B. 20 liters
C. 4 liters
D. 4 milliliters

5)

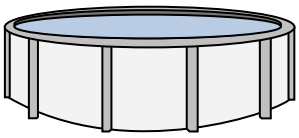

Water in a pool
A. 12000 milliliters
B. 800 liters
C. 12000 liters
D. 800 milliliters

6)

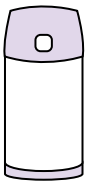

Liquid in a thermos
A. 440 milliliters
B. 20 liters
C. 3 liters
D. 20 milliliters

7)

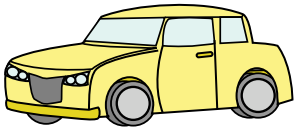

Gas tank in a car
A. 15 milliliters
B. 60 liters
C. 3 liters
D. 70 milliliters

8)

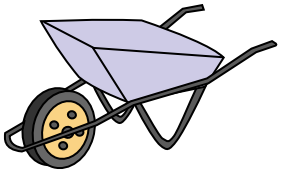

Sand a wheel barrow holds
A. 50 milliliters
B. 170 liters
C. 500 milliliters
D. 3 liters

9)

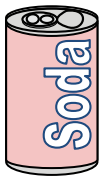

Soda in a can
A. 350 liters
B. 2 liters
C. 2 milliliters
D. 350 milliliters

Answers

1. A
2. A
3. D
4. C
5. C
6. A
7. B
8. B
9. D

1-9	89	78	67	56	44	33	22	11	0