Estimating Capacity (American) Name:

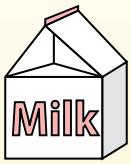

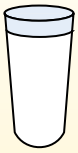

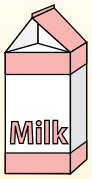

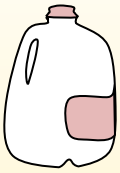

Determine which letter best represents the volume.

Cup	Pint	Quart	Gallon
A cup is about the amount of milk you get from the cafeteria.	A pint is about the amount you get in a large glass. 1 pint = 2 cups	A quart is about the amount you get in a large milk container. 1 quart = 2 pints	A gallon is the amount that comes in the large plastic container. 1 gallon = 4 quarts

1)

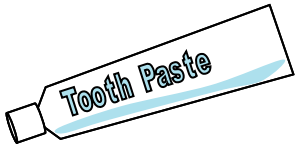

Toothpaste in a tube
A. 0.5 cups
B. 0.5 gallons
C. 5 quarts
D. 5 grams

2)

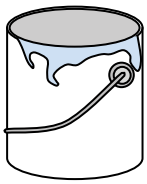

Paint in a can
A. 0.5 pints
B. 3 fluid ounces
C. 1 gallon
D. 1 cup

3)

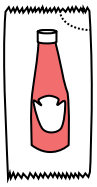

Ketchup in a packet
A. 2 quarts
B. less than 1 cup
C. 1.5 pints
D. 0.5 gallons

4)

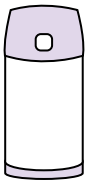

Liquid in a thermos
A. 1 gallon
B. 1 cup
C. 2 pounds
D. 4 quarts

5)

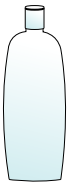

Shampoo in a bottle
A. 2 pints
B. 0.5 gallons
C. 100 cups
D. 1 cup

6)

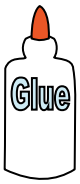

Glue in a bottle
A. 0.5 cups
B. 2 quarts
C. 1 pint
D. 3 gallons

7)

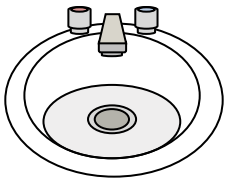

Water in bathroom sink
A. 2 gallons
B. 2 fluid ounces
C. 2 pints
D. 2 cups

8)

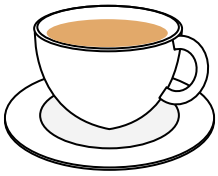

Liquid in a tea cup
A. 1 cup
B. 1 gallon
C. 1 quart
D. 1 pint

9)

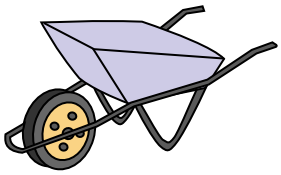

Sand a wheel barrow holds
A. 45 gallons
B. 1000 grams
C. 4 cups
D. 8 quarts

Answers

1. _____
2. _____
3. _____
4. _____
5. _____
6. _____
7. _____
8. _____
9. _____

1-9	89	78	67	56	44	33	22	11	0

Estimating Capacity (American) Name: **Answer Key**

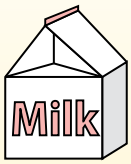

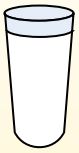

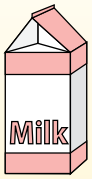

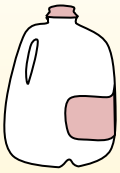

Determine which letter best represents the volume.

Cup	Pint	Quart	Gallon
A cup is about the amount of milk you get from the cafeteria.	A pint is about the amount you get in a large glass. 1 pint = 2 cups	A quart is about the amount you get in a large milk container. 1 quart = 2 pints	A gallon is the amount that comes in the large plastic container. 1 gallon = 4 quarts

1)

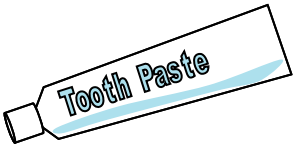

Toothpaste in a tube
A. 0.5 cups
B. 0.5 gallons
C. 5 quarts
D. 5 grams

2)

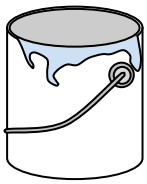

Paint in a can
A. 0.5 pints
B. 3 fluid ounces
C. 1 gallon
D. 1 cup

3)

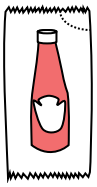

Ketchup in a packet
A. 2 quarts
B. less than 1 cup
C. 1.5 pints
D. 0.5 gallons

4)

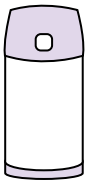

Liquid in a thermos
A. 1 gallon
B. 1 cup
C. 2 pounds
D. 4 quarts

5)

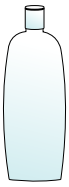

Shampoo in a bottle
A. 2 pints
B. 0.5 gallons
C. 100 cups
D. 1 cup

6)

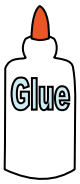

Glue in a bottle
A. 0.5 cups
B. 2 quarts
C. 1 pint
D. 3 gallons

7)

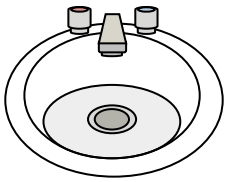

Water in bathroom sink
A. 2 gallons
B. 2 fluid ounces
C. 2 pints
D. 2 cups

8)

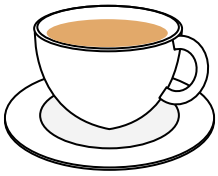

Liquid in a tea cup
A. 1 cup
B. 1 gallon
C. 1 quart
D. 1 pint

9)

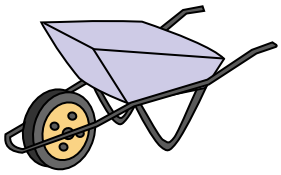

Sand a wheel barrow holds
A. 45 gallons
B. 1000 grams
C. 4 cups
D. 8 quarts

Answers

1. A
2. C
3. B
4. B
5. A
6. A
7. A
8. A
9. A

1-9	89	78	67	56	44	33	22	11	0