Determining Area with Square Units Name:

Determine the area. Each SVGREPLACE = 1 square unit (u^2).

1) 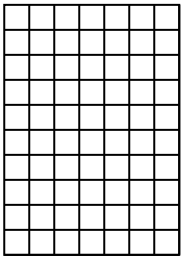

2) 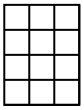

3) 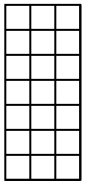

4) 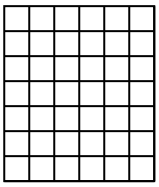

5) 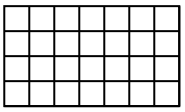

6) 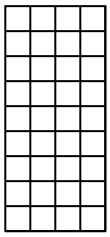

7) 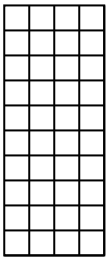

8) 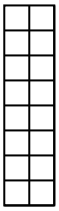

9) 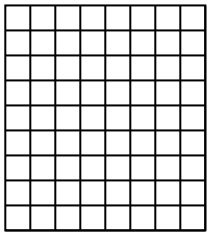

10) 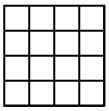

11) 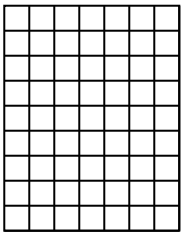

12) 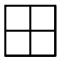

13) 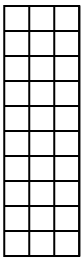

14) 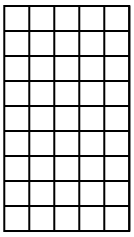

15) 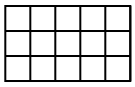

Answers

1. _____
2. _____
3. _____
4. _____
5. _____
6. _____
7. _____
8. _____
9. _____
10. _____
11. _____
12. _____
13. _____
14. _____
15. _____

1-10	93	87	80	73	67	60	53	47	40	33
11-15	27	20	13	7	0					

Determining Area with Square Units

Name: **Answer Key**

Determine the area. Each SVGREPLACE = 1 square unit (u^2).

1) 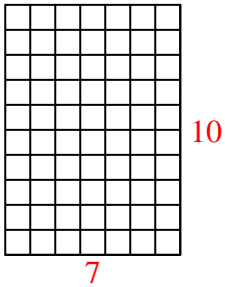

2) 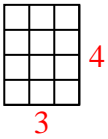

3) 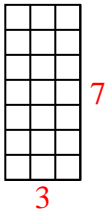

4) 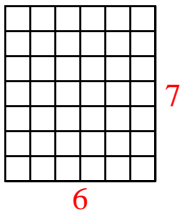

5) 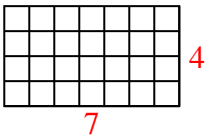

6) 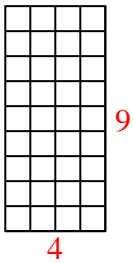

7) 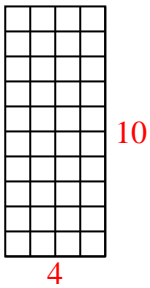

8) 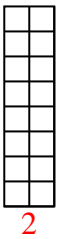

9) 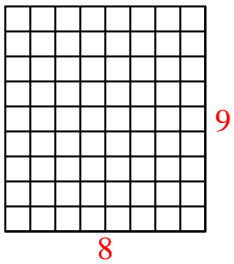

10) 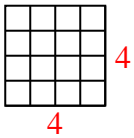

11) 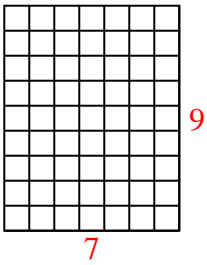

12) 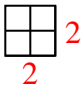

13) 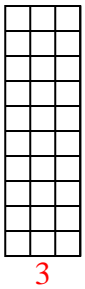

14) 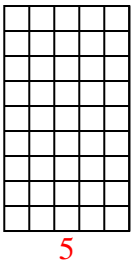

15) 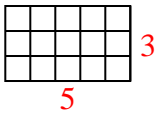

Answers

1. **70 u^2**
2. **12 u^2**
3. **21 u^2**
4. **42 u^2**
5. **28 u^2**
6. **36 u^2**
7. **40 u^2**
8. **16 u^2**
9. **72 u^2**
10. **16 u^2**
11. **63 u^2**
12. **4 u^2**
13. **30 u^2**
14. **45 u^2**
15. **15 u^2**

1-10	93	87	80	73	67	60	53	47	40	33
11-15	27	20	13	7	0					