Creating Clocks Name:

**Draw the hour and minute hand on the clock so it represents the time shown.**

**1)**

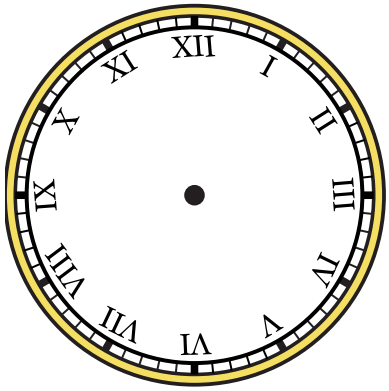

12:10

**2)** 9:35

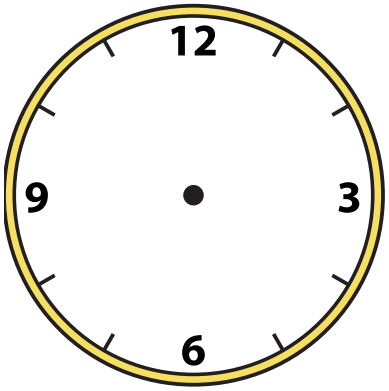


**3)** 8:50

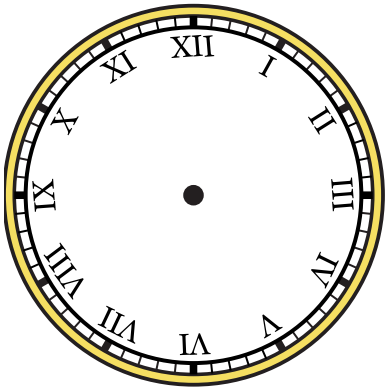


**4)** 2:50

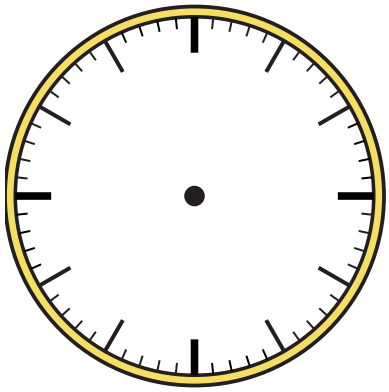

**5)**

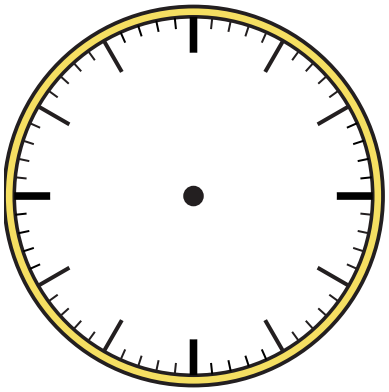

10:55

**6)** 4:40

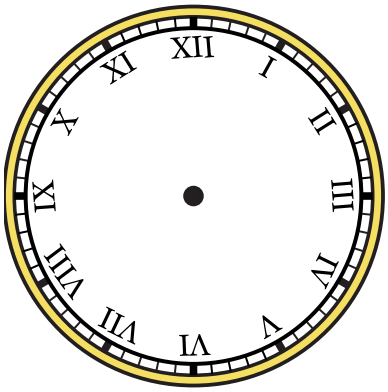


**7)** 5:50

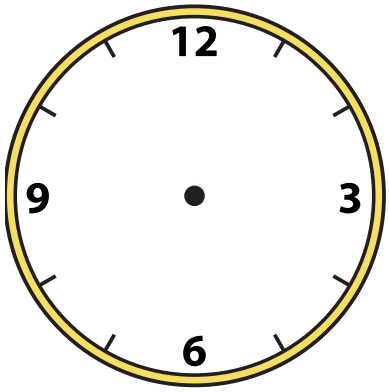


**8)**

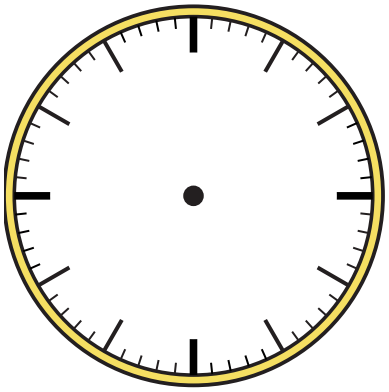

11:35

**9)** 9:45

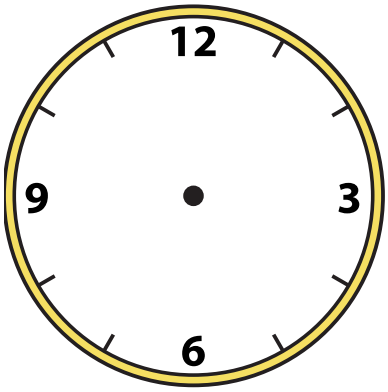

Creating Clocks Name: **Answer Key**

**Draw the hour and minute hand on the clock so it represents the time shown.**

**1)**

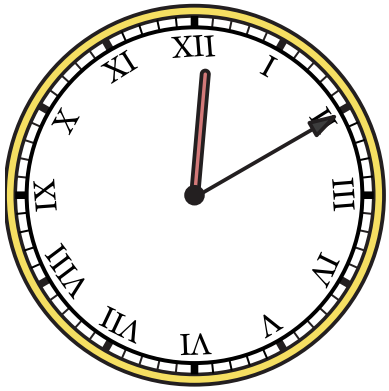

12:10

**2)** 9:35

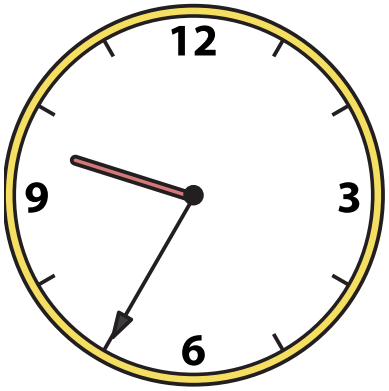


**3)** 8:50

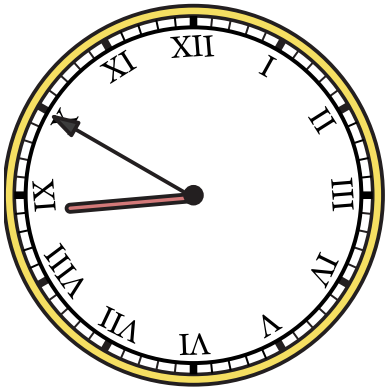


**4)** 2:50

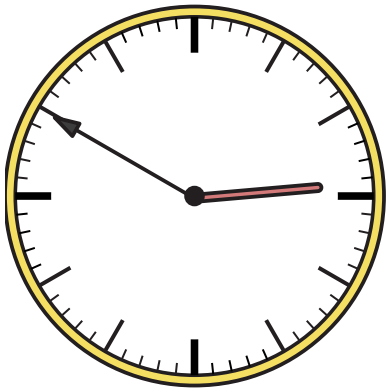

**5)**

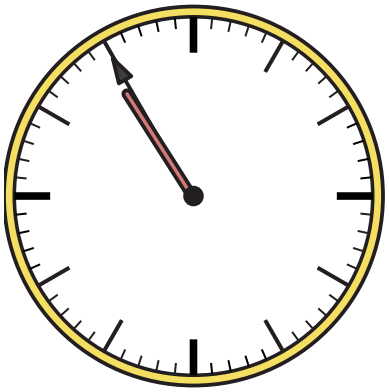

10:55

**6)** 4:40

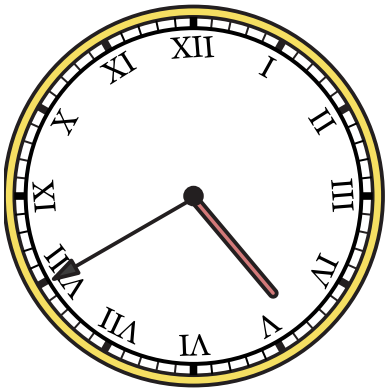


**7)** 5:50

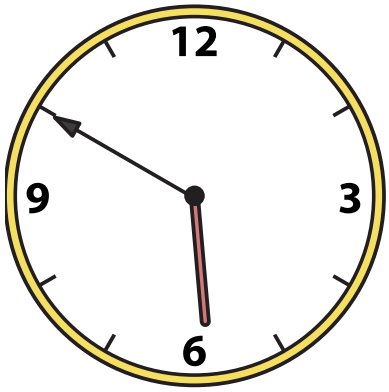


**8)**

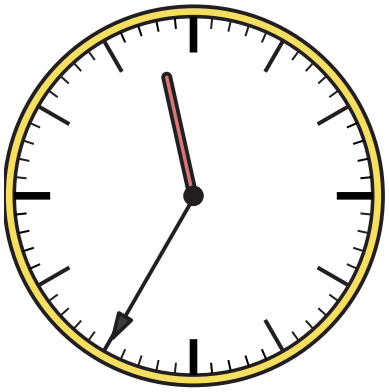

11:35

**9)** 9:45

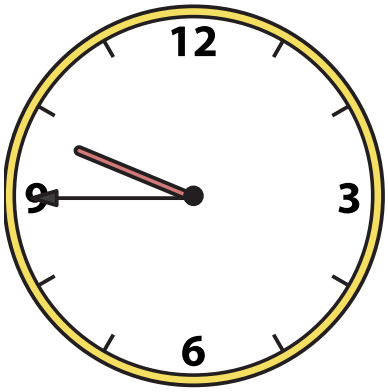




| 1-9 | 89 | 78 | 67 | 56 | 44 | 33 | 22 | 11 | 0 |
|---|---|---|---|---|---|---|---|---|---|