Determining Tally Mark Value

Name:

Determine the value of each set of tally marks.

1) 𝍸 𝍸 𝍸 𝍸 |

2) 𝍸 𝍸 𝍸 |||

3) 𝍸 𝍸 𝍸 𝍸 𝍸 𝍸 𝍸

4) 𝍸 𝍸

5) 𝍸 𝍸 𝍸 𝍸 ||||

6) 𝍸 𝍸 𝍸 𝍸 𝍸 𝍸 𝍸 ||||

7) 𝍸 𝍸 𝍸 𝍸 𝍸 ||||

8) 𝍸 𝍸 𝍸 𝍸 𝍸 𝍸 𝍸 𝍸 𝍸 |

9) 𝍸 𝍸 ||

10) 𝍸 𝍸 𝍸 𝍸 𝍸 𝍸 ||

11) 𝍸 𝍸 𝍸 ||||

12) 𝍸 𝍸 𝍸 |

13) 𝍸 |

14) 𝍸 ||||

15) 𝍸 𝍸 𝍸 𝍸 𝍸 𝍸

16) 𝍸 ||

17) 𝍸 𝍸 |

18) 𝍸 𝍸 |||

Answers

1. _____
2. _____
3. _____
4. _____
5. _____
6. _____
7. _____
8. _____
9. _____
10. _____
11. _____
12. _____
13. _____
14. _____
15. _____
16. _____
17. _____
18. _____

1-10	94	89	83	78	72	67	61	56	50	44
11-18	39	33	28	22	17	11	6	0		

Determining Tally Mark Value

Name: **Answer Key**

Determine the value of each set of tally marks.

1) 𝍸 𝍸 𝍸 𝍸 |

2) 𝍸 𝍸 𝍸 |||

3) 𝍸 𝍸 𝍸 𝍸 𝍸 𝍸 𝍸

4) 𝍸 𝍸

5) 𝍸 𝍸 𝍸 𝍸 ||||

6) 𝍸 𝍸 𝍸 𝍸 𝍸 𝍸 𝍸 ||||

7) 𝍸 𝍸 𝍸 𝍸 𝍸 ||||

8) 𝍸 𝍸 𝍸 𝍸 𝍸 𝍸 𝍸 𝍸 𝍸 |

9) 𝍸 𝍸 ||

10) 𝍸 𝍸 𝍸 𝍸 𝍸 𝍸 ||

11) 𝍸 𝍸 𝍸 ||||

12) 𝍸 𝍸 𝍸 |

13) 𝍸 |

14) 𝍸 ||||

15) 𝍸 𝍸 𝍸 𝍸 𝍸 𝍸

16) 𝍸 ||

17) 𝍸 𝍸 |

18) 𝍸 𝍸 |||

Answers

1. 21
2. 18
3. 35
4. 10
5. 24
6. 39
7. 29
8. 46
9. 12
10. 32
11. 19
12. 16
13. 6
14. 9
15. 30
16. 7
17. 11
18. 13

1-10	94	89	83	78	72	67	61	56	50	44
11-18	39	33	28	22	17	11	6	0		