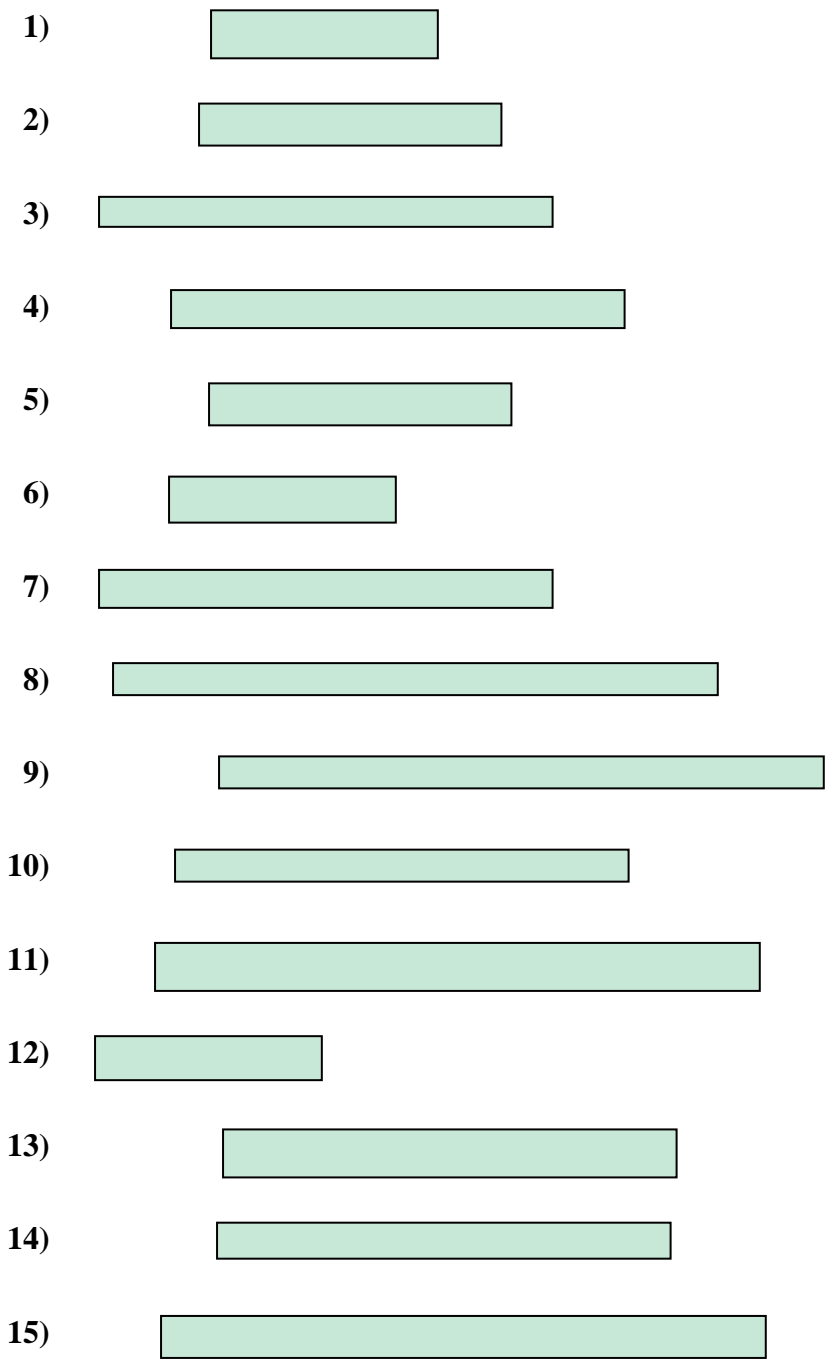

Measure each of the bars (in centimeters) and then generate a line plot based on the information.

Line Plot

Answers

1. _____
2. _____
3. _____
4. _____
5. _____
6. _____
7. _____
8. _____
9. _____
10. _____
11. _____
12. _____
13. _____
14. _____
15. _____

1-10	93	87	80	73	67	60	53	47	40	33
11-15	27	20	13	7	0					

Name: **Answer Key**

Measure each of the bars (in centimeters) and then generate a line plot based on the information.

1) 3

2) 4

3) 6

4) 6

5) 4

6) 3

7) 6

8) 8

9) 8

10) 6

11) 8

12) 3

13) 6

14) 6

15) 8

Line Plot

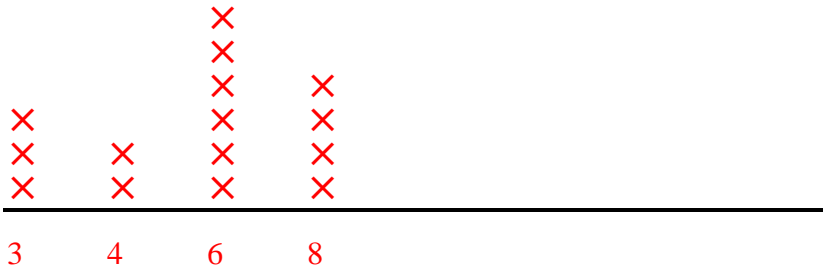

Answers

1. 3
2. 4
3. 6
4. 6
5. 4
6. 3
7. 6
8. 8
9. 8
10. 6
11. 8
12. 3
13. 6
14. 6
15. 8

1-10	93	87	80	73	67	60	53	47	40	33
11-15	27	20	13	7	0					