Writing Inequalities from a Number Line

Name:

Write an inequality to express the number line.

Ex)

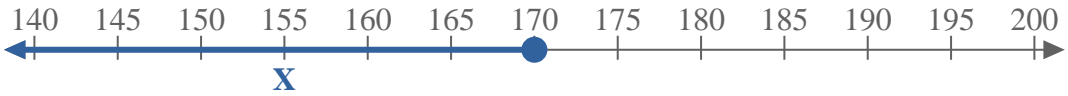

1)

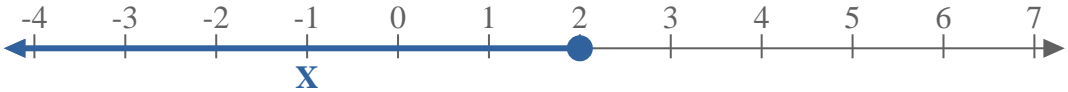

2)

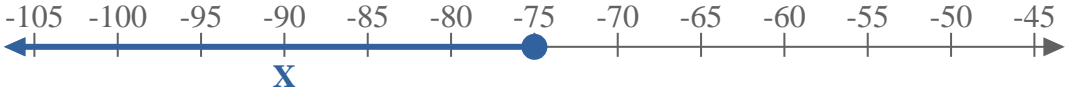

3)

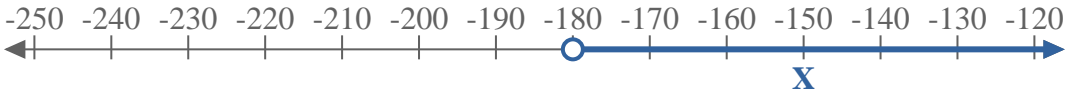

4)

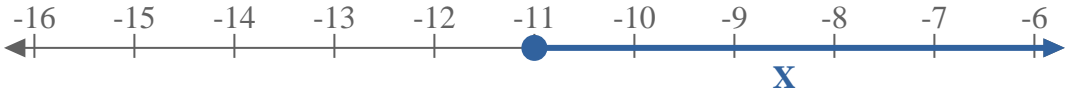

5)

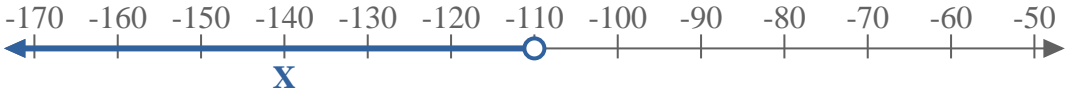

6)

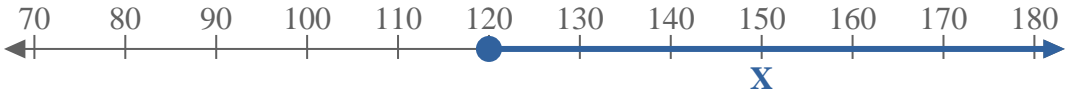

7)

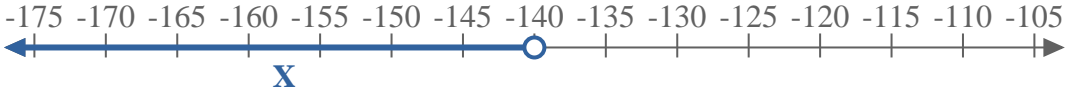

8)

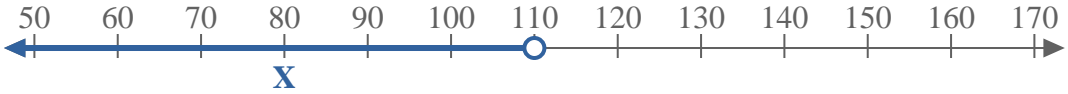

9)

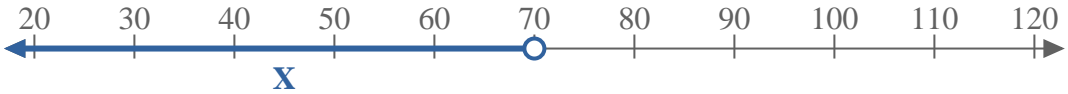

10)

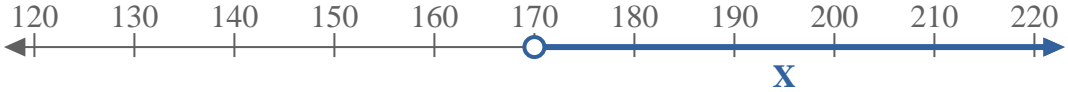

11)

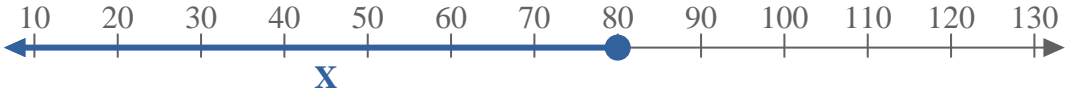

12)

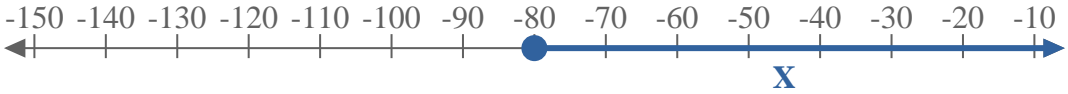

13)

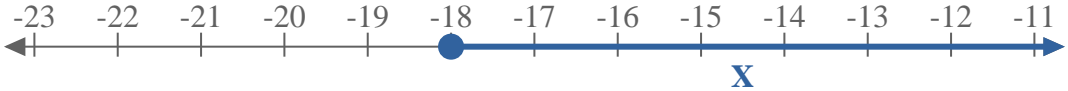

Answers

Ex. $X \leq 170$

1. _____
2. _____
3. _____
4. _____
5. _____
6. _____
7. _____
8. _____
9. _____
10. _____
11. _____
12. _____
13. _____

1-10	92	85	77	69	62	54	46	38	31	23
11-13	15	8	0							

Writing Inequalities from a Number Line

Name: **Answer Key**

Write an inequality to express the number line.

Ex)

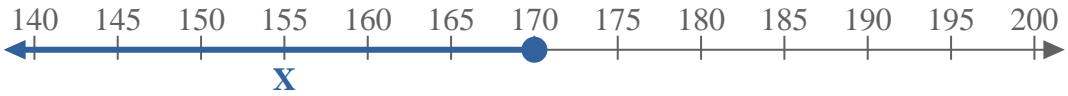

1)

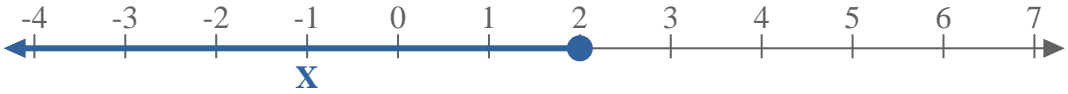

2)

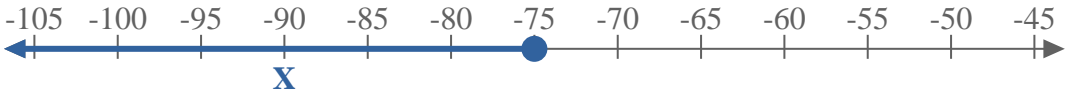

3)

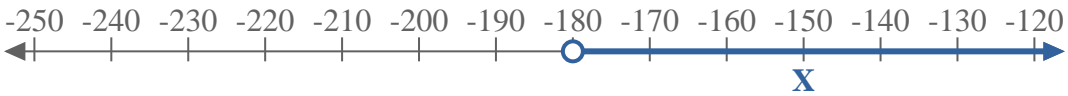

4)

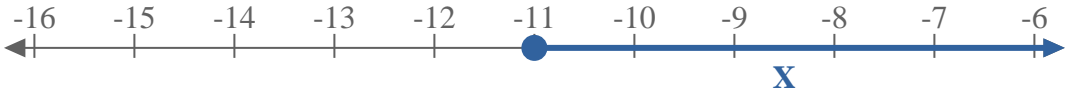

5)

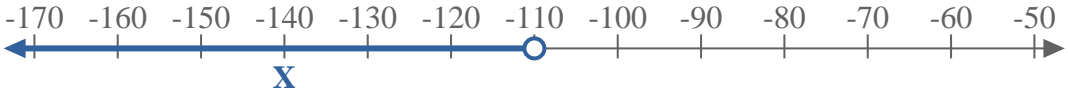

6)

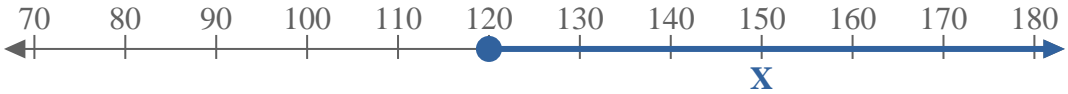

7)

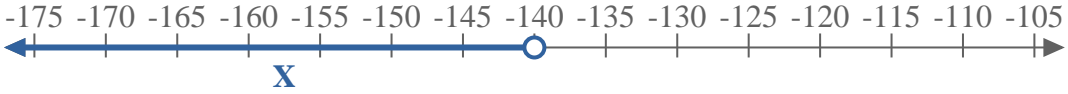

8)

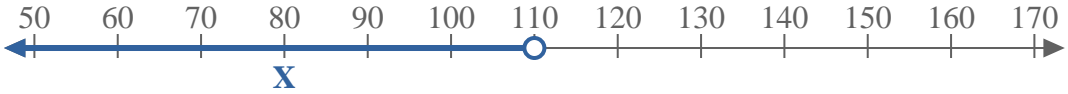

9)

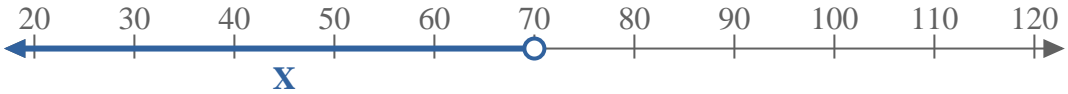

10)

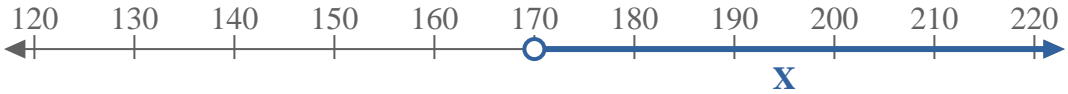

11)

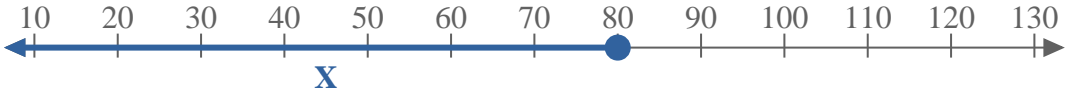

12)

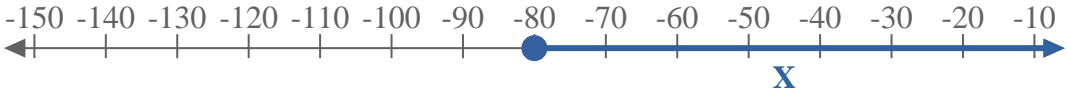

13)

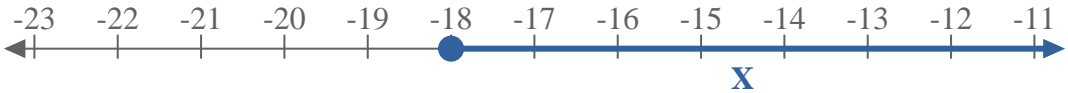

Answers

Ex.	$X \leq 170$
1.	$X \leq 2$
2.	$X \leq -75$
3.	$X > -180$
4.	$X \geq -11$
5.	$X < -110$
6.	$X \geq 120$
7.	$X < -140$
8.	$X < 110$
9.	$X < 70$
10.	$X > 170$
11.	$X \leq 80$
12.	$X \geq -80$
13.	$X \geq -18$

1-10	92	85	77	69	62	54	46	38	31	23
11-13	15	8	0							