Creating Clocks Name:

**Draw the hour and minute hand on the clock so it represents the time shown.**

**1)** 4:20

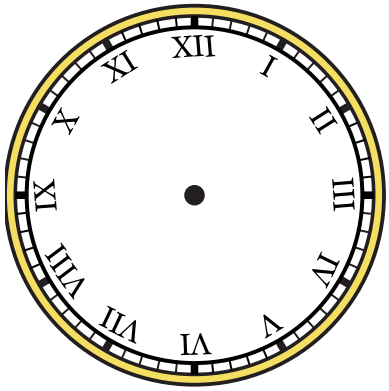


**2)**

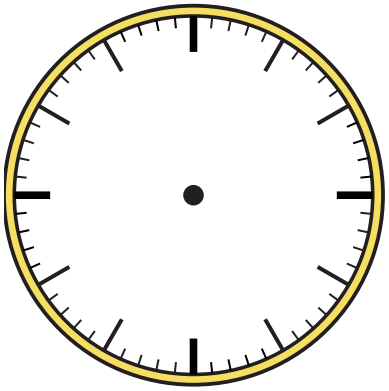

10:10

**3)** 4:55

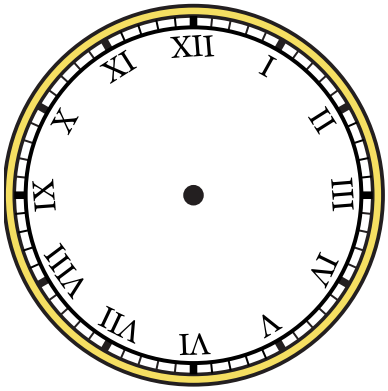


**4)** 3:05

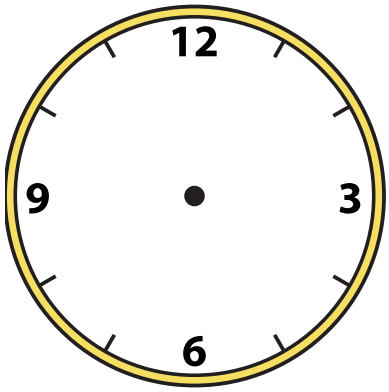


**5)** 2:45

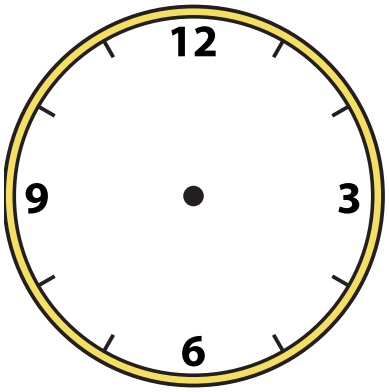


**6)**

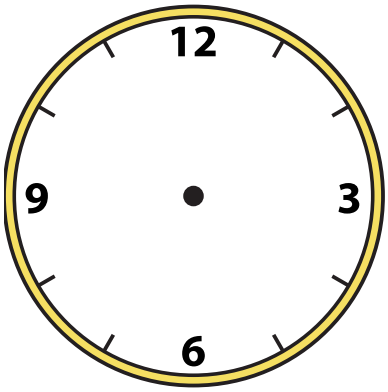

10:20

**7)**

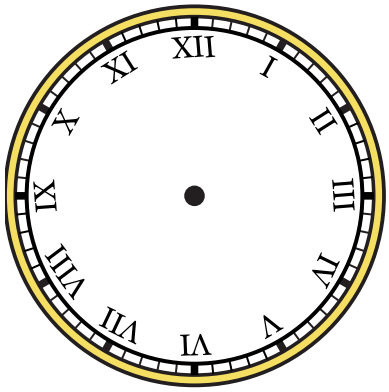

12:40

**8)**

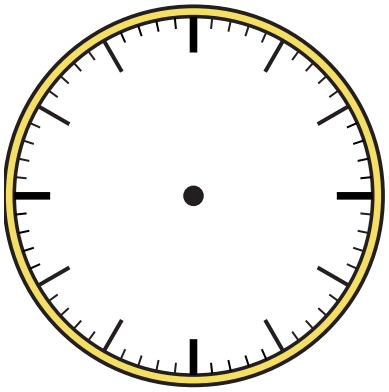

10:15

**9)** 5:15

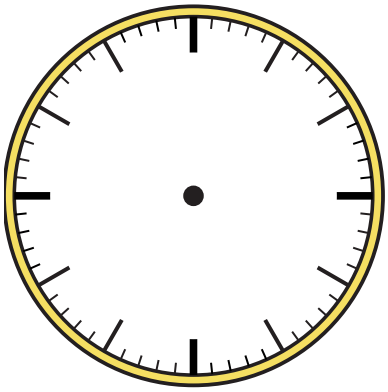

Creating Clocks

Name: **Answer Key**

**Draw the hour and minute hand on the clock so it represents the time shown.**

**1)** 4:20

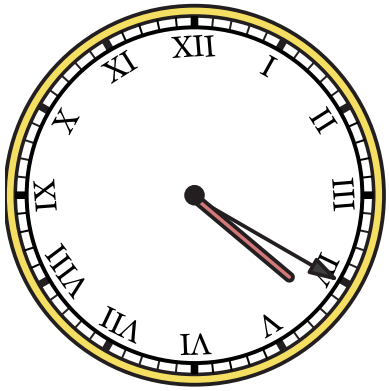


**2)**

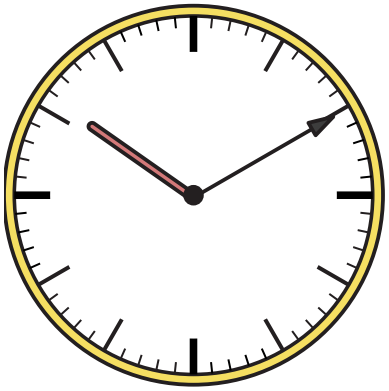

10:10

**3)** 4:55

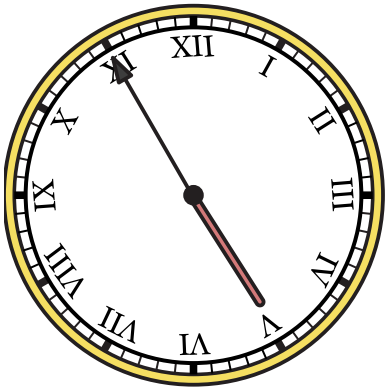


**4)** 3:05

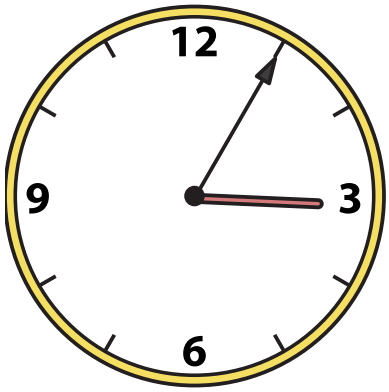


**5)** 2:45

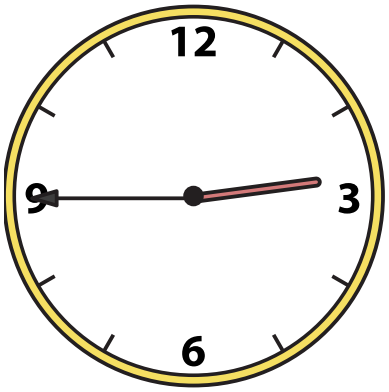


**6)**

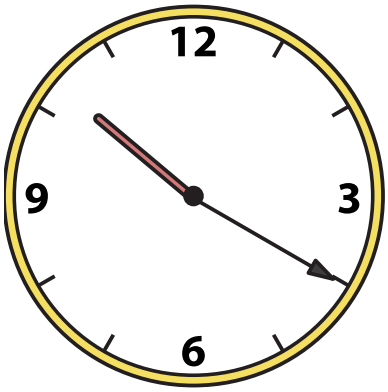

10:20

**7)**

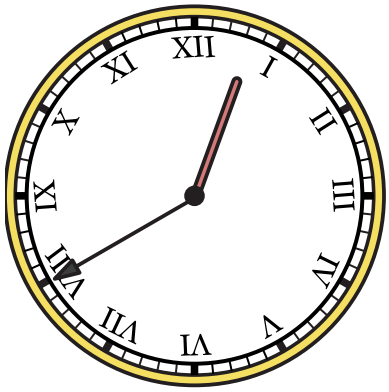

12:40

**8)**

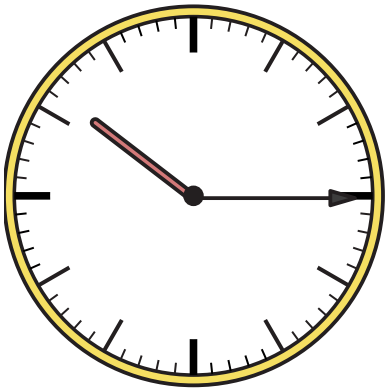

10:15

**9)** 5:15

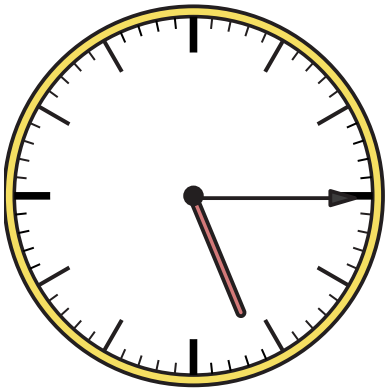