Creating Clocks Name:

Draw the hour and minute hand on the clock so it represents the time shown.

1)

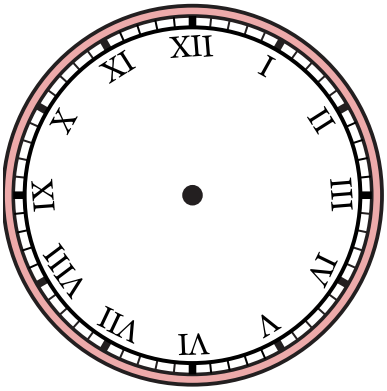

12:26

2) 1:38

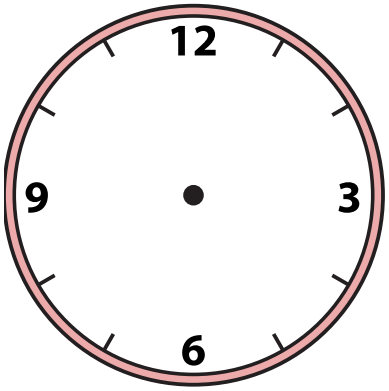

3)

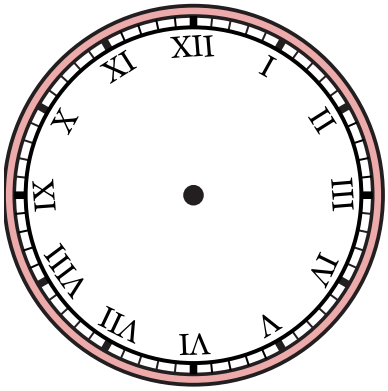

10:43

4) 8:10

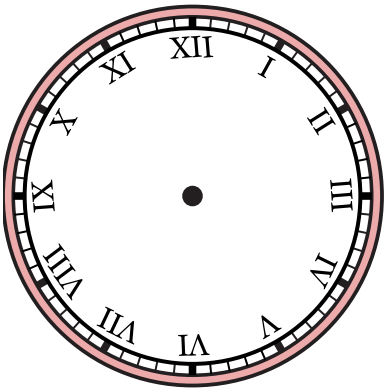

5) 8:29

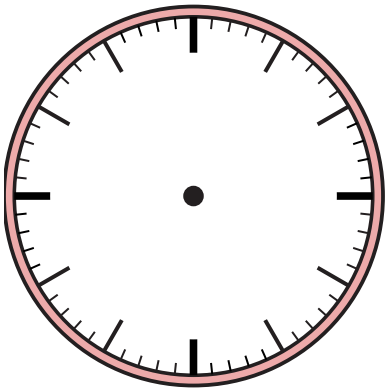

6)

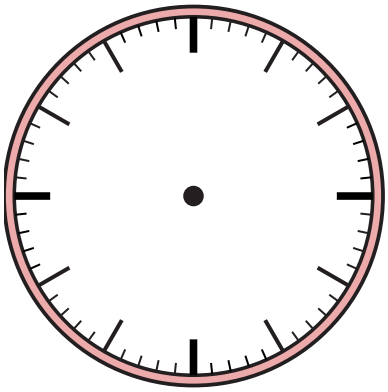

11:45

7)

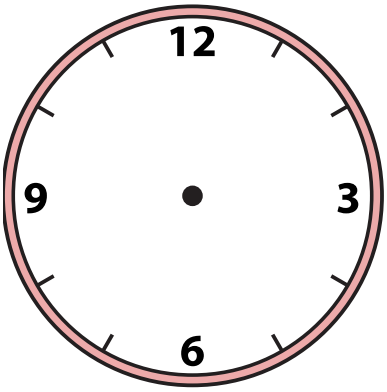

12:59

8) 5:44

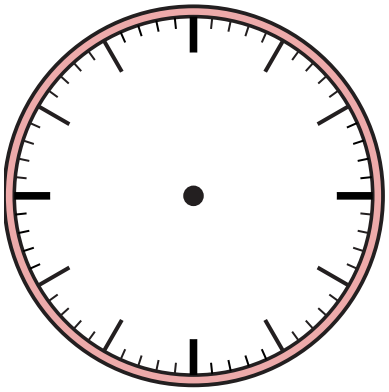

9)

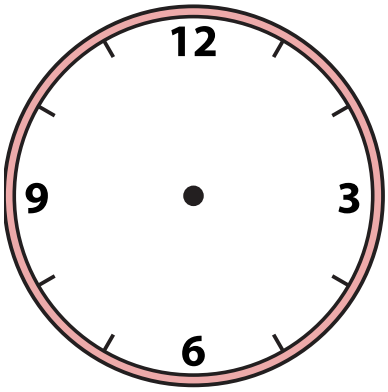

12:39

Creating Clocks Name: **Answer Key**

Draw the hour and minute hand on the clock so it represents the time shown.

1)

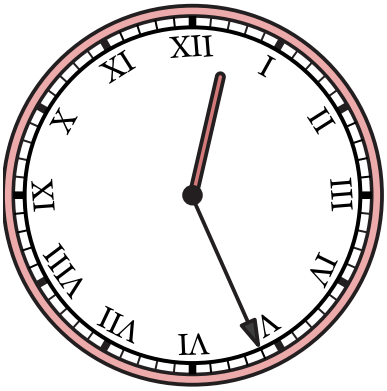

12:26

2) 1:38

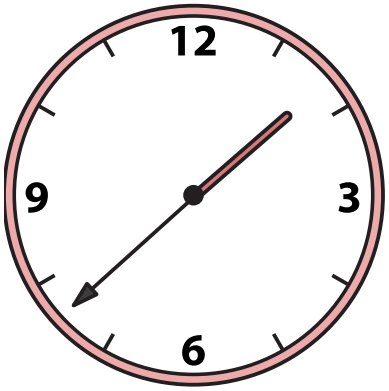

3)

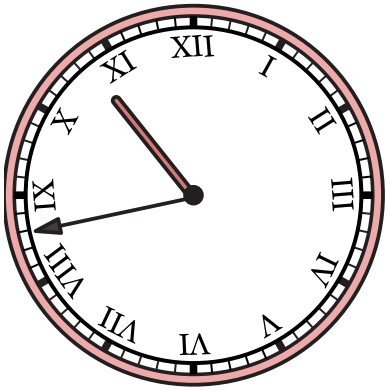

10:43

4) 8:10

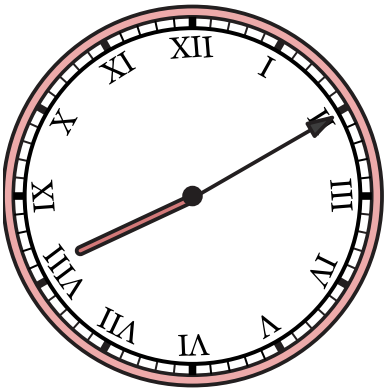

5) 8:29

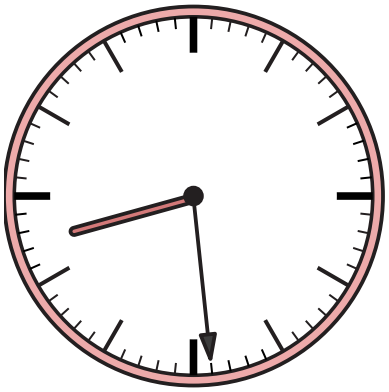

6)

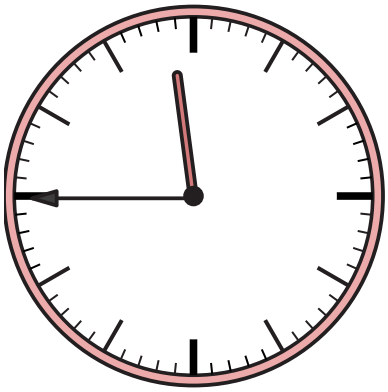

11:45

7)

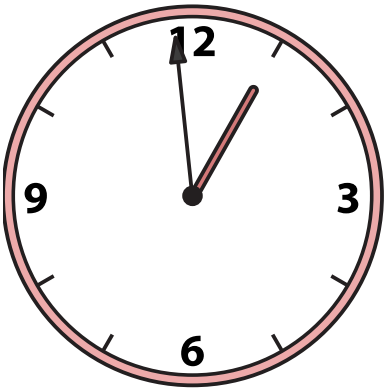

12:59

8) 5:44

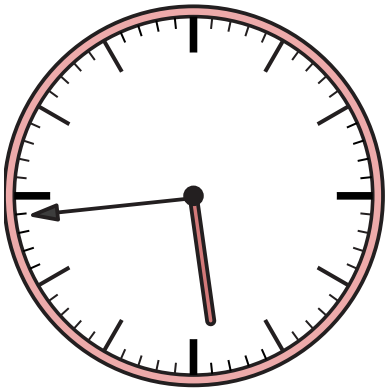

9)

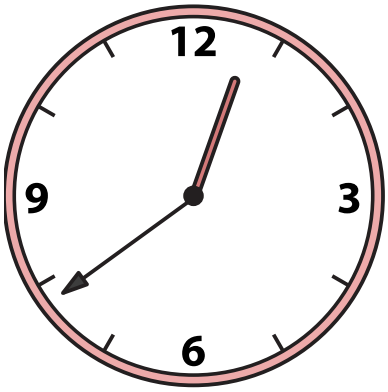

12:39