Creating Clocks Name:

**Draw the hour and minute hand on the clock so it represents the time shown.**

**1)**

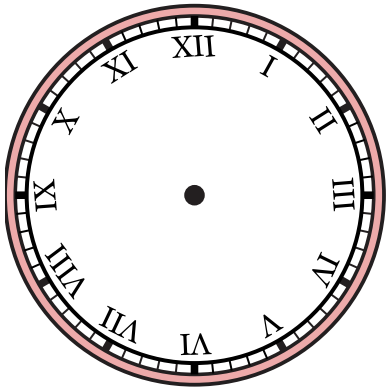

12:14

**2)** 9:35

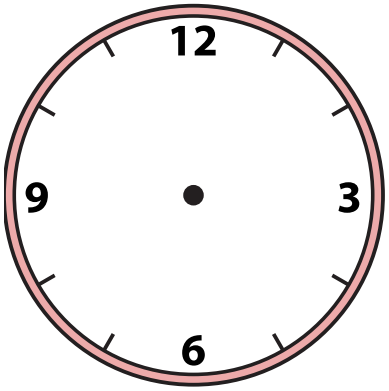


**3)** 8:53

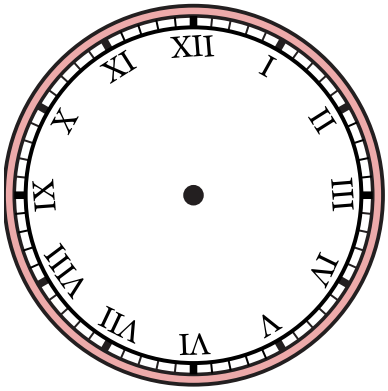


**4)** 2:53

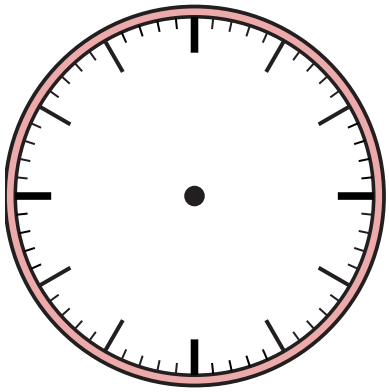

**5)**

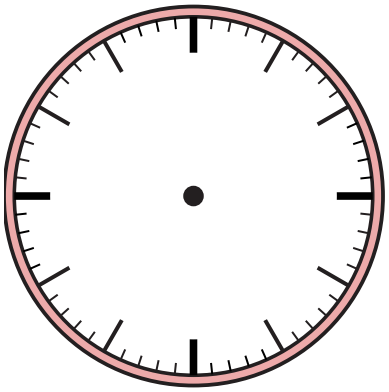

10:59

**6)** 4:43

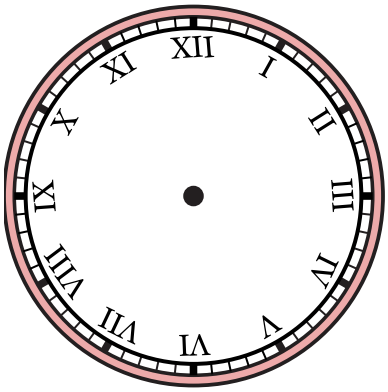


**7)** 5:53

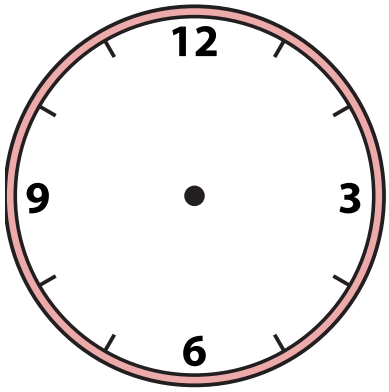


**8)**

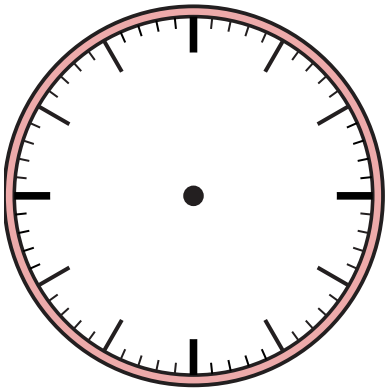

11:39

**9)** 9:46

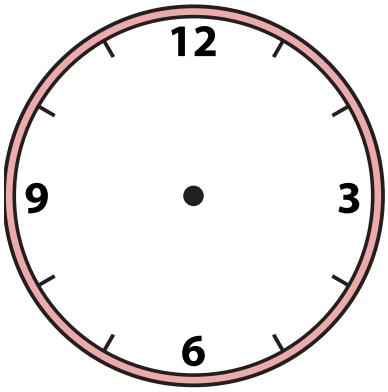

**Draw the hour and minute hand on the clock so it represents the time shown.**

**1)**

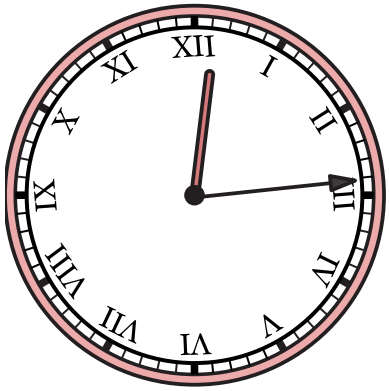

12:14

**2)** 9:35

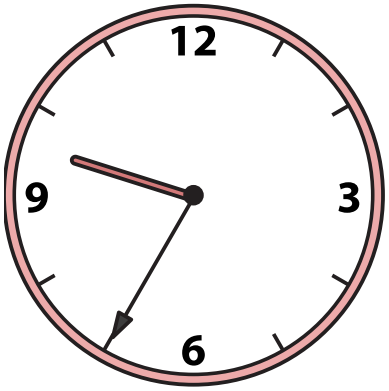


**3)** 8:53

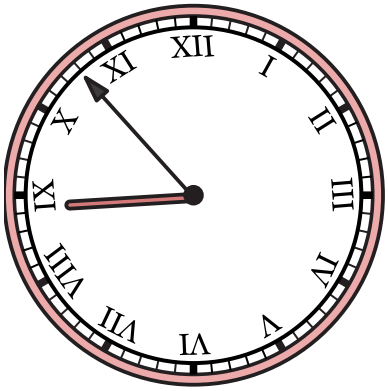


**4)** 2:53

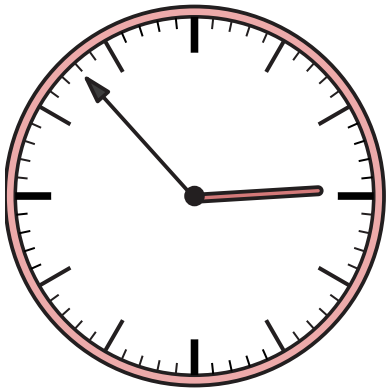

**5)**

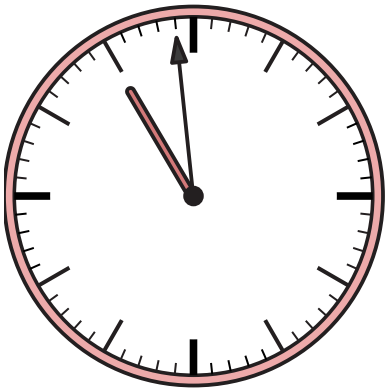

10:59

**6)** 4:43

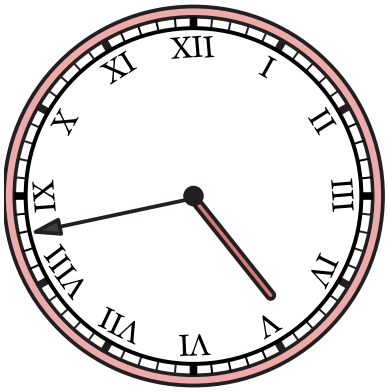


**7)** 5:53

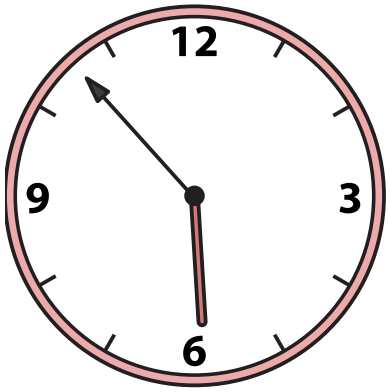


**8)**

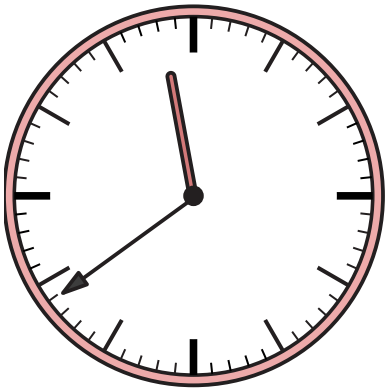

11:39

**9)** 9:46

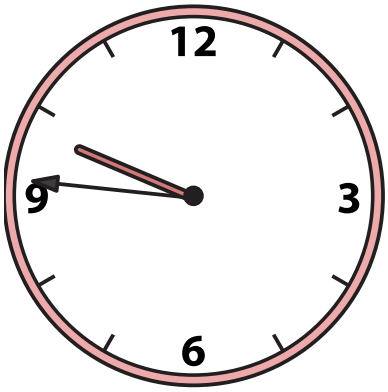




| 1-9 | 89 | 78 | 67 | 56 | 44 | 33 | 22 | 11 | 0 |
|---|---|---|---|---|---|---|---|---|---|