Creating Clocks Name:

Draw the hour and minute hand on the clock so it represents the time shown.

1)

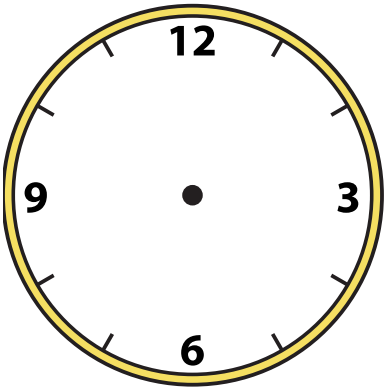

12:00

2) 5:30

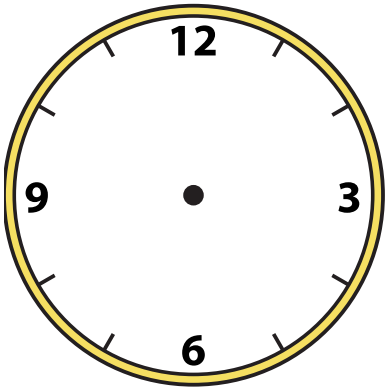

3) 8:45

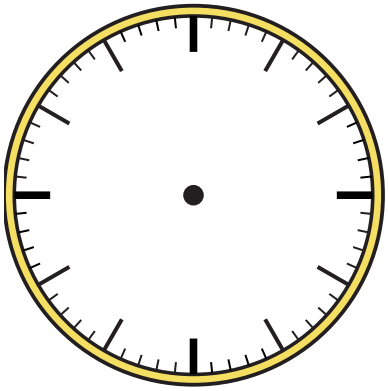

4) 7:00

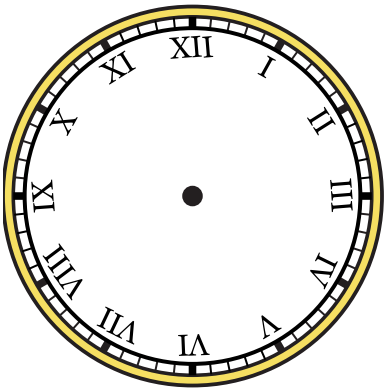

5) 4:45

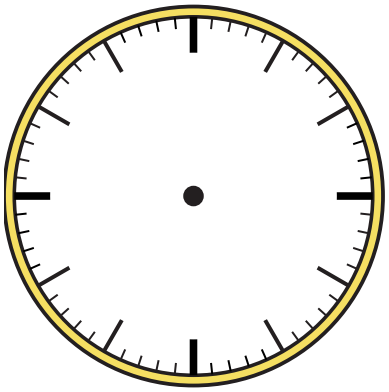

6) 9:30

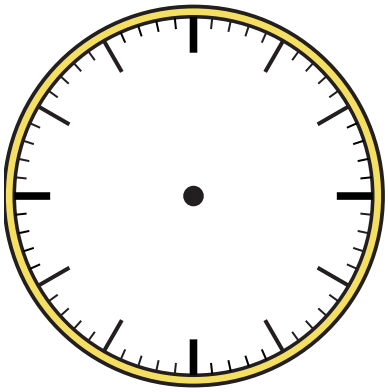

7)

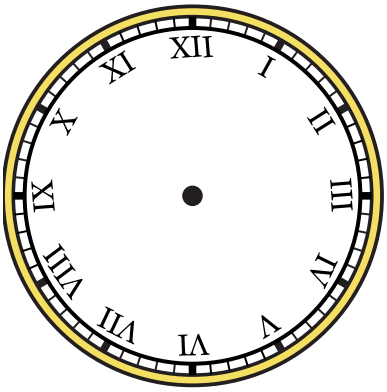

12:15

8)

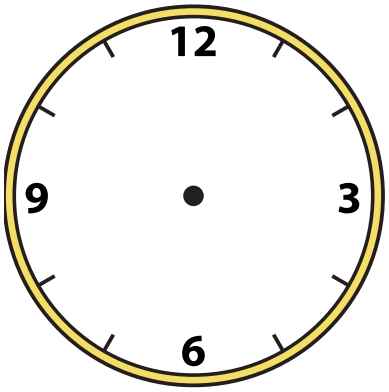

12:45

9) 8:30

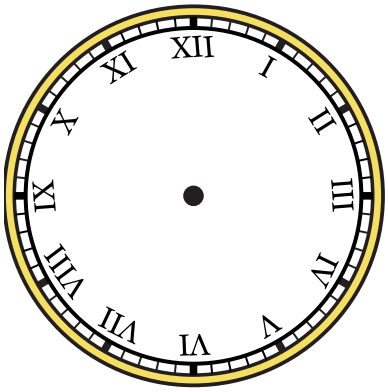

Creating Clocks Name: **Answer Key**

Draw the hour and minute hand on the clock so it represents the time shown.

1)

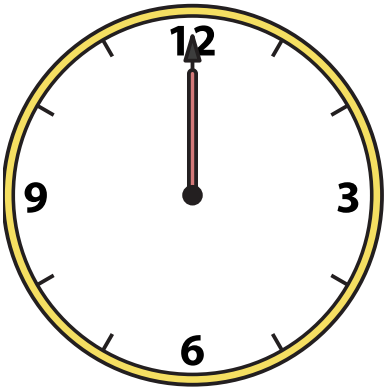

12:00

2) 5:30

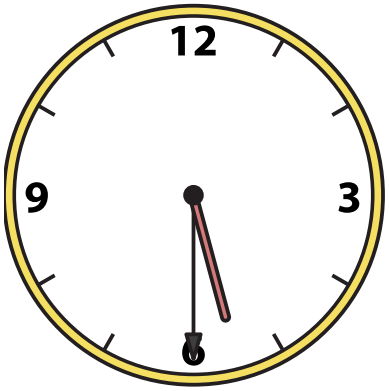

3) 8:45

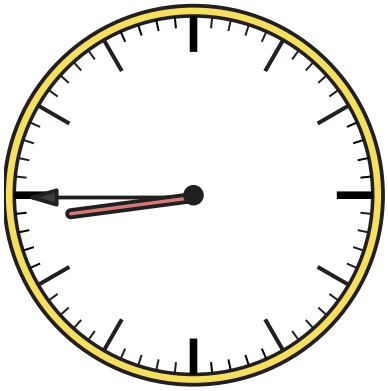

4) 7:00

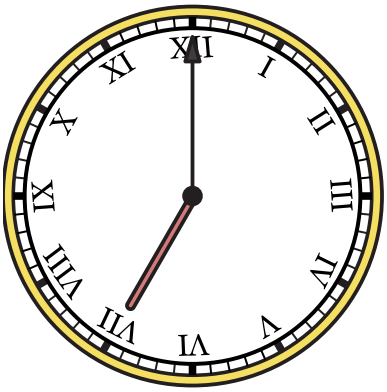

5) 4:45

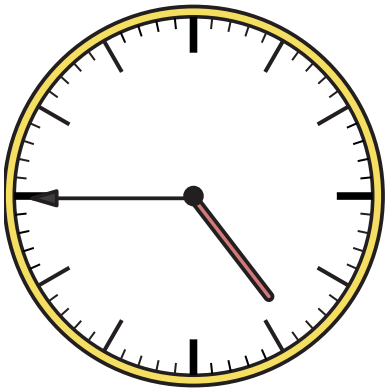

6) 9:30

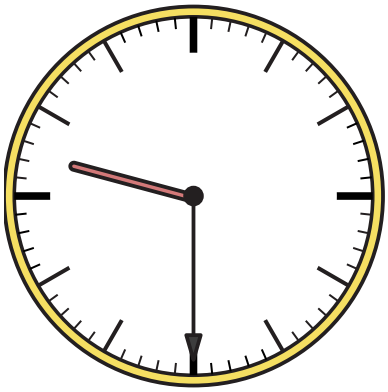

7)

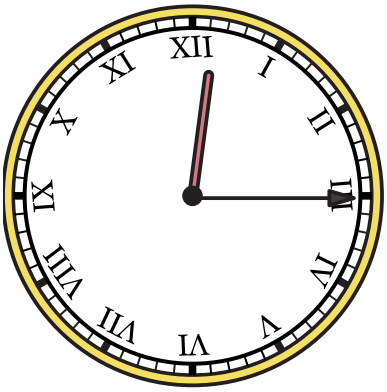

12:15

8)

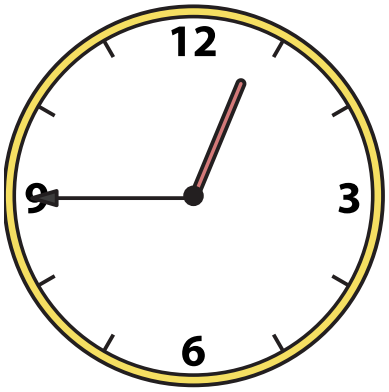

12:45

9) 8:30

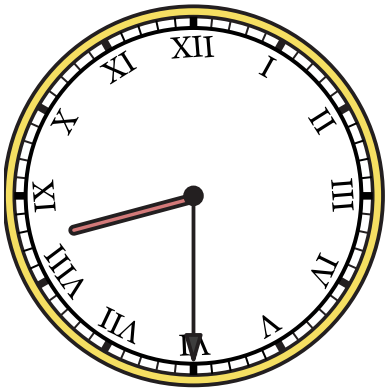